iGeo

# DO NOT TOUCH THE COMPUTER UNTIL TOLD TO DO SO

Sources: see file iGeo 2024 MMT_answers

iGeo creates no claim or credit for images featured on our site unless otherwise noted.

All visual content is copyrighted to it's respectful owners and we make every effort to link back to original content whenever possible.

If you own rights to any of the images, and do not wish them to appear here, please contact us and they will be promptly remove.

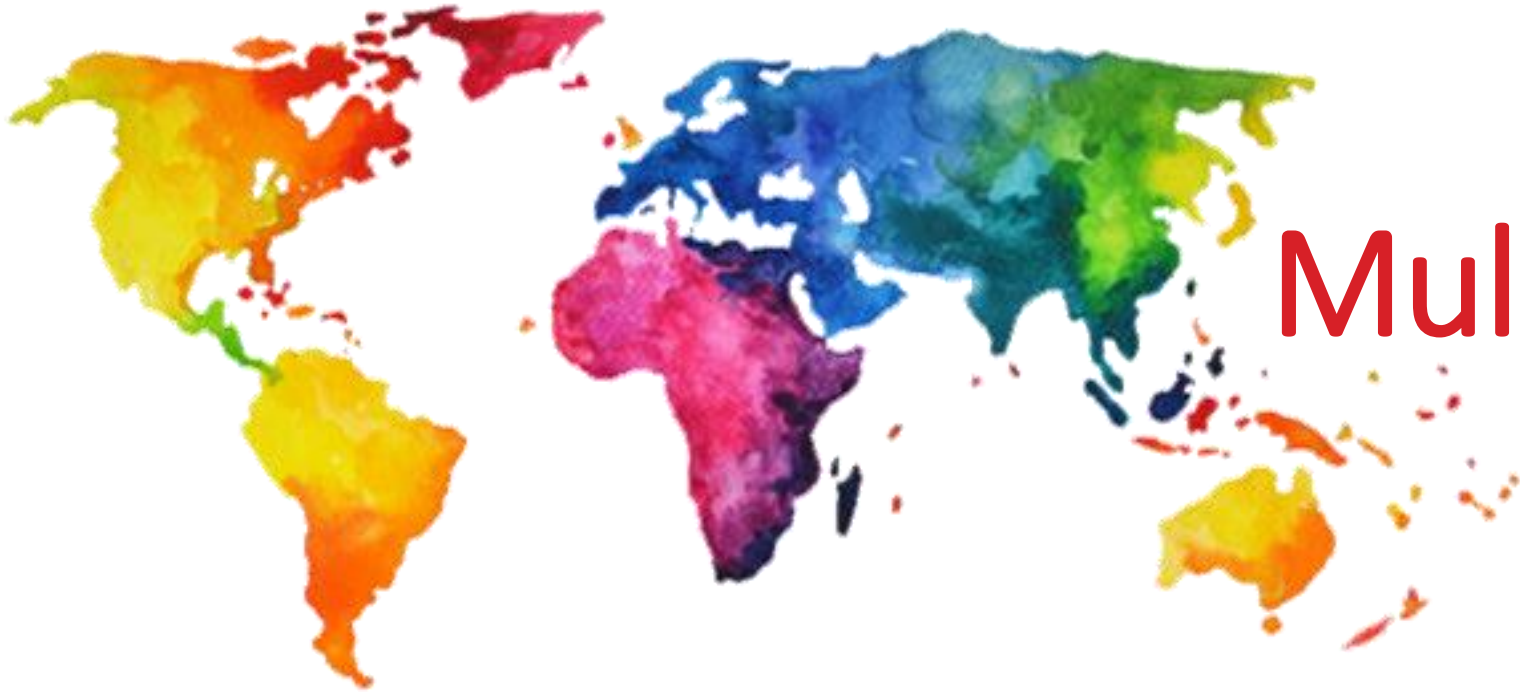

# Multimedia Test

## iGeo MMT-working group 2024

Director of Tests: **Sue Lomas** (United Kingdom)
Committe Convenor: **Priscilla Tan** (Singapore), **Tim Schuring** (The Netherlands)
Technical Support: Louise Sarsfield Collins (Ireland)
MMT-committee: **Janet Ruest** (Canada), **Joelle Thoma** (Switzerland)
With contributions Australia, Belarus, China-Beijing, Hungary, Latvia, Portugal, Singapore, Taiwan, The Netherlands

## Instruction:

- This test has **40 questions**.
- Look at every page and read the questions carefully.
- You have **50 minutes (educated in English) / 60 minutes (not educated in English) to complete the test**. If you finish early, please wait silently until the time is over.
- Each question is multiple-choice. Choose A, B, C, **or** D. **Only one answer is correct**.
- Mark your choice on the **answer sheet** by making a circle around the letter that you want to select.
  - If you make a mistake, cross out the selected letter and circle a new choice. If you believe there will be any confusion, also write the letter of your answer next to the question number.
- The 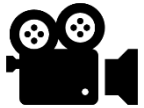 symbol represents a video; please watch the video to answer the question.
- For navigation, please use the arrows on the keyboard to move next (↓ →) or previous (↑ ←) page. **DO NOT CLICK ON THE ESCAPE BUTTON, AS THAT ENDS THE PRESENTATION.**

**ONLY START WHEN YOU ARE TOLD SO.**

**Q 01** In which country were the following photographs taken?

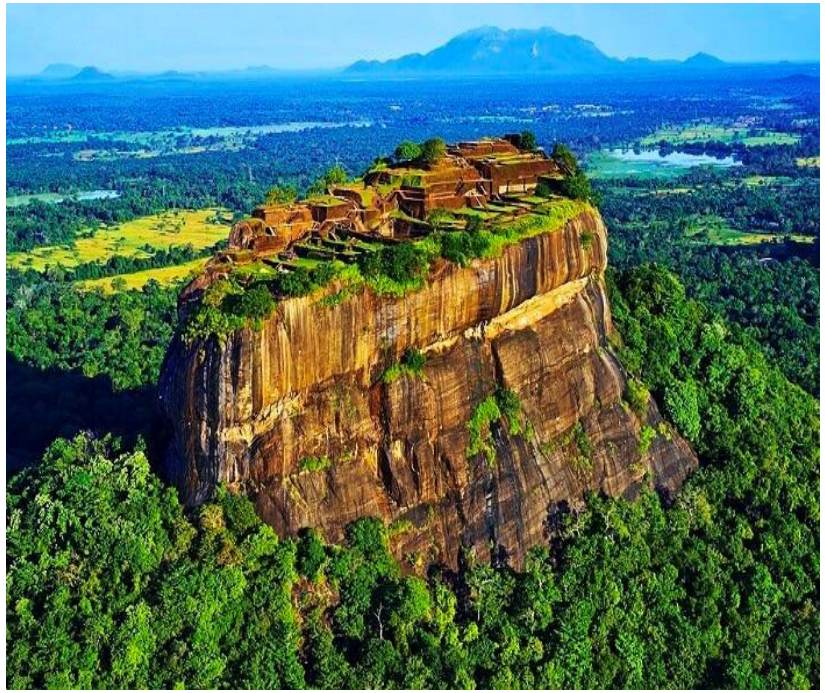

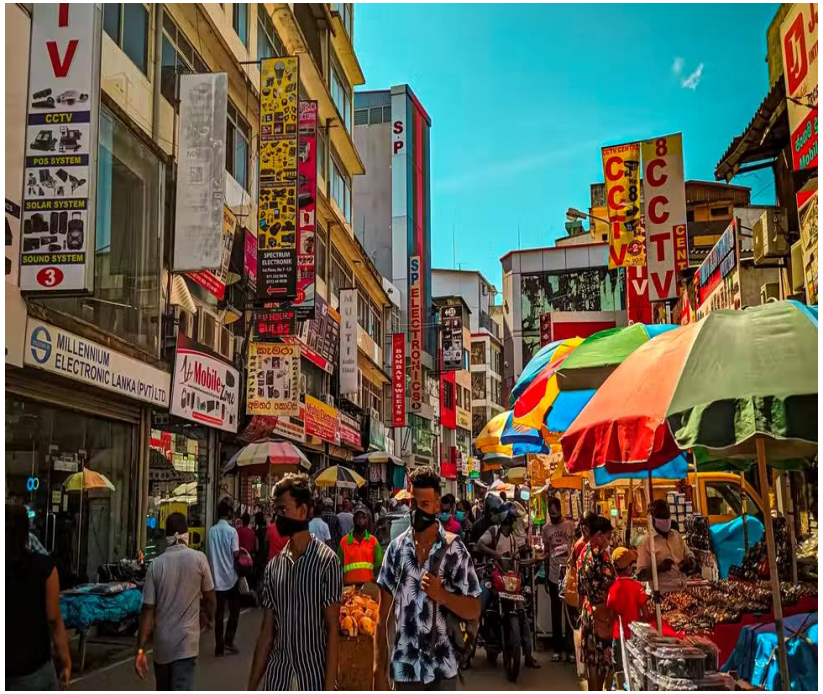


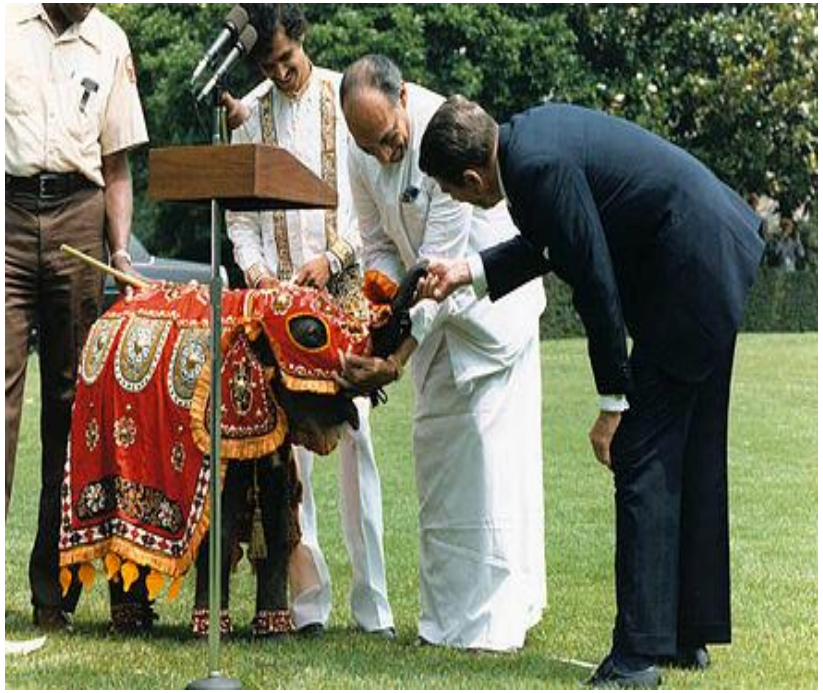

| | |
|---|---|
| A | Bangladesh |
| B | India |
| C | Pakistan |
| D | Sri Lanka |

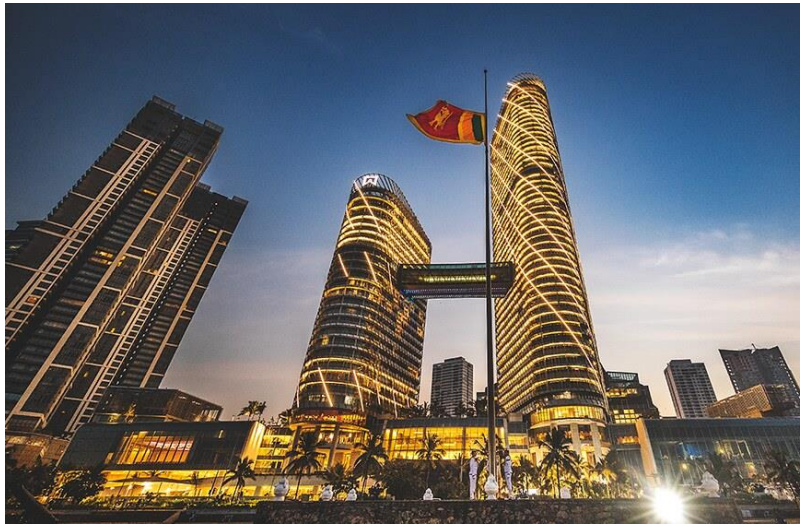

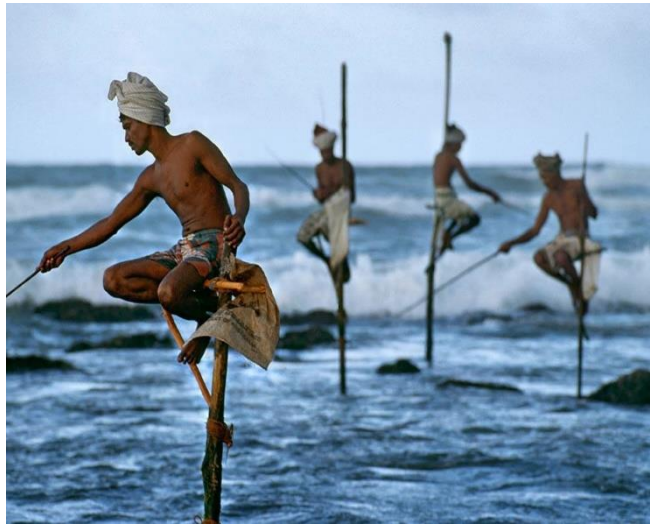

**Q 02**

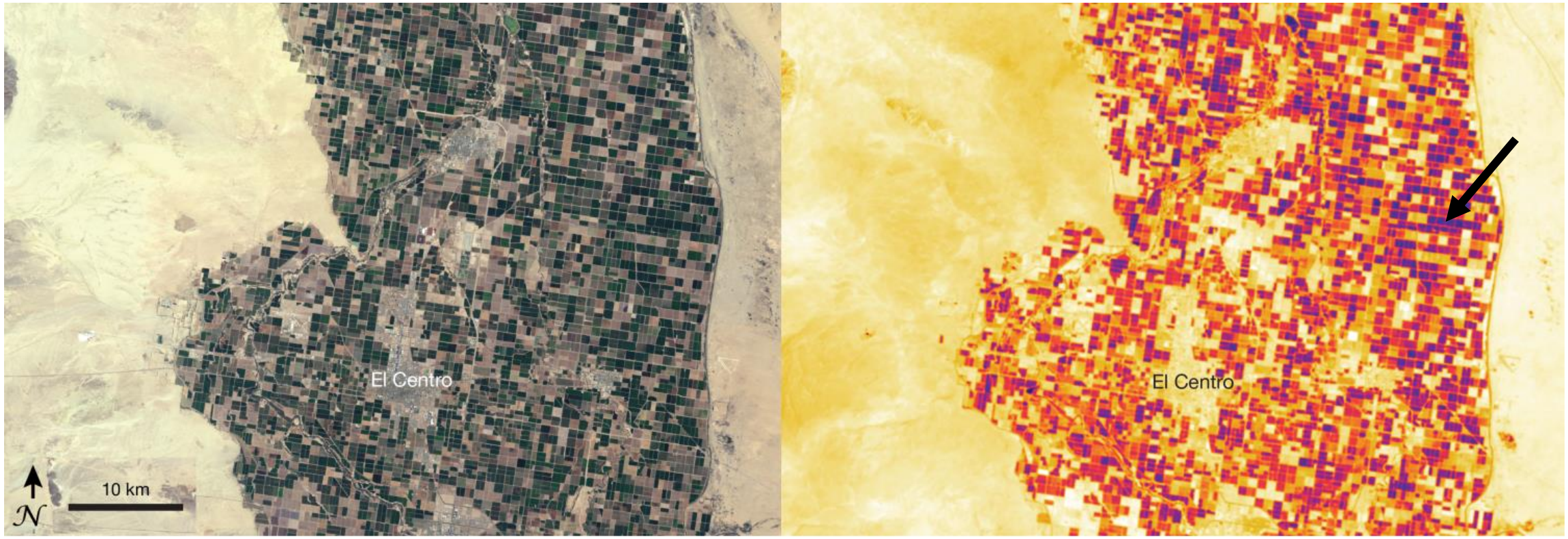

**In the image on the right, the temperature indicated by the bluish-purple patches is due to:**

*Landsat 8 imagery, El Centro, USA, 15 May 2013; left natural colour, right thermal infrared*

© NASA

| | |
|---|---|
| A | Condensation |
| B | Evapotranspiration |
| C | Turbulence in the water |
| D | Thermal power |

**Q 03**

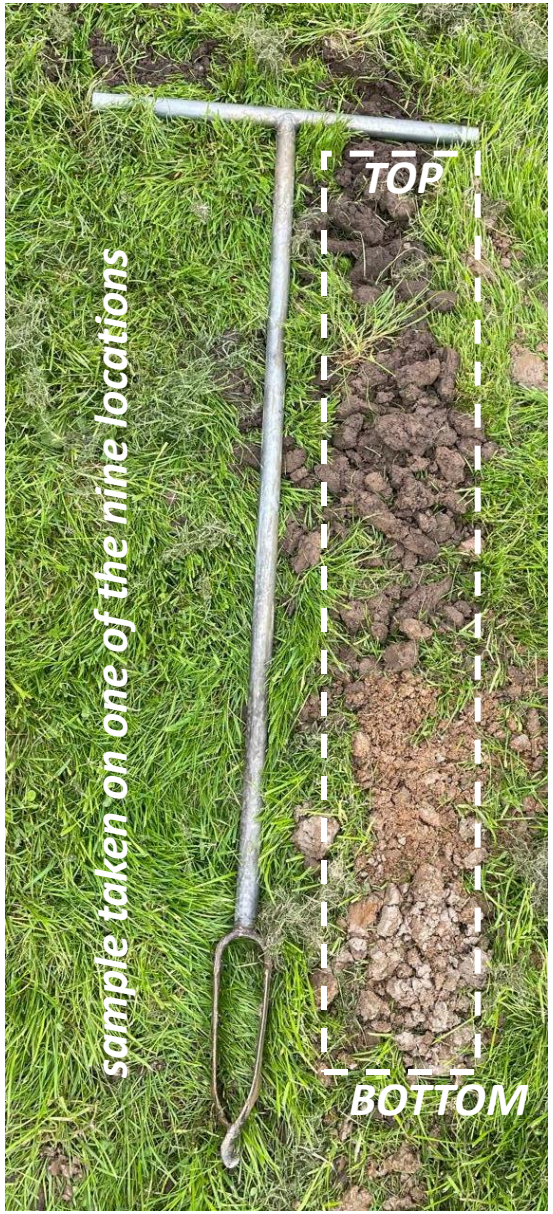

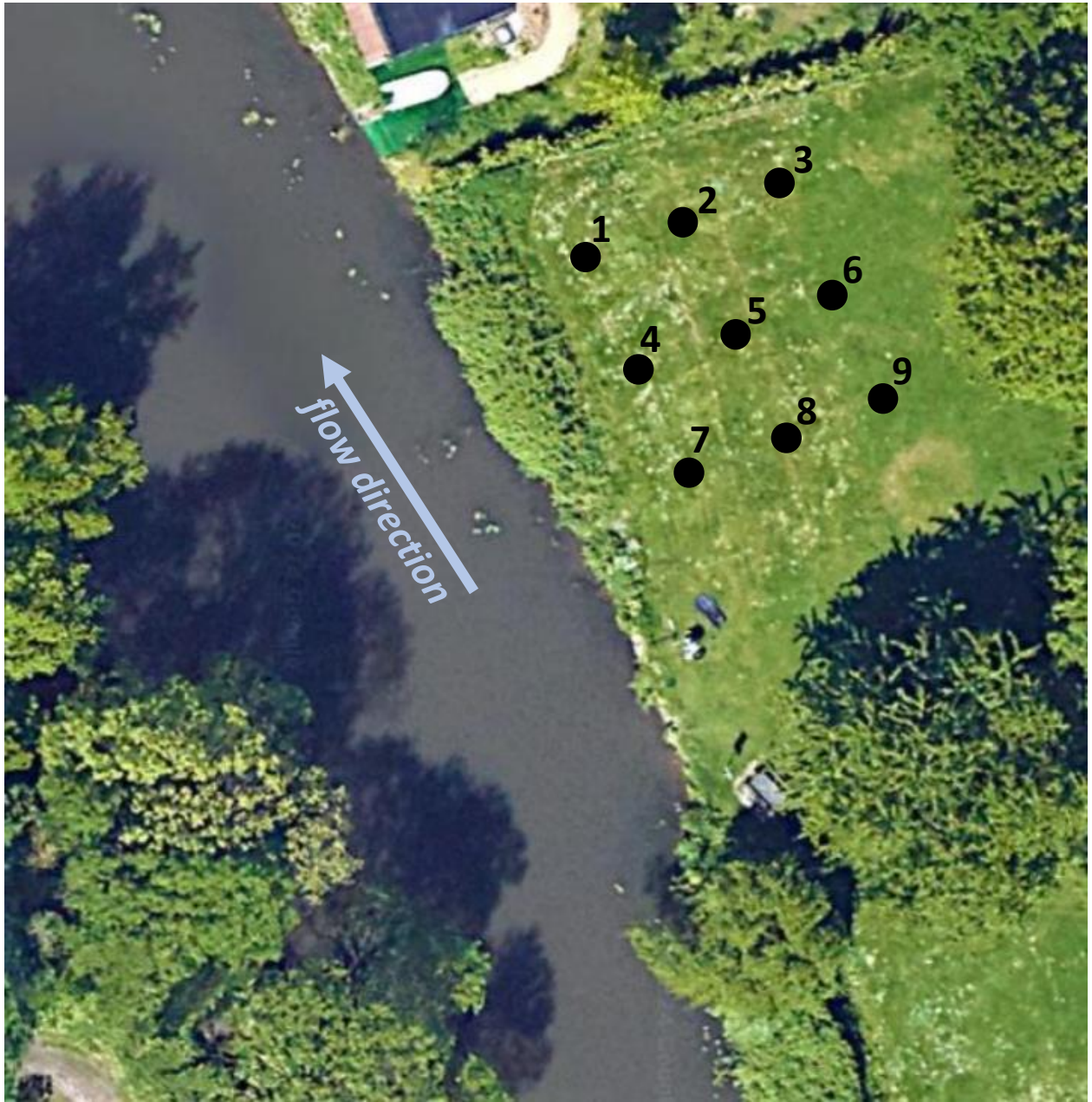

For which three sampling locations will you most likely find the same stratigraphy?

| | |
|---|---|
| A | 1, 2 and 3 |
| B | 1, 5 and 9 |
| C | 1, 4 and 7 |
| D | 7, 8 and 9 |

**Q 04**

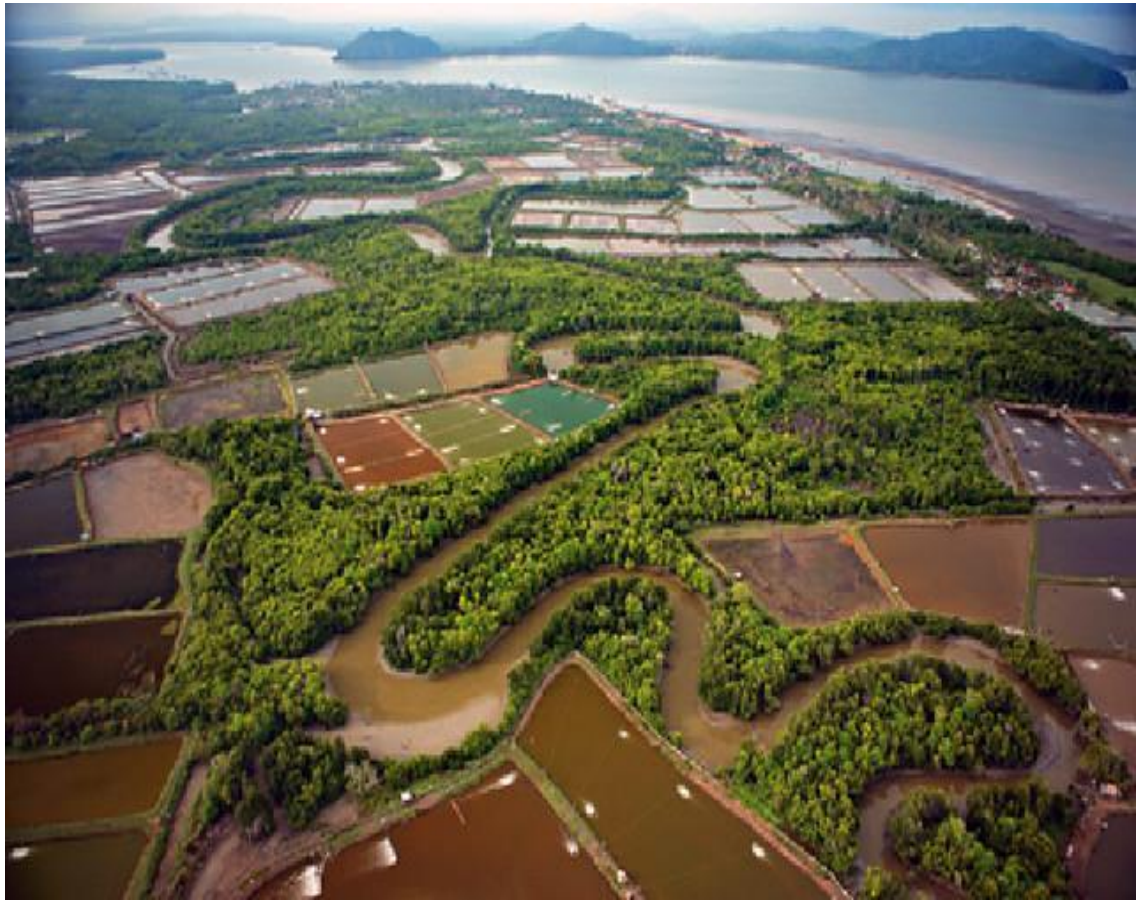

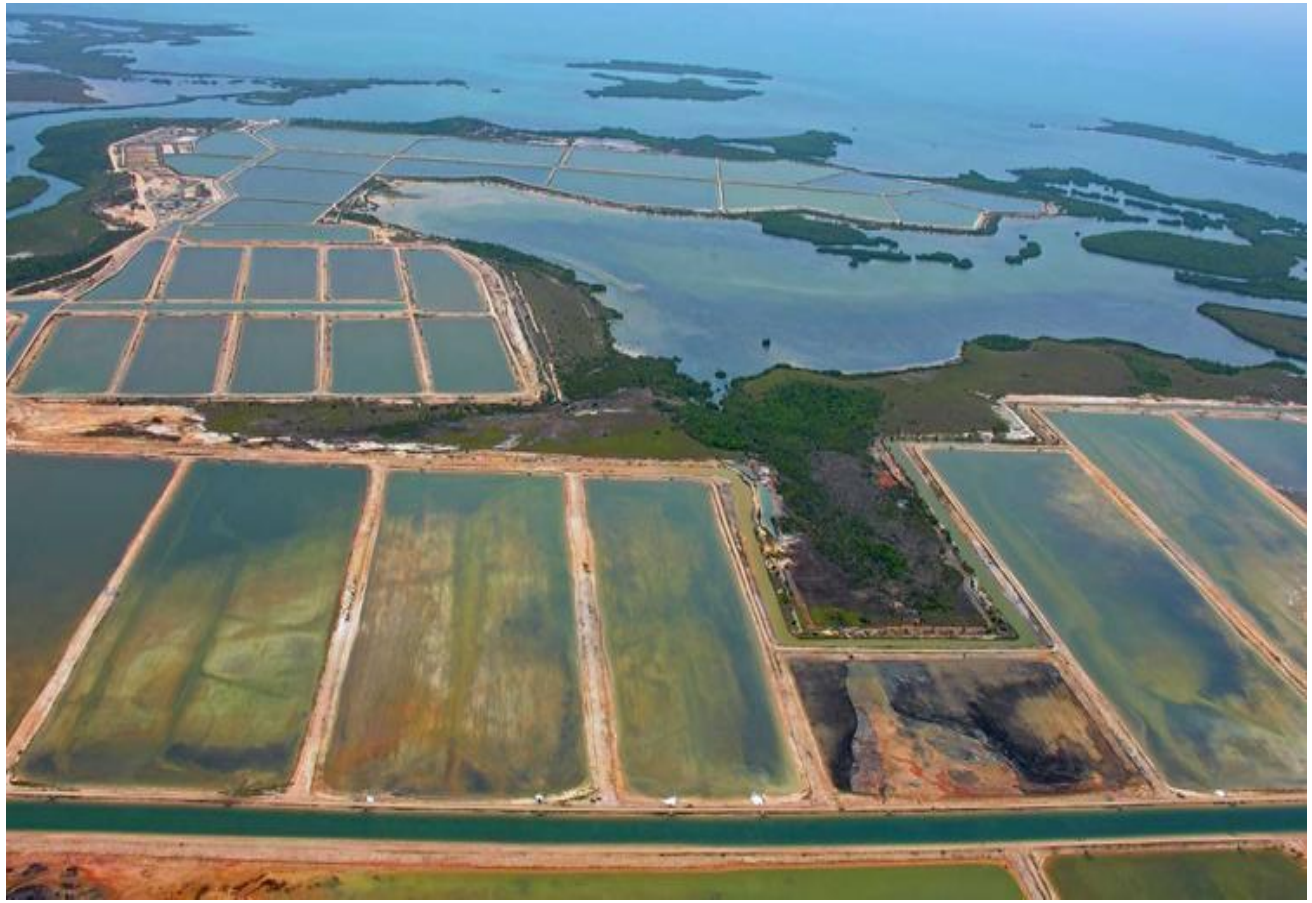

The images show the effect of _____ on mangrove forests.

| | |
|---|---|
| A | Rice cultivation |
| B | Salmon aquaculture |
| C | Sea salt mining |
| D | Shrimp farming |

**Q 05**

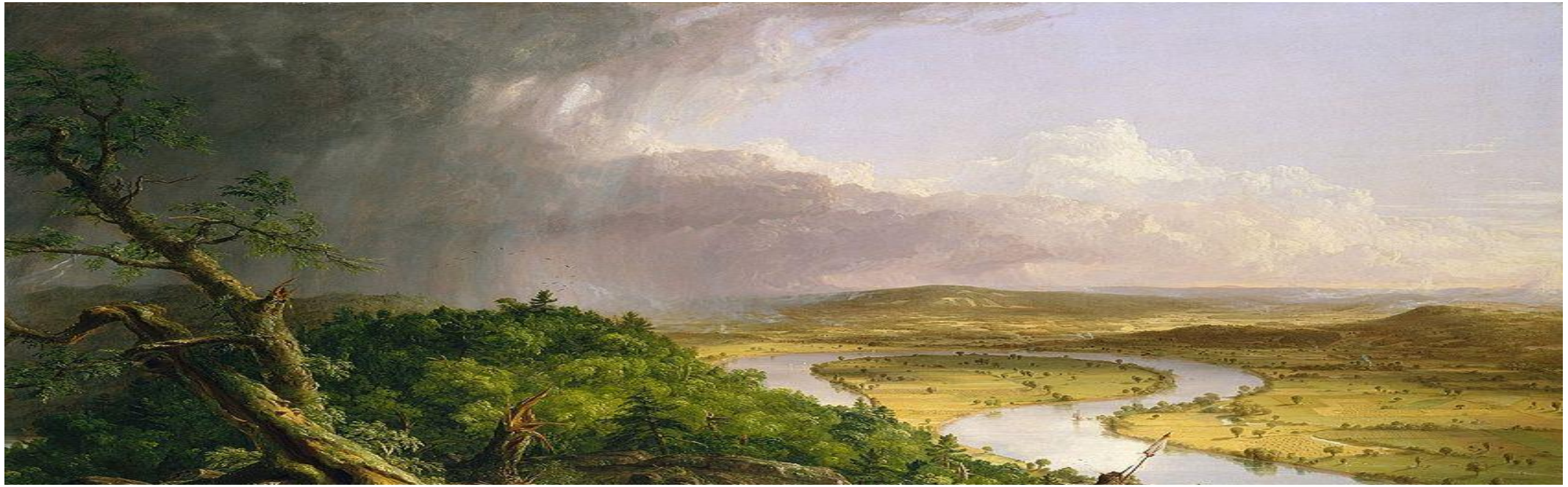

Which statement about the weather and geographical features in this landscape is most likely correct?

**A** Advance of a cold front over a downstream part of a river.

**B** Advance of a cold front over an upstream part of a river.

**C** Advance of a warm front over a downstream part of a river.

**D** Advance of a warm front over an upstream part of a river.

## Q 06

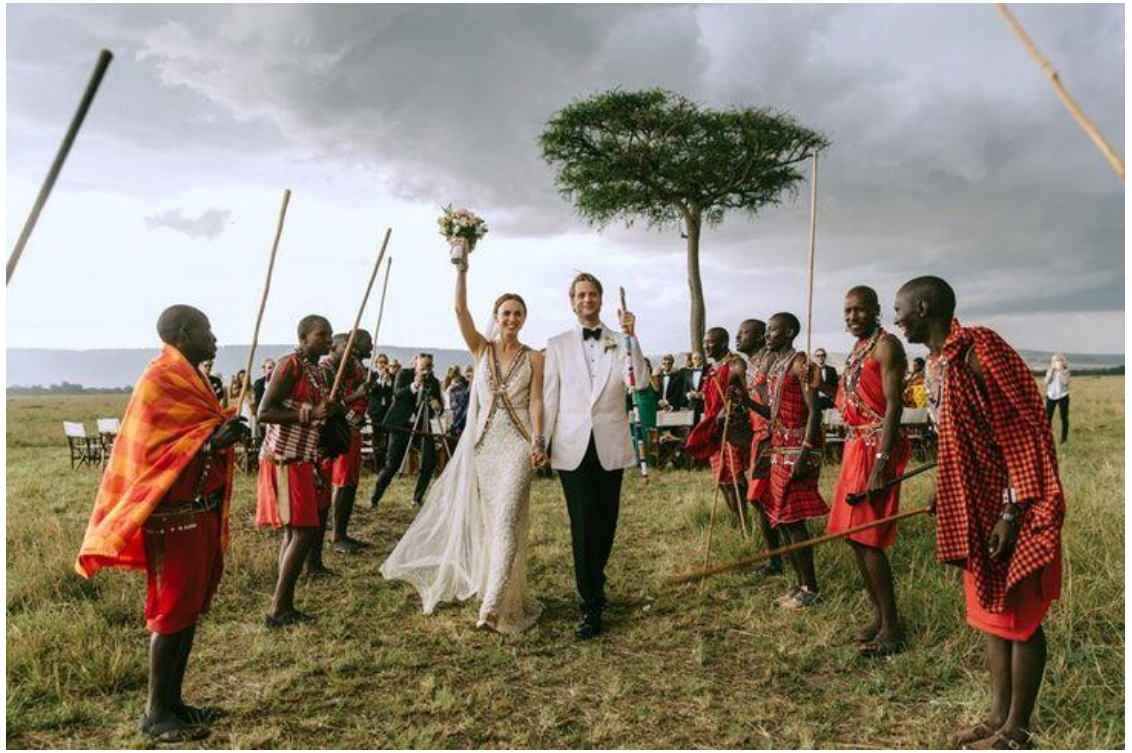

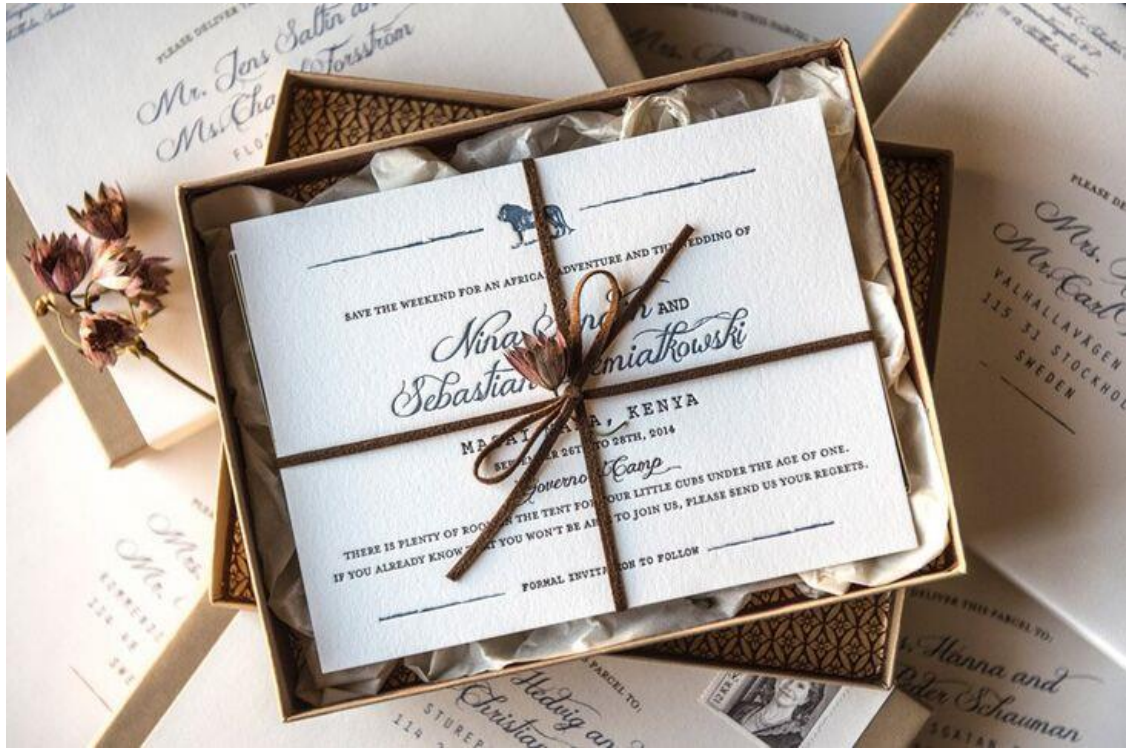

How would a cultural geographer describe these pictures of a ‘Maasai Wedding’?

| | |
|---|---|
| A | Acculturation |
| B | Assimilation |
| C | Cultural appropriation |
| D | Decolonialization of geography |

**Q 07**

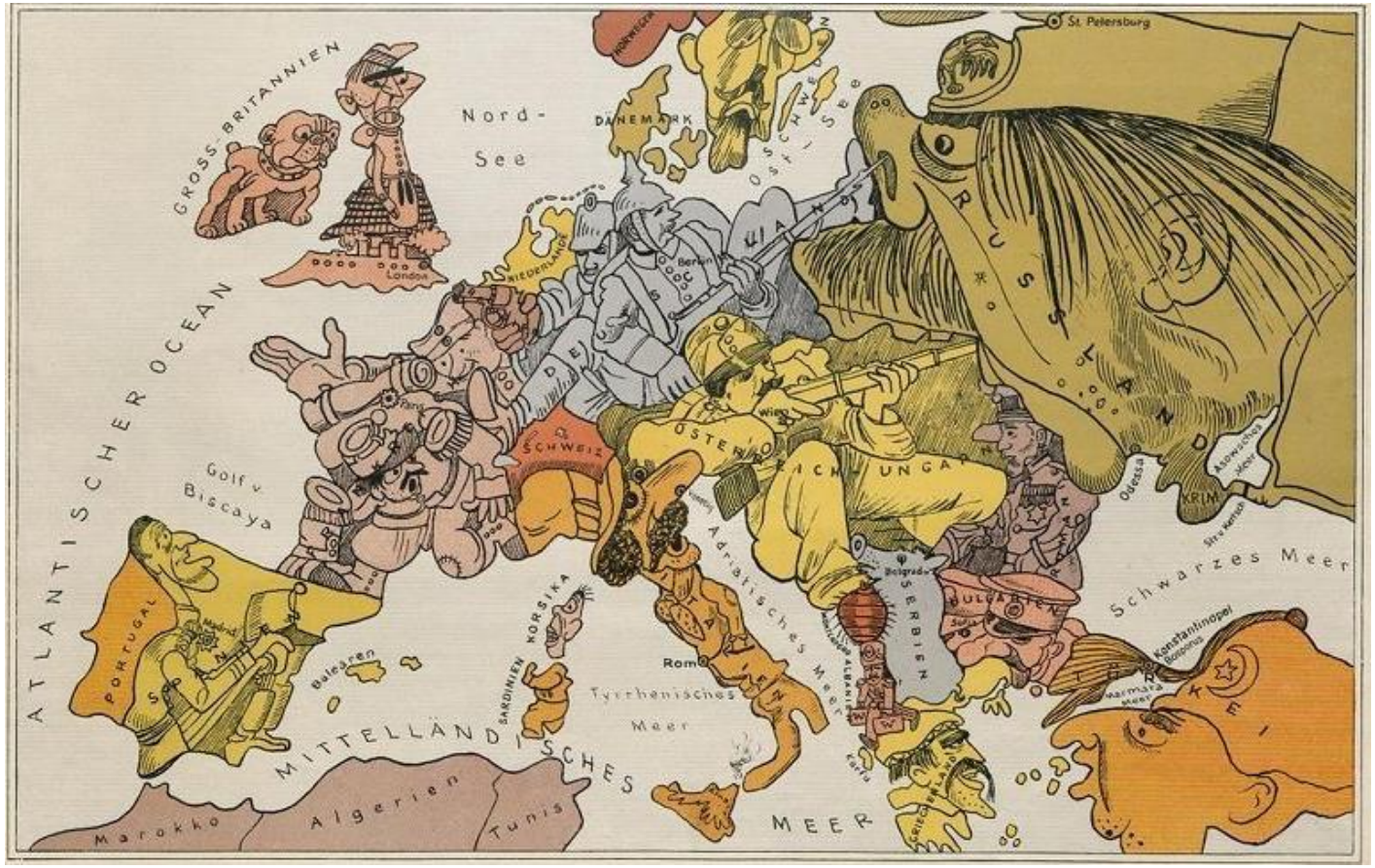

Serio-comic are maps not only depict the geopolitical boundaries of the geographical entities, but also serve as a commentary on the events happening at that time.
**To what event is this map related?**

| | |
|---|---|
| A | Cold War |
| B | Treaty of Westphalia |
| C | World War I |
| D | World War II |

**Q 08** Which type of Global Production Network (GPN) benefits the least from the ASEAN-China Free Trade Area (ACFTA)?

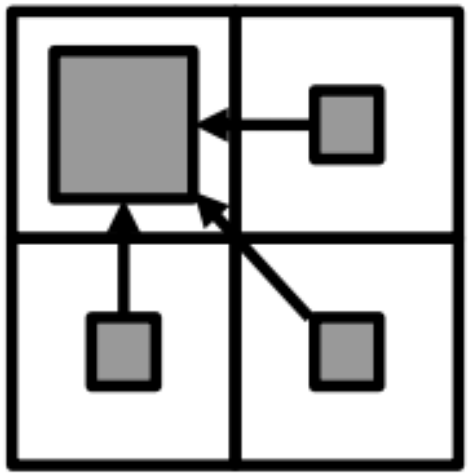

A: Final assembly plant production

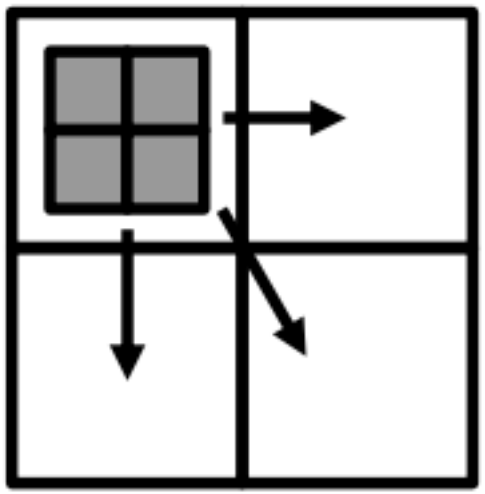

B: Globally concentrated production

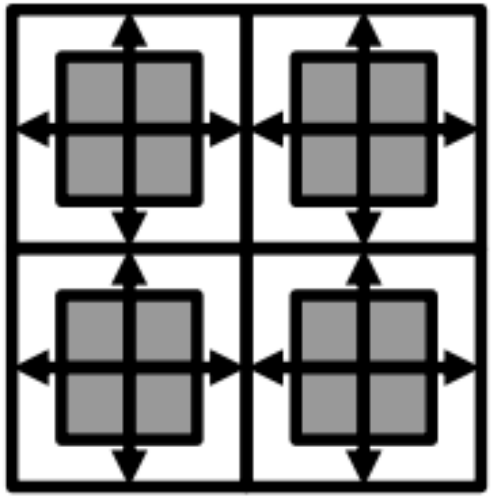

C: Host market production

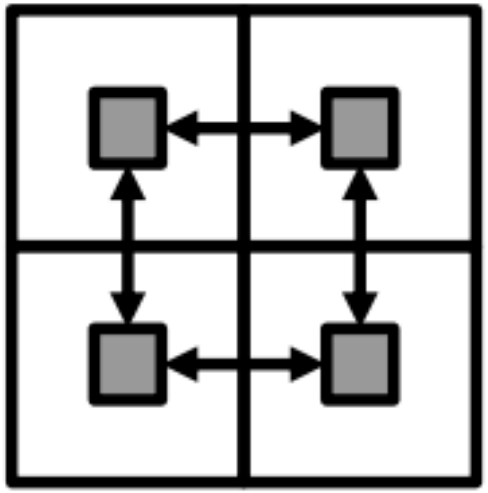

D: Product specialisation

**Q 09** **Which answer option, shows the correct order of the Friedmannŭs Core-Periphery Theory?**

**A**
Stage 1: Pre-industrial stage
Stage 2: Transitional stage
Stage 3: Industrial stage
Stage 4: Post-industrial stage

**B**
Stage 1: Pre-industrial stage
Stage 2: Industrial stage
Stage 3: Transitional stage
Stage 4: Post-industrial stage

**C**
Stage 1: Transitional stage
Stage 2: Pre-industrial stage
Stage 3: Industrial stage
Stage 4: Post-industrial stage

**D**
Stage 1: Pre-industrial stage
Stage 2: Industrial stage
Stage 3: Post-industrial stage
Stage 4: Transitional stage

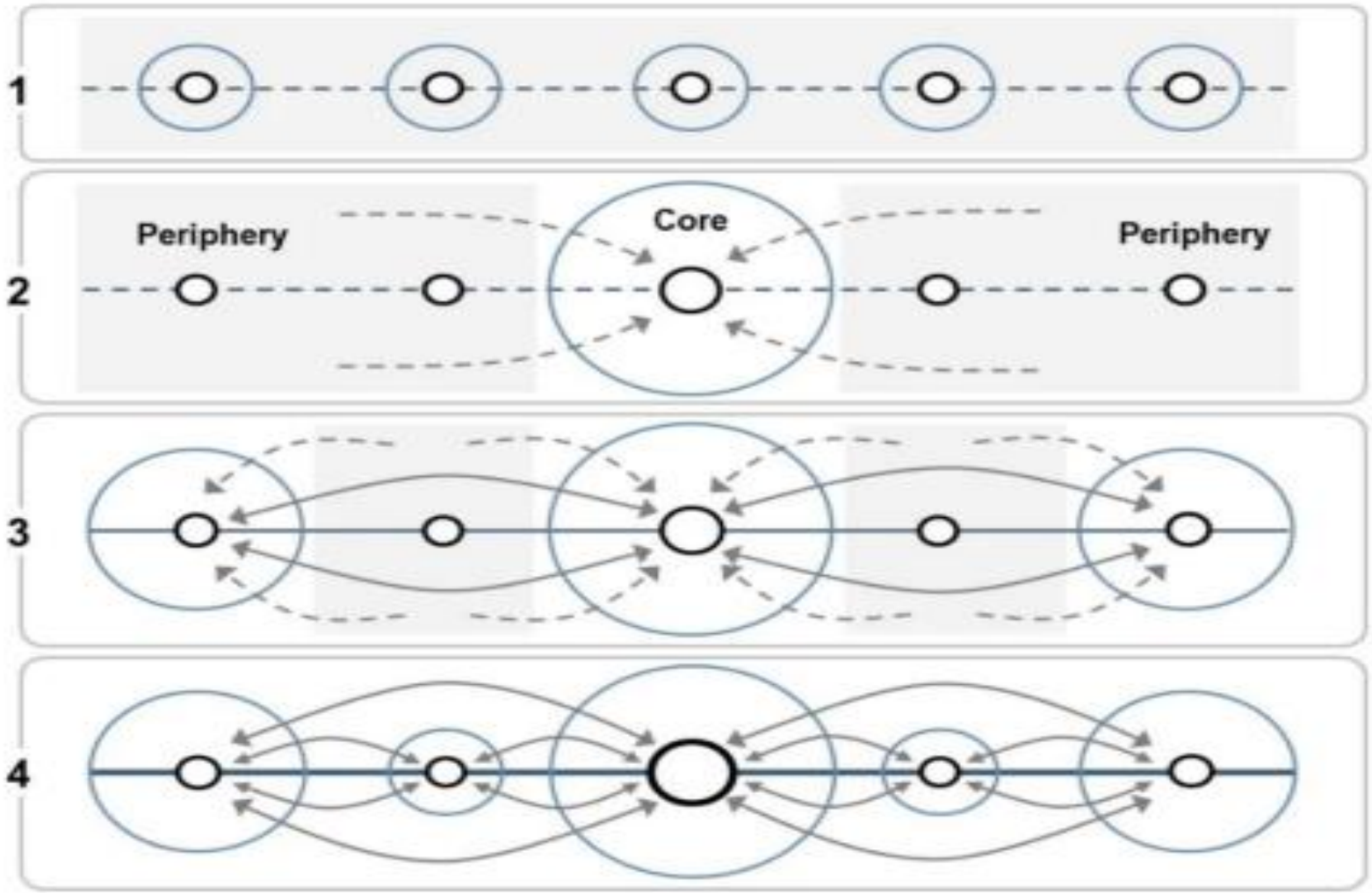

**Q 10**

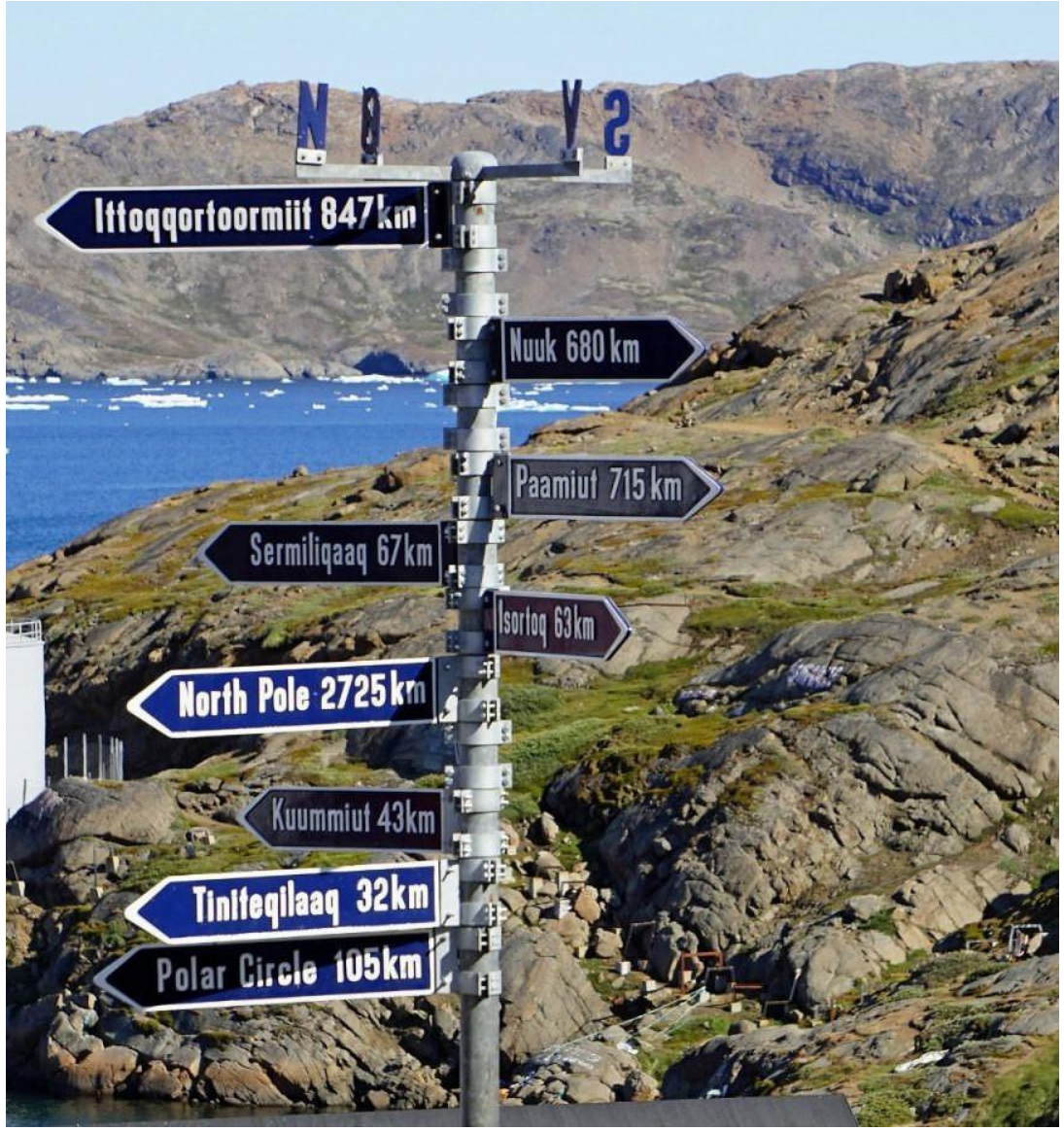

If the traveller is at the location where the photograph was taken, they must travel

**A** 105 km west to a latitude of 90ºN to visit the Polar Circle.

**B** 105 km northeast to latitude of 66ºN to visit the Polar Circle.

**C** 2725 km southeast to latitude of 90ºN to visit the North Pole.

**D** 2725 km northwest to a latitude of 66ºN to visit the North Pole.

**Q 11**

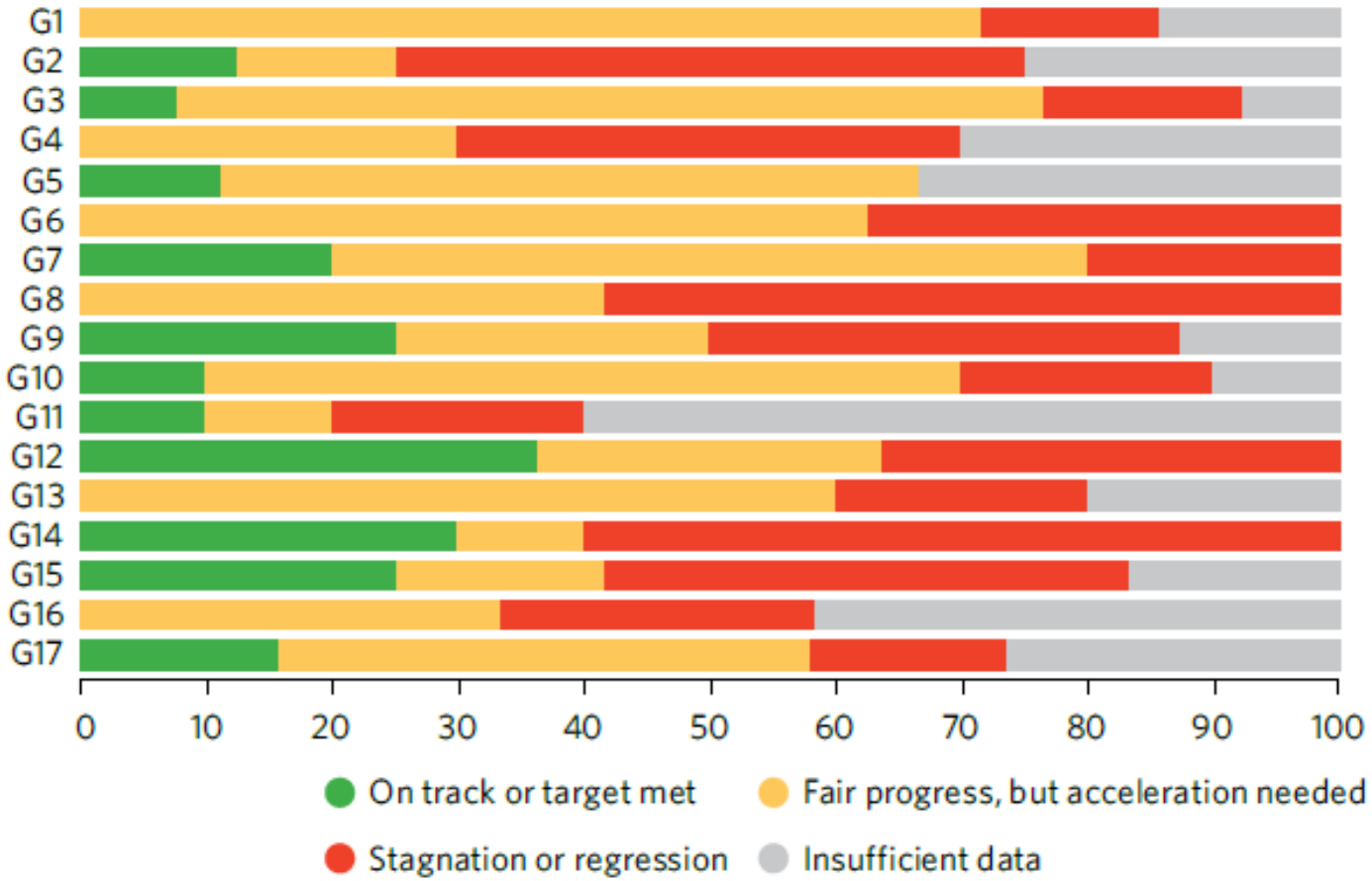

Which of the following statements accurately reflects the status of the Sustainable Development Goals (SDGs) progress as of 2023?

**A** 50% of the assessed targets are on track to meet the SDGs by 2030.

**B** More than 30% of the assessed targets show regression

**C** Only 10% of the assessed targets show moderate or severe deviations from the desired trajectory.

**D** Over 70% of the assessed targets have already been achieved.

**Q 12** **Which option shows the general weather pattern for Suriname for April-August?**

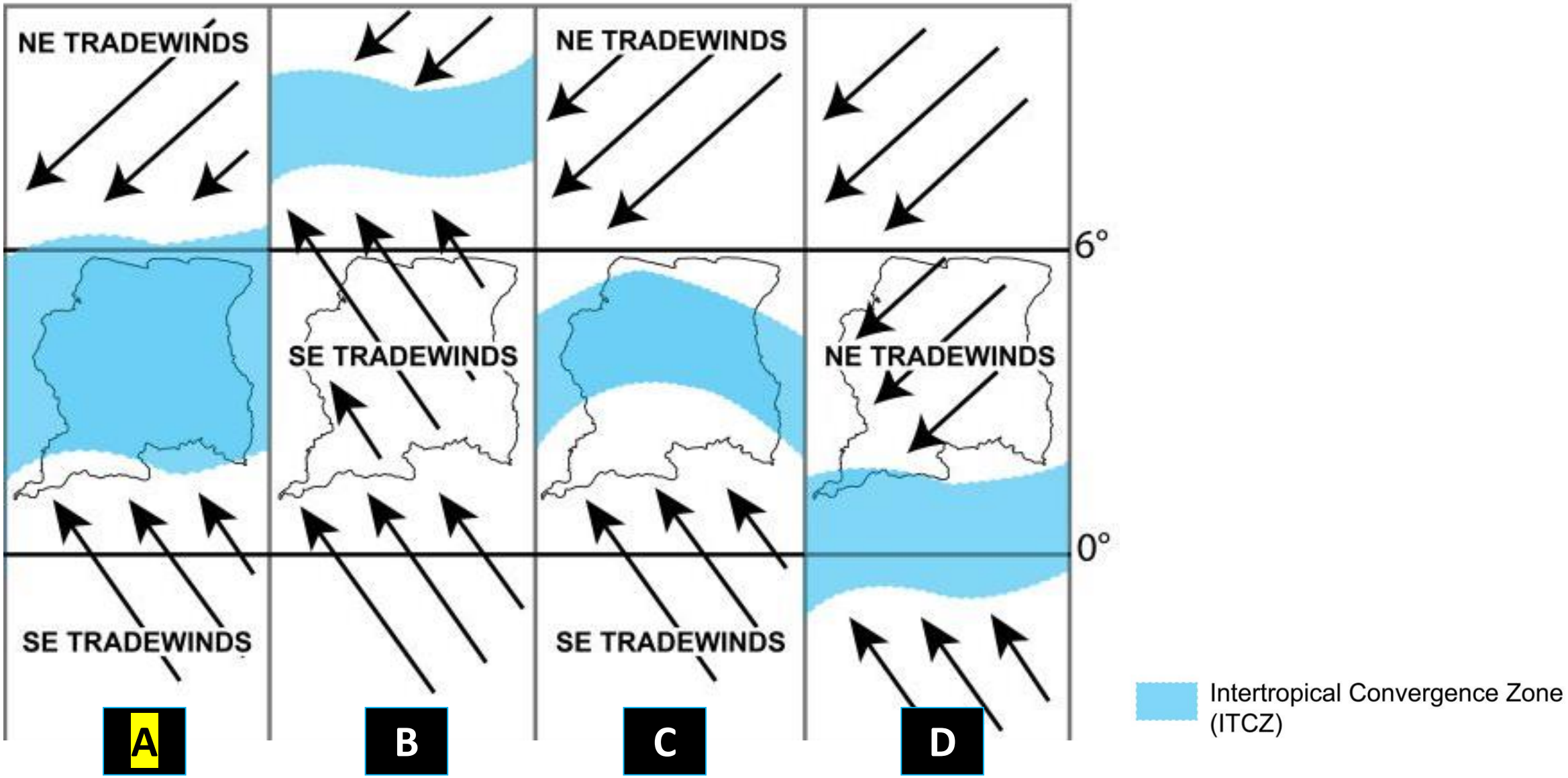

## Q 13

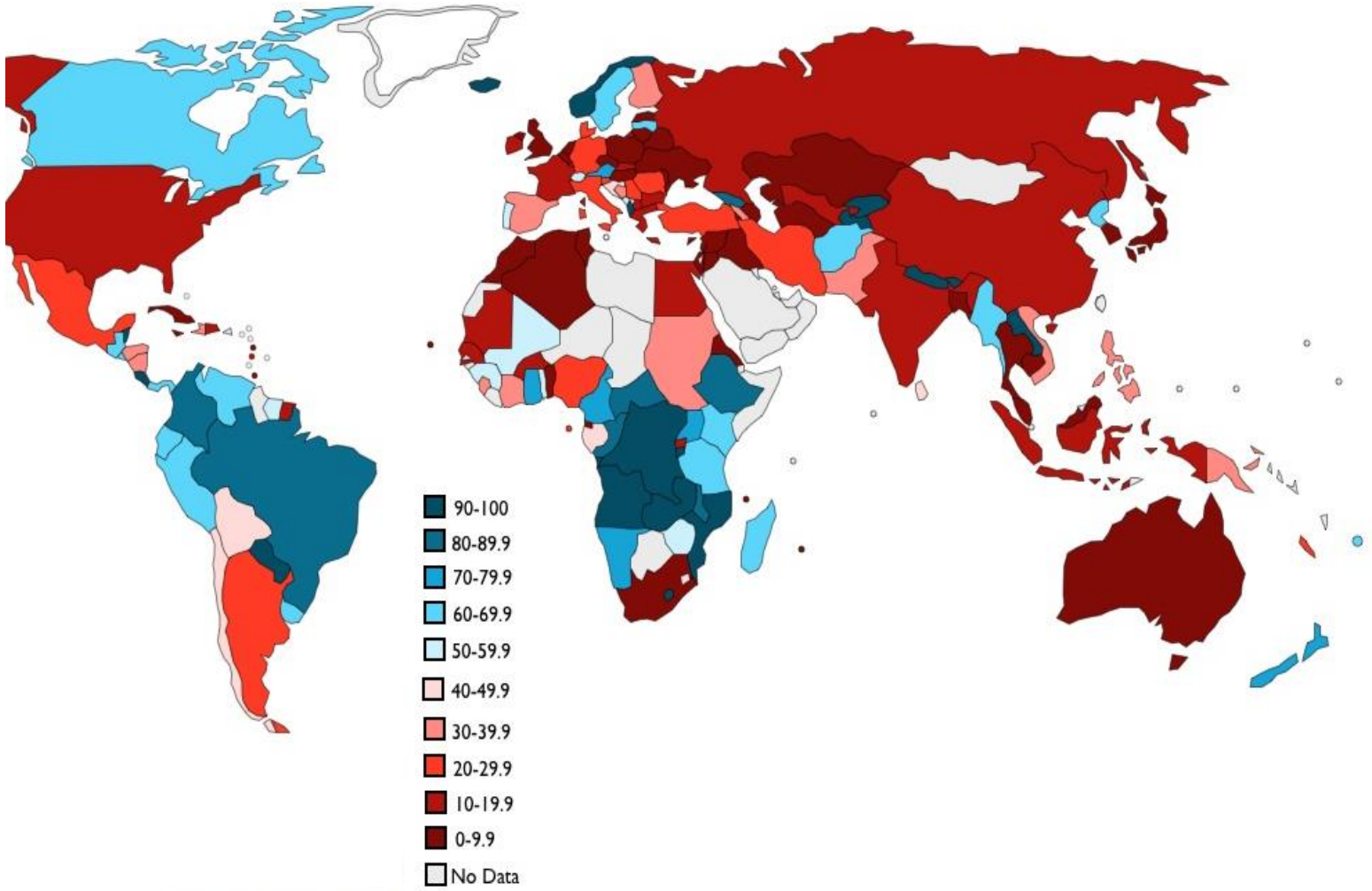

What does the following map represent?

**A** % of electricity generation from renewable sources

**B** % of people speaking local dialects

**C** % of households with internet access

**D** % of population living in urban areas

**Q 14**

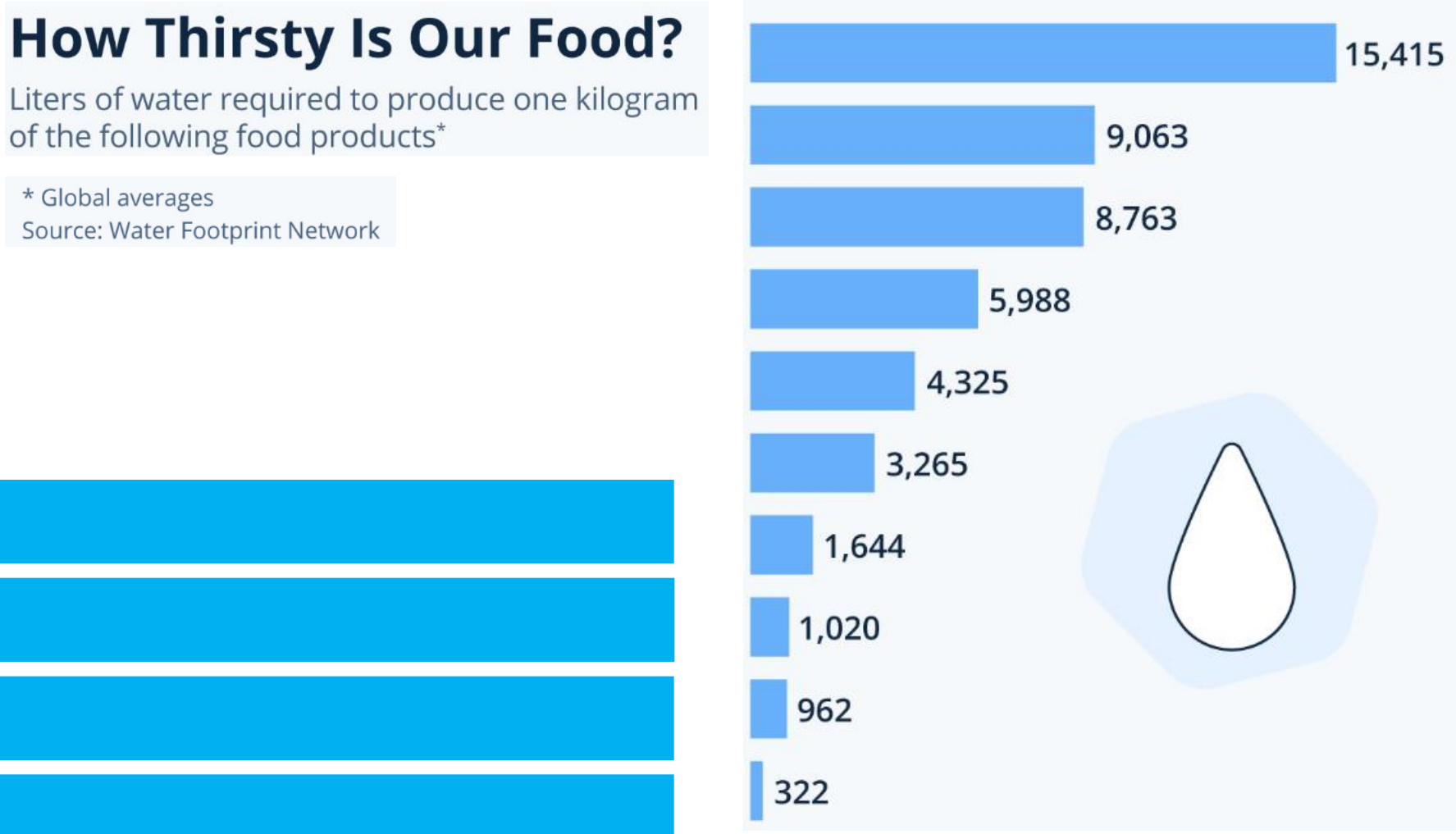

The following chart shows the water footprint of various food products.
**Based on the chart, which food product has the highest water footprint per kilogram?**

**A** Eggs

**B** Meat

**C** Nuts

**D** Tea

**Q 15**

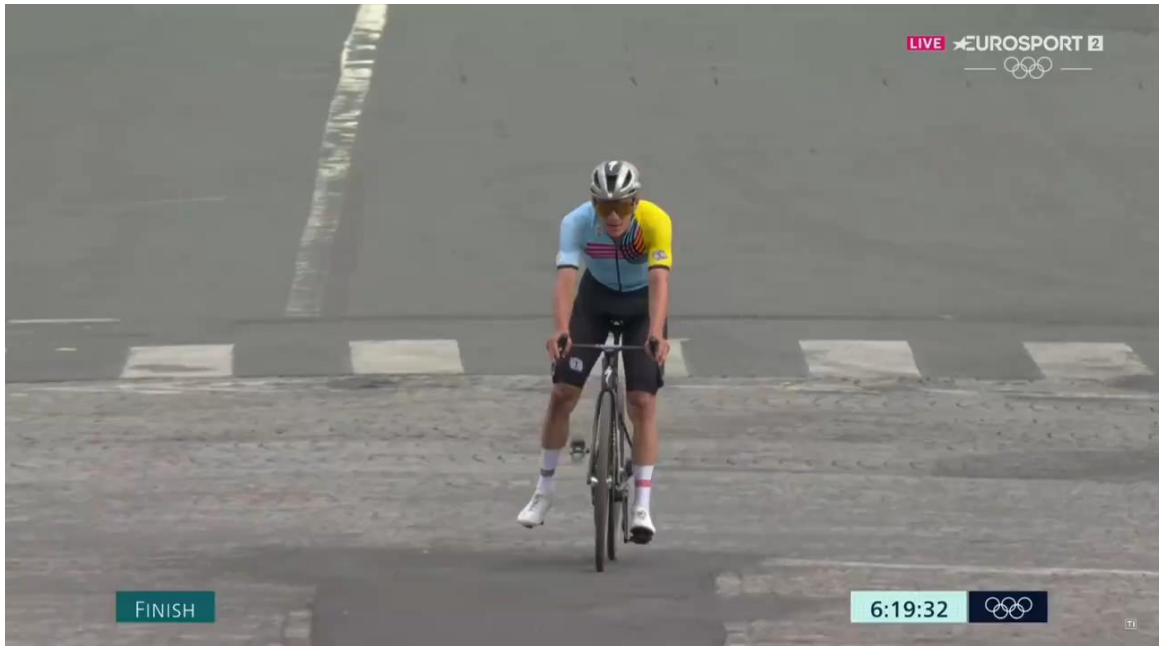

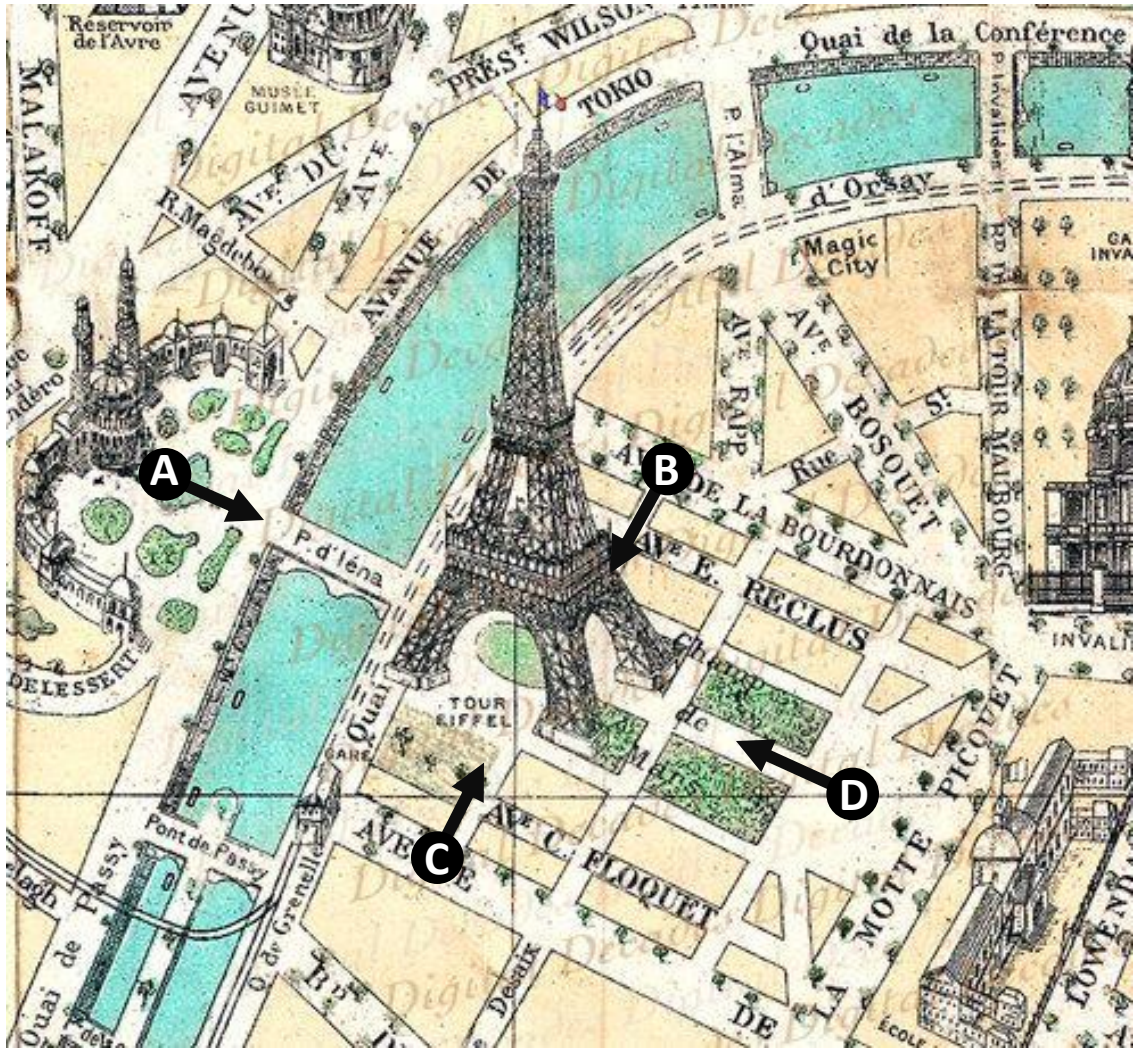

Belgian Remco Evenepoel won the Olympic cycling road race at the 2024 Paris Olympics. **Where is the camera located?**

A

B

C

D

## Q 16

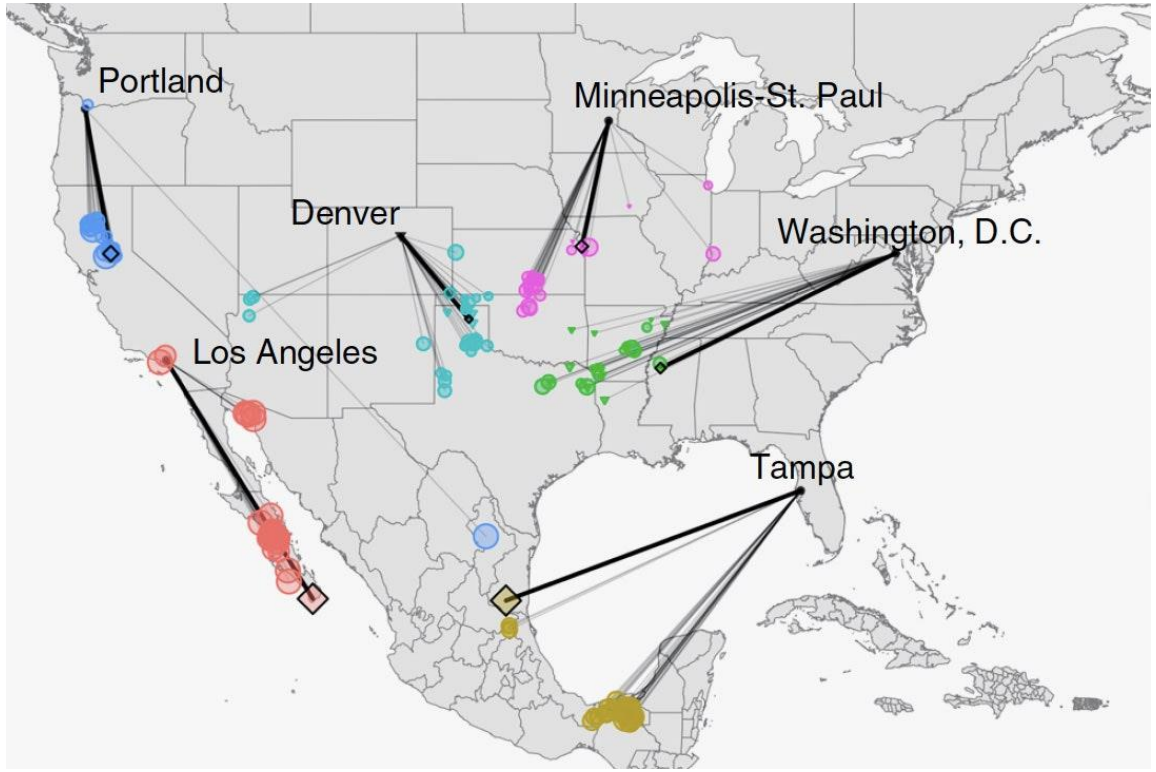

What is shown on this map?

**A** Cities with similar demographic composition in 2040

**B** Critical supply lines for dairy cattle feed in 2024

**C** Main areas of origin of non-native migrants before 1950

**D** Modern cities with climates similar to those expected in 2080

**Q 17**

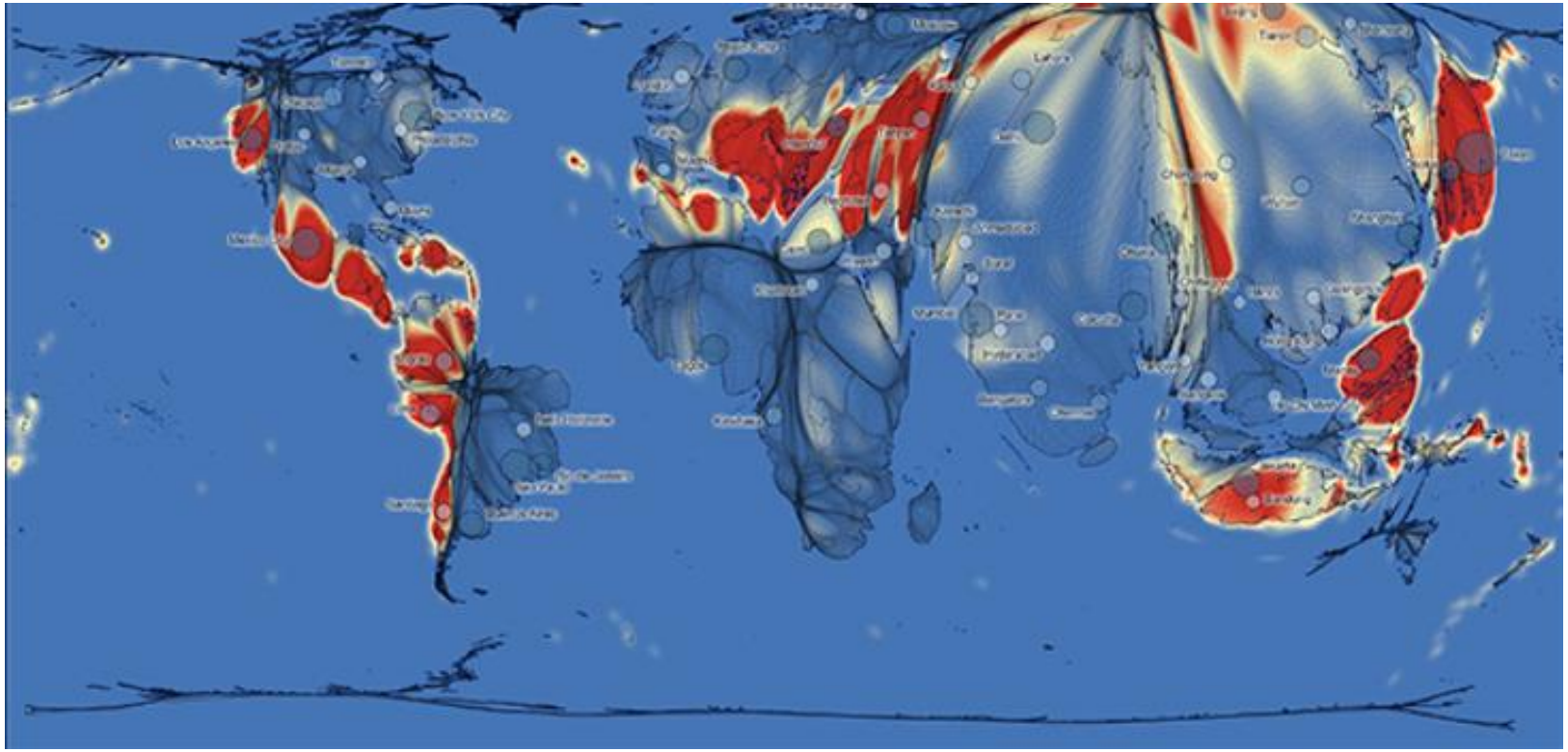

What is the most accurate title for this map?

**A** Earthquake damage (cost) and mean age of population

**B** Earthquake frequency and gender distribution

**C** Earthquake hazard distribution and ageing population

**D** Earthquake intensity and population distribution

**Q 18**

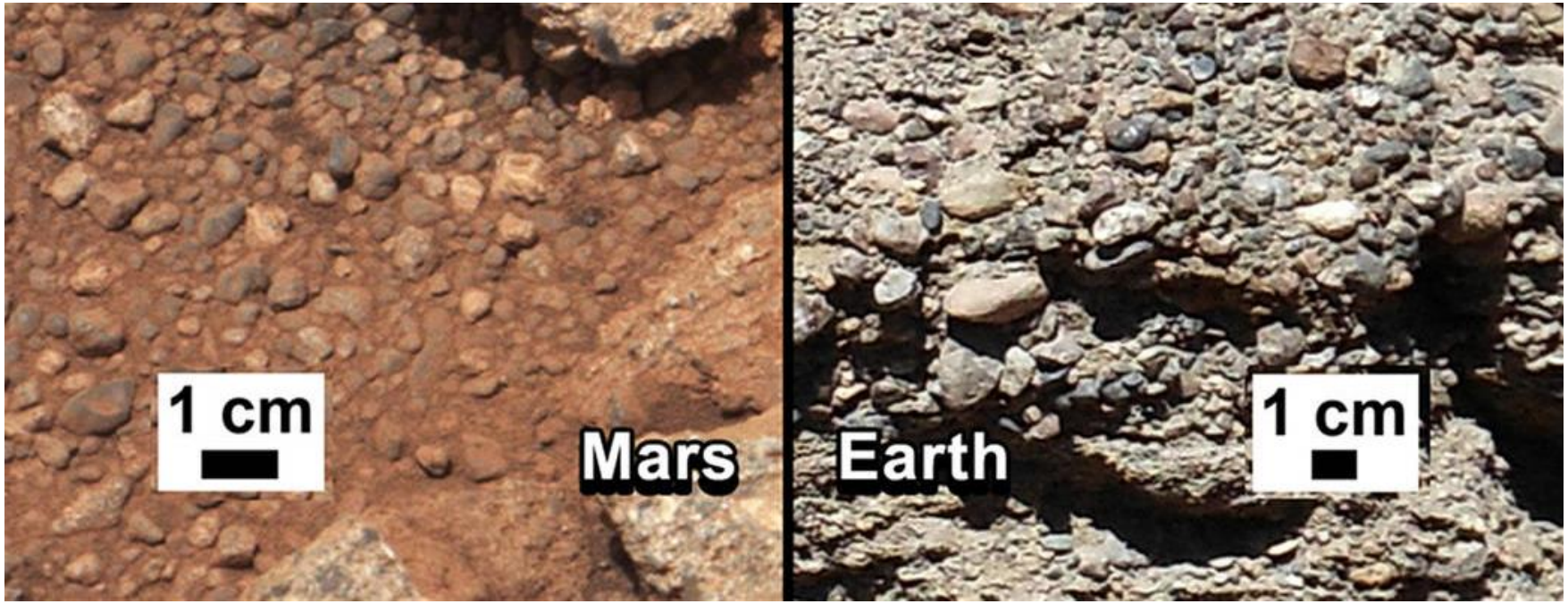

Which statement is true about these images from Mars and Earth?

**A** Both images show breccia rocks, indicating earthquake activity.

**B** Both images show conglomerate rocks, indicating an abundance of liquid.

**C** Both images show granite rocks, indicating volcanic activity.

**D** Both images show slate rocks, indicating contact metamorphism.

# Q 19

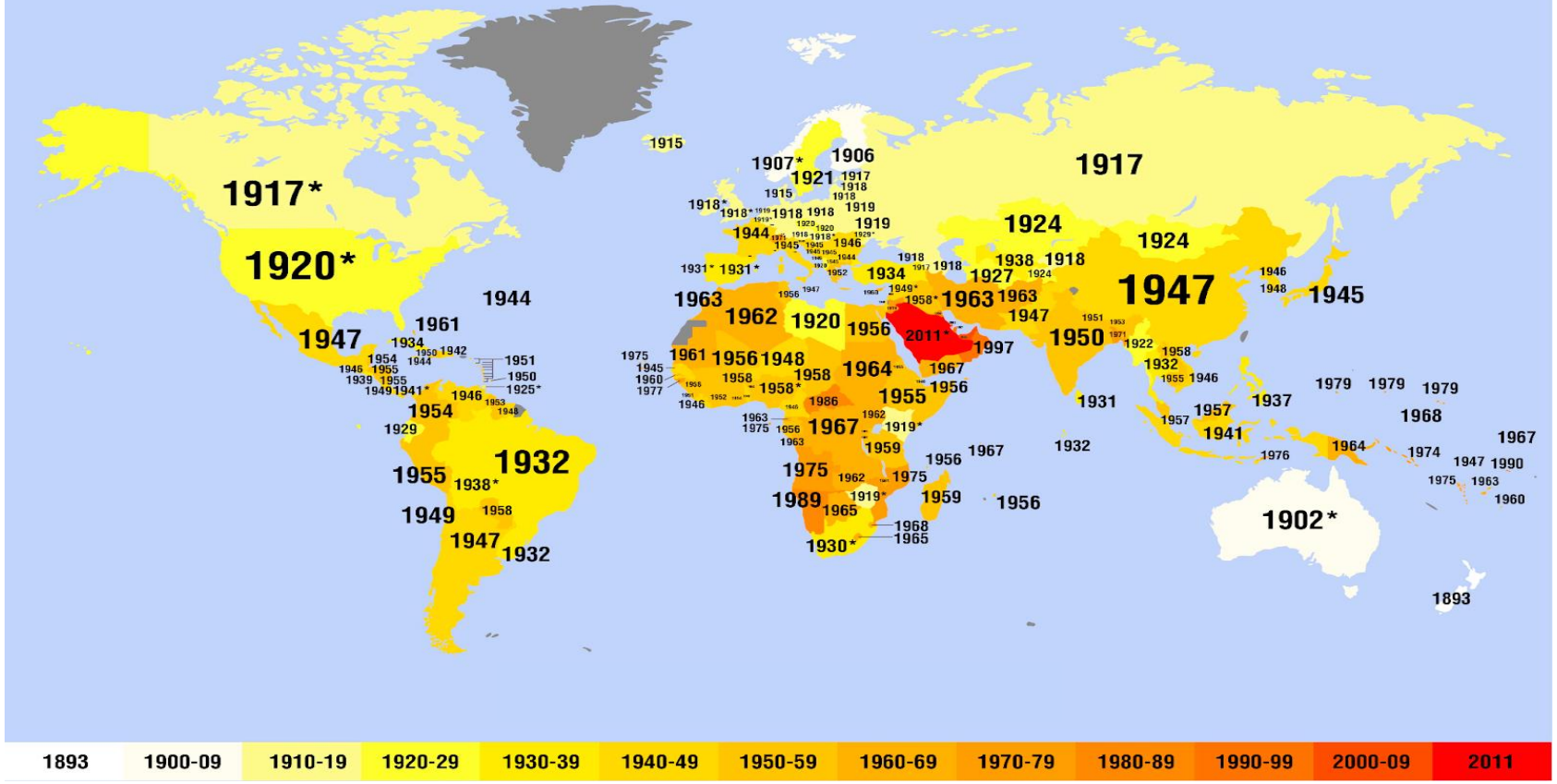

What is shown on this map?

**A** Year that the population reached 10 million

**B** Year that 30% of the vegetation cover was removed

**C** Year the country produced 200 billion metric tons of $CO_2$

**D** Year that women obtained the right to vote

## Q 20

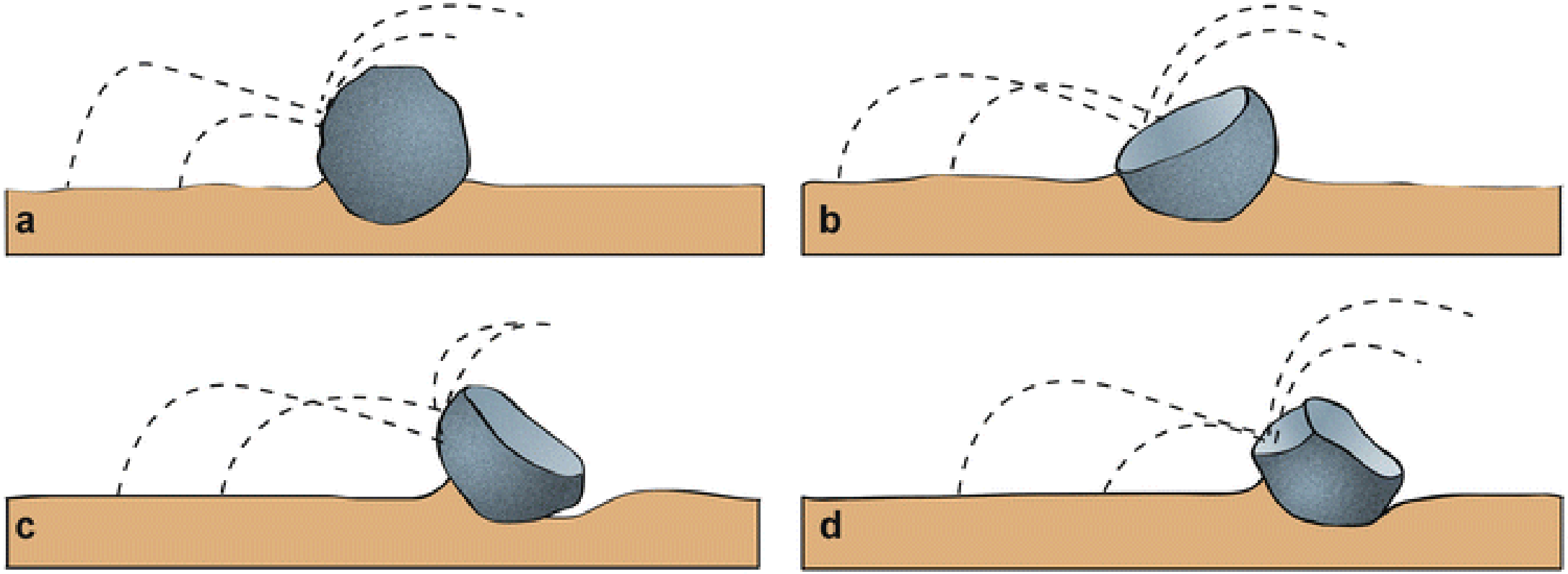

Which landform is produced by the process shown?

| | | | |
|---|---|---|---|
| A | Erg | C | Ventifact |
| B | Wadi | D | Yardang |

**Q 21** **Which river pattern fits an anticlinal (dome) structure with alternating soft and hard layers?**

**A**

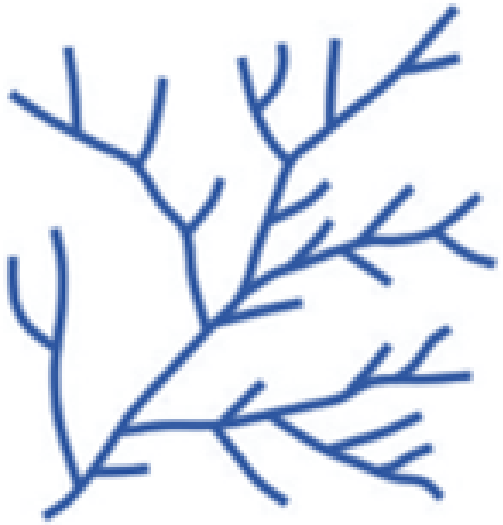

**B**

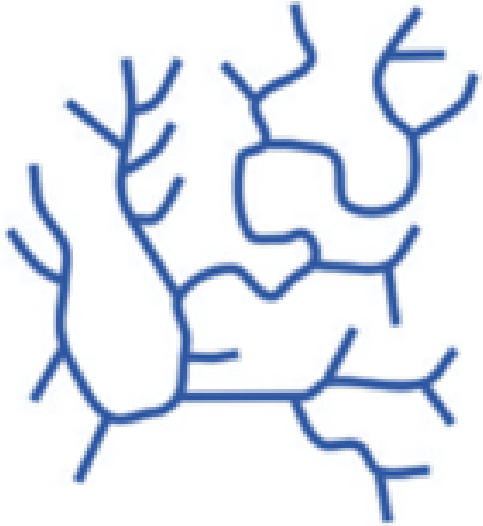

**C**

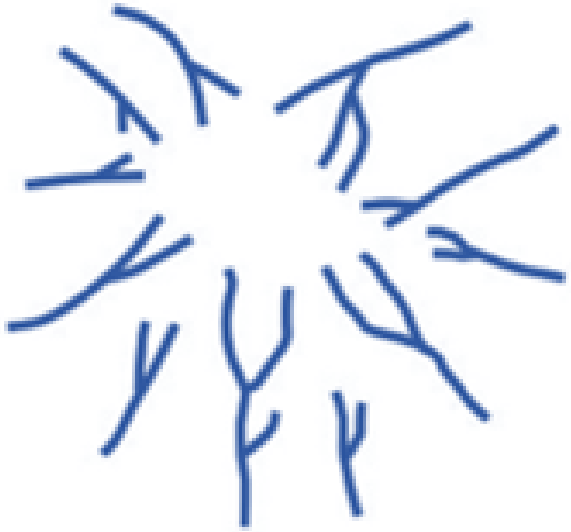

**D**

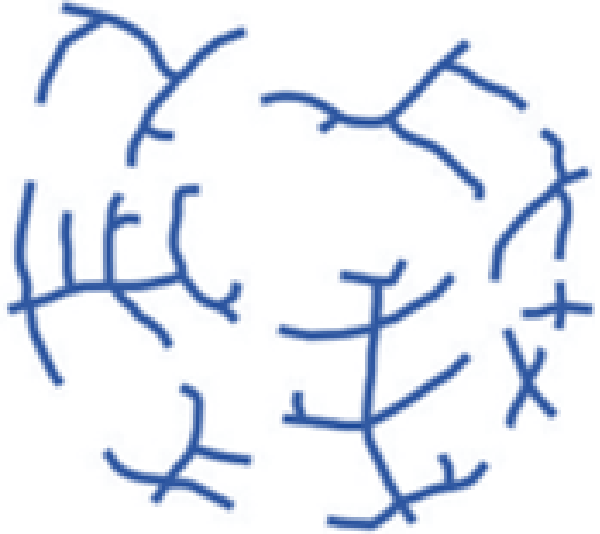

**Q 22**

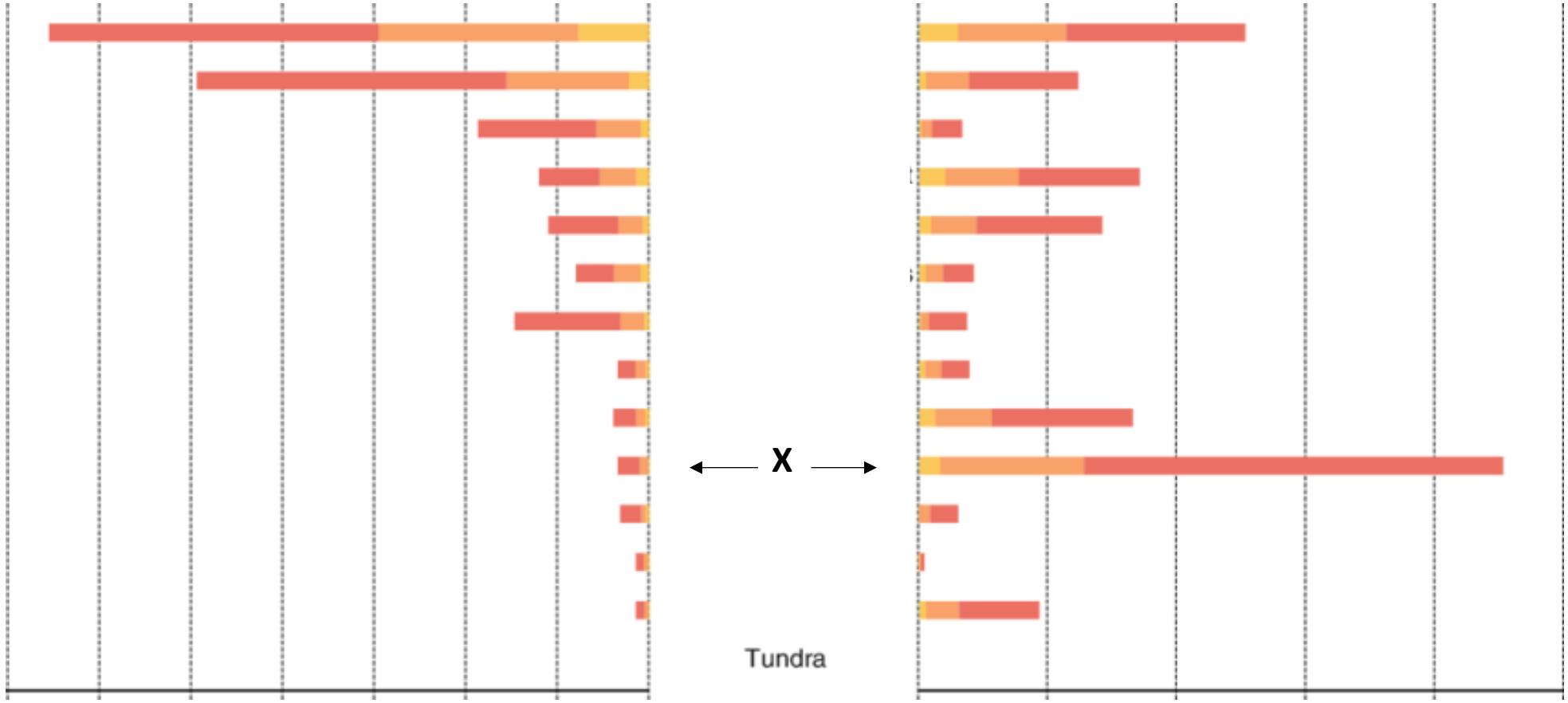

Urban population by major habitat type ( left panel ) and % of urbanisation within each major habitat type ( right panel ).

**Which landscape is marked "X"?**

| | |
|---|---|
| A | Mangroves |
| B | Taiga |
| C | Temperate broadleaf |
| D | Tropical moist forest |

## Q 23

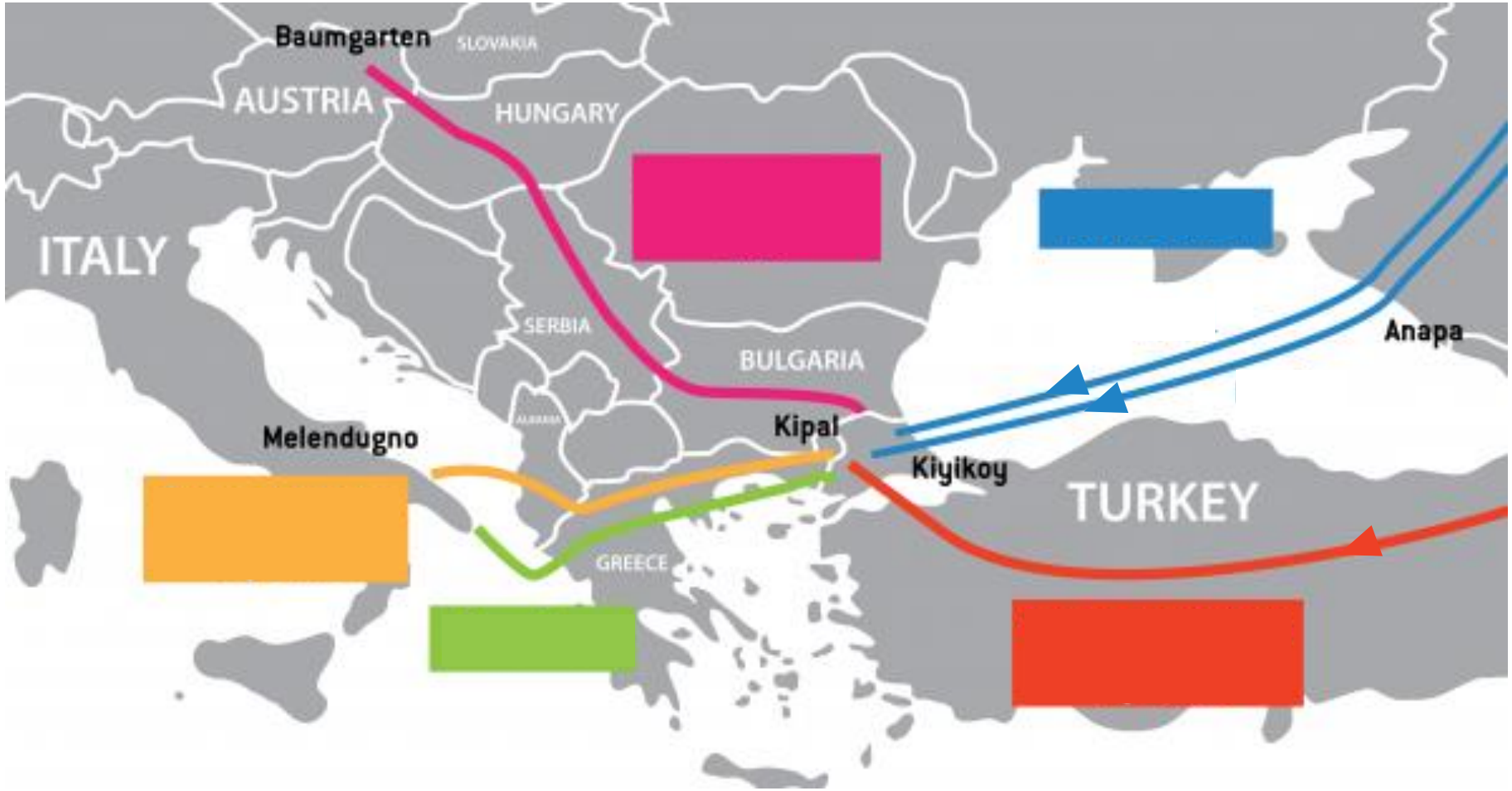

What do these lines represent?

| | | | |
|---|---|---|---|
| A | High-speed internet cables | C | Refugee corridors |
| B | Natural gas pipelines | D | Wheat transportation routes |

**Q 24**

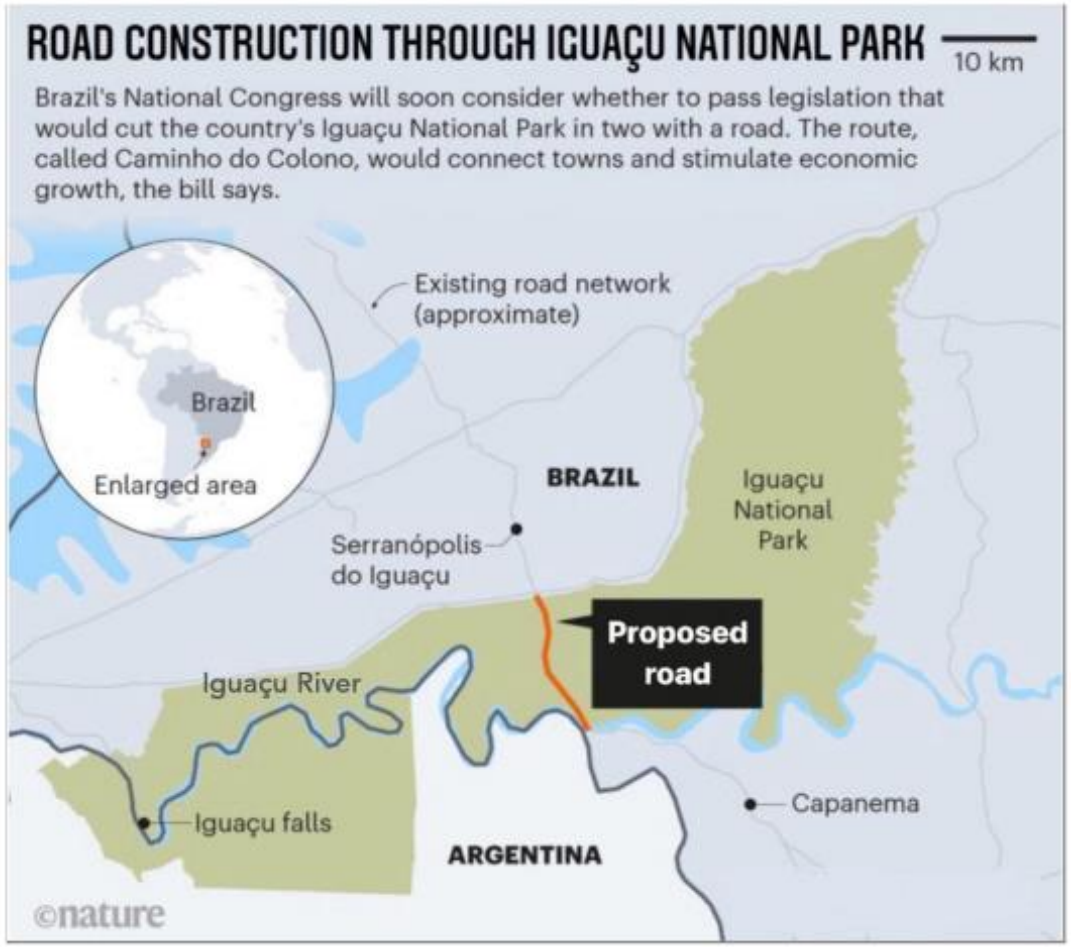

**Which of the following is NOT a directly-related environmental challenge associated with road construction in Iguaçu National Park?**

| | | | |
|---|---|---|---|
| A | Desertification | C | Loss of biodiversity |
| B | Habitat fragmentation | D | Soil erosion |

**Q 25**

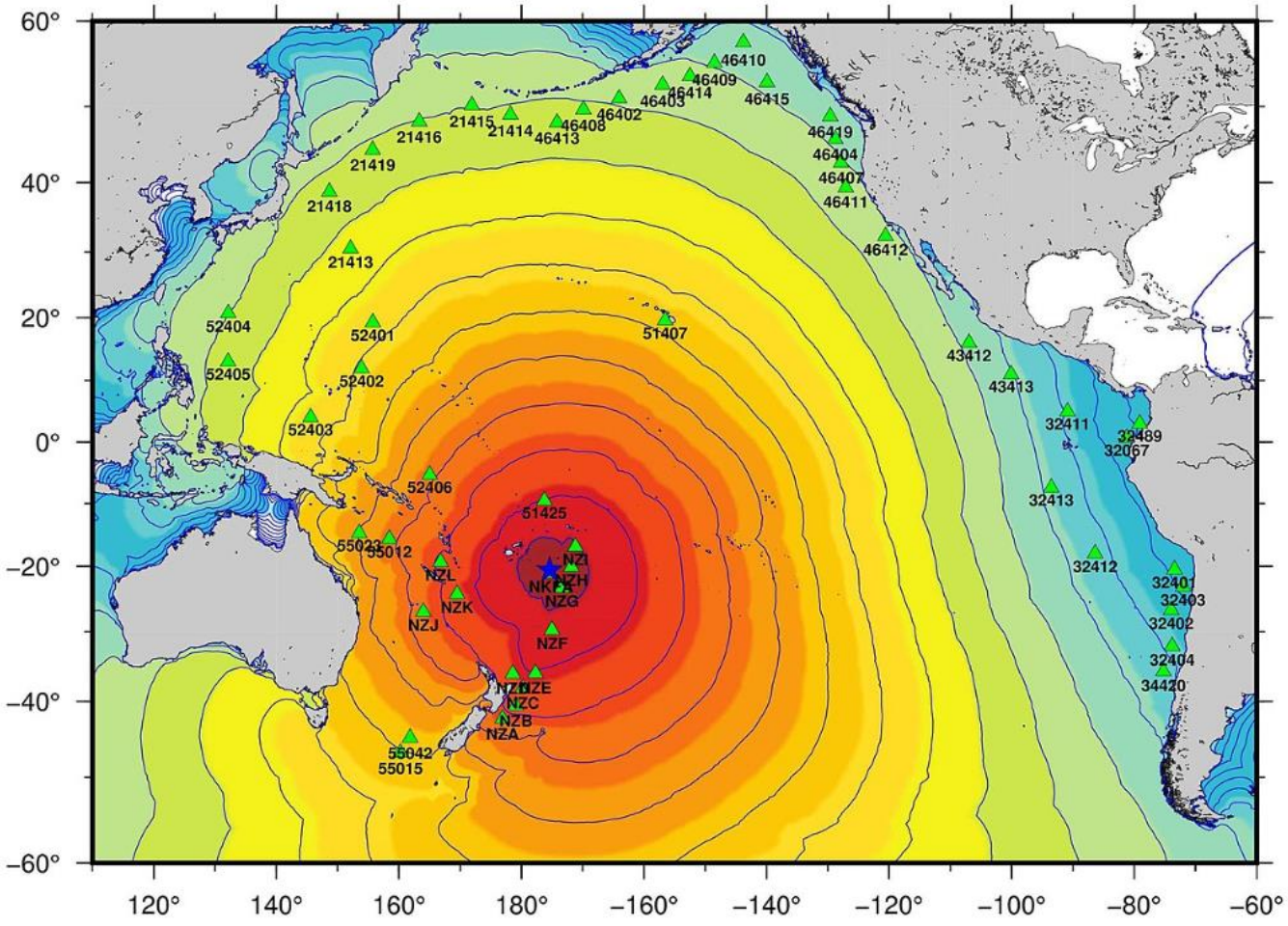

This contour map is generated from data recording a particular measurement after the 2022 Tonga eruption.

**Which of these is the measurement recorded?**

**A** Hours between eruption and atmospheric pressure fluctuation

**B** Hours between eruption and tsunami arrival

**C** Recorded volume of sound produced from shock wave

**D** Volume of ashes measured in troposphere

**Q 26**

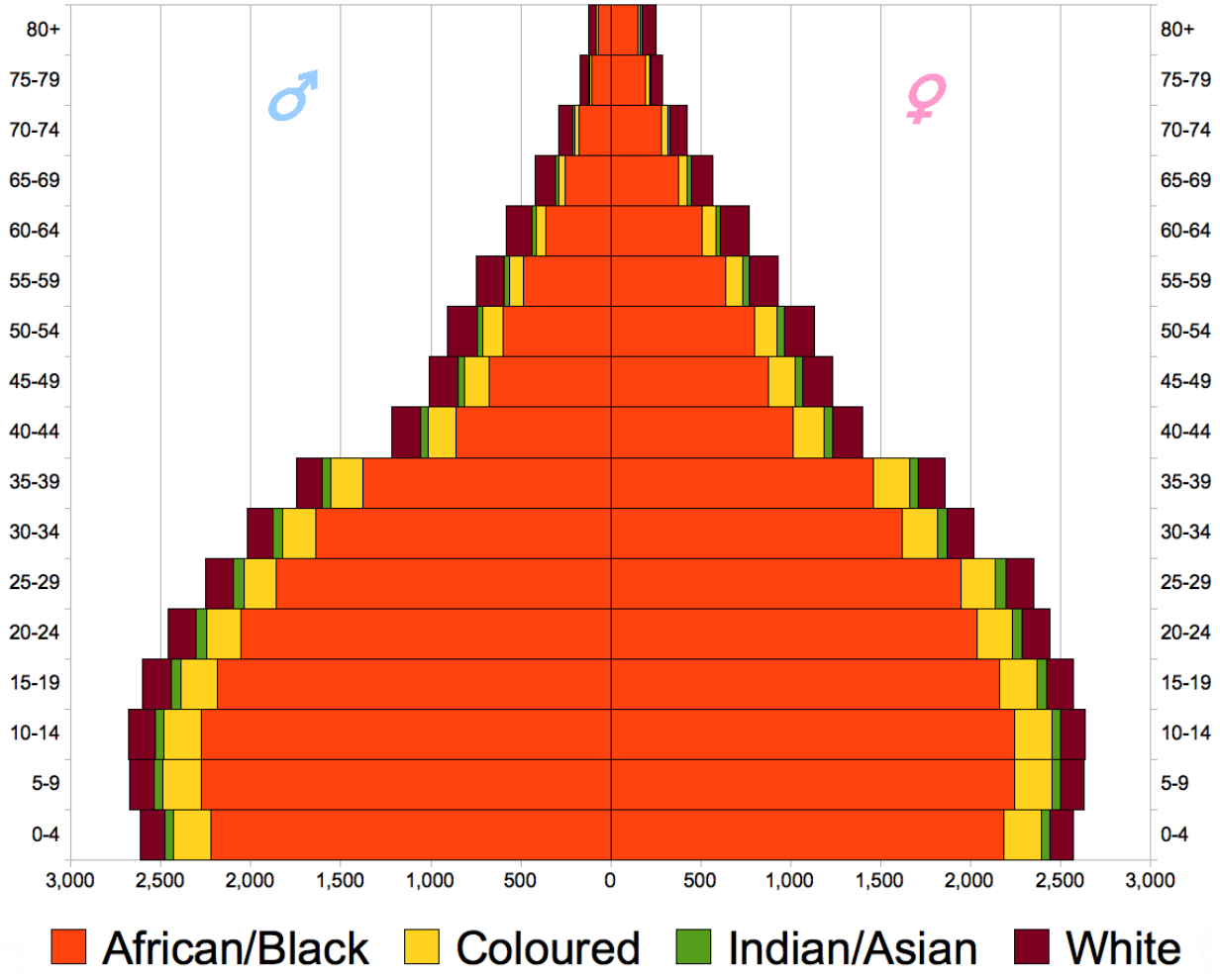

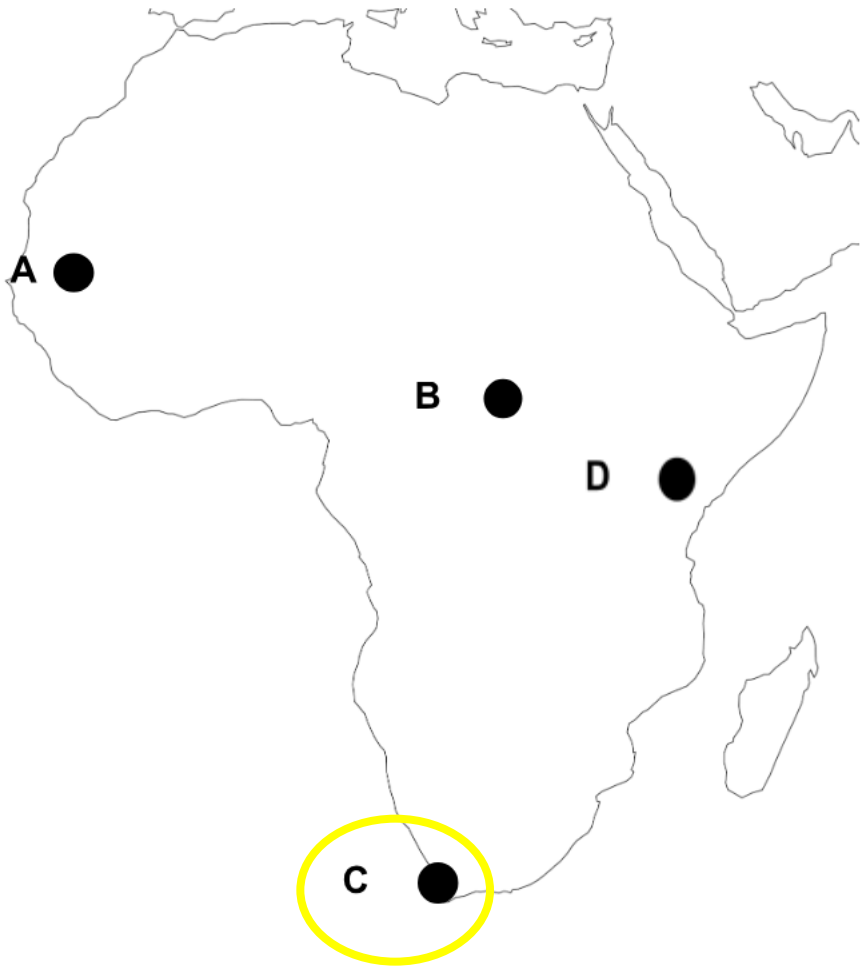

**Which point on the map is most likely to be represented by the national population pyramid shown?**

**Q 27**

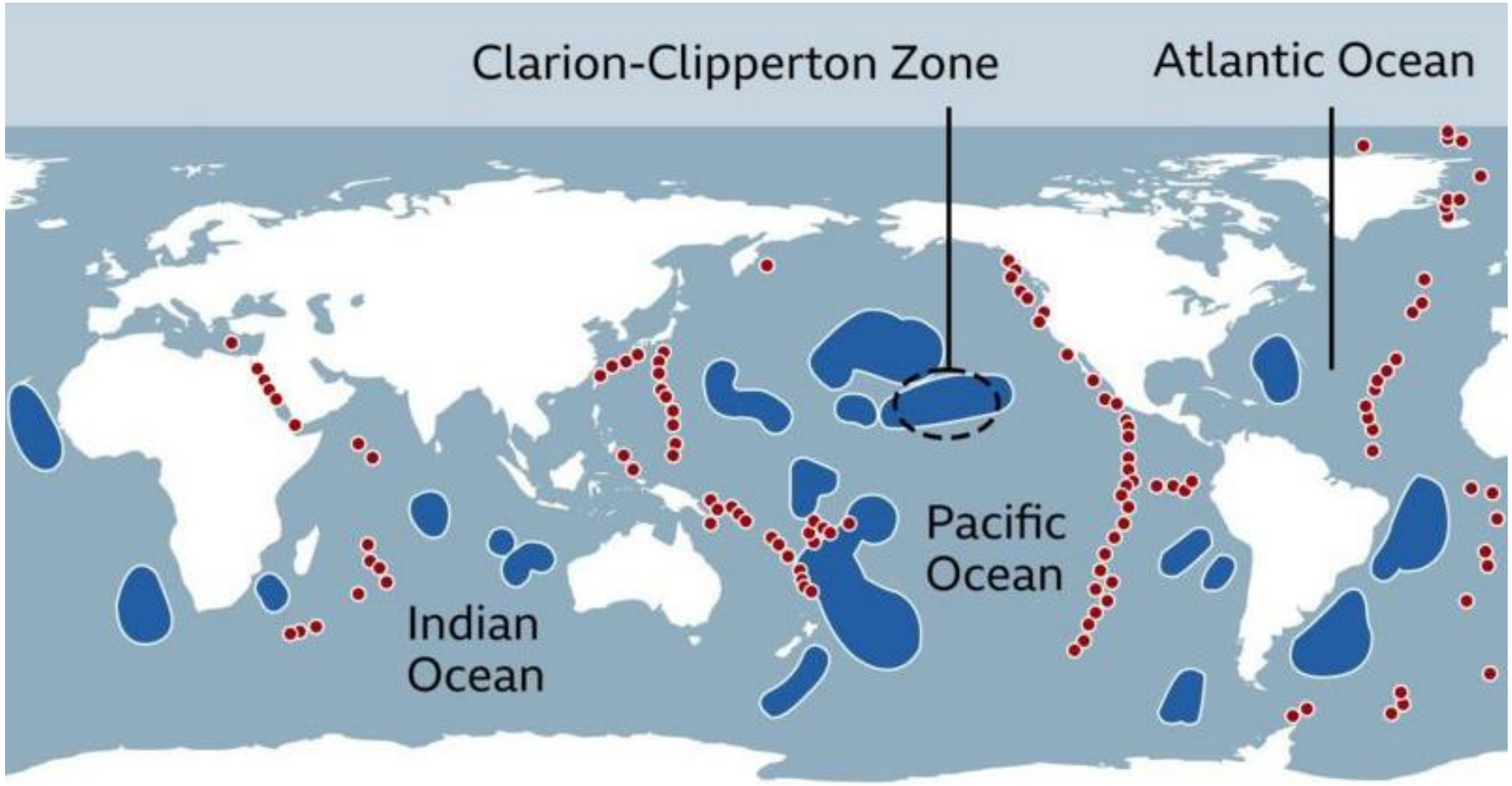

What do the blue and red areas represent on this map?

| | |
|---|---|
| A | Coral bleaching |
| B | Deep-sea metals |
| C | Marine plastic pollution |
| D | Oil platforms |

**Q 28**

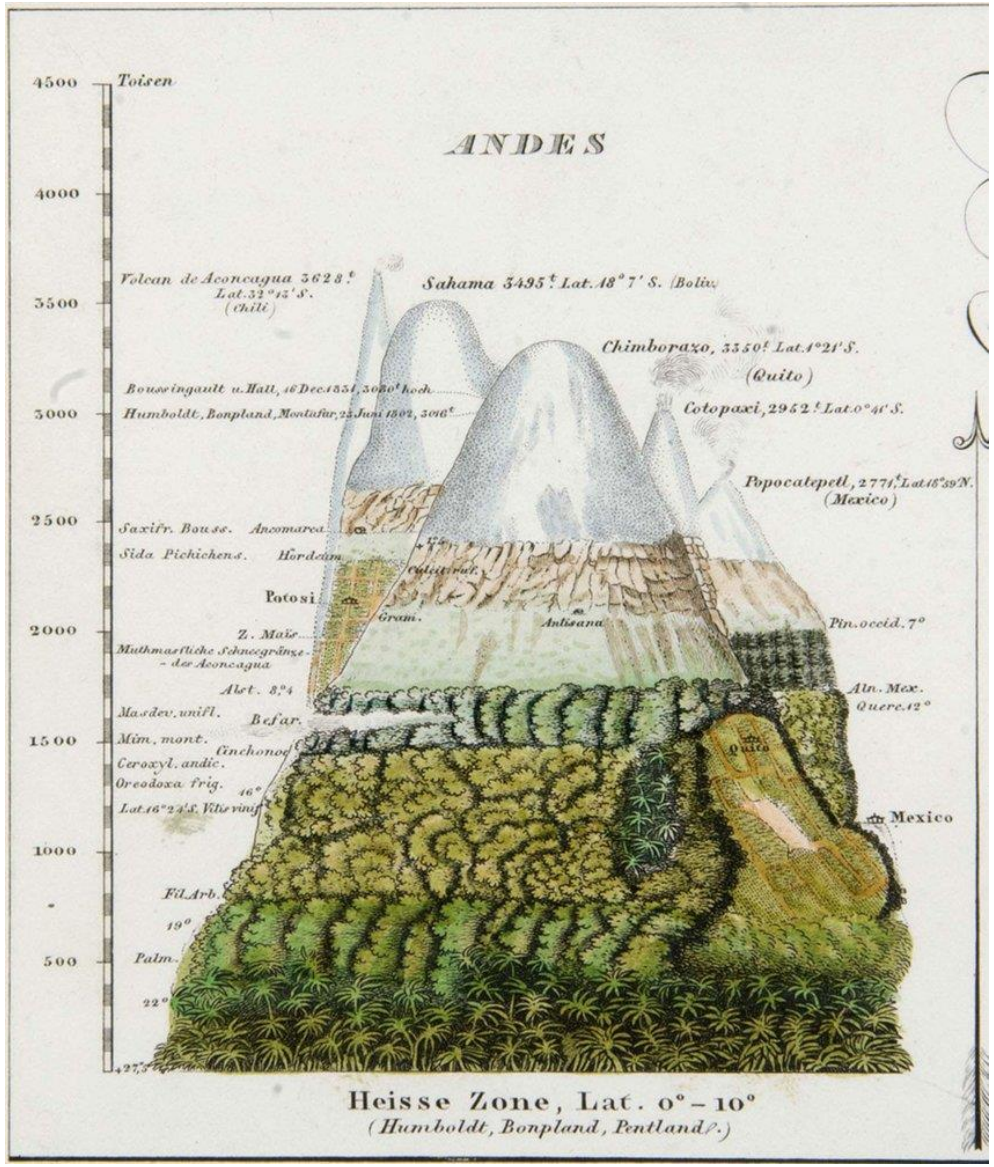

**Which Koppen climate code is <u>NOT</u> shown in this diagram made by geographer Alexander von Humboldt?**

| | |
|---|---|
| A | Af |
| B | BW |
| C | Cf |
| D | ET |

## Q 29

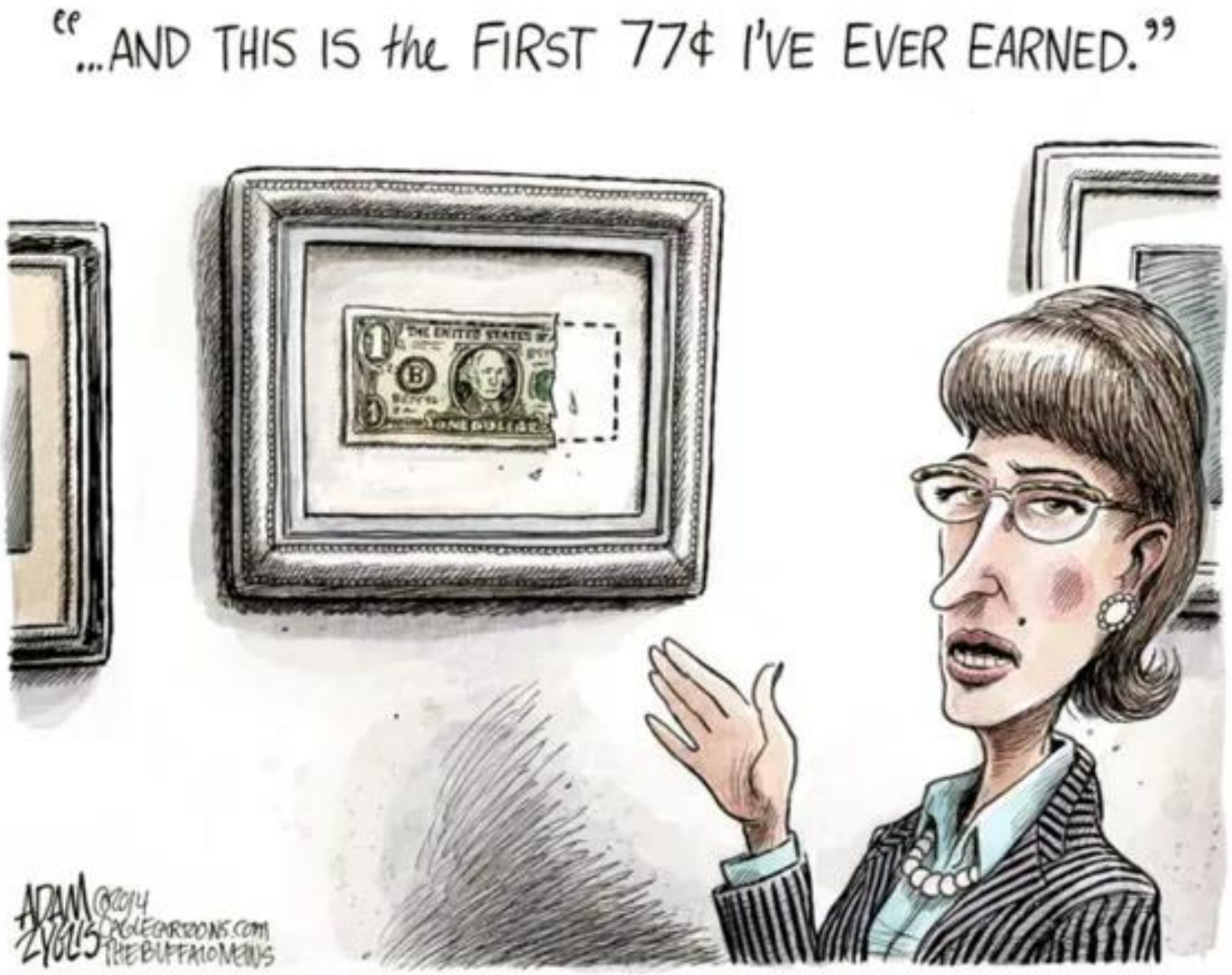

What problem does this cartoon depict?

| | |
|---|---|
| A | Dollar-dependency of the world economy |
| B | Gender inequality |
| C | Inflation |
| D | Money laundering |

# Q 30

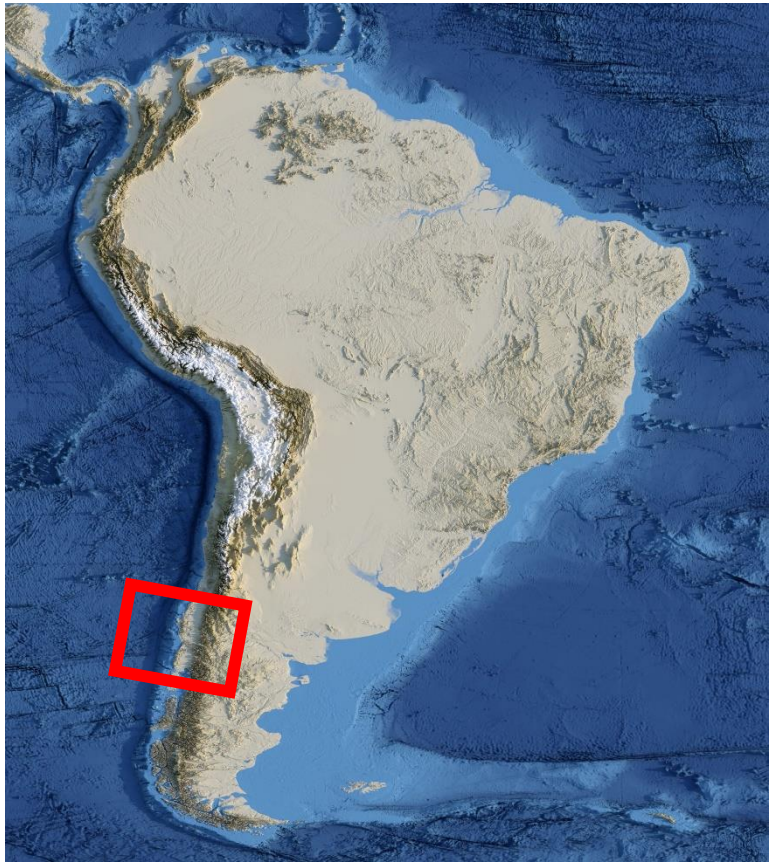

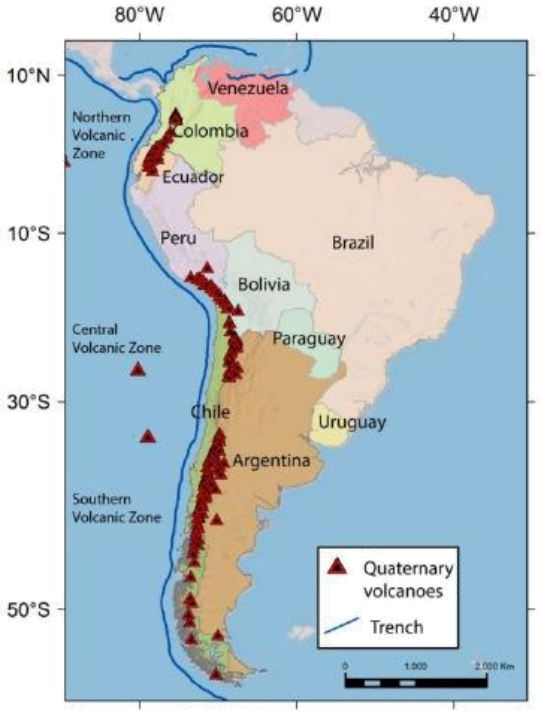

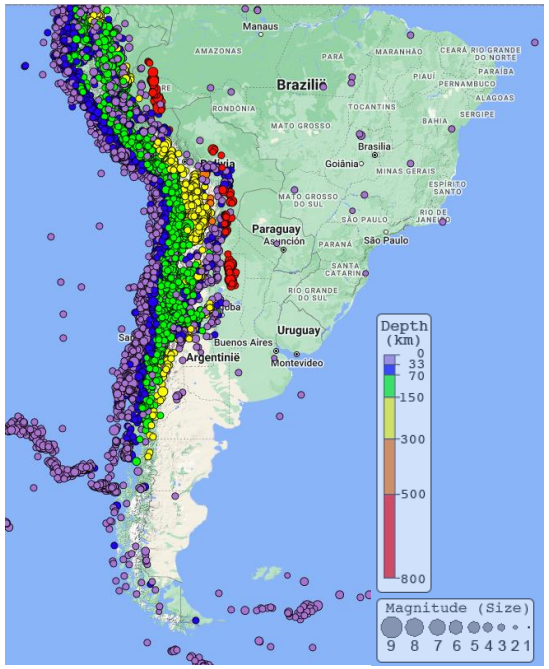

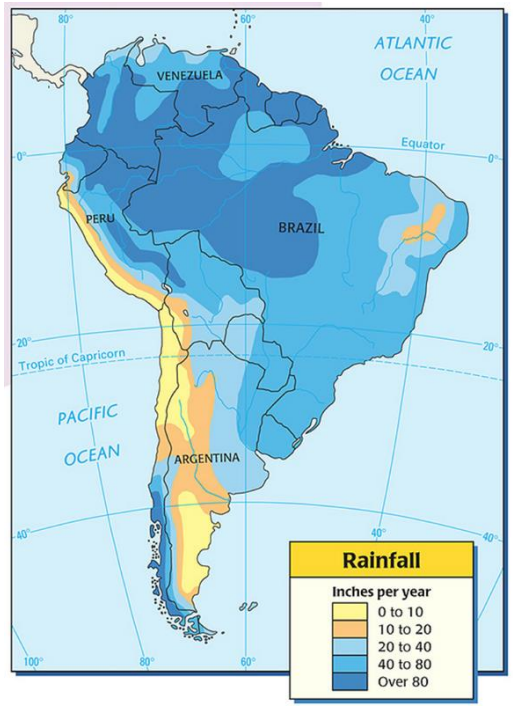

What best explains the relative shallow trench in the red rectangular area?

| | |
|---|---|
| A | Flat subduction |
| B | Slab pull |
| C | Sedimentation |
| D | Submarine volcanism |

**Q 31**

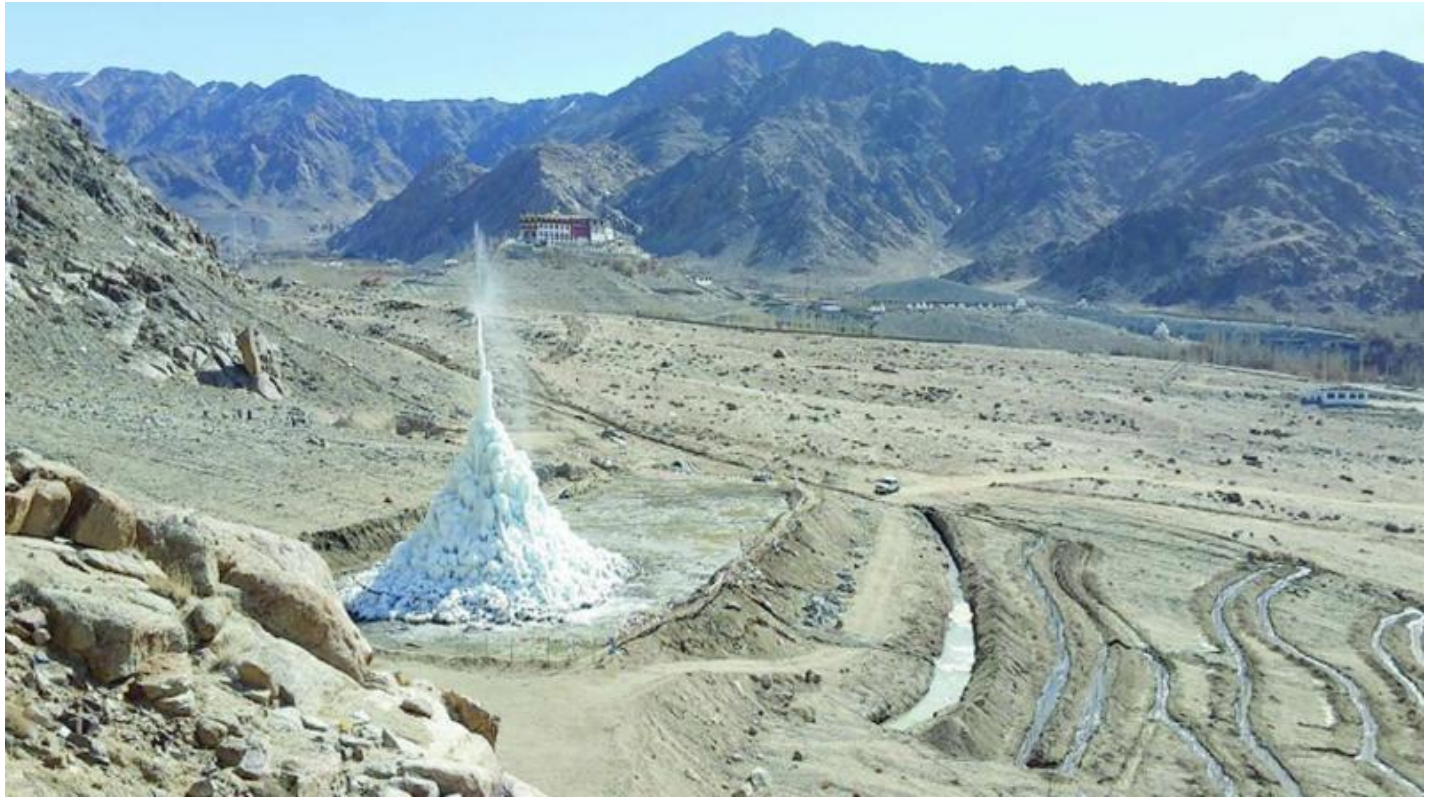

Man-made white pyramids like the one shown in the image, are found in the high altitude desert region of Ladakh (India). They are known locally as 'Stupas'.

**From which of the following materials are they made?**

| | |
|---|---|
| A | Chalk |
| B | Ice |
| C | Mining waste |
| D | Salt |

## Q 32

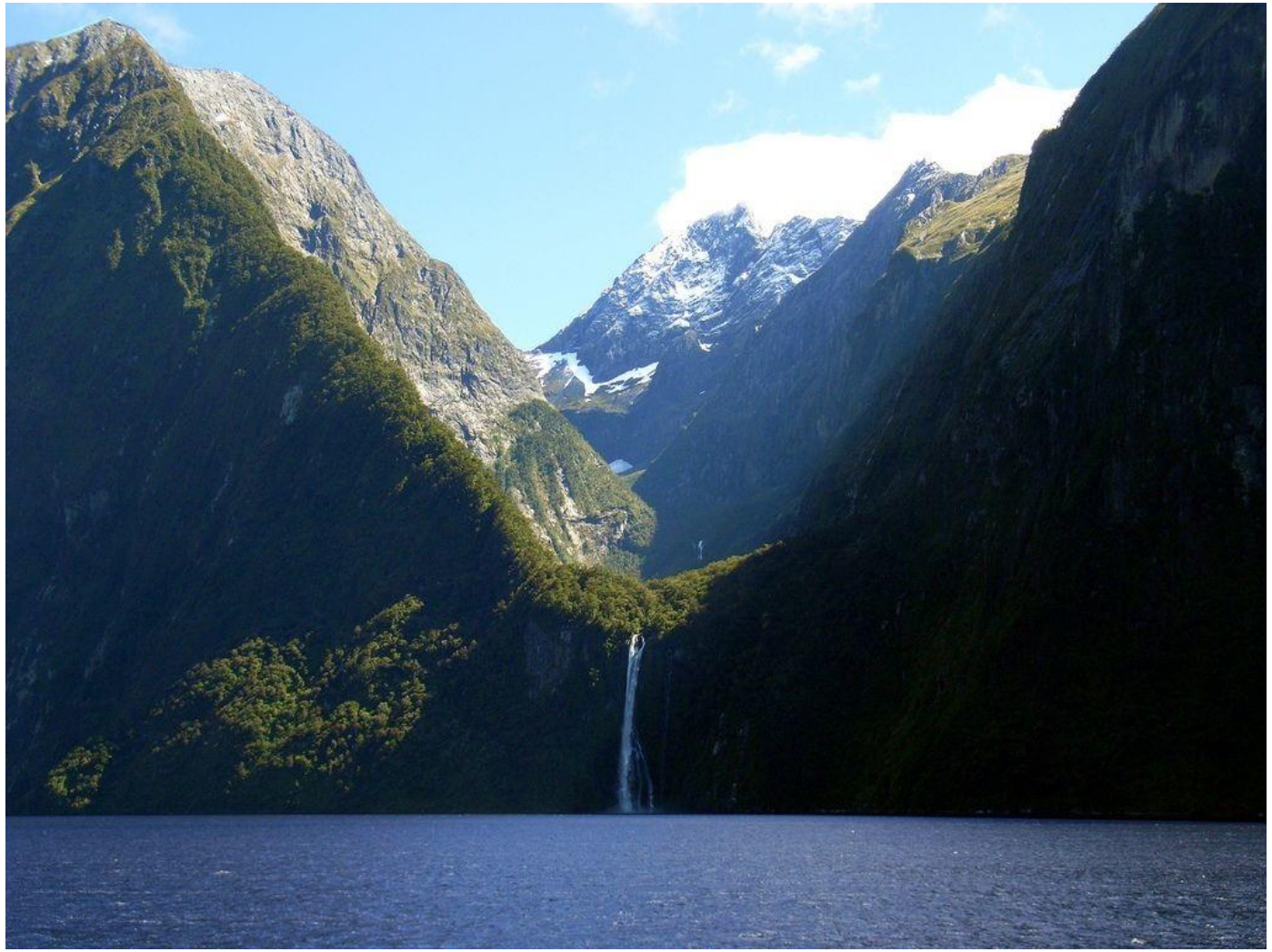

This physical landscape was mainly created by:

**A** A river flowing over different types of rocks resulting in differential erosion.

**B** A river flowing into a volcanic caldera.

**C** An abandoned mine used for construction material.

**D** Tributary glaciers merging with a larger (main) glacier

**Q 33**

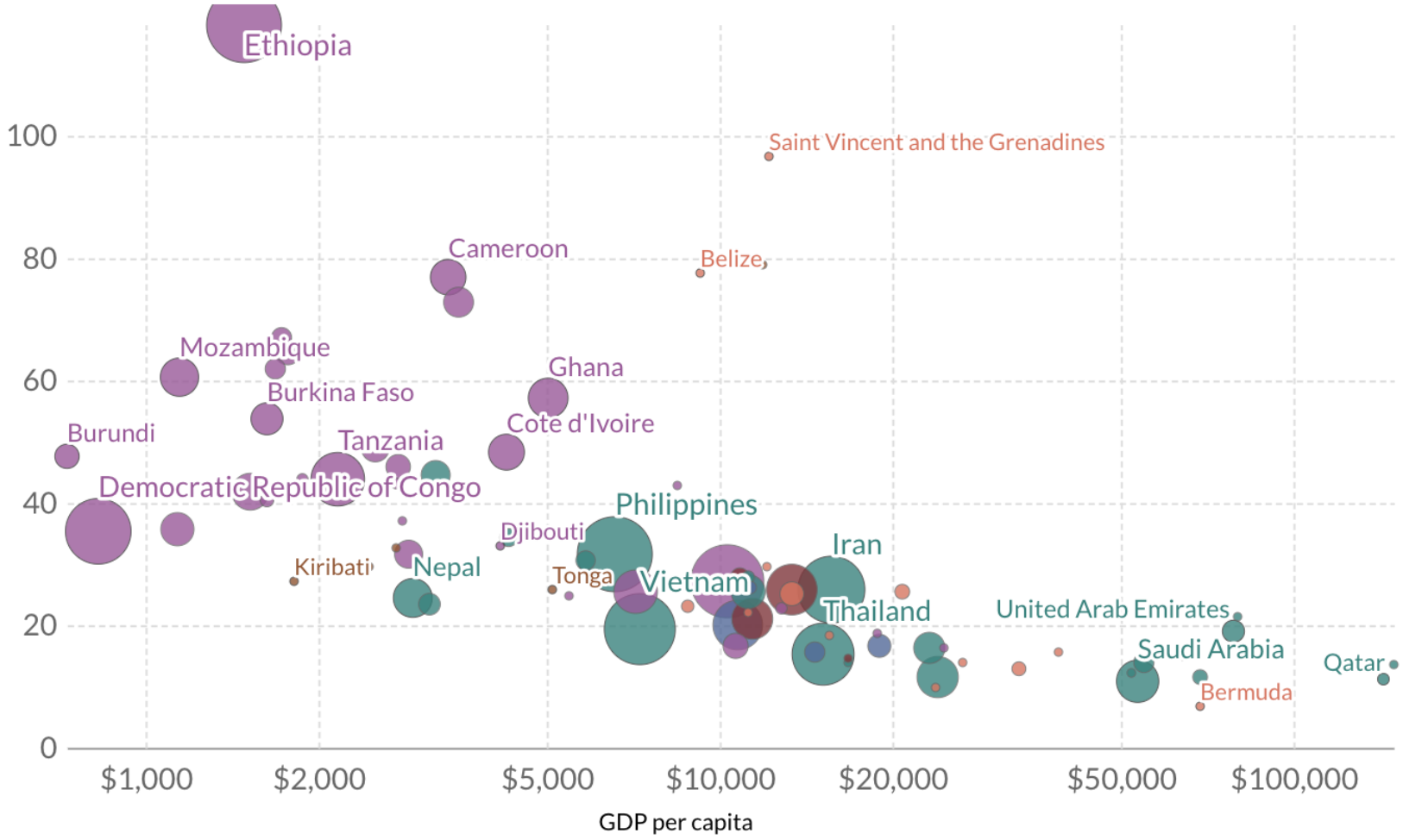

**Which of the following is the correct label for the y-axis of the graph below?**

**A** Share of domestic cereal supply allocated to human consumption

**B** Prevalence of malnutrition

**C** Pupil/qualified teacher ratio in primary education

**D** Under-5 mortality rate

## Q 34

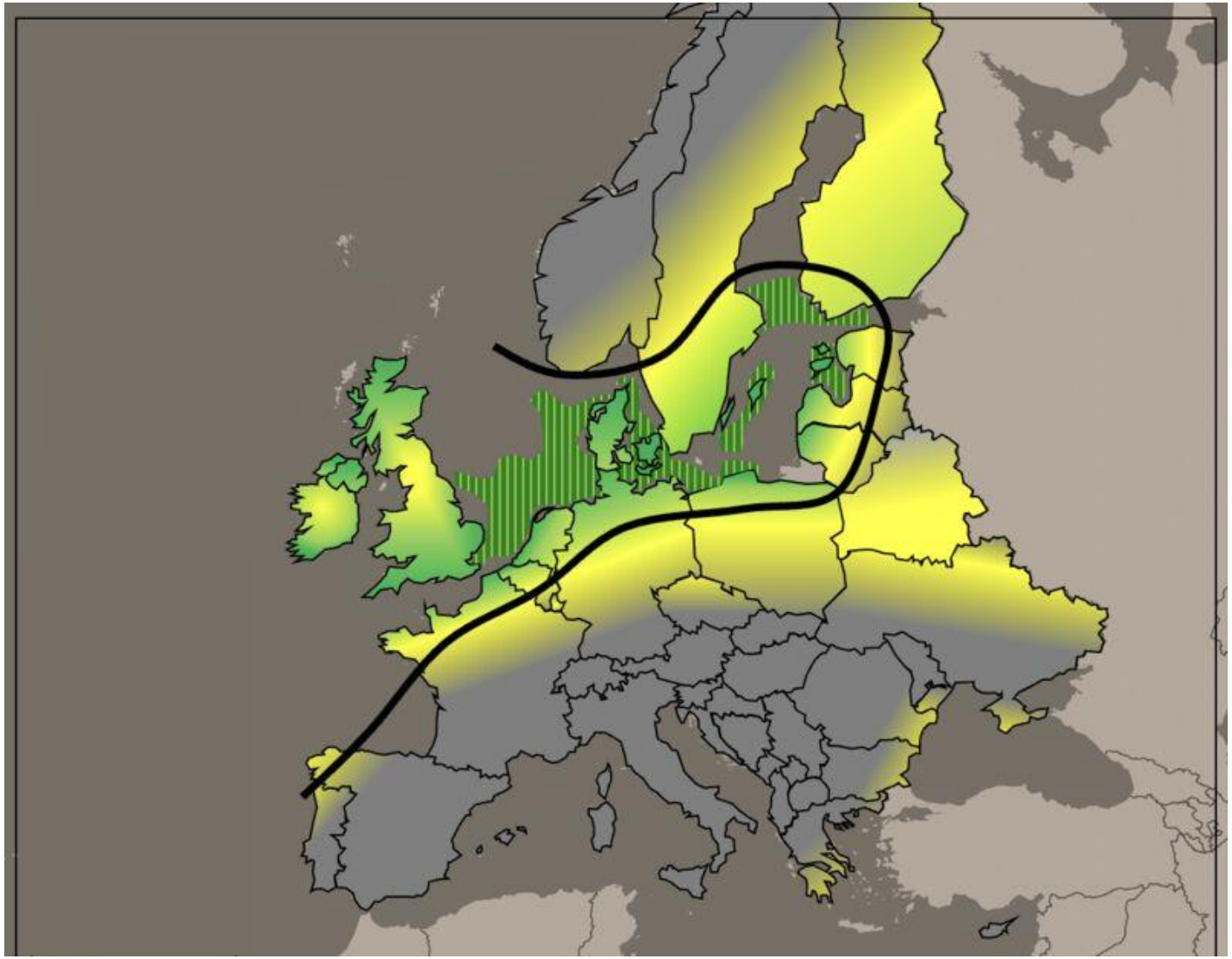

What is shown on this map?

| | |
|---|---|
| A | Floating solar panels potential |
| B | Hydrogen energy potential |
| C | Tidal energy potential |
| D | Wind power potential |

**Q 35**

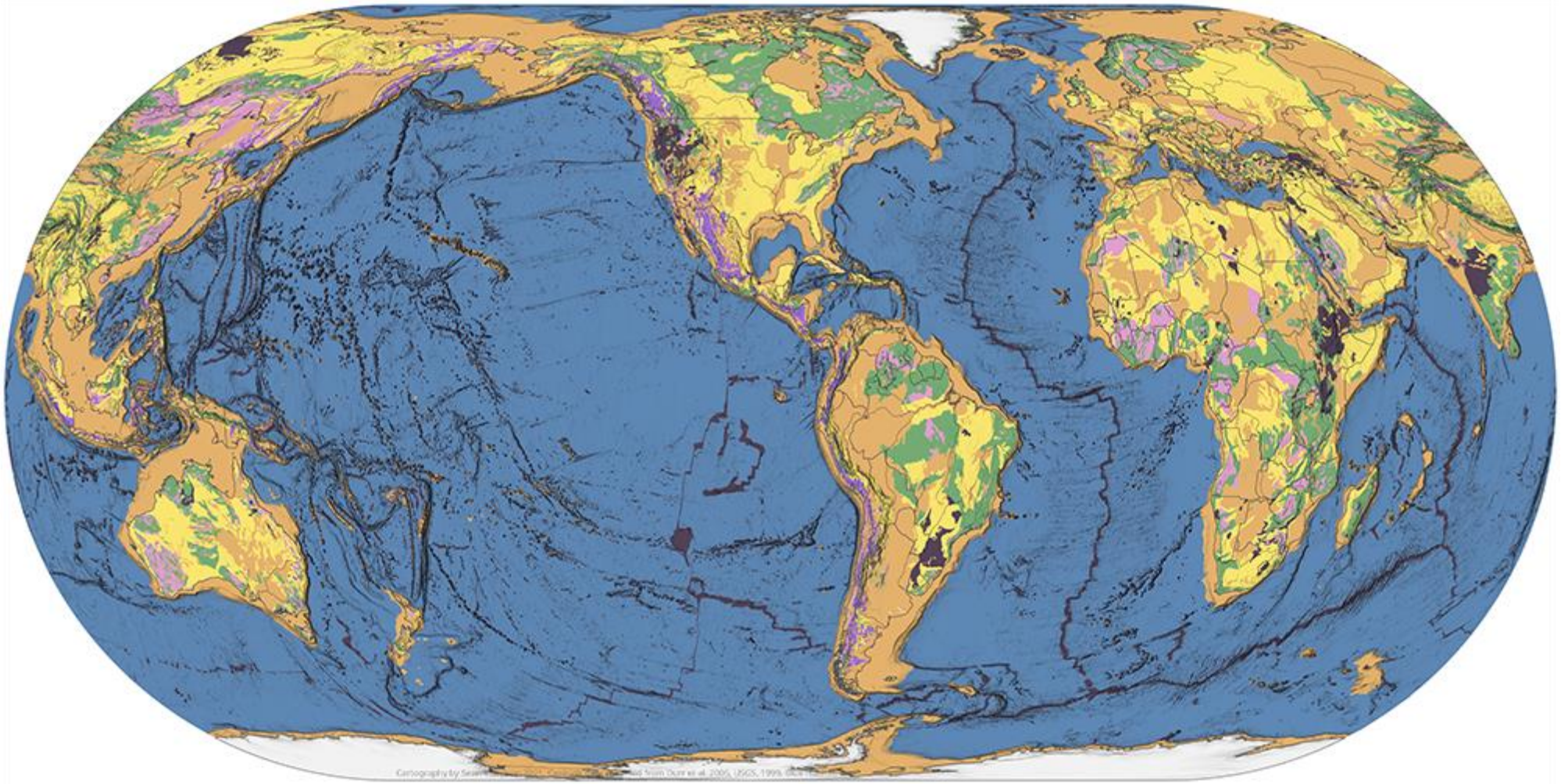

The following world map shows the distribution of…

| | | | |
|---|---|---|---|
| A | Agricultural productivity | C | Rock types |
| B | Natural biomes | D | Soil types |

**Q 36**

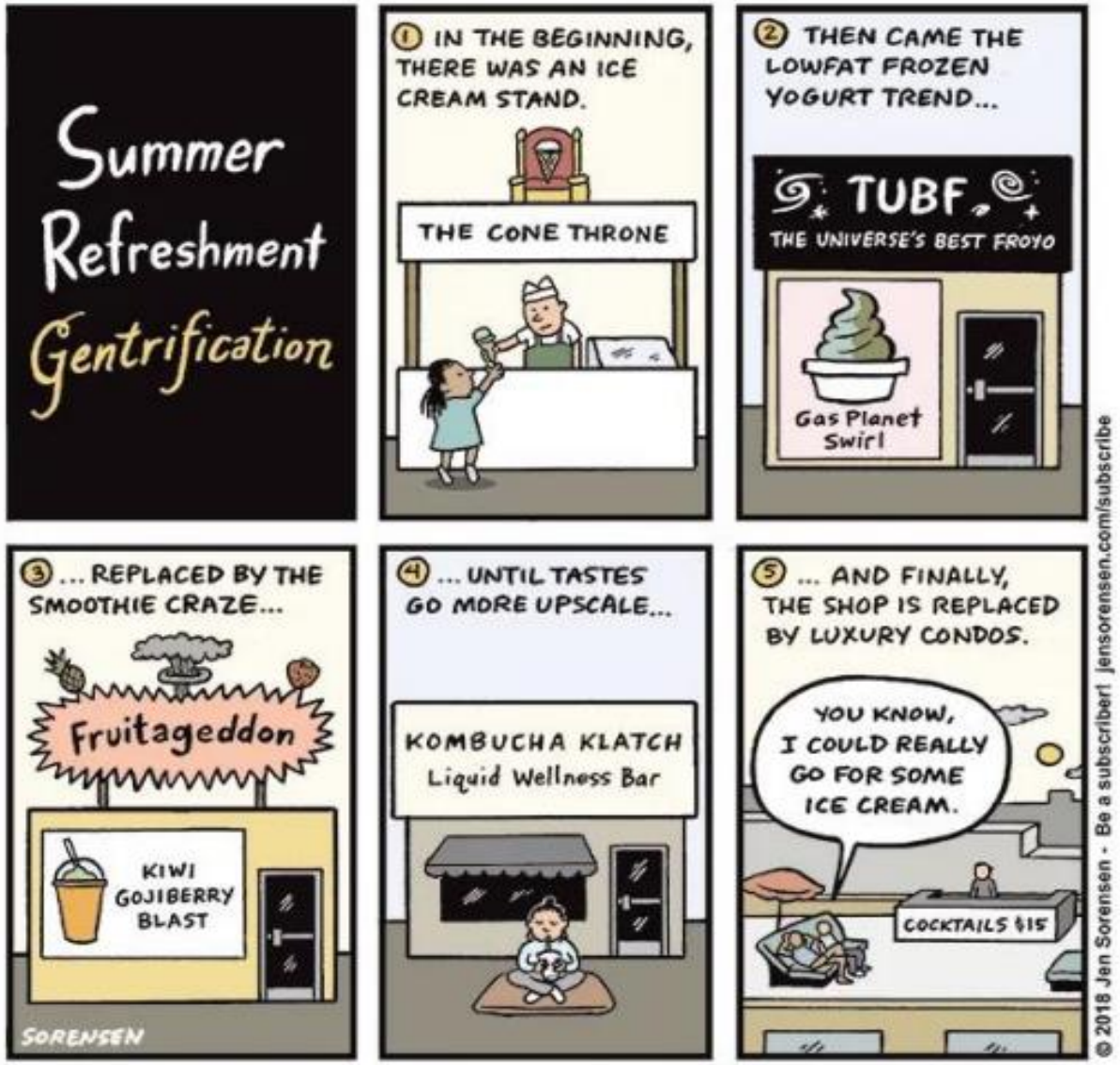

Which of the following is <u>NOT</u> an outcome of gentrification affecting the urban poor?

**A** New middle-class residents will make daily goods and services less affordable for poorer residents.

**B** Higher income newcomers raise rental costs, displacing original residents.

**C** More businesses boost the local economy and improve employment opportunities.

**D** Upscale food establishments increase food variety and accessibility for the urban poor.

## Q 37

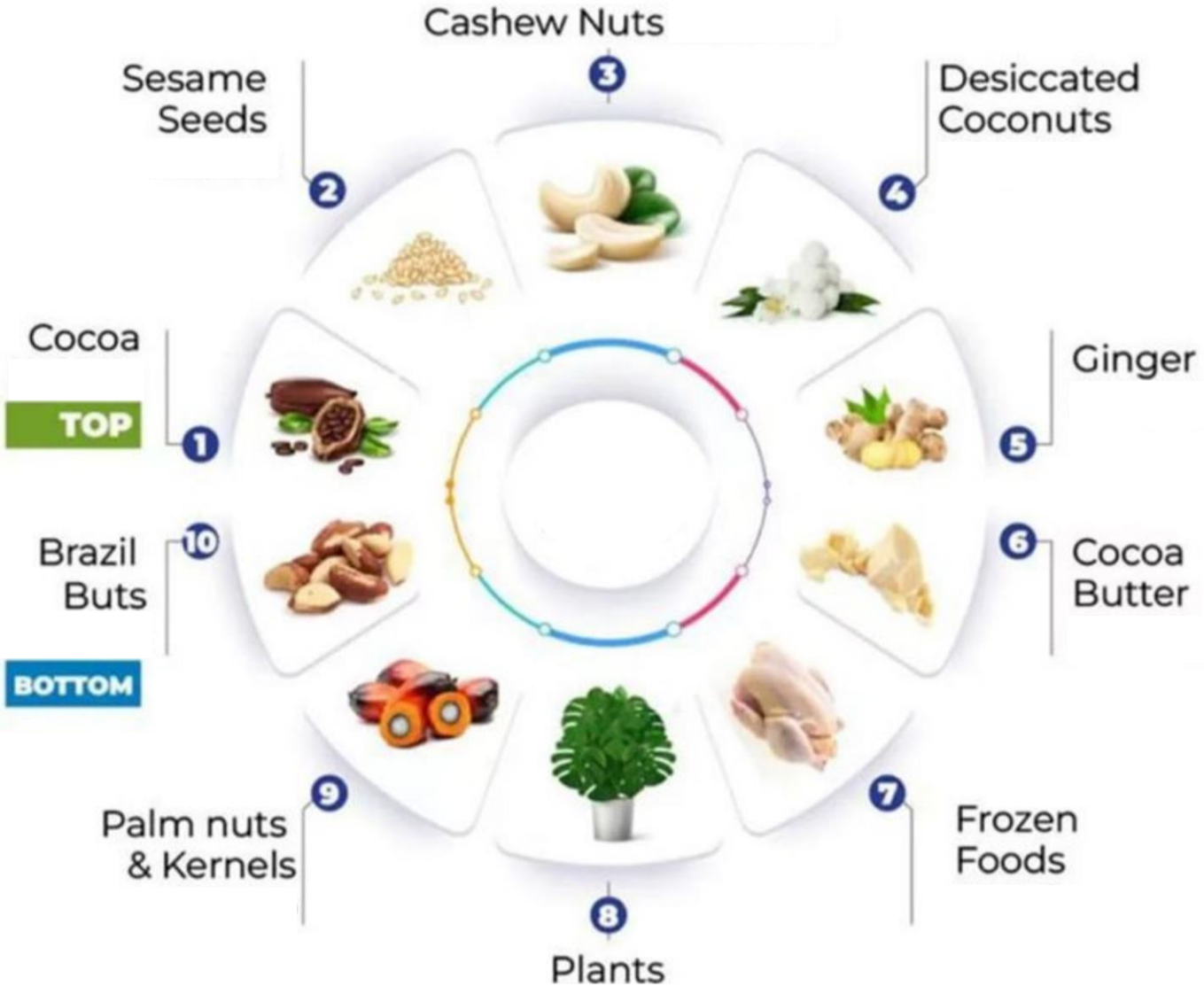

Which country exported these agricultural goods?

| | |
|---|---|
| A | Chad |
| B | Egypt |
| C | Morocco |
| D | Nigeria |

# Q 38

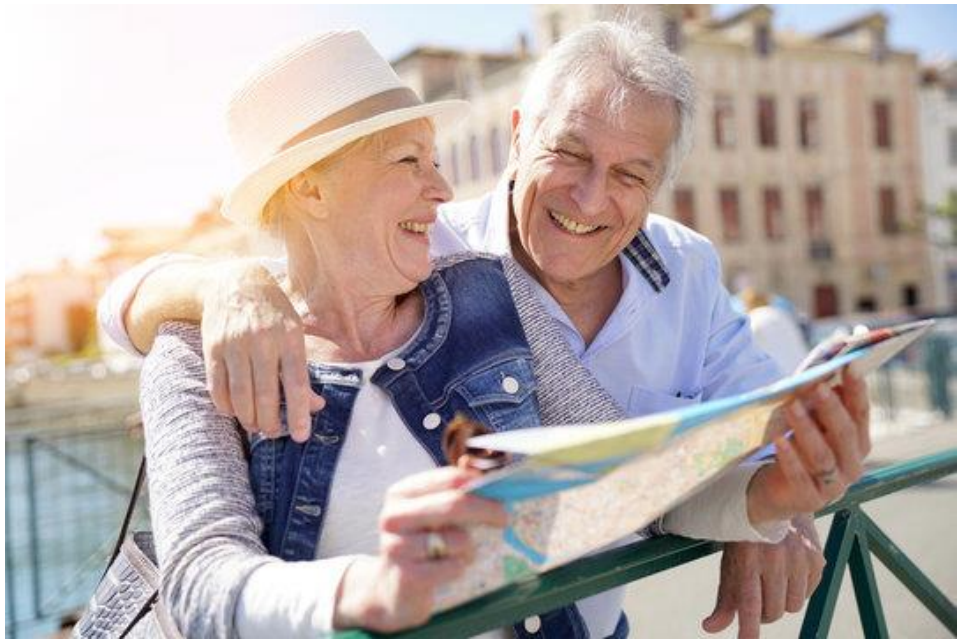

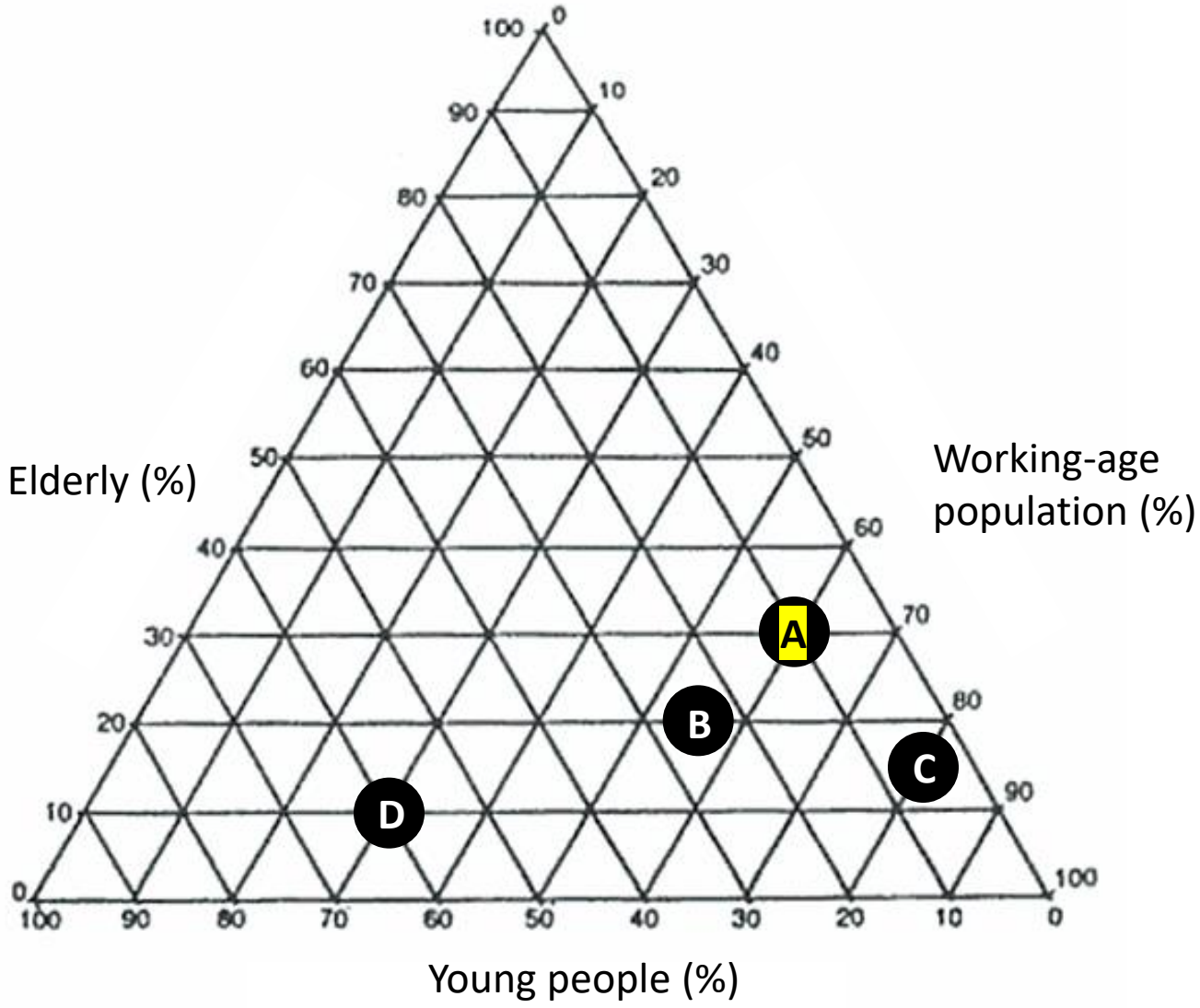

Which country's population has the highest potential for 'Silver tourism'?

**Q 39**

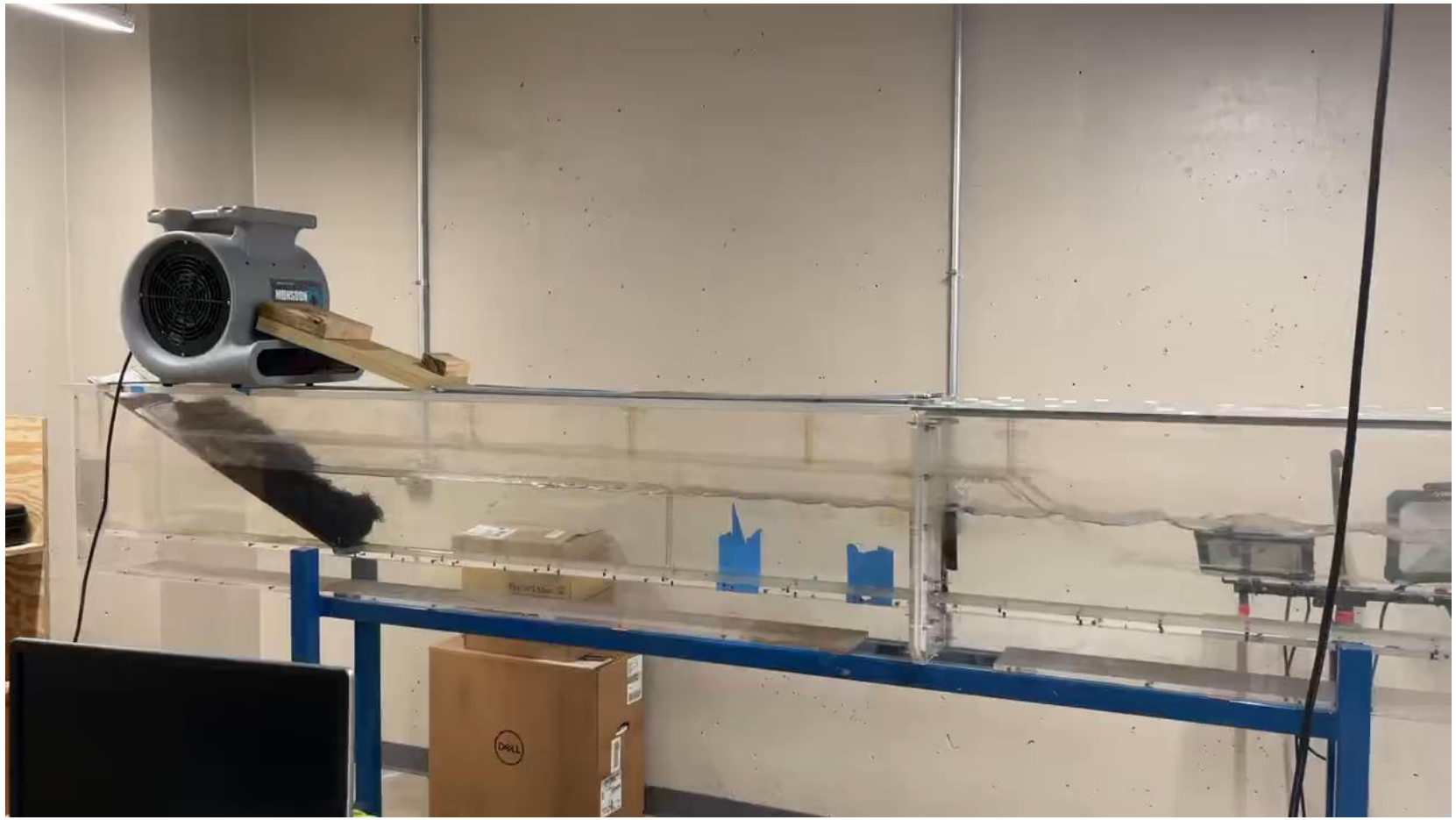

This laboratory experiment shows the effect of _____ on wave height?

| | |
|---|---|
| A | Wind turbulance |
| B | Wind duration |
| C | Wind fetch |
| D | Wind speed |

# Q 40 Which map shows the urban heat island effect for Dublin, Ireland?

A

B

C

D

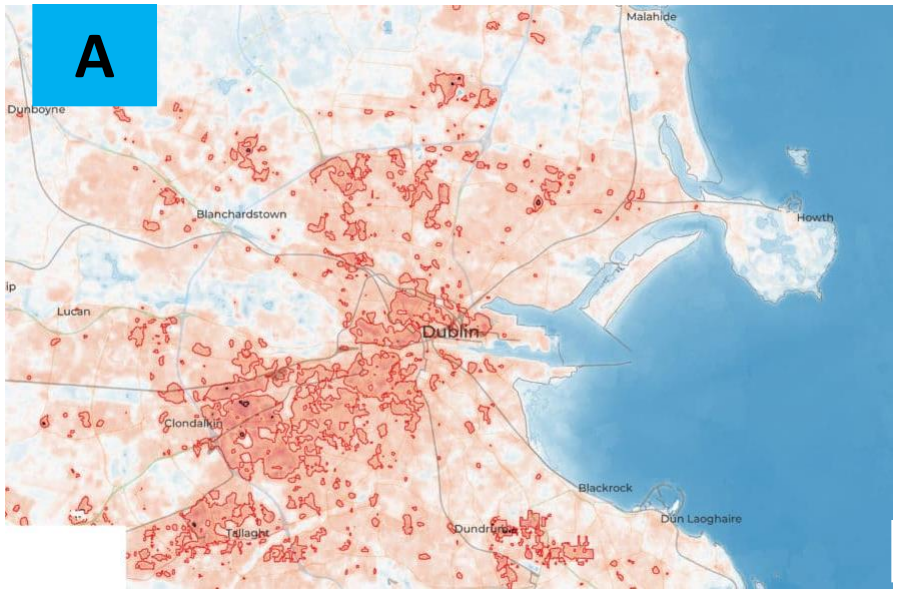


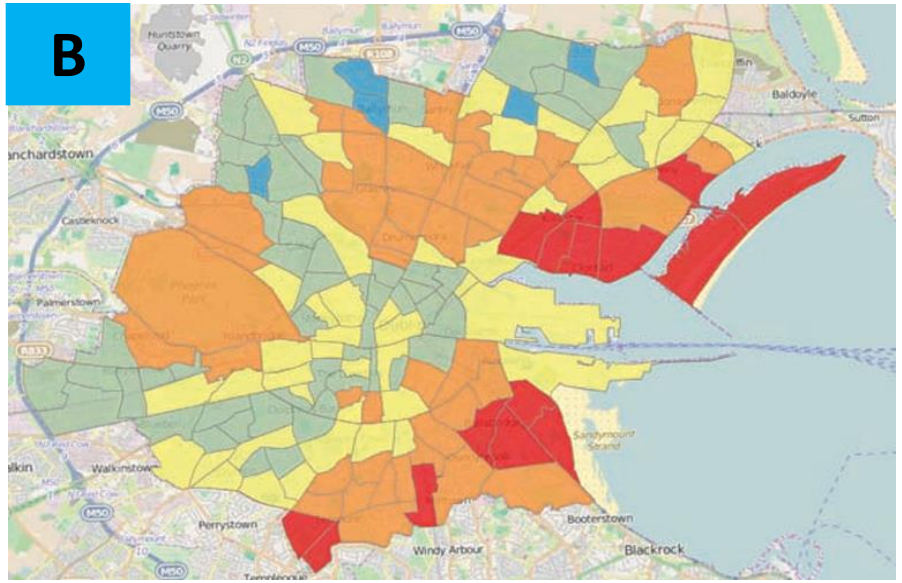


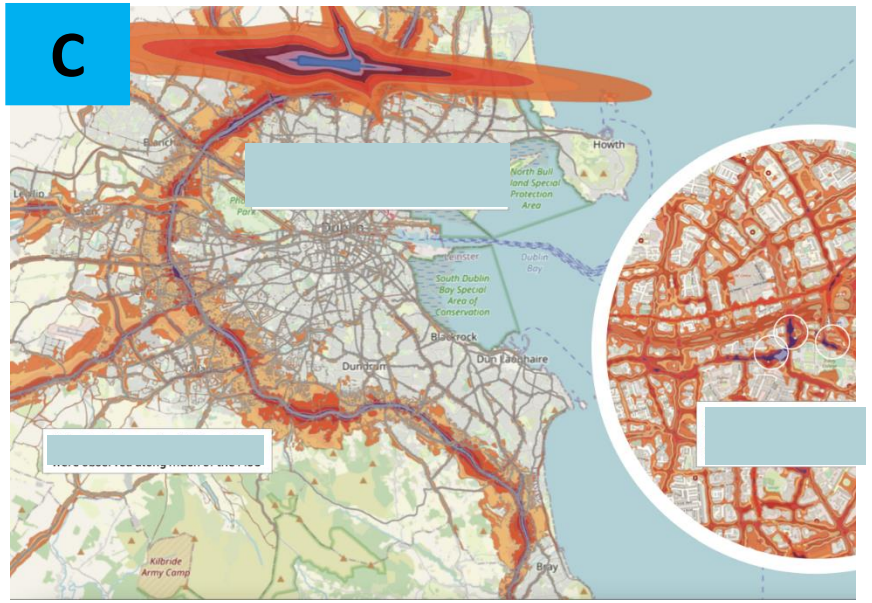


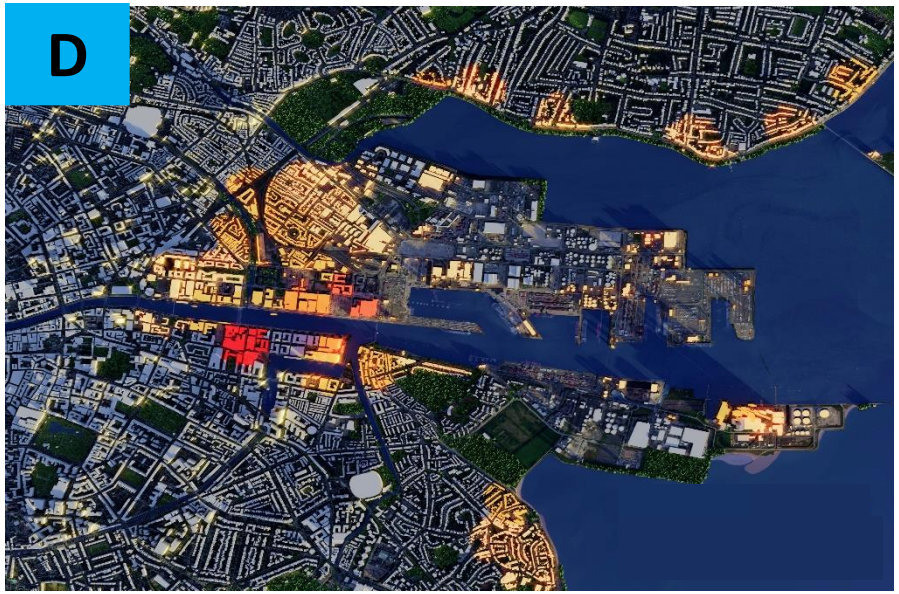

# The last slide

- You have reached **the last slide** of the Multimedia Test.

- Click on the arrow (↑ ←) to go back to the previous page(s) if you want to check your answers.

- **For fast navigation:**

  Click here to go back to question 1
  Click here to go back to question 10
  Click here to go back to question 20
  Click here to go back to question 30

- **Wait silently until the time is over.**
  **DO NOT CLICK ON THE ESCAPE BUTTON, AS THAT ENDS THE PRESENTATION.**

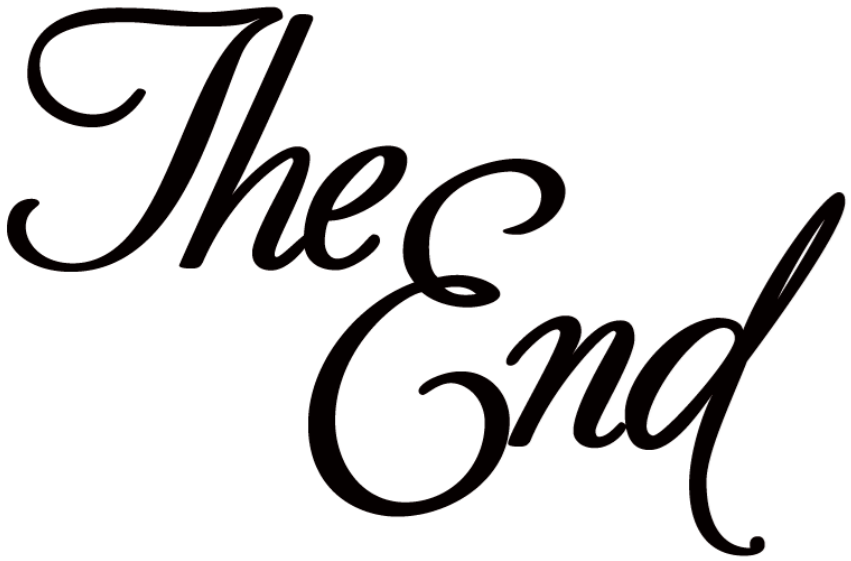