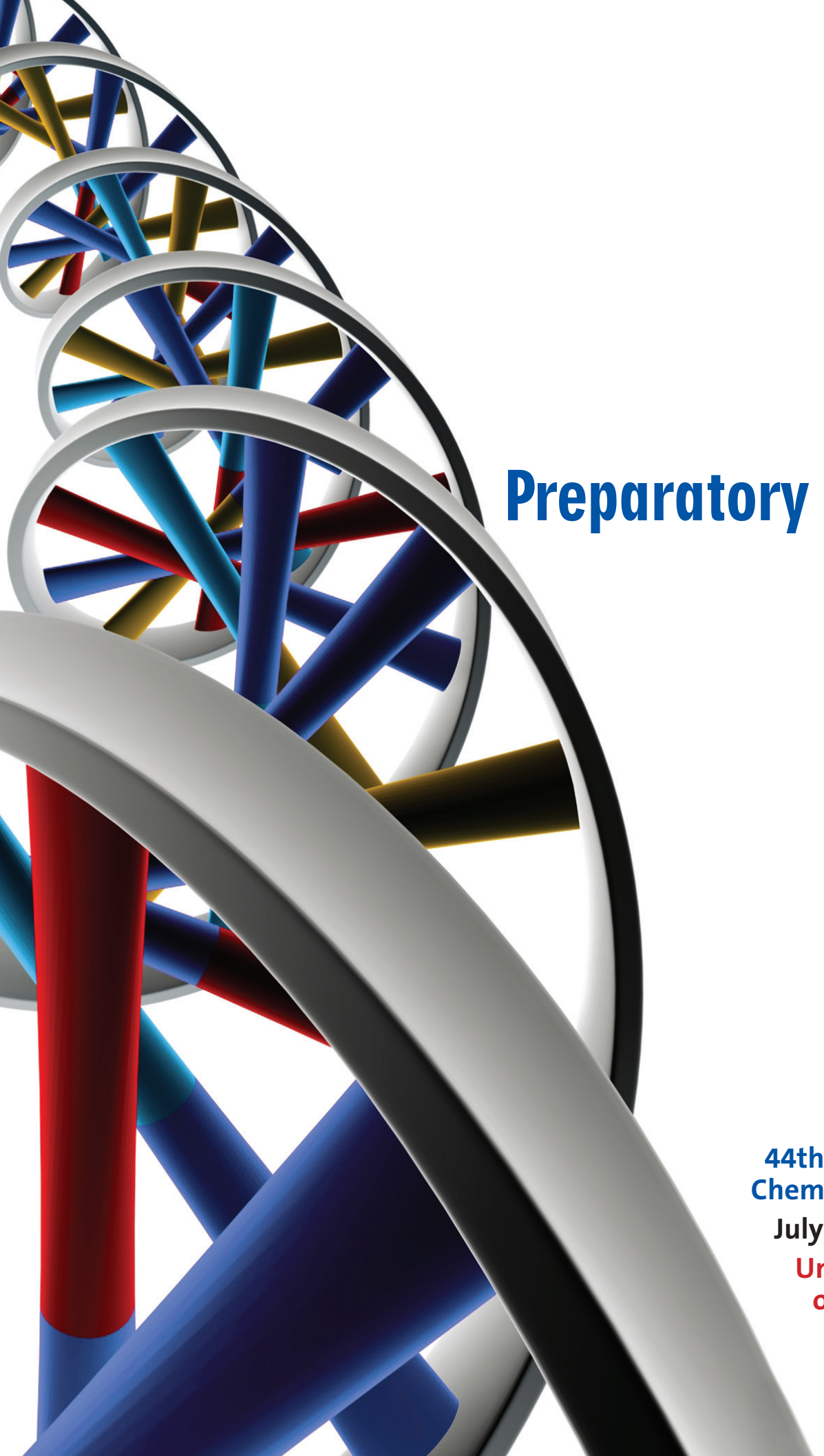

Washington, D.C. • USA

IChO 44

2012 International Chemistry Olympiad

Preparatory Problems

44th International Chemistry Olympiad

July 21–30, 2012

United States of America

Preparatory Problems with Working Solutions

44th International Chemistry Olympiad

Co-Editors: Michael P. Doyle and Andrei N. Vedernikov

Department of Chemistry and Biochemistry
University of Maryland at College Park

Tel: 001 301 405 1788; Fax: 001 301 314 2779

Email: icho2012@umd.edu

November 2011

Published 2011 American Chemical Society
All rights reserved
Commercial sale is prohibited

Contributing Authors

Seth N. Brown, University of Notre Dame

Michael P. Doyle, University of Maryland

Daniel E. Falvey, University of Maryland

George R. Helz, University of Maryland

Kaveh Jorabchi, Georgetown University

Douglas A. Julin, University of Maryland

J.L. Kiappes, University of Oxford

John Kotz, State University of New York

Evguenii Kozliak, University of North Dakota

Amy S. Mullin, University of Maryland

Garegin A. Papoian, University of Maryland

Elena Rybak-Akimova, Tufts University

Andrei N. Vedernikov, University of Maryland

Preface

We are happy to provide Preparatory Problems for the 44th International Chemistry Olympiad. These problems were prepared with reliance on fundamental topics that are traditionally covered in high school chemistry courses supplemented with six topics of advanced difficulty for the Theoretical part and one topic of advanced difficulty for the Practical part. These topics are listed under "Topics of Advanced Difficulty", and their applications are given in the problems. In our experience each of these topics can be introduced in two to three hours. Whenever possible the relevance of the problem in the chemical sciences, and to the complex world in which we live, is given. We welcome any comments, corrections, or questions about the problems to icho2012@umd.edu.

We hope that these problems will be useful in your efforts to prepare students for the 44th IChO, and we look forward to seeing you in Washington, DC, and at the University of Maryland.

Acknowledgment

The authors who have contributed to the Preparatory Problems bring a wide diversity of experiences with unique expertise and, in several instances, prior experiences as Olympians, and they are the key elements in designing the problems. The American Chemical Society, with Cecilia Hernandez and Mary Kirchhoff for implementation, facilitated meetings for members of the Scientific Committee and arranged the publication of the Preparatory Problems.

University of Maryland, November 30, 2011

Co-Editors

Michael P. Doyle and Andrei Vedernikov

Contents

Physical constants, symbols and conversion factors 5
Topics of Advanced Difficulty 6

Theoretical Problems
Problem 1 Structure of Boron Hydrides and NMR Spectroscopy 7
Problem 2 Structure of Aluminum Halides 9
Problem 3 Polyoxoanions of Boron 11
Problem 4 Boron Nitride and Its Solid State Structure 14
Problem 5 The Tin Pest: Solid State Structure and Phase Equilibrium 16
Problem 6 Silanes: Thermochemistry and Bond Dissociation Enthalpy 19
Problem 7 Lewis Acid-Base Chemistry 20
Problem 8 Nitrogen Oxides: Chemistry, Reaction Equilibrium and Thermodynamics 22
Problem 9 Isomerism of Coordination Compounds of Metals 25
Problem 10 Absorption Spectroscopy 28
Problem 11 Solution Equilibria 29
Problem 12 First Order Rate Processes and Radioactivity 32
Problem 13 Kinetics and Mechanisms of Isomerization of an Octahedral Metal Complex 33
Problem 14 Metal Phthalocyanines: Mechanism of Reduction 36
Problem 15 Isotope Effects in Azo Coupling Reactions 38
Problem 16 Fluorescent Lamps: Heating Inert Gas Atoms by Electrons 43
Problem 17 Molecular Motors 46
Problem 18 Particles in a Box Problem and Conjugated Polyenes 48
Problem 19 Toluene in a Superacid Solution 52
Problem 20 Mechanism of Catalysis by Lactate Dehydrogenase 55
Problem 21 Substrate Specificity of Subtilisin 60
Problem 22 Electro-spray Ionization Mass-spectrometry of Peptides 63
Problem 23 Persistent Carbenes 67
Problem 24 The Diels–Alder Reaction 69
Problem 25 Pericyclic Reactions and the Woodward–Hoffmann Rules 72
Problem 26 Synthesis of Tetracycline 77
Problem 27 Synthesis of Antiviral Drugs 80

Practical Problems, Safety 85
Problem 28 Analysis of Sodium Sesquicarbonate (Trona) 86
Problem 29 Analysis of Copper in a Nickel Coin 91
Problem 30 Synthesis and Analysis of Iron Oxalate Complex 95
Problem 31 Synthesis and Reduction of an Imine: Green Synthesis of a New Compound 101
Problem 32 Kinetics of Ferricyanide Oxidation of Ascorbic Acid 112
Problem 33 Synthesis of a Mannich Base: a Mannich Mystery 120

Physical Constants, Symbols and Conversion Factors

Avogadro's constant, $N_A = 6.0221 \cdot 10^{23}$ mol^{-1}

Boltzmann constant, $k_B = 1.3807 \cdot 10^{-23}$ J·K^{-1}

Universal gas constant, $R = 8.3145$ J·K^{-1}·mol^{-1} = 0.08205 atm·L·K^{-1}·mol^{-1}

Speed of light, $c = 2.9979 \cdot 10^{8}$ m·s^{-1}

Planck's constant, $h = 6.6261 \cdot 10^{-34}$ J·s

Mass of electron, $m_e = 9.10938215 \cdot 10^{-31}$ kg

Standard pressure, $P = 1$ bar $= 10^5$ Pa

Atmospheric pressure, $P_{atm} = 1.01325 \cdot 10^5$ Pa = 760 mmHg = 760 Torr

Zero of the Celsius scale, 273.15 K

1 nanometer (*nm*) = 10^{-9} m

1 picometer (*pm*) = 10^{-12} m

Topics of Advanced Difficulty

Theoretical

Kinetics. Steady-state approximation. Analysis of reaction mechanisms using steady state approximation and hydrogen/deuterium kinetic isotope effects.

Spectroscopy. NMR spectroscopy. Analysis of 1st order ^{1}H NMR spectra and simplest X-nucleus NMR spectra (e.g., X = ^{11}B). Signal multiplicity, intensity and coupling constant. Variation of NMR spectra with temperature. Mass spectrometry: principles.

Structure of inorganic compounds. Stereochemistry and isomerism of coordination compounds. Crystalline solids: basic unit cells and cell parameters, Bragg's law.

Thermodynamics. Equilibrium constant, reaction Gibbs energy and enthalpy.

Pericyclic reactions.

Quantum mechanics. Particle in a circular box problem. Electronic transitions.

Practical

Thin layer chromatography.

Theoretical Problems

Problem 1. Structures of Boron Hydrides and NMR Spectroscopy

The study of boranes (boron hydrides) has played an especially important role in understanding broad structural principles. Work in this area began in 1912 with the classic research of Alfred Stock (1876–1946), and chemists soon learned that the boranes had unusual stoichiometries and structures and an extensive and versatile reaction chemistry. William Lipscomb (1919–2011) received the Nobel Prize in 1976 "for his studies of boranes which … illuminated problems in chemical bonding."

a) Predict the most likely structure for the BH_4^- ion.

The BH_4^- ion is tetrahedral. That is, the H atoms of the borohydride ion are tetrahedrally arranged and are equivalent.

b)

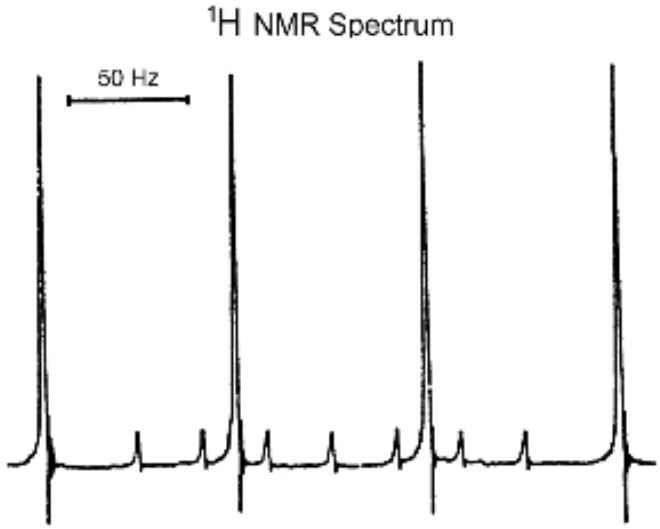

The ^1H NMR spectrum of the BH_4^- ion is illustrated below. It consists of a 1:1:1:1 multiplet along with a smaller 7-line multiplet. (The nuclear spin for ^1H is ½, for ^{11}B it is 3/2 and for ^{10}B it is 3.) Interpret this spectrum.

In NMR spectroscopy, the number and spins of the attached nuclei determine the number of lines or multiplicity and pattern of the signal for the observed nucleus. The multiplicity is given by $2nI + 1$, where n is the number of attached nuclei and I is their nuclear spin.

The nuclear spin of the ^{11}B nucleus is 3/2, so the ^{1}H spectrum has

$2nI + 1 = 2\ (1)(3/2) + 1 = 4$ lines of equal intensity

The nuclear spin of the ^{10}B nucleus is 3, so the ^{1}H spectrum has

$2nI + 1 = 2\ (1)(3) + 1 = 7$ lines of equal intensity

The multiplet for the splitting by the ^{10}B isotope has a smaller area than the lines for splitting by the ^{11}B isotope because ^{10}B is only 20% abundant, whereas ^{11}B is 80% abundant.

c) Explain why the ^{11}B NMR spectrum of the BH_4^- ion is a 1:4:6:4:1 quintet with $J_{B\text{-}H} = 85$ Hz.

In the ^{11}B spectrum, interaction of boron with 4 equivalent ^{1}H atoms leads to the 1:4:6:4:1 quintet.

$2nI + 1 = 2(4)(1/2) + 1 = 5$ lines

d) The molecular structure of $Al(BH_4)_3$ is symmetrical, with all B atoms and the Al atom being in one plane and 120° angles between the three Al–B lines. Each BH_4^- ion is bonded to aluminum through Al–H–B bridge bonds, and the line through the bridging H atoms is perpendicular to the AlB_3 plane. The reaction of $Al(BH_4)_3$ with additional BH_4^- ion produces $[Al(BH_4)_4]^-$. The ^{11}B NMR spectrum of the ionic compound $[Ph_3MeP][Al(BH_4)_4]$ (Ph = phenyl; Me = methyl) in solution has a well-resolved 1:4:6:4:1 quintet (with $J = 85$ Hz). At 298 K, the ^{1}H NMR spectrum has a multiplet at 7.5–8.0 ppm, a doublet at 2.8 ppm (J = 13 Hz), and a broad signal at 0.5 ppm. The broad signal remains broad on cooling to 203 K. Interpret this spectrum. (Note that the nuclear spin for ^{11}B is 3/2 and for ^{31}P is ½.)

$[Ph_3MeP][Al(BH_4)_4]$. Structure given in D. Dou, et al., *Inorg. Chem.*, **33**, 5443 (1994).

The $[Al(BH_4)_4]^-$ ion has 4 BH_4^- ions bound to the Al^{3+} ion. The quintet observed for the ^{11}B NMR indicates coupling to 4 equivalent ^{1}H atoms. In the solid state, the H atoms are in different environments; in each BH_4^- ion two of the H atoms bridge to Al and two are terminal atoms. That the NMR spectrum indicates they are equivalent means that the structure is dynamic in solution, the H atoms switching between bridging and terminal environments on a time scale faster than the

NMR experiment. This is also indicated by the ^{1}H NMR spectrum, where only a broad signal at 0.5 ppm is observed for the protons of the borohydride ions.

Finally, the doublet at 2.8 ppm and the multiplet at 7.5–8.0 ppm arise from the protons of the Ph_3MeP^+ cation. The doublet at 2.8 ppm represents the methyl group protons (coupling with the ^{31}P nucleus, I = ½). The multiplet much further downfield is assigned to the protons of the phenyl groups.

Problem 2. Structure of Aluminum Halides

Aluminum is important in industrial economies as the metal and as a component of alloys. Its compounds are widely used as catalysts in the production of organic compounds and polymers. For example, aluminum chloride ($AlCl_3$) is a catalyst in Friedel-Crafts alkylations. Organoaluminum compounds, such as $Al_2(CH_3)_6$ and $[(C_2H_5)_2AlCl]_2$, are used in organic synthesis and as components of Ziegler-Natta polymerization catalysts.

A. Aluminum Halides.

a) In the solid state, aluminum chloride, $AlCl_3$, has a layer lattice with six-coordinate aluminum (m.p. = 192 °C; sublimes at 180 °C), but aluminum chloride in the vapor state is a dimer, Al_2Cl_6. Draw the Lewis structure for the dimer and describe the bonding in this compound using Lewis and VSEPR (valence shell electron pair repulsion) theories.

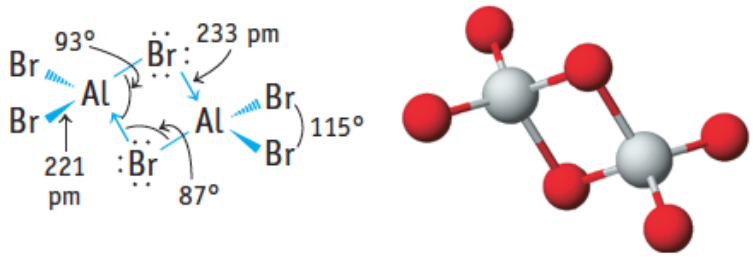

Aluminum chloride in the vapor phase and aluminum bromide in the solid state are both dimeric. Both have AlX_3 units bound by Al–X–Al bridges. You can imagine the Al atoms are sp^3 hybridized. Three of the sp^3 hybrid atomic orbitals (HAOs) are used in sigma bonding to chloride or bromide. The fourth HAO is empty but can interact with a lone pair of electrons from a bridging X atom in a neighboring AlX_3 molecule.

b) Aluminum bromide, $AlBr_3$, is a low melting solid (m.p. = 98 °C, sublimes at 255 °C), whereas aluminum fluoride, AlF_3, has a very high melting point (m.p. = 1291 °C). Is the structure and bonding in aluminum fluoride and aluminum bromide likely to be similar to aluminum chloride?

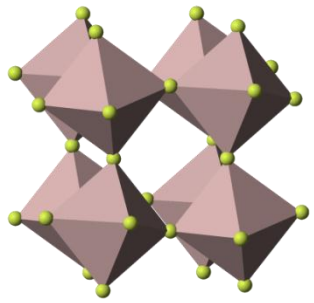

Aluminum fluoride is a high melting solid, which implies that it is an ionic compound. Each Al^{3+} ion is surrounded octahedrally by F^- ions. Each F^- ion bridges between two Al^{3+} ions. *(Structure of AlF_3 taken from Wikipedia Commons.)*

B. An Organoaluminum Halide

If $[(C_2H_5)_2AlCl]_2$ is treated with NaF, the air-sensitive fluorine analog, $[(C_2H_5)_2AlF]_x$, is isolated. As noted in question A above, aluminum halides are at least dimeric under many conditions, as is $(C_2H_5)_2AlCl$. Is $[(C_2H_5)_2AlF]_x$ also dimeric or could it be monomeric, trimeric, tetrameric, and so on?

c) The molar mass of $[(C_2H_5)_2AlF]_x$ was determined by measuring the freezing point depression of a solution in benzene. A 1.097 g sample of the compound dissolved in 65.26 g of benzene had a freezing point of 5.276 °C. (In this experiment, the freezing point of benzene was 5.500 °C, and the calibrated freezing point depression constant was –5.57 °C /molal.) What is the value of *x* in $[(C_2H_5)_2AlF]_x$?

Structure of diethylaluminum fluoride was originally investigated by A. W. Laubengayer and G. F. Lengnick, *Inorg. Chem.*, 1966, **5**, 503-507.

Change in freezing point = –0.224 °C = (–5.57 °C/molal)(*C*)

C = concentration = 0.0402 molal

Amount of organoaluminum fluoride

= (0.0402 mol/kg)(0.06526 kg) = 0.00262 mol

Molar mass of unknown compound = 418 g/mol

Molar mass of $(C_2H_5)_2AlF$ = 104 g/mol

Unknown compound is $[(C_2H_5)_2AlF]_4$. It is a tetramer.

d)

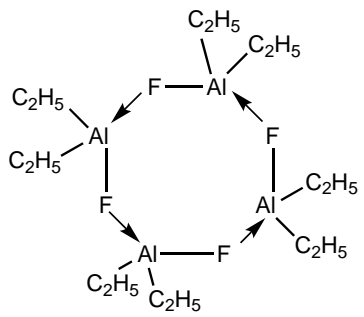

Sketch a possible Lewis structure for $[(C_2H_5)_2AlF]_x$.

The most likely structure is an 8-sided polygon with F atoms bridging Al atoms (as in AlF_3).

Problem 3. Polyoxoanions of Boron

Like silicon, boron is found in nature in the form of oxo compounds, and never as the element. Like silicon, boron-oxygen compounds are characterized by great diversity and complexity. In these compounds boron can be bonded to three O atoms in a triangle (as in $B(OH)_3$, BO_3^{3-} or $B_3O_6^{3-}$) or to four atoms at the corners of a tetrahedron (as in $[BO_4]^{5-}$).

One of the most important boron-oxygen compounds is the ionic compound borax, whose formula is normally written as $Na_2B_4O_7{\cdot}10H_2O$. The compound is used widely in the manufacture of borosilicate glass, glass fiber, and insulation.

Hydrolysis of the borohydride ion (BH_4^-) produces hydrogen gas and a borate. Because of the possible use of borohydride salts as possible hydrogen storage devices, the aqueous chemistry of borates has again been studied thoroughly.

a) The species in a solution of 0.5 M boric acid, $B(OH)_3$, were recently studied, and a plot of the fraction of total boron species in solution at equilibrium as a function of pH was published. The main species are boric acid as well as $B(OH)_4^-$, $B_4O_5(OH)_4^{2-}$ (the anion found in the mineral borax), and $B_3O_3(OH)_4^-$.

i.

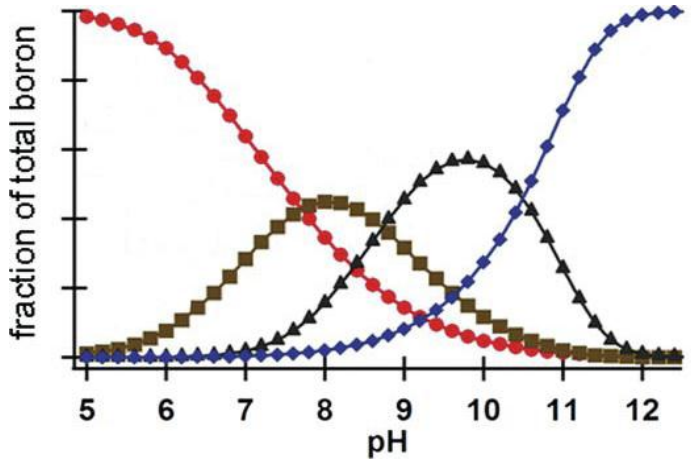

Indicate which curve in the plot below corresponds to a particular boron-oxygen species.

Circles = $B(OH)_3$

Squares (maximum at pH 8) = $B_3O_3(OH)_4^-$.

Triangles = $B_4O_5(OH)_4^{2-}$

Squares (at high pH) = $B(OH)_4^-$

The plot is taken from the paper "pH-dependent X-ray absorption spectra of aqueous boron oxides" by A. M. Duffin, C. P. Schwartz, A. H. England, J. S. Uejio, D. Prendergast, and R. J. Saykally, *J. Chem. Phys*, **134**, 154503 (2011). See also "Identification of Polyborate … Ions in Solution by Raman Spectroscopy," L. Maya, *Inorg. Chem.* **13**, 2179 (1976) and references therein.

ii.

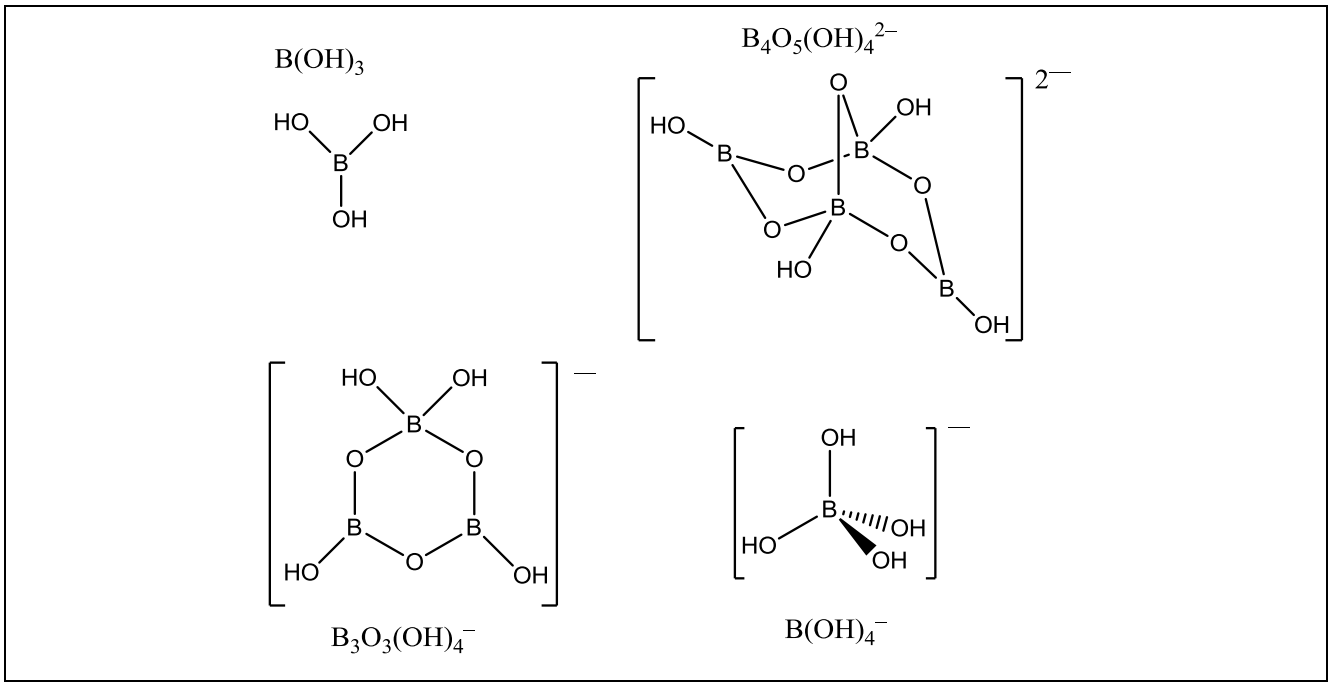

Sketch the structure of each of the four boron-oxygen species above.

b) Borax is a good primary analytical standard for the titrimetric determination of acids. Others analytical standards of the same kind are anhydrous sodium carbonate and TRIS, $(HOCH_2)_3CNH_2$. Borax and TRIS react with acids according to the following balanced equations:

Borate ion:

$$B_4O_7^{2-}(aq) + 2\ H_3O^+(aq) + 3\ H_2O(l) \rightarrow 4\ H_3BO_3(aq)$$

TRIS

$$(HOCH_2)_3CNH_2(aq) + H_3O^+(aq) \rightarrow H_2O(l) + (HOCH_2)_3CNH_3^+(aq)$$

Which primary standard–Na_2CO_3, borax, or TRIS–will lead to the smallest relative error? Assume there is a weighing error of 0.1 mg in weighing the standard and that you will titrate 40.0 mL of 0.020 M HCl.

This is solved using the information in the table below.

The weighing error of 0.10 mg represents only 0.066% of the amount of borax required in the titration, and so represents the situation that leads to the smallest error in the titration. *(This question is based on an example on pages 329-330 of Analytical Chemistry-An Introduction, 7th Edition, by D. A. Skoog, D. M. West, F. J. Holler, and S. R. Crouch, Brooks-Cole, 2000.)*

Compound	Molar mass (g/mol)	Mass required by 40.0 mL of 0.0200 M HCl	(0.10/required mass)(100%)
Na_2CO_3	106	42.4 mg	0.24%
TRIS	121	96.8 mg	0.10%
Borax	381	152 mg	0.066%

Problem 4. Boron Nitride and Its Solid State Structure

Boron-nitrogen chemistry has attracted significant attention in part because a B–N unit is isoelectronic with C–C. Furthermore, the radius of carbon and its electronegativity are roughly the average of those properties for B and N.

One of the simplest boron-nitrogen compounds is $H_3N–BH_3$, the ammonia-borane adduct. Pyrolysis of this compound leads to the generation of H_2 gas and polyborazylene.

$$H_3N–BH_3(s) \rightarrow 2.5\ H_2(g) + \text{(polyborazylene, BNH)}$$

(If an efficient and low-cost method can be found to regenerate $H_3N–BH_3$ from BNH, the substance could be used to generate hydrogen in fuel-cell powered applications.) Further heating polyborazylene results in boron nitride, BN.

Boron nitride exists in several forms, the most common polymorph being one that is similar to graphite. Another, formed by heating the graphite-like form under pressure, has the same structure as zinc blende, ZnS. Boron nitride is thermally and chemically stable and is used in high temperature ceramics. Most recently, layers of the graphite-like form, hexagonal BN, have been combined with sheets of graphene to produce new materials.

a)

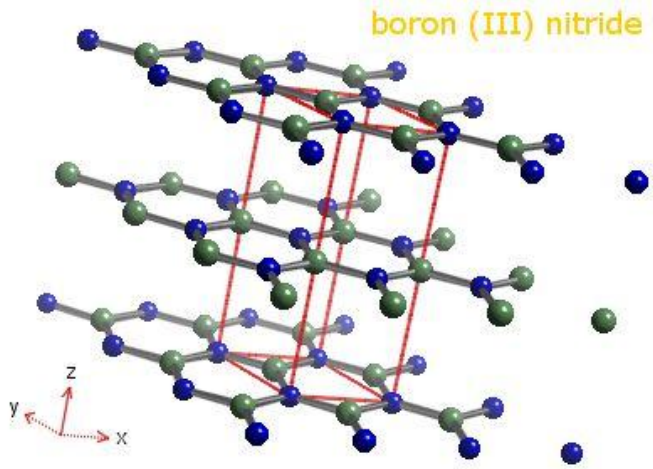

A model of a portion of hexagonal boron nitride is illustrated below. How is it similar to, or different from, the structure of graphite?

In graphite the C atoms in the C_6 rings of one layer lie over the middle of a C_6 ring in the layer below. In BN, a boron atom in one layer is directly over an N atom in the layer below. In the following table, note the great similarity in bond distances and in the interlayer distance.

	Graphite	**Boron Nitride**
Interlayer distance	335.4 pm	333 pm
C-C bond distance	141.5	---
B-N bond distance	---	144.6 nm

b)

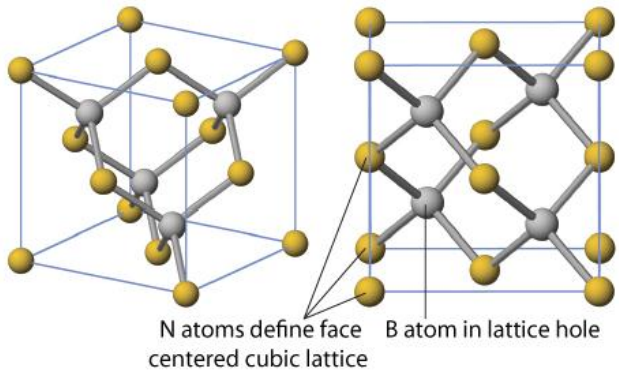

The ZnS-like structure of BN, illustrated below, is a face-centered cube of nitrogen atoms with boron atoms in one half of the tetrahedral holes of the lattice. If the density of this form of BN is 3.45 g/cm^3, what is the B–N bond length?

There are 4 BN units in each unit cell, so the mass of a unit cell is 1.648 x 10^{-22} g.

Using the density, the volume of the unit cell is found to be 4.777 x 10^{-23} cm^3.

Edge of the unit cell = 3.629 x 10^{-8} cm

Diagonal distance across face of cube (dd) = 5.132 x 10^{-8} cm or 513.2 pm

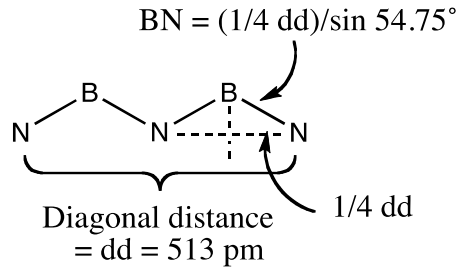

The BN distance is calculated as illustrated below. BN distance = 157 pm

Problem 5. The Tin Pest: Solid State Structure and Phase Equilibrium

The ductility and malleability typical of metals has made metals essential structural elements in modern construction. The thermodynamically stable form of elemental tin at 298 K and ambient pressure is *white tin*, which has mechanical properties typical of metals and therefore can be used as a building material. At lower temperatures, however, a second allotrope of tin, *gray tin*, becomes thermodynamically stable. Because gray tin is much more brittle than white tin, structural elements made of tin that are kept at low temperatures for prolonged periods may crumble and fail. Because this failure resembles a disease, it has been termed the "tin pest".

a) Given the thermodynamic data below, calculate the temperature at which gray Sn is in equilibrium with white Sn (at 1 bar = 10^5 Pa pressure).

Substance	$\Delta_f H^o$ (kJ mol^{-1})	S^o (J mol^{-1} K^{-1})
Sn (s, gray)	–2.016	44.14
Sn (s, white)	0.000	51.18

The two phases are in equilibrium if $\Delta G^o = 0$ for Sn (white) → Sn (gray).

$$\Delta H^o = (-2.016\ kJ \cdot mol^{-1}) - (0.00\ kJ \cdot mol^{-1}) = -2.016\ kJ \cdot mol^{-1}$$

$$\Delta S^\circ = 44.14\ J \cdot mol^{-1} \cdot K^{-1} - 51.18\ J\ mol^{-1} \cdot K^{-1} = -7.04\ J\ mol^{-1} \cdot K^{-1}$$

At equilibrium, $\Delta G° = 0 = \Delta H° - T\Delta S° = -2016\ J\cdot mol^{-1} - T(-7.04\ J\cdot mol^{-1}\cdot K^{-1})$

$T = (2016\ J\cdot mol^{-1})/(7.04\ J\cdot mol^{-1}\cdot K^{-1}) = 286.4\ K = 13.2\ °C$

b) Crystalline white tin has a somewhat complex unit cell. It is tetragonal, with $a = b = 583.2$ pm and $c = 318.1$ pm, with 4 atoms of Sn per unit cell. Calculate the density of white tin in g cm^{-3}.

The volume of the tetragonal unit cell is 583.2 pm × 583.2 pm × 318.1 pm = $1.082\cdot10^{8}\ pm^3 = 1.082\cdot10^{-22}\ cm^3$. Since there are 4 atoms of tin per unit cell, the mass of the Sn contained in the unit cell is $(4\cdot118.71\ g\cdot mol^{-1})/(6.022\cdot10^{23}\ mol^{-1}) = 7.885\cdot10^{-22}$ g. Thus the density of white tin is $7.885\cdot10^{-22}\ g/1.082\cdot10^{-22}\ cm^3 = 7.287\ g\cdot cm^{-3}$.

c)

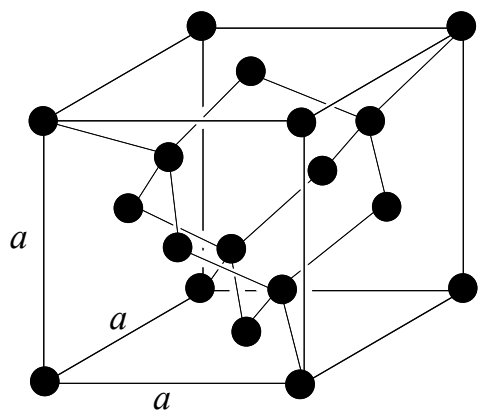

Gray tin adopts a face-centered cubic structure called the *diamond lattice*, illustrated below. When a crystalline sample of gray tin is examined by X-ray diffraction (using Cu Kα radiation, $\lambda = 154.18$ pm), the lowest-angle reflection, due to diffraction from the (111) family of planes, is observed at $2\theta = 23.74°$. Calculate the density of gray tin in g/cm^3.

From Bragg's Law, $n\lambda = 2d\sin\theta$. For the lowest-angle reflection, $n = 1$, so $d = \lambda/(2\sin\theta) = 374.8$ pm. The spacing between the (1 1 1) planes in a cubic lattice is $a/\sqrt{3}$, where a is the length of the unit cell edge. So $a = d\sqrt{3} = 649.1$ pm, $V = a^3 = 2.735\ pm^3 = 2.735\cdot10^{-22}\ cm^3$. From the picture, there are 8 Sn atoms in a unit cell of gray tin, so the density is $5.766\ g\cdot cm^{-3}$.

d) The pressure at the bottom of the Mariana Trench in the Pacific Ocean is 1090 bar. Will the

temperature at which the two allotropes of tin are in equilibrium increase or decrease at that pressure, and by how much? In your quantitative calculations, you may assume that the energy (E), entropy (S), and molar volume of the two phases of tin are independent of temperature and pressure.

Qualitatively, increasing the pressure will increase the stability of the denser phase. Since white tin is substantially denser than gray tin, white tin would be more stable at high pressure, and the temperature at which gray tin spontaneously converts to white tin would therefore decrease.

Quantitatively, the pressure-dependence of the entropy is (by assumption) negligible. While the pressure dependence of the *energy* change is assumed to be negligible, the *enthalpy* change depends on both $\Delta E°$ and pV explicitly:

$$\Delta H° = \Delta E° + \Delta(pV) = \Delta E° + p\Delta V_{rxn} \text{ (for reactions at constant pressure)}$$

So as the pressure changes, $\Delta H°$ for the phase change will change accordingly:

$$\Delta H°_{1090\ bar} = \Delta E° + (1090\ bar)\Delta V_{rxn}$$

$$\Delta H°_{1090\ bar} = \Delta H°_{1\ bar} + (1089\ bar)\Delta V_{rxn}$$

since neither $\Delta E°$ nor ΔV_{rxn} is assumed to change with pressure (or temperature).

From the densities of the two allotropes determined in the previous two parts, the molar volumes of white tin and gray tin are 16.17 $cm^3 \cdot mol^{-1}$ and 20.43 $cm^3 \cdot mol^{-1}$, respectively. So for Sn (white) → Sn (gray), $\Delta V_{rxn} = +\ 4.26\ cm^3 \cdot mol^{-1} = 4.26 \cdot 10^{-6}\ m^3 \cdot mol^{-1}$.

$$\Delta H°_{1090\ bar} = \Delta H°_{1\ bar} + (1089\ bar)\Delta V_{rxn}$$

$$\Delta H°_{1090\ bar} = \Delta H°_{1\ bar} + (1.09 \cdot 10^8\ Pa)(4.26 \cdot 10^{-6}\ m^3 \cdot mol^{-1})$$

$$\Delta H°_{1090\ bar} = \Delta H°_{1\ bar} + 464\ J \cdot mol^{-1}$$

Since $T_{eq} = \Delta H°/\Delta S°$, then

$$T_{eq,\ 1090\ bar} = \Delta H°_{1090\ bar}/\Delta S° = (\Delta H°_{1\ bar}/\Delta S°) + (464\ J \cdot mol^{-1}/-7.04\ J \cdot mol^{-1} \cdot K^{-1})$$

$$T_{eq,\ 1090\ bar} = T_{eq,\ 1\ bar} - 66.0\ K = -52.8\ °C$$

Despite the relatively low temperatures at the bottom of the ocean, the stable allotrope of tin will be white tin because of the high pressure.

Problem 6. Silanes: Thermochemistry and Bond Dissociation Enthalpy

Bond dissociation enthalpies (or bond dissociation energies) are a measure of bond strength in chemical compounds. As such they can be useful in estimating whether a reaction is exo- or endothermic, that is, in estimating the enthalpy change occurring on reaction.

One use of dissociation enthalpies is to determine *element–element bond strength*, a parameter that can often not be measured directly. Here we wish to determine the Si–Si bond strength.

Silicon hydrides Si_nH_{2n+2} are called silanes. Most of them contain Si–Si bonds, but they become increasingly unstable as the number of silicon atoms increases.

a)

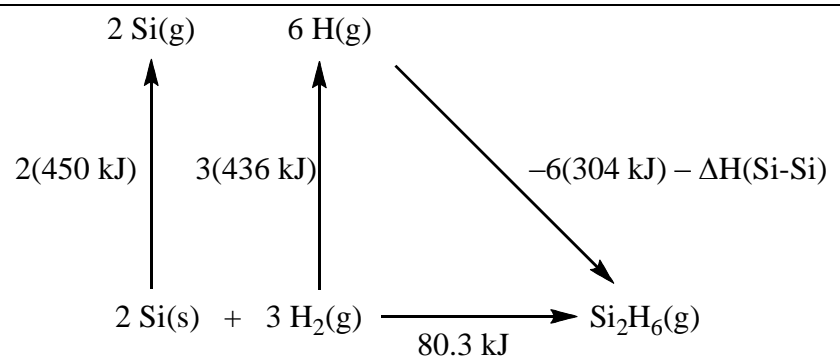

Calculate the Si–Si bond dissociation enthalpy of Si_2H_6 from the following information:

Bond dissociation enthalpy for H–H = 436 kJ/mol

Bond dissociation enthalpy for Si–H = 304 kJ/mol

$\Delta_f H$ [Si(g)] = 450 kJ/mol

$\Delta_f H$ [Si_2H_6(g)] = 80.3 kJ/mol

Solving for ΔH(Si–Si), we find 304 kJ/mol. [The recent literature gives 305.0 kJ/mol for the Si–Si bond dissociation energy in Si_2H_6: M. Kaupp and S. Riedel, *Inorg. Chim. Acta,* **357**, 1865–1872 (2004).] Be sure to note that the calculation is very sensitive to the value of the Si–H bond energy, and a range of values has been reported for this bond energy.

b) Compare the calculated Si–Si bond energy with that for the carbon-carbon single bond (bond dissociation enthalpy = 347 kJ/mol). What implications does this have for the thermodynamic stability of silanes with $n = 2$ or greater as compared to analogous alkanes?

The bond dissociation enthalpy for Si–Si is much less than that of C–C. The clear implication is that this low Si–Si bond strength contributes to the thermal and kinetic instability of compounds with Si–Si bonds.

Problem 7. Lewis Acid-Base Chemistry

A unifying idea in chemistry is the theory of acid-base behavior put forward by G. N. Lewis (1875–1946) early in the 20th century. That is, acids are electron-pair acceptors, whereas bases are electron-pair donors. There are thousands of molecules that can be classified as Lewis acids or bases, and hundreds of studies of the quantitative aspects of Lewis acid-base chemistry were carried out in the 20th century. One person deeply involved in such work was H. C. Brown (1912–2004), who received the Nobel Prize (1979) for his work using Lewis base complexes of the Lewis acid borane (such as $C_4H_8O–BH_3$) in synthetic organic chemistry.

Trisilylamine, $N(SiH_3)_3$, like all amines, is potentially a Lewis base. This question explores this function with this interesting compound.

a) The NSi_3 framework of the compound is essentially planar. Account for this observation.

The usual explanation is that the N atom lone pairs can interact with a 3*d* orbital on Si, giving a $p\pi–d\pi$ bond. Because this interaction is most efficient if the molecule is planar, this is the thermodynamically stable form of the molecule. (Another explanation involves hyperconjugation involving the N lone pair and an antibonding orbital centered on Si–H.)

In Purcell and Kotz, *Inorganic Chemistry* (page 494, Saunders, 1977), the authors say that: "With respect to the VSEPR model of structures, you might initially think that trisilylamine would have a pyramidal geometry about nitrogen. … Many believe that the planarity is good evidence for the existence of a $p\pi–d\pi$ interaction of the N atom lone pair with the *d* orbitals of silicon (recall the near planarity of organic amides)."

Housecraft and Sharpe (*Inorganic Chemistry*, Pearson-Prentice Hall, 3rd edition, 2008, page 398) say that "A stereoelectronic effect also contributes to $N(SiH_3)_3$ being planar. The polarity of

the N–Si bonds … is such that there are significant long-range electrostatic repulsions between the SiH_3 groups. These are minimized if the NSi_3-skeleton in $N(SiH_3)_3$ adopts a trigonal planar, rather than pyramidal, geometry."

b)

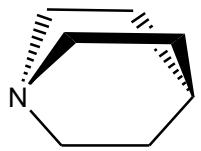

Consider the following reaction enthalpies, $\Delta_r H^o$, for acid-base reactions of trimethylborane [$B(CH_3)_3$] with given Lewis bases.

Lewis Base	**$\Delta_r H^o$ (dissociation) (kJ/mol)**
NH_3	57.5
$N(CH_3)_3$	73.7
$N(C_2H_5)_3$	about 42
$C_7H_{13}N$ (quinuclidine)	83.4

Quinuclidine

i. Using $N(CH_3)_3$ as the reference base, explain why the other Lewis bases have smaller or larger values of the reaction enthalpy.

In forming a Lewis acid-base complex, several factors must be taken into account when predicting the overall enthalpy change for the reaction.

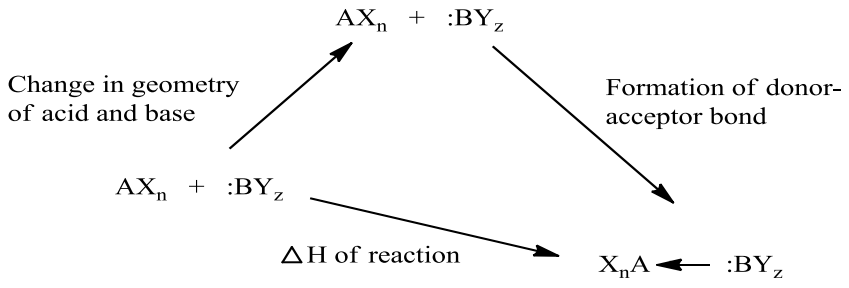

Both the Lewis acid and Lewis base will undergo some change in geometry, which contributes to the overall enthalpy change. Severe changes in geometry will lead to a smaller overall enthalpy change. The enthalpy change involved in donor-acceptor bond formation will be affected by

electronic considerations and by steric effects of the acid, the base, or both. As this question involves the same Lewis acid [$B(CH_3)_3$] throughout, geometry changes and electronic effects of this acid are constant. The different reaction enthalpies will depend, therefore, only on the base.

$N(C_2H_5)_3$ versus $N(CH_3)_3$: The enthalpy change for $N(C_2H_5)_3$ is smaller than for $N(CH_3)_3$ owing to steric effects. The ethyl groups of the amine can interact sterically with the B-methyl groups, decreasing the energy of the N–B interaction relative to $N(CH_3)_3$.

NH_3 versus $N(CH_3)_3$: Although there may be less steric strain in NH_3, the inductive effect of the N-methyl groups will lead to a strong N–B bond in the $(CH_3)_3B–N(CH_3)_3$ complex.

$C_7H_{13}N$ versus $N(CH_3)_3$: Quinuclidine is a strong Lewis base because of its geometry. The N–C bonds are already in a geometry that bares the N atom lone pair. In addition, there is little steric strain with the acid.

ii. Explain why trisilylamine does not form a stable complex with trimethylborane.

As explained above, the silyl amine is stable as a planar molecule, so energy is required to fold it back into a geometry for N–B bond formation. Further, there is likely to be significant steric strain. These two factors apparently completely outweigh any energy gain from N–B bond formation, and the acid-base complex is not stable.

c) Gaseous $(CH_3)_3NB(CH_3)_3$ is introduced into an evacuated vessel at 100.0 °C to give the initial pressure of 0.050 bar. What is the equilibrium pressure of $B(CH_3)_3$ at this temperature? (For the dissociation of $(CH_3)_3NB(CH_3)_3$: $\Delta_{dissoc}H^o = 73.7\ kJ\cdot mol^{-1}$ and $\Delta_{dissoc}S° = 191\ J\cdot K^{-1}\cdot mol^{-1}$.)

Based on the thermodynamic data in this question we have:

ΔG at 100.0 °C = +2.46 kJ/mol

$K = 0.45$

Pressure at equilibrium of $B(CH_3)_3$ = 0.046 bar

Problem 8. Nitrogen Oxides: Chemistry, Reaction Equilibrium and Thermodynamics

Nitrogen oxides play a critical role in atmospheric chemistry. They are produced in internal combustion engines from the high-temperature combination of O_2 and N_2 in air, and contribute to photochemical smog in many large cities. In the stratosphere, nitrogen oxides contribute to the photochemical degradation of ozone that maintains a steady state of this ultraviolet-absorbing gas. Some of the chemistry of nitrogen oxides is described below.

A. Interconversion of Nitrogen Oxides.

A colorless, gaseous, paramagnetic nitrogen oxide **A** is allowed to react with excess O_2, and the mixture passed through a trap at –120 ºC, in which condenses a colorless solid **B**. A sample of **B** (2.00 g) is introduced into a 1.00 L evacuated container and its red-brown vapor equilibrated at various temperatures, giving rise to the pressures recorded below.

T, ºC	*p*, atm
25.0	0.653
50.0	0.838

a) Identify compounds **A** and **B**.

A = NO, **B** = N_2O_4.

b) What chemical reaction takes place when **B** is introduced into the evacuated container? Give ΔH^o and ΔS^o values for this reaction.

$$N_2O_4 \rightleftharpoons 2\ NO_2$$

2.00 g N_2O_4 = 0.0217 mol N_2O_4 which would exert a pressure of 0.532 atm at 298 K in a volume of 1.00 L. Each atm of N_2O_4 that dissociates increases the total pressure by 1 atm, so if p = 0.653 atm, then (0.653 – 0.532) = 0.121 atm is the partial pressure of N_2O_4 that has dissociated, giving p (N_2O_4) = 0.532 - 0.121 = 0.411 atm, p (NO_2) = 0.242 atm. Using 1 bar as the standard pressure and after converting the partial pressures to the units of bar, K_p (298 K) = 0.140. The analogous calculation at 323 K gives K_p (323 K) = 0.848.

From the van't Hoff equation, $\ln(K) = -(\Delta H^o/RT) + (\Delta S^o/R)$. Substituting the values of K at 298 and 323 K give the two simultaneous equations in ΔH^o and ΔS^o:

$$-1.952 = -\Delta H°(4.034\cdot10^{-4}\ \text{mol}\cdot\text{J}^{-1}) + \Delta S°(0.1203\ \text{mol}\cdot\text{K}\cdot\text{J}^{-1})$$

$$-0.152 = -\Delta H°(3.722\cdot10^{-4}\ \text{mol}\cdot\text{J}^{-1}) + \Delta S°(0.1203\ \text{mol}\cdot\text{K}\cdot\text{J}^{-1})$$

Solving gives:

$$\Delta H° = +57.7\ \text{kJ}\cdot\text{mol}^{-1}$$

$$\Delta S° = +177\ \text{J}\cdot\text{mol}^{-1}\cdot\text{K}^{-1}$$

B. Reactivity of Nitrogen Oxides

Compound **B** (from Part A above) reacts with F_2 to form a colorless gas **C**. Compound **C** reacts with gaseous boron trifluoride to form a colorless solid **D**. A 1.000 g sample of compound **D** is dissolved in water and titrated with 0.5000 M NaOH to a phenolphthalein endpoint, which requires 30.12 mL of the titrant.

c) Give structural formulas for compounds **C** and **D**, and explain the results of the titration of **D**.

C = FNO_2, 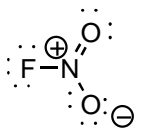

D = $[NO_2][BF_4]$, 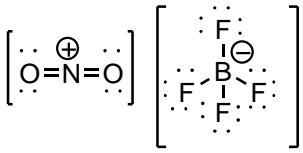

When nitronium tetrafluoroborate dissolves in water, it reacts to make two moles of H_3O^+ per mole of salt:

$$[NO_2][BF_4] + 3\ H_2O \rightarrow 2\ H_3O^+ + NO_3^- + BF_4^-$$

1.000 g $[NO_2][BF_4]$ = $7.530\cdot10^{-3}$ mol is equivalent to 0.01506 mol H_3O^+ which is equivalent to 30.12 mL 0.5000 M NaOH

d)

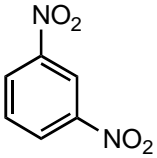

Compound **D** reacts with excess nitrobenzene to give a major organic product **E**. Give the structural formula of **E**.

Nitronium tetrafluoroborate (compound **D**) is a very powerful nitrating agent, capable of nitrating even deactivated aromatics such as nitrobenzene (see, e.g., Olah, G. A.; Lin, H. C. *J. Am. Chem. Soc.* **1974**, *96*, 549–553). Since $–NO_2$ is a *meta*-directing substituent, the major (> 85%) product **E** is *m*-dinitrobenzene.

E =

Problem 9. Isomerism of Coordination Compounds of Metals

Transition elements such as iron, copper, platinum, silver, and gold have played a central role in the development of human society. At the end of the 19th century Alfred Werner developed the field of coordination chemistry, and ideas from that field were important in the overall development of modern chemistry. These elements and their compounds are now used in countless ways, and their importance in biology is widely recognized.

A. Isomerism

Coordination compounds exhibit several forms of isomerism.

- *Stereoisomers* are isomers that possess identical constitution, but which differ in the arrangement of their atoms in space. Stereoisomers include optical isomers (enantiomers) and geometric isomers (diastereoisomers).
- *Structural* or *constitutional isomers* have the same empirical formula but differ in their atom-to-atom connections.

a) How many stereoisomers are expected for each of the following four-coordinate, square planar platinum(II) compounds? Draw the structure of each.

i.

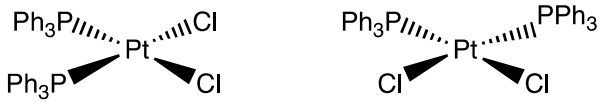

$(PPh_3)_2PtCl_2$ (Ph = phenyl);

cis isomer *trans* isomer

ii.

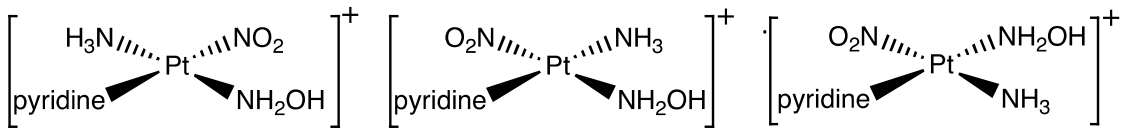

$[Pt(NH_3)(pyridine)(NO_2)(NH_2OH)]^+$ (The Russian chemist Chernyaev first synthesized the diastereoisomers of this compound in 1926.) (Here both NO_2^- and NH_2OH are N-bonded to the platinum(II) ion);

iii.

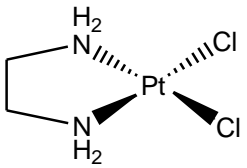

$Pt(en)Cl_2$ (where en = ethylenediamine, $H_2NCH_2CH_2NH_2$).

This has only a single isomer. The ethylenediamine ligand cannot bridge across the molecule to place the N atoms in a *trans* position.

b) Draw each stereoisomer of the following octahedral, six-coordinate cobalt(III) and chromium(III) complexes.

i.

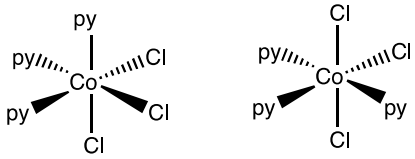

$Co(py)_3Cl_3$ (where py = pyridine);

2 diastereoisomers

ii.

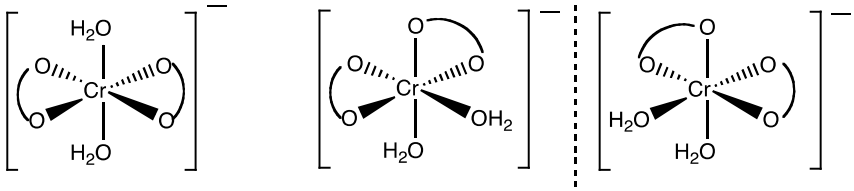

$[Cr(ox)_2(H_2O)_2]^-$ (where ox = oxalate ion, $[O_2C–CO_2]^{2-}$);

2 diastereoisomers + 1 pair enantiomers

Oxalate is depicted as O–O.

iii.

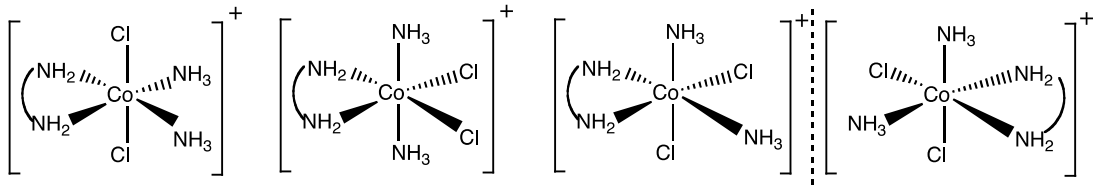

$[Co(en)(NH_3)_2Cl_2]^+$.

3 diastereoisomers + 1 pair enantiomers

Ethylenediamine is depicted as $H_2N–NH_2$.

B. Chemotherapy Agents

There has been a concerted effort to find transition metal complexes that can act as drugs in the treatment of cancers. A particularly important recent example is a Ru(III) complex, the anion of which has the formula $[Ru(DMSO)(imidazole)Cl_4]^-$. Complexes of DMSO, dimethylsulfoxide $[(CH_3)_2SO]$, are interesting in part because the DMSO ligand can bind to the metal ion either through the O atom or the S atom.

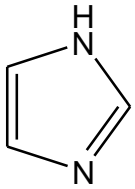

Imidazole

c)

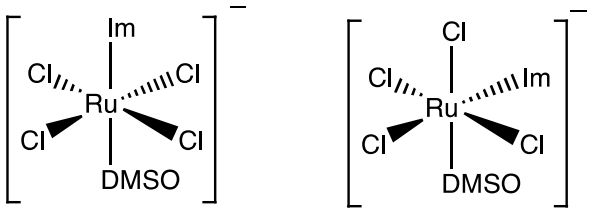

What is the total number of stereoisomers and structural isomers possible for $[Ru(DMSO)(imidazole)Cl_4]^-$?

Four isomers are possible. The imidazole and DMSO can be arranged *cis* or *trans* (see above). In each case, the DMSO can be S-bonded or O-bonded.

C. OLEDs and an Aluminum Coordination Compound

In an organic light-emitting diode (OLED), a film of an organic compound emits light in response to a current. OLEDs are now used in computer monitors and in the screens on mobile phones and personal digital assistants (PDAs). One molecule used successfully in OLEDs is the aluminum(III) complex of 8-hydroxyquinoline. By incorporating different substituents, different wavelengths of light are emitted.

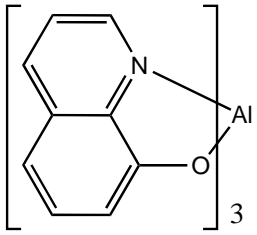

8-hydroxyquinoline (C_9H_6NO) complex of Al^{3+}

This water-insoluble compound is also used in the gravimetric analysis for aluminum in a sample.

d)

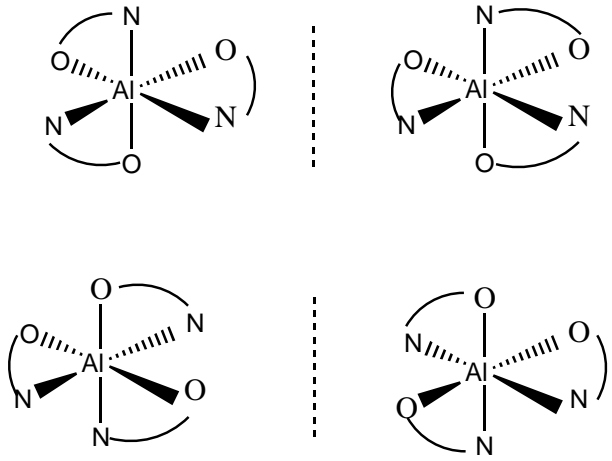

Assuming octahedral coordination around the Al^{3+} ion, how many stereoisomers are possible for the complex $(C_9H_6NO)_3Al$? Sketch the structure of at least one of the stereoisomers.

The complex has 2 diastereoisomers and each is optically active (has an enantiomer). The ligand, which binds through N and O atoms, is depicted as N–O.

Problem 10. Absorption Spectroscopy

Although *pH* is almost always determined by glass electrode in modern laboratories, situations exist in which optical measurements employing indicators can be used advantageously. One instance is the determination of *pH* in seawater. Because of the high concentration of dissolved salts, electrode-based *pH* determinations in seawater suffer from systematic errors that are too large for some applications. An example is determination of P_{CO_2}-driven *pH* changes in the ocean. Anthropogenic CO_2 releases cause an annual *pH* shift in North Pacific surface waters of only about –0.0017.

Thymol blue (molar mass 466.59 $g \cdot mol^{-1}$) is a dye that is a diprotic acid. The concentration of the non-ionized form, H_2In^0, is negligible near seawater pH and can be neglected. At 298K, the second ionization constant of thymol blue, corrected for the salinity of seawater, is $K_{a2} = 10^{-8.090}$. Molar absorption coefficients (ε_λ) of HIn^- and In^{2-} at two wavelengths (λ) are as follows:

Species	$\varepsilon_{436\ nm}$ ($L \cdot mol^{-1} \cdot cm^{-1}$)	$\varepsilon_{596\ nm}$ ($L \cdot mol^{-1} \cdot cm^{-1}$)
HIn^-	13900	44.2
In^{2-}	1930	33800

Measurements were made on a sample of seawater contained in a 10.00 cm optical cell:

	Absorbance 436 nm	Absorbance 596 nm
Sample alone	0.052	0.023
Sample plus thymol blue indicator solution	0.651	0.882

Calculate the *pH* and the molar concentration of thymol blue in the sample. Because the value of K_{a2} has been salinity corrected, activity coefficients should be neglected (i.e., considered to equal 1.000).

There are two equations for absorbance (background corrected):

At 436 nm, $0.651 - 0.052 = 10.00[13900(HIn^-) + 1930(In^{2-})]$

At 596 nm, $0.882 - 0.023 = 10.00[44.2(HIn^-) + 33800(In^{2-})]$

These can be solved to obtain $(HIn) = 3.96 \cdot 10^{-6} mol \cdot L^{-1}$ and $(In^-) = 2.54 \cdot 10^{-6}\ mol \cdot L^{-1}$. Thus the concentration of the indicator is $6.47 \cdot 10^{-6}\ mol \cdot L^{-1}$.

Putting these values into the ionization constant equation:

$$\log(K_{a2}) = -8.090 = \log(In^{2-})/(HIn^{-}) - pH, \quad \text{and} \quad pH = 7.897$$

The concentration of the indicator should be given to three significant figures and the *pH* to three decimal places.

Problem 11. Solution Equilibria

Lead chromate has been widely used as a paint pigment, although this usage has been curtailed by environmental concerns in recent decades. Both components of this compound are hazardous to human health. Chromate is of particular concern because it is extremely mobile in groundwater. Therefore, humans can be exposed when they drink water from wells that are located at great distances from industrial sources of chromium.

a) Suppose that $PbCrO_4(s)$ in a landfill dissolves to equilibrium in a groundwater that has *pH* = 6.000. Using the following equilibrium constants, calculate the equilibrium concentrations of Pb^{2+}, CrO_4^{2-}, $HCrO_4^{-}$ and $Cr_2O_7^{2-}$.

Quantities in parentheses () below are concentrations in mol·L^{-1}. Assume that activity coefficients of all dissolved species equal 1.000 and therefore can be ignored.

$$K_{sp} = (Pb^{2+})(CrO_4^{2-}) = 2.82 \cdot 10^{-13}; \qquad K_{a2} = \frac{(H^+)(CrO_4^{2-})}{(HCrO_4^-)} = 3.34 \cdot 10^{-7}$$

$$K_D = \frac{(Cr_2O_7^{2-})}{(H^+)^2(CrO_4^{2-})^2} = 3.13 \cdot 10^{14}; \quad K_W = (H^+)(OH^-) = 1.00 \cdot 10^{-14}$$

Because of hydrolysis of chromate, the common rule that the solubility of a salt is equal to the square root of its K_{sp} is not valid. There would be various paths to a solution of this problem, but most would begin with the mass balance equation, which simply states that the sum of dissolved Cr concentrations in all species must equal the Pb^{2+} concentration.

$$(Pb^{2+}) = (CrO_4^{2-}) + (HCrO_4^-) + 2(Cr_2O_7^{2-})$$

This equation plus the equilibrium constant expressions for K_{sp}, K_{a2} and K_D constitute a set of four equations containing four unknown variables: (Pb^{2+}), (CrO_4^{2-}), $(HCrO_4^-)$, and $(Cr_2O_7^{2-})$. (Note that H^+ is specified by the problem and is not an unknown variable.) Because the number of equations

equals the number of variables, these equations can be solved for the values of the variables (concentrations).

Using the equilibrium constant expressions, each term on the right side of the mass balance equation can be replaced with a term containing (Pb^{2+}) as follows:

$$(Pb^{2+}) = \frac{K_{sp}}{(Pb^{2+})} + \frac{K_{sp}(H^+)}{K_{a2}(Pb^{2+})} + \frac{2K_D K_{sp}^2 (H^+)^2}{(Pb^{2+})^2}$$

Inserting (H^+) = $1.00 \cdot 10^{-6}$ and the values of the equilibrium constants and rearranging gives:

$$(Pb^{2+})^3 = (Pb^{2+})[2.82\ x.10^{-13} + 8.44\ x\ 10^{-13}] + 4.98\ x10^{-23}$$

By trying various values of (Pb^{2+}) in this equation, it becomes apparent that the final term will be negligible. Therefore, $(Pb^{2+})^2 = 1.13 \cdot 10^{-12}$, and

$(Pb^{2+}) = 1.06 \cdot 10^{-6}$ mol·L^{-1}

Back substituting into the equilibrium constant expressions gives:

$(CrO_4^{2-}) = 2.66 \cdot 10^{-7}$ mol·L^{-1}

$(HCrO_4^-) = 7.96 \cdot 10^{-7}$ mol·L^{-1}

$(Cr_2O_7^{2-}) = 2.21 \cdot 10^{-11}$ mol·L^{-1}

The answers should be given to three significant figures.

b) A toxicologist wishes to know at what total dissolved chromium concentration (Cr_T) the equilibrium concentration of $HCrO_4^-$ equals that of $Cr_2O_7^{2-}$ in the human stomach. Supposing that stomach fluid can be represented as a dilute solution with pH = 3.00, calculate Cr_T.

In this case, we want to know Cr_T, the total dissolved Cr concentration at which ($HCrO_4^-$) = ($Cr_2O_7^{2-}$) at pH 3.00. The mass balance equation is:

$$Cr_T = (CrO_4^{2-}) + (HCrO_4^-) + 2(Cr_2O_7^{2-})$$

This equation also contains four unknown variables. The expressions for K_{a2} and K_D, as well as this equation and the constraint that ($HCrO_4^-$) = ($Cr_2O_7^{2-}$) give the four equations needed for solution. If we replace (CrO_4^{2-}) using the K_{a2} expression, we obtain:

$$Cr_T = 3.34 \cdot 10^{-7}(HCrO_4^-)/(H^+) + (HCrO_4^-) + 2(Cr_2O_7^{2-})$$

At pH 3.00, it is clear that the first term is negligible relative to the second. Furthermore, because we are interested in a situation where the third term is twice the second, it follows that the first term is

negligible also relative to the third. If we drop the first term and let the concentrations of $HCrO_4^-$ and $Cr_2O_7^{2-}$ be x, then

$Cr_T = x + 2x$, and $x = Cr_T/3$

To find Cr_T, we make use of the expressions for K_D and K_{a2}:

$$K_D K_{a2}^2 = 34.9 = \frac{(Cr_2O_7)}{(HCrO_4)^2} = \frac{(Cr_T/3)}{(Cr_T/3)^2} = \frac{1}{(Cr_T/3)}$$

So, $Cr_T = 0.0859\ mol \cdot L^{-1}$.

Note that the answer should be quoted to three significant figures. It might be argued that for *pH* = 3.00 the (H^+) concentration is known only to two figures, based on the rule that the number of significant figures in a logarithm is equal to the number of figures in the mantissa. However, in this problem the term in the mass balance equation that contains H^+ is negligible and H^+ cancels in the product, $K_D K_{a2}^2$. Consequently the precision of H^+ does not affect the precision of the answer.

An alert chemist might have come to the correct answer a little more efficiently by inspecting the K_{a2} expression and observing that CrO_4^{2-} must be negligible relative to $HCrO_4^-$ at *pH* 3.00. On this basis, the alert chemist would have omitted CrO_4^{2-} from the mass balance equation, saving a little time.

Problem 12. First Order Rate Processes and Radioactivity

In nature, the long-lived radioactive elements, Th and U, give rise to sequences of shorter-lived radioactive isotopes. If nuclear decay occurs in closed systems, activities of daughter nuclides become equal to parent activities on a time scale related to the daughter's half-life. Departures from this rule indicate that other processes in addition to radioactive decay are affecting the daughter's abundance. Opportunities to identify and study the rates of these processes arise.

In water from a lake, the rate of radioactive decay of dissolved ^{222}Rn (half-life, $t_{½}$, 3.8 d) is found to be 4.2 $atoms \cdot min^{-1} \cdot (100\ L)^{-1}$. All of this ^{222}Rn is produced by decay of dissolved ^{226}Ra ($t_{½}$ 1600 y), which has an activity of 6.7 atoms min^{-1} $(100\ L)^{-1}$. These activities do not change measurably with time. Because every atom of ^{226}Ra that decays produces an atom of ^{222}Rn, the deficit in ^{222}Rn activity implies that ^{222}Rn is being lost from the lake by an unknown process in addition to radioactive decay.

a) Calculate the concentration of ^{222}Rn in the lake in units of both atoms $(100L)^{-1}$ and moles L^{-1}.

Let λ_{222Rn} be the radioactive decay constant for ^{222}Rn in min^{-1} and (^{222}Rn) be the radon concentration. As is true for any first order rate constant, $\lambda = \ln(2)/t_{½}$. Thus $\lambda_{222Rn} = 0.693/3.8d = 0.18\ d^{-1}$ which is equal to $1.3\cdot10^{-4}\ min^{-1}$.

Since the rate of decay of ^{222}Rn is 4.2 atoms min^{-1} $(100L)^{-1}$, we obtain:

$$4.2\ atoms\cdot min^{-1}\cdot(100L)^{-1} = \lambda_{222Rn}(^{222}Rn) = (1.3\cdot10^{-4}\ min^{-1})(^{222}Rn)$$

and (^{222}Rn) = $3.2\cdot10^{4}$ atoms $(100L)^{-1}$. Dividing by Avagadro's number and by 100 gives $5.5\cdot10^{-22}$ moles$\cdot L^{-1}$. (Note what remarkably small concentrations can be measured by radioactivity!)

b) Supposing that the unknown process obeys a first order rate law, calculate the rate constant for this process in units of min^{-1}.

Since the activity of ^{222}Rn is not changing with time, its addition to the lake by ^{226}Ra decay must be exactly balanced by its loss through radioactive decay and the unknown first order process. Mass balance therefore requires that:

$$6.7\ atoms\cdot min^{-1}\ (100L)^{-1} = (\lambda_{222Rn} + k)(^{222}Rn)$$

where *k* is the rate constant for the unknown process. Solving gives: $k = 0.79\cdot10^{-4}\ min^{-1}$

c) Based on periodic properties of elements, is the unknown process most likely a biological, chemical or physical process?

Since Rn is an inert gas, it could be affected only by physical processes at temperatures and pressures found in lakes; it could be involved in no chemical or biological reactions. (In fact, the "unknown process" is known to be diffusion of Rn through the water/air interface and escape to the atmosphere).

d) ^{222}Rn decays exclusively by alpha emission. Identify its radioactive decay product (including the mass).

Alpha emission reduces atomic number by 2 and atomic mass by 4, so the product is ^{218}Po.

Problem 13.

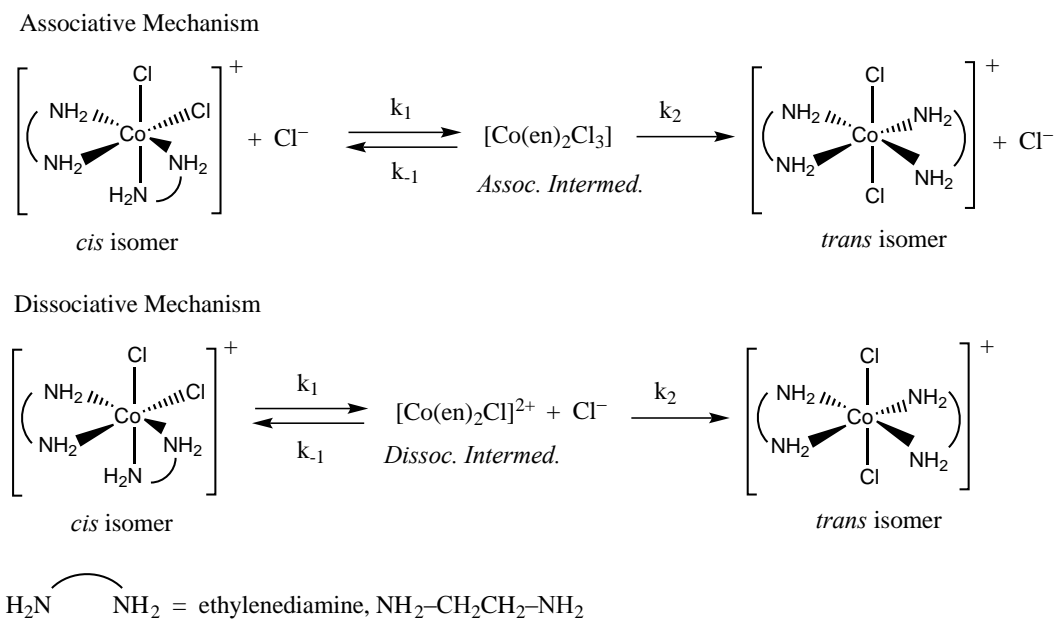

Kinetics and Mechanisms of Isomerization of an Octahedral Metal Complex

Coordination complexes of the transition metals can undergo a variety of reactions. Among these are electron transfer, substitution, rearrangement, and reaction at a coordinated ligand. Some of these reactions have been thoroughly studied and their mechanisms are generally well understood. This question examines the kinetics of the isomerization of a six-coordinate complex and uses the steady state approximation to develop rate laws for two possible pathways of reaction.

The *cis* isomer of the cation $[Co(en)_2Cl_2]^+$ (where en = ethylenediamine) can be converted to the *trans* isomer in the presence of Cl^- ion by two possible mechanisms: a) Associative and b) Dissociative.

a) For each of the mechanisms above derive the rate law using the steady state approximation.

This question was adapted from a problem by Burke Scott Williams, Claremont Colleges for the Virtual Inorganic Pedagogical Electronic Resource (VIPEr: www.ionicviper.org) and licensed under Creative Commons (Attribution, Share-Alike, Non-Commercial, 2009).

Associative mechanism:

k_1 step Rate = $k_1[cis][Cl^-]$

k_{-1} step Rate = k_{-1}[Assoc. intermed.]

k_2 step Rate = k_2[Assoc. intermed.]

Overall rate = k_2[Assoc. intermed.]

Steady state:

$$\frac{d[\text{Assoc.intermed.}]}{dt} = k_1[cis][Cl^-] - k_{-1}[\text{Assoc. intermed.}] - k_2[\text{Assoc. intermed.}] = 0$$

$$[\text{Assoc. intermed.}] = \frac{k_1[cis][Cl^-]}{k_{-1} + k_2}$$

$$\text{Overall rate} = \frac{k_1k_2[cis][Cl^-]}{k_{-1} + k_2}$$

Dissociative mechanism:

k_1 step Rate = $k_1[cis]$

k_{-1} step Rate = k_{-1}[Dissoc. intermed.][Cl^-]

k_2 step Rate = k_2[Dissoc. intermed.][Cl^-]

Overall rate = k_2[Dissoc. intermed.][Cl^-]

Steady state:

$$\frac{d[\text{Dissoc.intermed.}]}{dt} = k_1[cis] - k_{-1}[\text{Dissoc. intermed.}][Cl^-] - k_2[\text{Dissoc. intermed.}][Cl^-] = 0$$

$$[\text{Dissoc. intermed.}] = \frac{k_1[cis]}{(k_{-1} + k_2)[Cl^-]}$$

$$\text{Overall rate} = \frac{k_1k_2[cis]}{k_{-1} + k_2}$$

b) Show what happens to each of the rate laws when (i) the first step is rate-limiting and (ii) when the second step is rate-limiting.

For the associative mechanism —

If 1st step is rate-determining:

$k_2 + k_{-1} \gg k_2$ (because $k_2 >> k_{-1}$)

Rate = $k_1[cis][Cl^-]$

If 2nd step is rate-determining:

$k_2 + k_{-1} \gg k_{-1}$ (because $k_{-1} >> k_2$)

$$\text{Rate} = \frac{k_1 k_2 [cis][Cl^-]}{k_{-1} + k_2} = K_{eq} k_2 [cis][Cl^-]$$

For the dissociative mechanism —

If 1st step is rate determining, k_2 is large and so Rate = $k_1[cis]$

If 2nd step is rate determining, k_{-1} is large and so Rate = $K_{eq}k_2[cis]$

c) Derive an equation for the observed rate constant, k_{obs}, in each of the four cases.

k_{obs} = Rate/[cis]

For associative mechanism:

1st step is rate determining $k_1[Cl^-]$

2nd step is rate determining $K_{eq}k_2[Cl^-]$

For dissociative mechanism:

1st step is rate determining k_1

2nd step is rate determining $K_{eq}k_2$

d) Is it possible to tell which is the rate-determining step in the associative mechanism based on the observed rate law?

The associative mechanism is 1st order in Cl^-, but it is not possible to tell which step is rate-determining.

Problem 14. Metal Phthalocyanines: Mechanism of Reduction

Phthalocyanines and their metal complexes were discovered in 1920 by accident, when 1,2-dicyanobenzene (phthalonitrile) was heated in a copper jar. An amazingly thermally stable blue powder was collected. Besides thermal stability, metal phthalocyanines also have a property of being excellent catalysts of a number of oxidation reactions. This feature of phthalocyanines is due

to the ability of the dianionic phthalocyanine (Pc) ligand to stabilize metals in various oxidation states; this is illustrated by the following problem.

a)

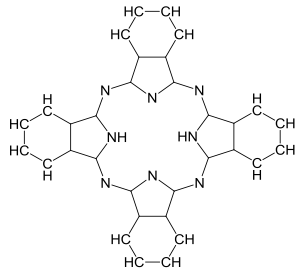

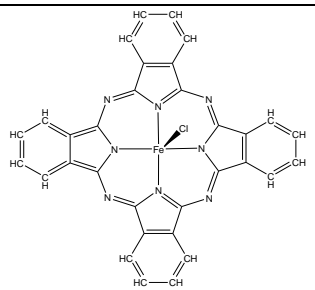

Given the atom connectivity in a metal-free phthalocyanine molecule provided below, draw the structure of iron(III) phthalocyanine chloride, with a correct pattern of double bonds.

b)

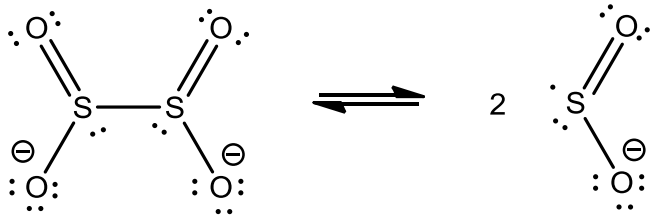

Dithionite anion occurs in aqueous solution at equilibrium with its monomer, SO_2^-, a free radical species. Draw the Lewis structure of dithionite anion and write a reaction of its dissociation into SO_2^-.

c) Another reduced sulfur species, sodium hydrosulfoxylate, $NaHSO_2$, is also known. Show which common sulfur species can be used to synthesize sequentially both a dithionite anion and a hydrosulfoxylate anion using suitable reducing agents.

$$SO_2 \xrightarrow{e^-} SO_2^{\bullet -} \xrightarrow{H^+,\ e^-} HSO_2^-$$

$$2\ SO_2^{\bullet -} \rightleftharpoons S_2O_4^{2-}$$

The reduction can be done electrochemically.

d) This question concerns the dithionite reduction of phthalocyanine complexes.

i. The following kinetic equation was obtained for the iron(III) phthalocyanine ($PcFe^{III}$) reduction to iron(II) phthalocyanine by dithionite:

$S_2O_4^{2-} + PcFe^{III} \rightarrow PcFe^{II}$ + sulfur containing products; the reaction is relatively fast.

$rate_1 = k\,[PcFe^{III}][S_2O_4^{2-}]$

ii. By contrast, for the iron(II) phthalocyanine reduction to iron(I) phthalocyanine the following kinetic equation was obtained:

$S_2O_4^{2-} + PcFe^{II} \rightarrow PcFe^{I}$ + sulfur containing products; the reaction is very slow.

$rate_2 = k\,[PcFe^{II}][S_2O_4^{2-}]^{0.5}$.

iii. For cobalt(II) phthalocyanine reduction with dithionite to Co(I) phthalocyanine, yet another kinetic equation could be obtained:

$S_2O_4^{2-} + PcCo^{II} \rightarrow PcCo^{I}$ + sulfur containing products; the reaction is slow.

$rate_3 = k_3\,[S_2O_4^{2-}]$

Propose mechanisms for the reactions above that would allow you to account for the difference in the observed kinetic orders.

i. $S_2O_4^{2-} + PcFe^{III} \rightarrow$ products (fast bimolecular one-step reaction; $PcFe^{III}$ is a strong enough oxidant to react with $S_2O_4^{2-}$ at a fast rate)

ii. $S_2O_4^{2-} \rightleftharpoons 2\,SO_2^-$

$PcFe^{II} + SO_2^- \rightarrow$ products (very slow: $PcFe^{II}$ is a poor oxidizing agent; rate limiting)

iii. $S_2O_4^{2-} \rightleftharpoons 2\,SO_2^-$ (slow; rate limiting)

$PcCo^{II} + SO_2^- \rightarrow$ products (fast)

Problem 15. Isotope Effects in Azo Coupling Reactions

Because chemical reactions depend principally on electrostatics, different isotopes of the same element generally have almost indistinguishable chemical properties. However, when the fractional difference in mass is large, the slight dependence of chemical properties on nuclear mass can result in perceptibly different reactivities. This is most commonly observed with isotopes of hydrogen, with compounds of protium (^1H) often displaying quantitatively distinct reaction rates compared with those of deuterium (^2H, abbreviated D) or tritium (^3H, abbreviated T). In particular, the

reduced masses of bonds to hydrogen, and thus the quantum mechanical zero-point energies of vibrations involving these bonds, $E_0 = \frac{1}{2}h\nu$, where

$\nu = \frac{1}{2\pi}\sqrt{\frac{k}{\mu}}$ with k being the force constant of the bond to H and μ = reduced mass = $\frac{m_1 m_2}{m_1 + m_2}$ with m_1 and m_2 the masses of the two bonded atoms, depend significantly on the mass of the hydrogen isotope. Heavier isotopes have larger reduced masses and lower zero-point energies. If a bond to hydrogen is broken during an elementary reaction, the vibrational frequency of the bond in the transition state, and hence its zero-point energy, is very low. Since compounds of all hydrogen isotopes therefore have similar or identical energies in the transition state, but heavier isotopes have lower energies in the reactants, compounds of protium will have a smaller activation energy and, therefore, react faster than those of deuterium or tritium. The ratio (k_H/k_D), called a *primary kinetic isotope effect* when a bond to hydrogen is broken, is often in the range of 5–8 at ambient temperatures. *Secondary kinetic isotope effects*, where a bond remote to the site of isotopic substitution is broken, are typically much smaller, usually with $k_H/k_D < 1.4$.

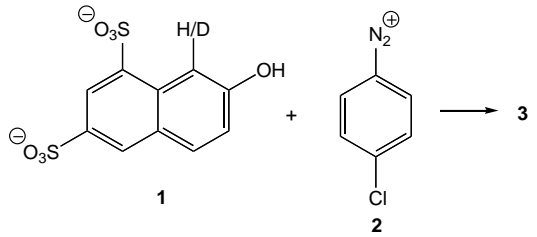

Kinetic isotope effects have proven invaluable in the study of reaction mechanisms because of their ability to shed light on the details of processes that make or break bonds to hydrogen. A classic example is the study of the reaction between 2-naphthol-6,8-disulfonate and 4-chlorobenzenediazonium ion to form a highly colored azo dye:

a)

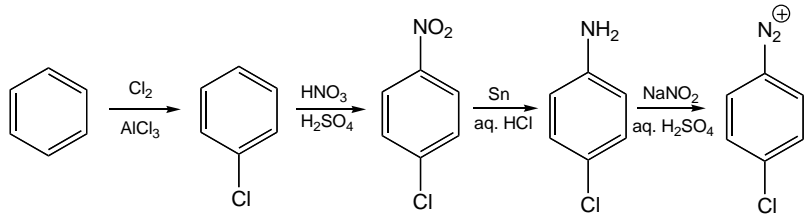

Propose a synthesis of 4-chlorobenzenediazonium ion **2** from benzene.

b)

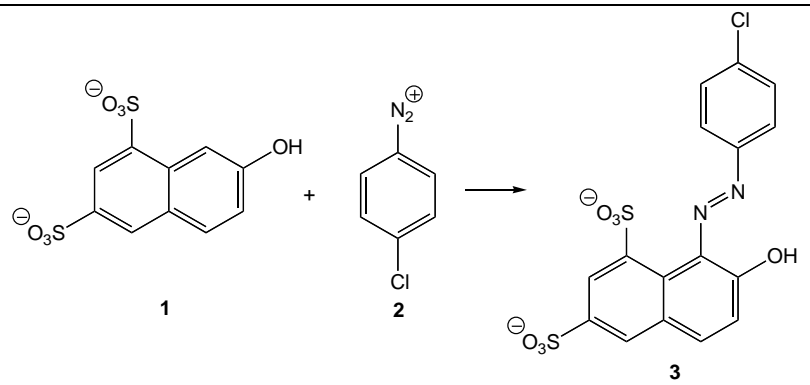

Propose a structure for compound **3** (with H in **1**), and explain the selectivity of the reaction.

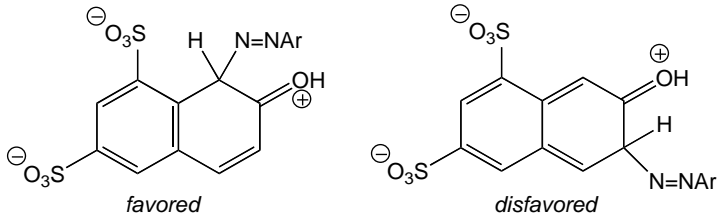

The phenol group is strongly activating and *ortho*, *para*-directing. However, in 2-naphthol, the activation is directed exclusively to the 1-position, not the 3-position. Attack by an electrophile (such as the diazonium ion) can form a highly stabilized species when it adds at the 1-position, while addition at the 3-position requires disrupting the aromaticity of the other ring:

c) The kinetics of the reaction between compound **1H** (compound **1** with hydrogen substitution) and compound **2** was studied in buffered aqueous solution (pH = 6.6) in the presence of variable amounts of pyridine. The reaction was found to be first order in both **1H** and in **2** under all conditions. Describe in detail the experiments by which one could measure the second-order rate constants and determine the order of the reaction in each reagent.

The product of the reaction is an azo dye and is much more intensely colored in the visible region of the spectrum than either of the reagents. One could thus measure the absorption of light at an appropriate wavelength as a function of time to determine the concentration of product as a function of time. It would be generally easiest to react **1** with **2** with one reagent (likely the diazonium ion) in > 10-fold excess over the other ("pseudo-first-order conditions"). Under these circumstances, the concentration of the excess reagent (**2**) would not change during the course of the reaction, and a plot of $\ln(|A_t - A_\infty|)$ as a function of t would be linear with a slope equal to $-k_{obs}$. (The linearity of the plot confirms the first-order dependence on **1**.) The reaction can be re-examined at different

concentrations of **2**; if the reaction is first-order in **2**, a plot of k_{obs} vs. [**2**] will be linear with a slope equal to the second-order rate constant k.

d)

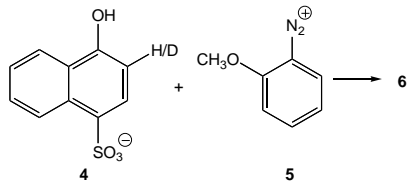

In the absence of pyridine, the reaction between **1H** with **2** is faster than the reaction of **1D** with **2** ($k_{\mathbf{1H}}/k_{\mathbf{1D}}$ = 6.55). In contrast, the analogous reaction between **4** and **5** shows no discernible isotope effect ($k_{\mathbf{4H}}/k_{\mathbf{4D}}$ = 0.97). Explain these results.

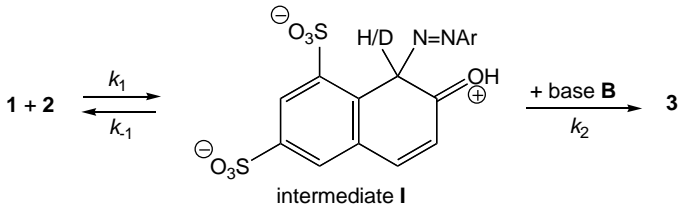

Electrophilic aromatic substitution is a two-step reaction involving an initial attack by the electrophile on the benzene ring and a subsequent removal of a proton by a base (illustrated below for the reaction of **1** with **2**):

Only step 2 involves breaking a bond to protium/deuterium, so only this step will show a primary isotope effect. Thus, in the reaction of **1** with **2**, this step is apparently rate-limiting and a significant kinetic isotope effect is observed. In contrast, in the reaction of **4** with **5**, it is apparently step 1 that is rate-limiting, and since that step does not involve breaking a bond to H/D, no kinetic isotope effect is observed. (The latter is most typical of electrophilic aromatic substitutions.) Which step is rate-limiting depends on the ratio of k_2 to k_{-1}. One might plausibly imagine that the steric bulk of the 8-sulfonate group in **1** makes expulsion of the diazonium ion more facile (higher k_{-1}) or impedes access to the proton by base (lower k_2), either of which would contribute to step 2 becoming rate-limiting.

e) The second-order rate constants of reaction of **1H** and **1D** with **2** are tabulated as a function of pyridine concentration in the table below. Account for the variation of rate and isotope effect with [py], both qualitatively and quantitatively. (The pyridine concentrations listed are those of the free-base form of pyridine, they have been corrected for the protonation of pyridine at *pH* 6.6).

[py], mol L^{-1}	$k_{\mathbf{1H}}$, L mol^{-1} s^{-1}	$k_{\mathbf{1D}}$, L mol^{-1} s^{-1}	k_H/k_D
0.0232	6.01	1.00	6.01
0.0467	11.0		
0.0931	22.4		
0.140	29.5		
0.232	46.8		
0.463	80.1		
0.576	86.1		
0.687	102.		
0.800	106.		
0.905	110.	30.4	3.62

Qualitatively, pyridine accelerates the second step (general base catalysis). Since this step is rate-limiting, this accelerates the overall reaction, but the effect becomes smaller at high [py] as the first step becomes increasingly rate-determining. Similarly, the isotope effect at low [py] is close to k_H/k_D for the second step, but as the first step becomes partially rate-limiting at high [py] the isotope effect is diminished (since step 1 does not show a primary isotope effect).

Quantitatively, the reaction scheme (given above in the answer to question 4) can be analyzed using the steady-state approximation on the intermediate **I**:

$$k_1[\mathbf{1}][\mathbf{2}] = k_{-1}[\mathbf{I}] + k_2[\mathbf{I}][\text{py}]$$

$$[\mathbf{I}] = \frac{k_1[\mathbf{1}][\mathbf{2}]}{k_{-1} + k_2[\text{py}]}$$

$$\text{rate} = k_2[\mathbf{I}][\text{py}] = \frac{k_1 k_2[\mathbf{1}][\mathbf{2}]}{k_{-1} + k_2[\text{py}]}$$

So the experimentally measured k is given by

$$k = \frac{k_1 k_2[\text{py}]}{k_{-1} + k_2[\text{py}]}$$

This can be most easily analyzed using a double-reciprocal plot, since

$$\frac{1}{k} = \frac{1}{k_1} + \frac{k_{-1}}{k_1 k_2} \bullet \frac{1}{[\text{py}]}$$

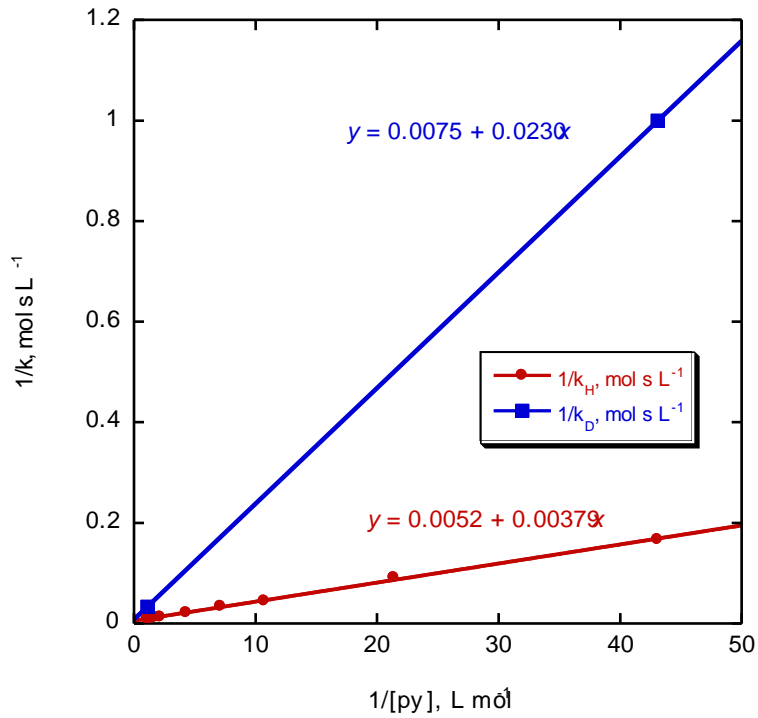

Plots of $1/k$ vs. 1/[py] for both **1H** (red circles) and **1D** (blue squares) are given below:

Thus, for the reaction of **1H**, k_1 = 193 L mol^{-1} s^{-1} and k_2/k_{-1} = 1.37 L mol^{-1}. (As is typical, one cannot determine either k_2 or k_{-1}, just their ratio.) Since k_1 is expected to have little isotope effect, the intercepts of the two plots should be close, as is observed. If the equilibrium isotope effect on K_1 is neglected, then the isotope effect on k_2 is given by the ratio of the slopes; $k_{2H}/k_{2D} \approx 6.1$, as expected close to what is observed at the lowest [py].

f) Predict the variation of the rate constant for the reaction of **4H** with **5** as pyridine concentration is increased.

Since reaction of **4** with **5** shows no isotope effect, step 1 must be rate-limiting. Acceleration of step 2 will therefore have no effect on the observed rate, and this reaction should not be catalyzed by pyridine. This was observed experimentally by Zollinger.

g)

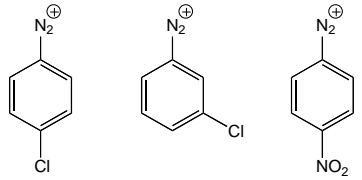

Explain the observed variation of the isotope effect of reactions of **1** with the structure of the diazonium salt used (all reactions in the absence of pyridine):

Diazonium ion:

k_{1H}/k_{1D}:	6.55	5.48	4.78

As the diazonium ion becomes more electrophilic (as one goes from left to right as drawn), its expulsion from the intermediate **I** should become slower. This increases the ratio k_2/k_{-1}, making step 1 increasingly rate-limiting. Since step 1 has little kinetic isotope effect, this will decrease the overall observed kinetic isotope effect.

Problem 16. Fluorescent Lamps: Heating Inert Gas Atoms by Electrons

Fluorescent lamps provide around 80% of the world's needs in artificial lighting. They consume several times less energy per light output than incandescent light bulbs, and hence are important in the fight to reduce world's energy consumption. Fluorescent lamps are filled with low pressure noble gas, such as argon, and also mercury vapor at even lower pressure. Electrical discharge in fluorescent lamps causes partial ionization of Hg, resulting in emergence of electrons and equal number of ionized Hg atoms. Collisions of electrons with neutral Hg atoms lead to the electronic excitation of the latter atoms, which emit UV light when decaying back to the ground state. The UV light strikes the glass surface of the tube covered with a phosphor, which produces a glow of visible light that we can see.

The electric field between the tube cathode and the anode continuously transfers energy to the electrons. The electrons redistribute the energy among themselves, quickly reaching the temperature on the order of 11,000 K. Similarly, neutral Ar atoms also quickly equilibrate thermally among themselves. However, because of a very large mass mismatch between electrons and argon, collisions between electrons and Ar atoms are extremely inefficient in transferring the electrons' energy to Ar atoms. Hence, the argon temperature in a tube is much lower than the electrons' temperature.

Using the steady state approximation, find the steady state temperature of neutral Ar gas in middle column of the fluorescent lamp, given that electrons' temperature, T_e, is 11,000 K and the temperature of the outer tube wall, T_{wall}, is 313 K.

In all calculations use the following specific parameters describing a typical fluorescent lamp having dimensions of 120 cm in length and 3.6 cm in radius, and Ar pressure of 3 Torr (1 Torr = 1 mm Hg; 1/760th of 1 atm pressure).

a) What is the total frequency, ν, of electron-Ar collisions in the tube having volume of $4.9\cdot10^{-3}$ m^3 and concentration of free electrons $n_e = 5.0\cdot10^{17}$ m^{-3}, if the mean collision time of an electron with Ar atoms is $\tau = 7.9\cdot10^{-10}$ s?

First, let's compute first lamp's volume and surface area: $V=\pi r^2 h=4.9\cdot10^{-3}$ m^3; $S=2\pi rh=0.27$ m^2. Next, we are told that **one** electron collides with an Ar gas within τ seconds, at the concentration of n_{Ar}. In a tube with volume V there are a total of $n_e\cdot V$ electrons. Hence, per given time duration, τ , we expect the number of electron-Ar collisions to be $n_e\cdot V$ times larger, compared with the one electron case. In terms of the collision frequency, $\nu=\frac{1}{\tau}n_e V = 7.9\cdot10^{27}$ s^{-1}

b) What is total rate of energy transfer from electrons to Ar in the tube, $J_{e\text{-}Ar}$, in Joule·s^{-1}? Assume that only a small fraction of electron's energy, $f_{e->Ar} = 2.5\cdot10^{-5}$, is transferred to an Ar atom per single collision, and the average energy of electrons and Ar atoms is $\frac{3}{2}k_B T$, where k_B is the Boltzmann constant and T is the corresponding temperature. Note that in a collision between an electron and Ar atom, the energy is transferred in both directions.

Assuming a linear drop of temperature from the tube center of the wall, the total thermal energy transfer rate from heated Ar gas in the middle to the tube wall is

$J_{Ar\to Wall} = k_{Ar}(T_{Ar} - T_{Wall})\frac{S_t}{R_{tube}}$, where κ_{Ar} is the thermal conductivity of argon, $\kappa_{Ar} = 1.772\cdot10^{-2}$ $J\cdot s^{-1}\cdot m^{-1}\cdot K^{-1}$, R_{tube} is the tube radius, $R_{tube} = 3.6$ cm, and S_t indicates the total area of the tube whose length is 120 cm.

The average energy of an electron is $\frac{3}{2}k_B T_e$ and of Ar is $\frac{3}{2}k_B T_{Ar}$. In each collision, the **net** energy transfer from *e* to Ar is $f\cdot(\frac{3}{2}k_B)(T_e - T_{Ar})$, because the transfer of energy occurs in both directions. Furthermore, the number of electron-Ar collisions per second is $n_e\cdot V/\tau$, as worked out in (a). Hence, per unit time, the total energy transfer rate in the tube from *e* to Ar is,

$J_{e->Ar} = \frac{n_e V}{t} f \frac{3}{2} k_B (T_e - T_{Ar})$, in units of [J*$s^{-1}$]

c) At the steady state, derive an expression for the temperature of the neutral Ar gas in the fluorescent lamp tube, T_{Ar}.

At steady state, all energy which is transmitted from electrons to Ar should be further transmitted to the wall, so there is no energy accumulation or depletion in the Ar gas. Hence, we should request a balance of the in and out energy transfer rates, $J_{Ar\text{->}Wall} = J_{e\text{-}Ar}$. After substituting the expressions for $J_{Ar\text{->}Wall}$ and $J_{e\text{-}Ar}$, we solve this equation for T_{Ar}, to obtain,

$$T_{Ar} = \frac{2\kappa T_{Wall} S\tau + 3n_e V f k_B T_e R_{tube}}{2\kappa S\tau + 3n_e V f k_B R_{tube}} \text{ in units of [K]}$$

Plugging these and other given parameters into the expression derived, we obtain that T_{Ar}=377 K in the center of the fluorescent lamp. Notice that this temperature is much lower than the temperature of electrons at 11,000 K. Electrons transfer heat to Ar, however, this process is inefficient, and this energy quickly flows out as heat to the outside, providing a stable steady state situation.

d) Compare the energy loss through the heat transfer by Ar atoms to the tube walls with the total energy input of a 40 W fluorescent lamp (1W = $J \cdot s^{-1}$).

The heat loss through argon can be calculated using, $J_{Ar\text{->}Wall} = k_{Ar}(T_{Ar} - T_{Wall})\frac{S}{R_{tube}}$, resulting in

$J_{e\text{->}Ar}$=17.1 $J \cdot s^{-1}$=17.1 W, which is approximately 50% of the energy consumed by the lamp, 40 W. It turns out that the overall efficiency of electrical energy conversion to light is only 15 % (because of additional losses), which is still several fold higher than the 2.5 % efficiency of the regular light bulb.

e) Recalculate T_{Ar} for the Ar pressures of 1 and 10 atmospheres, respectively. The only change in the parameters above will be in τ , which is inversely proportional to the pressure, $\tau \sim P^{-1}$. The thermal conductivity of Ar, κ_{Ar}, is independent of pressure in this regime of pressures.

Using the expression for T_{Ar} derived in (c), and proportionally decreasing τ because of higher pressures, we find T_{Ar}=6785 K for P_{Ar}=1atm and T_{Ar}=10346 K for P_{Ar}=10 atm. Hence, at higher neutral gas pressures, neutral atoms are found much closer to thermal equilibrium with the hot electron gas at 11,000 K. The reason for this is more efficient energy transfer rate from electrons

to atoms due to more frequent collisions (because of larger number of Ar atoms), while the energy dissipation due to heat transfer stays roughly the same.

Note: This calculation does not take into account that the temperature of electrons will be around 5000 K to 6000 K in tubes at high Ar pressure, because of more efficient cooling since energy transfer to the Ar gas is enhanced. So to accurately solve the problem at high pressures, these new values for the electron gas temperature would need to be assumed and the calculation needs to be redone with this new T_e.

Problem 17. Molecular Motors

Molecular motors are ubiquitously used by cells for many purposes, including transporting various cargos from one part of the cell to another. One important motor protein is kinesin, which walks on filamentous tubes called microtubules made of another protein tubulin. In fact, kinesin is an enzyme, an ATPase, powered by hydrolysis of adenosinetriphosphate, ATP.

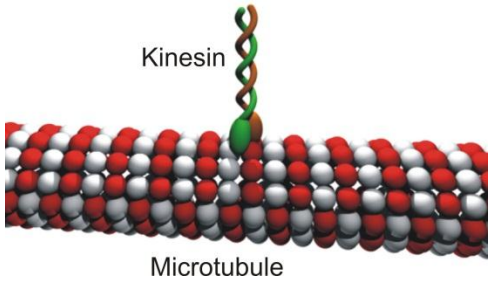

Consider placing a macroscopically long microtubule into a solution of free kinesin, P_{free}, with the concentration $[P_{\text{free}}]$ and assume that there is equilibrium between tubule-bound kinesin (P_{bound}), free kinesin and binding sites (*Site*) available on the surface of the microtubule:

$$P_{\text{bound}} \rightleftharpoons P_{\text{free}} + Site$$

The occupancy of single binding sites by kinesin molecules is governed by the law of mass action:

$$K_d = \frac{[P_{free}][Site]}{[P_{bound}]}$$

where $[Site]$ is the total concentration of binding sites on the microtubule, $[P_{\text{bound}}]$ is the concentration of the kinesin molecules bound to the microtubule, and K_d is the equilibrium

constant.

When the kinesin molecule is bound to a microtubule, it moves unidirectionally along its surface with a speed, v = 640 nm/s.

Imagine a geometric plane, which is oriented perpendicular to the microtubule and intersects the microtubule at some specific position along the tube. This plane is called a cross section. Estimate the rate of passage of kinesin molecules through an arbitrary cross section of the microtubule in units of kinesin molecules per second. This rate of passage of kinesin molecules is related to the rate at which the microtubule–derived nanomotor moves in one or another direction. Use the following information:

- There are n = 16 kinesin binding sites per each l = 5 nm length of the microtubule.
- Kinesin molecules move independently of each other.
- Assume that kinesin molecules bound on the microtubule sites and free kinesin molecules in solution are in a dynamic equilibrium.
- Use the following parameters: $K_d = 0.5 \cdot 10^{-6}$, $[P_{\text{Free}}]$ = 100 nM, and $[Site]$ = 10 μM.

Consider an imaginary cross section plane cutting the microtubule, and ask how many motors will pass through it during some time, t. Then, it follows that any motor which is found within a distance of vt from the cross section plane at the given instant of time will cross the plane within the subsequent time duration, t. Hence, the total number of motors crossing the wall during time t is (line-density of motors)·(length of vt), leading to $r_M vt$, where ρ_M is the linear density of motors, in units of number of motors per nm. To obtain the rate of passage of motors per unit time, we divide the latter expression by τ, resulting in the rate of passage of motors through a cross section per unit time as, $J = r_M v$.

Next, we have to find ρ_M. From the mass action law, the concentration of bound motors is, $[M_{bound}] = \frac{[M_{Free}]*[Site]}{K_d} = \frac{0.1[mM]*10[mM]}{0.5[mM]} = 2\ [mM]$. This means that the fraction of occupied sites on the microtubule is, $f = \frac{[M_{bound}]}{[Site]} = \frac{2[mM]}{10[mM]} = 0.2$. Per l=5 nm, there are 16 kinesin binding sites, but only 20% of them are occupied by kinesins at equilibrium. Hence, the line density of motors is $r_M = 0.2 * \frac{16}{5\ \text{nm}} = 0.64\ [\text{nm}^{-1}]$. Substituting into $J = r_M v$, we obtain

$J = 0.64\ [\mathrm{nm}^{-1}] * 640\ [\frac{\mathrm{nm}}{s}] = 410\ [\mathrm{s}^{-1}]$. Consequently, 410 motors pass through the cross section of the microtubule per second.

Problem 18. Particles in a Box Problem and Conjugated Polyenes

The energy levels of π-electrons in molecules with conjugated bonds can be calculated with varying degrees of accuracy, depending on the complexity of the model. The most sophisticated and accurate approaches involve complex theoretical methods for solving the multi-particle Schrödinger equation. A simplified yet still powerful approach is to treat the π-electrons as independent "particles in a box." This model is useful for determining the energies of π-electrons and the electronic spectra of such molecules as ethylene or molecules with conjugated double bonds. In this problem, use the "particle in a box" model to describe the π-electron states of ethylene as well as linear and cyclic conjugated molecules.

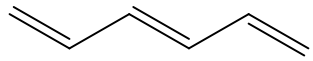

The particle in a box model yields the energy levels for π-electrons by treating them as moving freely along the length of the conjugated π-bonds. An example of a hydrocarbon with a non-branched chain of conjugated π-bonds is *trans*-1,3,5-hexatriene shown below.

trans-1,3,5-hexatriene

The allowed quantum states occur for electronic wavefunctions that have wavelengths of $\lambda = nL/2$, where n is an integer starting with $n = 1$ and L is the length of the molecule. The effective molecule lengths are $L = 289$ pm for ethylene and $L = 867$ pm for *trans*-1,3,5-hexatriene. The allowed energy states for the π-electrons are given by Eq. 1.

$$E_n = \frac{n^2 h^2}{8 m_e L^2} \qquad \text{(Eq. 1)}$$

In Eq. 1, n is the quantum number for the energy state and is an integer between 1 and ∞, h is the Planck's constant in J·s, m_e is the mass of the electron in kilograms and L is the length of the box in meters. Use two significant figures for your calculations.

a) Use the particle in a box model to determine the following:

i. the first two energy levels for the π-electrons in ethylene;

Ethylene states are $E_n=n^2\cdot 7.2\cdot 10^{-19}$ J

$E_1= 7.2\cdot 10^{-19}$ J

$E_2=4\cdot 7.2\cdot 10^{-19}$ J = $2.9\cdot 10^{-18}$ J

ii. the first four energy levels for the π-electrons in 1,3,5-hexadiene.

1,3,5-hexatriene states are $E_n=n^2\cdot 8.0\cdot 10^{-20}$ J

$E_1= 8.0\cdot 10^{-20}$ J

$E_2=4\cdot 8.0\cdot 10^{-20}$ J = $3.2\cdot 10^{-19}$ J

$E_3=9\cdot 8.0\cdot 10^{-20}$ J = $7.2\cdot 10^{-19}$ J

$E_4=16\cdot 8.0\cdot 10^{-20}$ J = $1.3\cdot 10^{-18}$ J

b) For each species, fill the energy levels with the π-electrons, keeping in mind the Pauli principle for electron pairing. Identify the quantum number *n* of the highest occupied energy level of each species.

Ethylene has 2 π-electrons, so the n=1 state is the highest occupied level. Hexatriene has 6 π-electrons and the n=3 state is the highest occupied level.

c) Use the highest occupied and lowest unoccupied energy levels to predict the wavelength of light that can be used to excite a π-electron from the highest energy occupied state to the lowest energy unoccupied state for each species.

The energy gap between the highest occupied state and the lowest unoccupied state corresponds to the energy of the maximum wavelength of the light that can excite the π-electrons. For ethylene, $\Delta E=2.2\times 10^{-18}$ J, which corresponds to $\lambda=hc/\Delta E$ = 92 nm. For hexatriene, $\Delta E=5.6\times 10^{-19}$ J and λ=350 nm.

d)

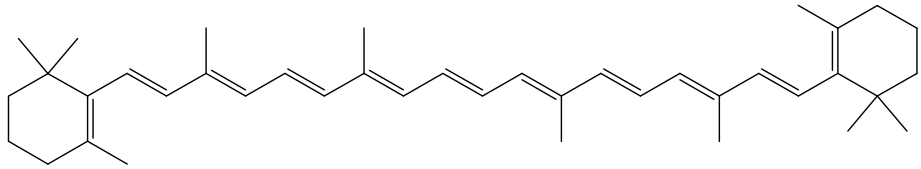

The molecule in carrots that makes them appear orange is β-carotene. Use the particle in a box model to predict the energy gap between the highest occupied state and the lowest unoccupied state. Use this energy to determine the maximum wavelength for absorption of light by β-carotene. Use a length for β-carotene of L = 1850 pm.

trans-β-carotene

The π-electron energy levels of β-carotene have values of $E_n=n^2\times1.8\times10^{-20}$ J. β-carotene has 22 p-electrons so the energy gap for absorption of light is $\Delta E=E_{12}-E_{11}$. The wavelength for this absorption is λ=490 nm, which is in the blue region of the visible spectrum. Absorption of blue light gives carrots their orange appearance.

Some molecules have cyclic conjugated π-systems. Benzene and coronene are examples of such molecules.

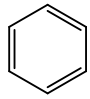

benzene

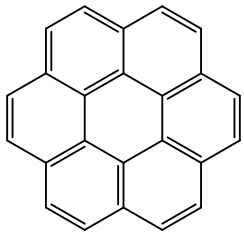

coronene

For molecules with "circular" π-electron distributions, the quantized energy levels are given by Eq. 2.

$$E_n = \frac{n^2h^2}{8\pi^2 m_e R^2} \qquad \text{(Eq. 2)}$$

In this case, the quantum number *n* has integer values between 0 and ±∞ and *R* is the radius of the ring in meters. Unlike the linear particle in a box problem, the circular problem allows for both positive and negative integer values for *n* for clockwise and counterclockwise motion. Also, for the circular problem, *n* = 0 is an eligible quantum state. For this problem, assume that the ring radii are 139 pm for benzene and 368 pm for coronene.

e) Describe the benzene's π-electron system using the particle-in-the-ring equation for energy levels. Draw a diagram depicting all occupied energy levels as well as the lowest-unoccupied energy level. When building the energy levels, keep in mind the Pauli principle for electron pairing and that there may be several states with the same energy referred to as degenerate states.

Make sure that you use the right number of π electrons. Use two significant figures in your answers.

The quantum number *n* could be zero, then ±1, ±2, etc. Benzene has 6 π electrons, so the first three energy levels are occupied.

$E_n = n^2\hbar^2/2m_eR^2 = n^2\times3.2\times10^{-19}$ J.

The energy levels will be

$E_0 = n^2\hbar^2/2m_eR^2 = 0$ (single),

$E_1 = \hbar^2/2m_eR^2 = 3.2\times10^{-19}$ J (double-degenerate), the highest occupied energy level,

$E_2 = 4\,\hbar^2/2m_eR^2 = 1.3\times10^{-18}$ J (double-degenerate), the lowest unoccupied energy level.

f) Now, draw a similar energy level diagram for coronene and calculate the quantized energy values for the occupied energy levels and the lowest unoccupied energy level. Use two significant figures in your answers.

$E_n = n^2\hbar^2/2m_eR^2 = n^2\times4.5\times10^{-20}$ J.

Coronene has 24 π electrons, so the first 12 orbitals are occupied. The energy levels are

$E_0 = \hbar^2/2m_eR^2 = 0$ (single),

$E_1 = \hbar^2/8m_eR^2 = 4.5\times10^{-20}$J (double-degenerate),

$E_2 = 4\,\hbar^2/8m_eR^2 = 1.8\times10^{-19}$J (double-degenerate),

$E_3 = 9\,\hbar^2/8m_eR^2 = 4.1\times10^{-19}$J (double-degenerate),

$E_4 = 16\,\hbar^2/8m_eR^2 = 7.2\times10^{-19}$J (double-degenerate),

$E_5 = 25\,\hbar^2/8m_eR^2 = 1.1\times10^{-18}$J (double-degenerate),

$E_6 = 36\,\hbar^2/8m_eR^2 = 1.6\times10^{-18}$J (double-degenerate), the highest occupied energy level,

$E_7 = 49\,\hbar^2/8m_eR^2 = 2.2\times10^{-18}$J (double-degenerate), the lowest unoccupied energy level.

g) Calculate the energy gaps between the highest occupied and lowest unoccupied energy levels for benzene and coronene.

Benzene: $\Delta E = 9.5\times10^{-19}$J; coronene: $\Delta E = 5.9\times10^{-19}$J.

h) Predict whether benzene or coronene is colored. The recommended way is to determine the longest wavelength of light absorption in nanometers (with two significant figures) for each

molecule assuming that the electronic transition responsible for it is one between highest occupied and lowest unoccupied energy levels of each particular molecule.

$\lambda = c/\nu = hc/\Delta E$ for each species, yielding λ=210 nm for benzene and λ=340 nm for coronene. Benzene is colorless because the absorption is in the UV range (λ<300-350 nm). Coronene absorbs near the visible range, so it is colored.

Problem 19.

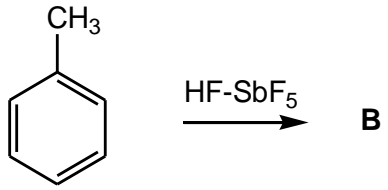

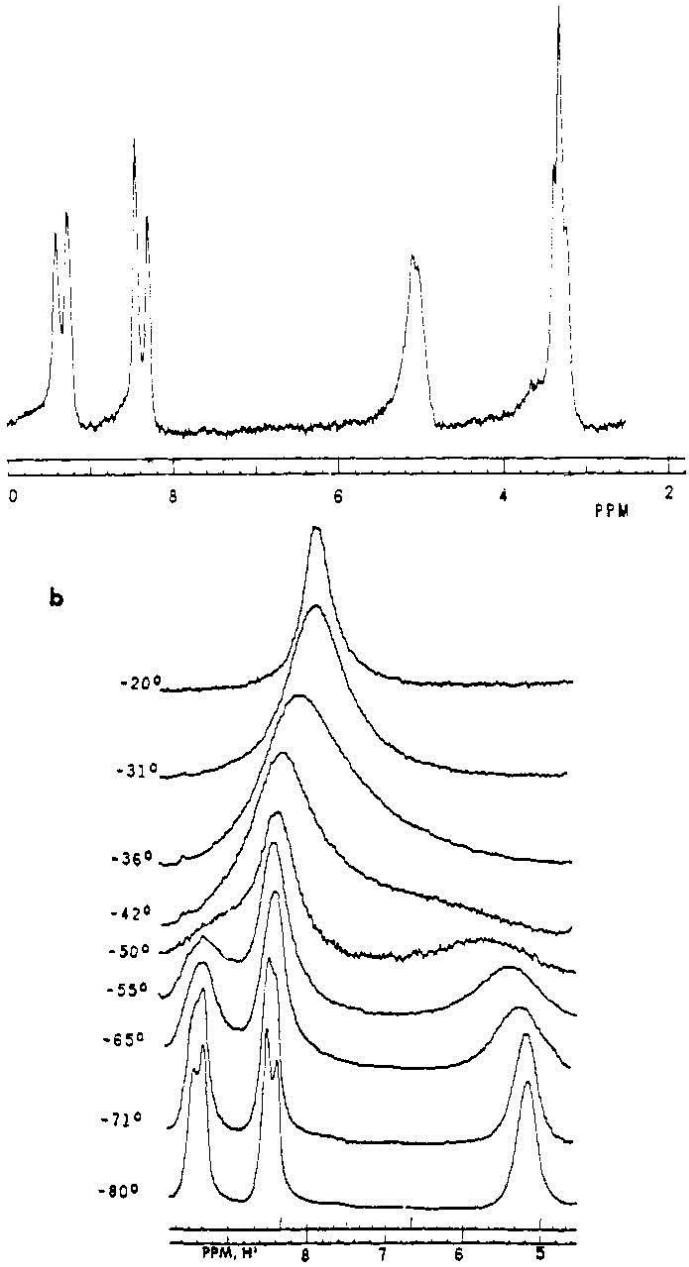

Toluene in a Superacid Solution

Dissolving toluene in a mixture of HF–SbF_5 generates species **B** which has a temperature dependent ^{1}H NMR spectrum (60 MHz) shown below. The upper figure shows the entire spectrum at –97 ^{o}C with the following parameters (chemical shifts are given in the ppm scale, δ: 9.38 (d, 2H), 8.40 (d, 2H), 5.05 (m, 2H), 3.30 (t, 3H). The lower figure shows the signals from the upper figure in the range of 5–10 ppm as the temperature is raised.

0
8
6
4
2
PPM
b
-20°
-31°
-36°
-42°
-50°
-55°
-65°
-71°
-80°
PPM, H¹
8
7
6
5

a)

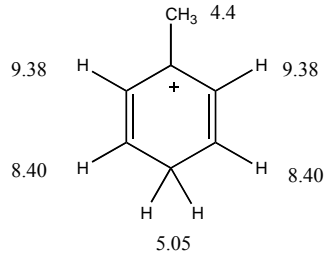

Provide a structure for **B** consistent with the –97 °C spectrum.

b) Assign each of the peaks in the –97 °C spectrum to the corresponding proton(s) in your structure for **B**.

See (a) above.

c)

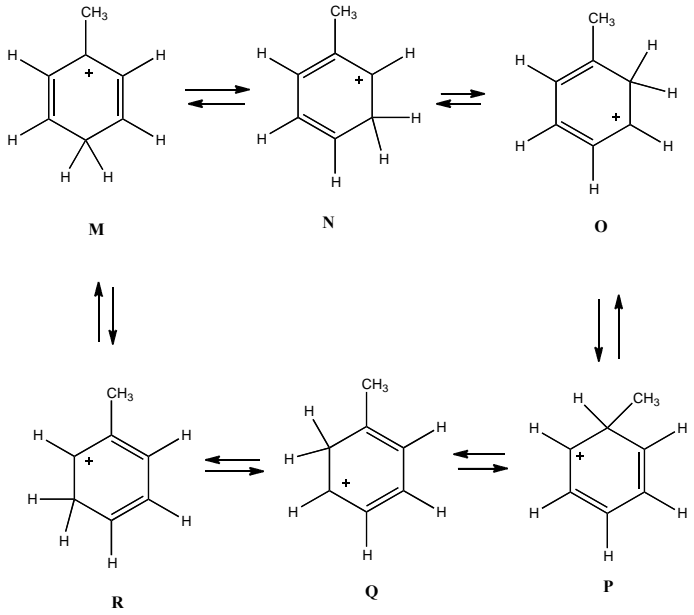

Provide structures and/or chemical equations that explain why the spectrum changes with increasing temperature. Label your structures.

All of the aromatics protons and those of the CH_2 group exchange through a series rapid 1,2 shifts providing the species shown below.

d) On the basis of the data provided and theoretical considerations, predict qualitatively the relative stabilities of your structures.

M<O, Q<N, R<P

e)

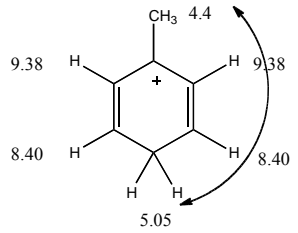

The peak at 3.30 ppm in the –97 °C spectrum corresponds to a methyl group. Why is it a triplet (J = 4.4Hz)?

The methyl group signal is split by long-range coupling to the CH_2 group. Note that the 9.38 peak is a doublet and thus is coupled only to the 8.40 peaks; its coupling to the methyl group is not resolved.

Problem 20. Mechanism of Catalysis by Lactate Dehydrogenase

The structures of the 20 amino acids found in proteins are shown in the Figure at the end of this problem.

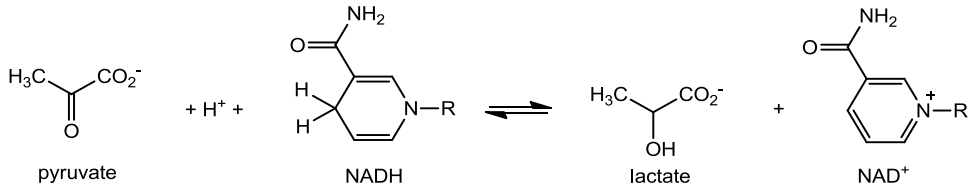

The enzyme lactate dehydrogenase (LDH) catalyzes the reversible reduction of pyruvate anion to lactate anion, with NADH as the reducing agent. The reaction is formally the transfer of hydride ion (H^-) from NADH to pyruvate:

The enzyme also catalyzes a reaction of sulfite (SO_3^{2-}) and NAD^+:

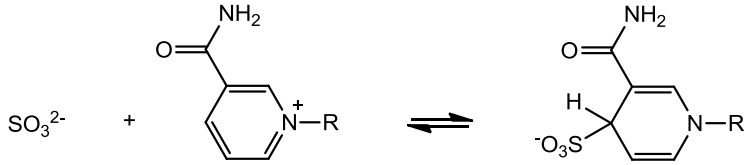

The structure of the substrates pyruvate and NADH bound in the active site of LDH is shown schematically in Scheme 1. Several key amino acid residues in the active site are indicated. The dotted lines between fragments of LDH indicate weak intermolecular interactions among groups in the active site.

Scheme 1

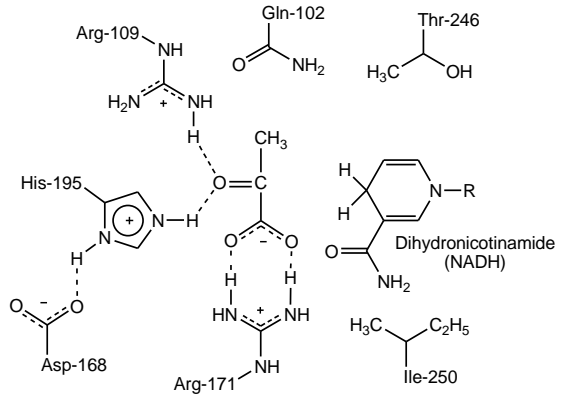

The *pH* dependence of the rate of the reactions catalyzed by LDH was determined with pyruvate and NADH as the substrates for the forward reaction, and with lactate and NAD^+ as the substrates for the reverse reaction. The data indicate the participation in catalysis of a group with $pK_a = 7$, which corresponds to His-195 of LDH.

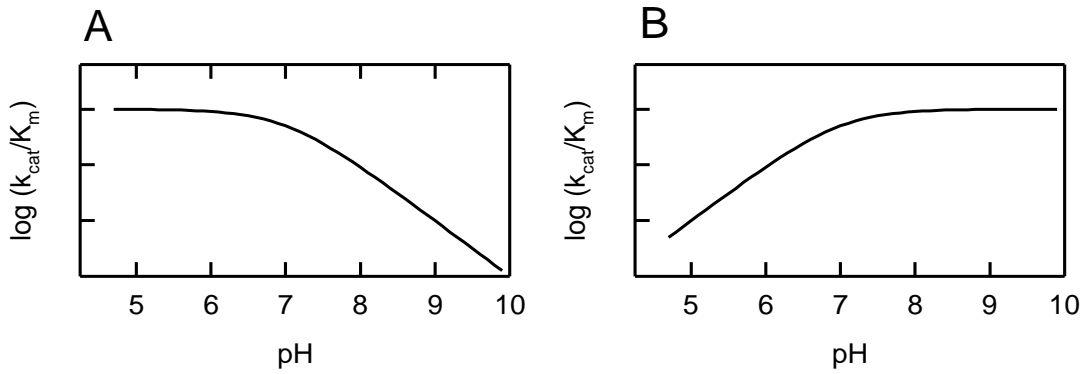

The *pH* vs. reaction rate [$\log(k_{cat}/K_m)$] curves were different depending on whether the rate of the forward (pyruvate + NADH) or reverse (lactate + NAD^+) reaction was measured, as shown in Figure below.

a) Which curve in the Figure above corresponds to the reaction with pyruvate and NADH? Which curve corresponds to the reaction with lactate and NAD^+?

Curve A is the reaction with pyruvate, and curve B is the reaction with lactate.

Since the reaction with pyruvate involves acid as a reagent, at lower *pH* values one might expect faster reaction rates. According to Scheme 1, His-195 acts as an acid, by donating a proton to pyruvate. Thus, for the reaction with pyruvate, His-195 must be protonated at the start of the reaction. His-195 will be protonated at low *pH*, and the rate of the reaction will be highest at low *pH*, as in curve A.

For the reverse reaction, His-195 acts as a base to remove a proton from lactate. In this case, His-195 must be deprotonated at the start of the reaction. The reaction rate is greatest at high *pH*, as in curve B.

As shown in Scheme 1, the side chains of Arg-109 and His-195 are very close to the carbonyl group of pyruvate.

b) What type of weak intermolecular interactions exists between Arg-109 and the carbonyl group of pyruvate, and between His-195 and the carbonyl group of pyruvate? What is the electronic basis of this interaction?

Hydrogen bonds. The carbonyl group is polarized, with a partial negative charge on the oxygen. The partial negative charge is attracted electrostatically to the positively charged His-195 and Arg-109.

The side chain of Ile-250 lies directly below the plane of the dihydronicotinamide ring of NADH (Scheme 1).

c) What type of intermolecular interaction would the side chain of Ile-250 make with NADH?

Ile-250 can be involved in dispersion interactions with the dihydronicotinamide ring. The instantaneous dipole in Ile-250 that arises due to spontaneous fluctuations of electron density induces a dipole in the dihydronicotinamide, and the two dipoles interact.

The function of Arg-109 in catalysis by LDH was investigated by site-directed mutagenesis. Arg-109 was changed to glutamine, and the catalytic activity of the mutant enzyme was studied. The results were:

- The rate of the (pyruvate + NADH) reaction catalyzed by the mutant enzyme was 1400-fold less than the reaction catalyzed by the wild-type enzyme.
- The ability of the mutant enzyme to bind pyruvate in the active site was also reduced, but by only about 15-fold compared to the wild-type enzyme.
- The rate of the reaction of sulfite with NAD^+ was unaffected by the mutation.

d) Given the observations above, what is the function of Arg-109 in catalysis by LDH?

The Arg-109 end group increases the polarization of the carbonyl group of pyruvate, making it more susceptible to reaction with hydride. This accounts for the great decrease in reaction rate when Arg-109 is mutated to glutamine. This polarization is irrelevant for the sulfite reaction, so that reaction is unaffected by the mutation. Arg-109 is unlikely to be the acid that protonates pyruvate, since it is a very weak acid (pKa ~ 12.5). His-195 is more acidic (see above).

Arg-109 also seems to assist in binding pyruvate in the active site, as indicated in the figure and reflected in the 15-fold reduction in binding affinity for pyruvate.

The side chain of Asp-168 is thought to interact non-covalently with the side chain of His-195 (see Scheme 1). Two hypotheses were proposed for the function of Asp-168 in catalysis by LDH:

1) The interaction between Asp-168 and His-195 might serve to hold the His-195 in the correct position to interact with pyruvate.

2) The interaction between Asp-168 and His-195 might serve to polarize His-195, which would make His-195 a stronger base.

To test these possibilities Asp-168 was changed to Ala (Mutant 2), and to Asn (Mutant 1), and the catalytic properties of the mutant enzymes were compared to those of the wild-type enzyme.

The results are summarized in the following table:

Constant	Wild-type (Asp-168)	Mutant 1 (Asn-168)	Ratio: Wild-type / Mutant 1	Mutant 2 (Ala-168)	Ratio: Wild-type / Mutant 2
Forward reaction:					
K_m (pyruvate), mM	0.06	10	0.006	3.3	0.018
k_{cat}, s^{-1}	250	20	12.5	5.5	45
k_{cat}/K_m, $M^{-1}\cdot s^{-1}$	$4.2\cdot10^6$	$2\cdot10^3$	2080	$1.7\cdot10^3$	2500

Reverse reaction:					
K_m (lactate), mM	40	120	0.33	80	0.5
k_{cat}, s^{-1}	9	0.12	75	0.09	100
k_{cat}/K_m, $M^{-1}\cdot s^{-1}$	$2.2\cdot10^2$	1	225	1.13	200

e) Given the facts above, which of the proposed functions, (1) or (2), of Asp-168 is better supported by the data?

The conclusion from this set of experiments is that hydrogen bonding between Asp-168 and His-195 must polarize His-195 and make it a stronger base than it would be otherwise. This is reflected in the fact that the pK_a of His-195 = 7 (see above), is somewhat greater than expected for a His residue (pK_a for His is ~6.0).

Asn should be able to form a hydrogen bond to His-195 similar to that of Asp, but that would be a weaker bond since Asn side chain is neutral whereas it is negatively charged in Asp. On the other hand, Ala is unable to form such a hydrogen bond. If the only function of Asp-168 were to hold His-195 in the proper orientation for reaction, then one would predict that the Asn mutant would be significantly more active than the Ala mutant, which is not observed.

The 20 amino acids found in proteins (side chains are shaded in gray).

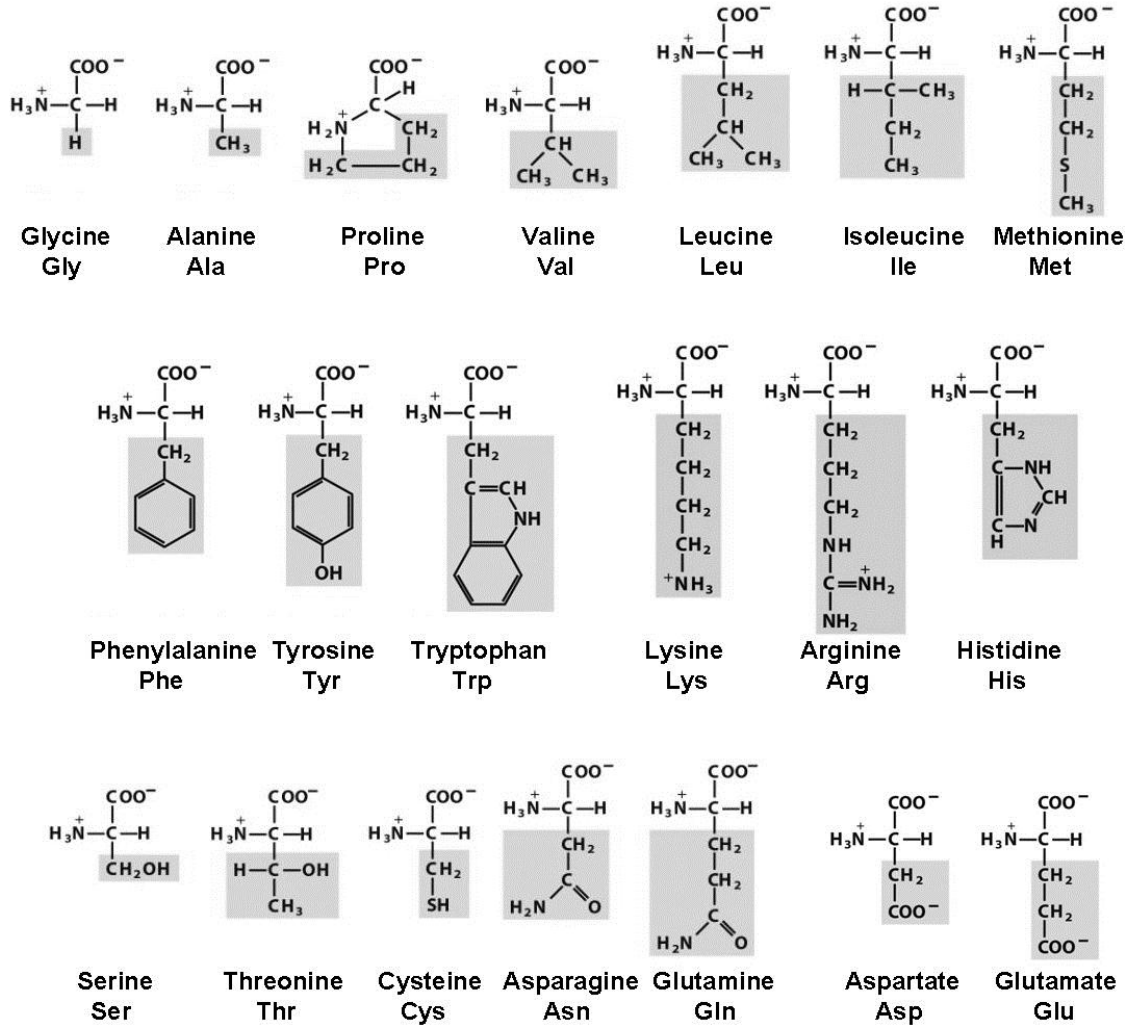

Problem 21. Substrate Specificity of Subtilisin

See the Figure in Problem 20 for the structures and 3-letter abbreviations of amino acids.

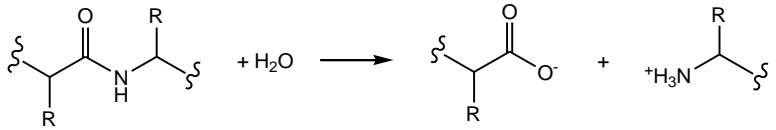

Subtilisin is a serine protease produced by the bacterium *Bacillus amyloliquefasciens* that catalyzes hydrolysis of peptide bonds in proteins:

More generally, serine proteases catalyze transfer of an acyl group from a donor molecule such as an amide or ester R(C=O)-L, to an acceptor nucleophile (Nuc) such as water:

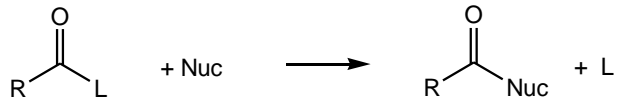

The Figure below shows a schematic of a peptide substrate bound in the active site of subtilisin (the gray surface represents the enzyme itself). Ser_{221} and His_{64} are two amino acid residues in the active site that are essential for catalysis of peptide bond hydrolysis.

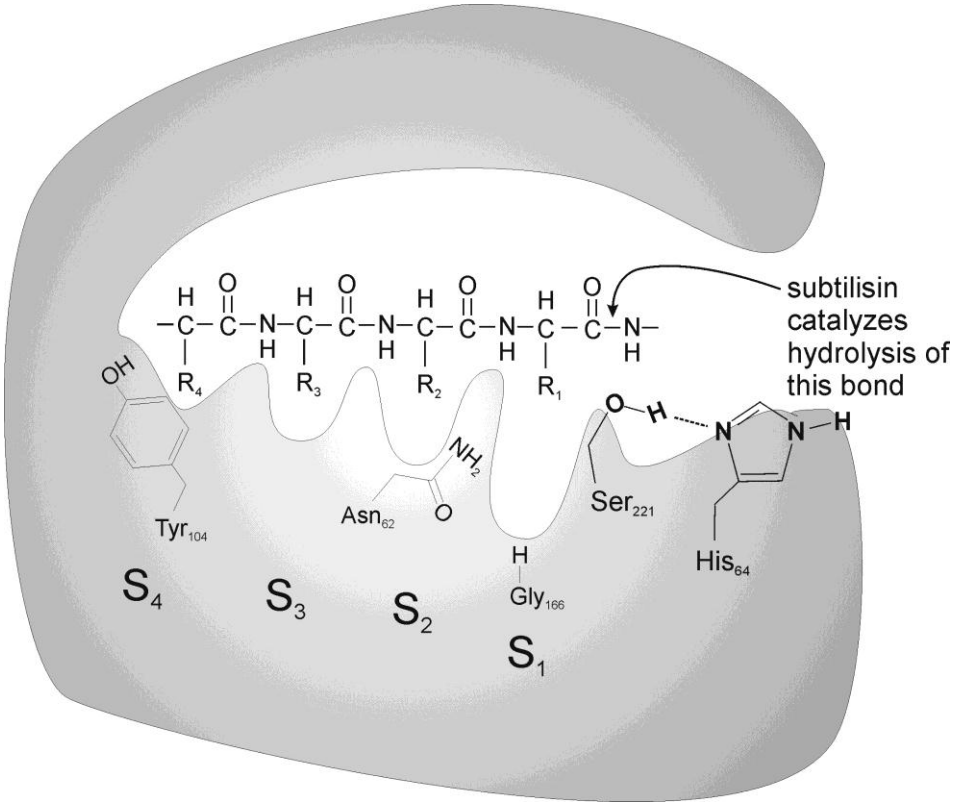

Subtilisin has an extensive substrate binding site in which are bound four amino acid residues on the N-terminal side of the peptide bond that is hydrolyzed. The side chains of these four residues are bound in four "subsites" in the enzyme, called S_1–S_4. Amino acid residues of subtilisin whose side chains project into the sub-sites are indicated in the Figure above: Gly_{166} in subsite S_1, Asn_{62} in subsite S_2, and Tyr_{104} in subsite S_4. The chemical and structural properties of these residues from the enzyme determine which peptide substrates are bound and hydrolyzed by the subtilisin.

The peptide-*p*-nitroanilide substrate with the sequence: **Ala-Ala-Pro-Phe-*p*-nitroanilide** is hydrolyzed rapidly by subtilisin because the four amino acid residues in the substrate fit well into the binding sub-sites (the Ala-Ala-Pro-Phe residues are bound in subsites S_4–S_1, respectively).

Site-directed mutagenesis can be used to change residues in the binding subsites of subtilisin to alter the substrate specificity of the enzyme. In one experiment, Gly_{166} was changed to Ile (Gly166Ile mutant) and the catalytic activity of the mutant enzyme was tested with the following peptide substrates:

I Ala-Ala-Pro-Phe-*p*-nitroanilide

II Ala-Ala-Pro-Ala-*p*-nitroanilide

III Ala-Ala-Pro-Glu-*p*-nitroanilide

IV Ala-Ala-Pro-Tyr-*p*-nitroanilide

a) Which peptide would be hydrolyzed most rapidly (highest k_{cat}/K_m) by the Gly166Ile mutant enzyme?

The best substrate is II.

The mutation changes an amino acid with a very small side chain (glycine) to a much larger (and non-polar) side chain, isoleucine. The Ala has a smaller side chain than the Phe that it replaces in the substrate. The smaller side chain fits better into the smaller S_1 subsite in the mutant enzyme.

In a second experiment, residues in subsites S_1, S_2, and S_4, were changed to aspartate, either individually or in combinations. The mutants that were made are:

Mutant 1: Gly_{166} to Asp

Mutant 2: Gly_{166} to Asp and Asn_{62} to Asp

Mutant 3: Gly_{166} to Asp, Asn_{62} to Asp, and Tyr_{104} to Asp

The catalytic activity of the mutant enzymes was tested with the following peptide-*p*-nitroanilide substrates:

I Ala-Ala-Pro-Phe-*p*-nitroanilide

V Ala-Ala-Lys-Phe-*p*-nitroanilide

VI Arg-Ala-Lys-Arg-*p*-nitroanilide

VII Arg-Gly-Lys-Glu-*p*-nitroanilide

VIII Ala-Ala-Pro-Arg-*p*-nitroanilide

IX Ala-Gly-Glu-Arg-*p*-nitroanilide

X Phe-Gly-Lys-Arg-*p*-nitroanilide

XI Leu-Gly-Phe-Arg-*p*-nitroanilide

XII Ala-Ala-Lys-Arg-*p*-nitroanilide

XIII Arg-Gly-Ala-Arg-*p*-nitroanilide

XIV Arg-Gly-Lys-Phe-*p*-nitroanilide

b) Which substrate would be hydrolyzed most rapidly by each mutant enzyme?

Introduction of Asp residues into the subsites makes the mutant enzymes specific for substrates that have positively charged groups at the corresponding positions, but with other peptide residues unchanged from peptide I. The best substrates for the mutants would be:

Mutant 1: VIII Ala-Ala-Pro-Arg-*p*-nitroanilide

Mutant 2: XII Ala-Ala-Lys-Arg-*p*-nitroanilide

Mutant 3: VI Arg-Ala-Lys-Arg-*p*-nitroanilide

Problem 22. Electro-spray Ionization Mass-spectrometry of Peptides

The pioneering work of John Fenn (2002 Nobel Prize) on the use of electrospray ionization (ESI) for mass spectrometry opened new possibilities for analyzing biologically important non-volatile molecules. ESI has since been used in numerous biological applications, resulting in emergence of proteomics that aims at large-scale characterization of proteins in organisms.

A bio-analytical chemist considered the use of ESI mass spectrometry to measure the relative abundance of myoglobin in two protein mixtures. Realizing the challenges of whole protein analysis, this chemist decided to reduce the problem to the peptide level. The relative concentrations of a peptide in two samples can be measured by isotope tagging. Consider the analysis scheme described below.

First, the proteins in two samples were digested using trypsin, and the digested samples were lyophilized (the solvent was evaporated, leaving behind the peptides). For isotope tagging of the peptides two methanolic solutions were prepared by dropwise addition of 160 μL of acetyl chloride to methanol cooled in an ice bath using 1 cm^3 of CH_3OH in one case and 1 cm^3 CD_3OH in the second case.

a) Write equation(s) for the chemical reaction(s) involved in the preparation of methanolic solutions of acetyl chloride.

$$2\ CH_3OH + CH_3COCl \rightarrow CH_3COOCH_3 + CH_3OH_2^+ + Cl^-$$
$$2\ CH_3OD + CH_3COCl \rightarrow CH_3COOCH_3 + CH_3OD_2^+ + Cl^-$$
$$\text{or}\quad CH_3OH + CH_3COCl \rightarrow CH_3COOCH_3 + HCl$$
$$CH_3OD + CH_3COCl \rightarrow CH_3COOCH_3 + DCl$$

The CH_3OH solution was added to the digested lyophilized peptide sample 1. The CD_3OH solution was combined with digested lyophilized peptide sample 2. After 2 hours both methanolic solutions were evaporated to dryness. 10 μL of 0.1% acetic acid in water was used to dissolve each of the residues and the resulting solutions were mixed. The mixture was then injected into a high-performance liquid chromatography-ESI mass spectrometer where the tagged peptides were separated and detected by a mass spectrometer.

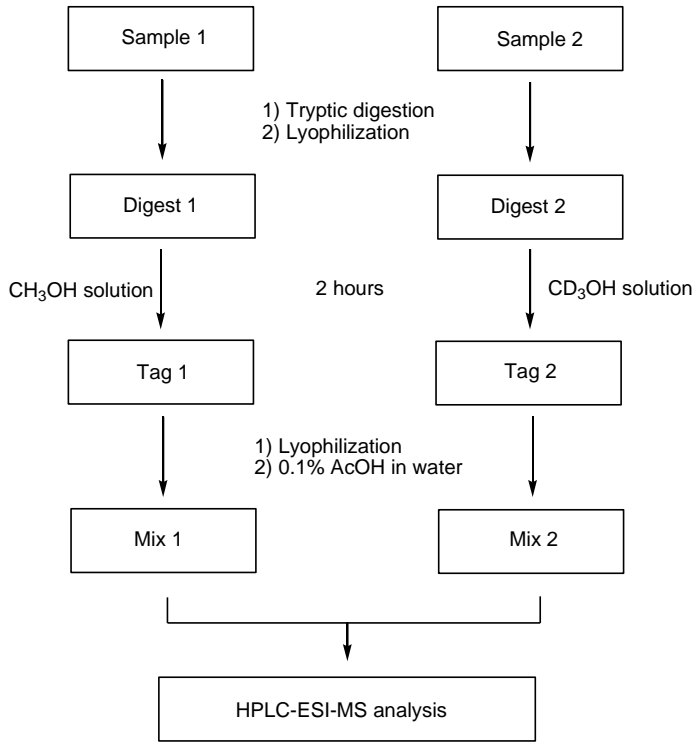

The summary of the workflow is shown below:

b) What chemical modification of peptides occurs in isotopic tagging reactions, resulting in Tag 1 and Tag 2? What is the role of acetyl chloride?

Methyl esterification at the carboxylic end of the peptide occurs as a result of subjecting the peptides to methanolic HCl. Acetyl chloride in methanol releases HCl which catalyzes the esterification reaction.

Peptides undergo multiple protonation during ionization to form cations with the overall charge of +1, +2, +3 etc. As a result, a peptide with monoisotopic mass M (molecular mass based on most abundant isotopes of elements) can produce in its ESI mass spectrum signals of $[M+H]^+$, $[M+2H]^{2+}$, and $[M+3H]^{3+}$ ions. The ion charge ("charge state") corresponding to a given peak in a mass spectrum can be determined from the mass-to-charge (m/z) spacing between the isotopic peaks.

A series of peaks corresponding to a tagged peptide in the mass spectrum of the mixture of two samples (Mix 1 and Mix 2) was found at m/z values of 703.9 (100), 704.4 (81), 704.9 (36), 705.4 (61), 705.9 (44), and 706.4 (19). The numbers in parentheses show the relative areas under the peaks.

c) What is the charge state of the tagged peptide in this series of peaks?

The isotopic peaks are 0.5 Dalton apart, meaning that the detected ions are doubly charged with the general formula of $[M+2H]^{2+}$.

d) Identify the monoisotopic peak corresponding to the light isotope tagged peptide and calculate the monoisotopic mass of the tagged peptide based on this peak.

The lowest mass peak in the series corresponds to the monoisotopic peak of light isotope tagged peptide. $M = 2 \cdot 703.9 - 2 \cdot 1 = 1406$

e) Which m/z values have contributions from the heavy isotope tagged peptide?

The isotopic peaks show a descending order for the first three peaks in the series. A sudden jump in the intensity for the fourth peak indicates contribution from an isotopically labeled peptide. Accordingly, the isotopic peaks form the heavy isotope tagged peptide should appear at m/z 705.4, 705.9, and 706.4.

f) Calculate the monoisotopic mass of the untagged peptide.

The monoisotopic mass of heavy isotope tagged peptide is 2 x 705.4 – 2 = 1409 which is 3 amu larger than the monoisotopic mass of light isotope tagged peptide. This indicates that only one d_3-methanol is incorporated into the peptide structure by esterification. Accordingly, the monoisotopic mass of unmodified peptide can be calculated by subtracting mass of CH_2 from the monoisotopic mass of light isotope tagged peptide. $M_{untagged}$ = 1406 – 14 = 1392.

Analysis of the peptide mass and fragmentation patterns led the chemist to the conclusion that this series of peaks belongs to a tagged peptide originating from myoglobin.

g) Assuming that ionization efficiency is not affected by isotopes, calculate the relative abundance of myoglobin in the two protein samples using the relative areas of peaks in the series.

The ratio of myoglobin in two samples is reflected in the ratio of isotopic peaks. The heaviest peak in the series can be used as the representative of heavy isotope tagged peptide because the contribution to this m/z from the light isotope tagged peptide is minimum and negligible. This m/z corresponds to the third isotopic peak of heavy isotope tagged peptide and should be compared to the third isotopic peak of light isotope tagged peptide at m/z 704.9. Therefore:

$\text{Myoglobin}_{sample2} / \text{Myoglobin}_{sample1} = I_{706.4} / I_{704.9} = 19/36 = 0.53$.

h) What would the relative peak intensities be if our chemist used $^{13}CH_3OH$ rather than CD_3OH? The isotopic distribution patterns can be assumed to be the same for $^{12}CH_3OH$ and $^{13}CH_3OH$ tagged peptides within the experimental errors of mass spectrometric measurements.

First we calculate the isotopic distribution of light isotope tagged peptide by subtracting the contributions from heavy isotope tagged peptide. We then add the contributions from $^{13}CH_3OH$ tagging as follows:

m/z of isotopic peaks	703.9	704.4	704.9	705.4	705.9	706.4
peak areas from mixture of CH_3OH and CD_3OD tagged peptides	100	81	36	61	44	19

contributions from CH_3OH tagged peptide	100	81	36	61-100·0.53 = 8	44- 81·0.53 = 1	19 – 36·0.53 = 0
calculated peak areas for mixture of CH_3OH and $^{13}CH_3OH$ tagged peptides with relative abundance of 0.53 for the heavy isotope tagged peptide	100	81 + 100·0.53 = 134	36 + 81·0.53 = 79	8 + 36·0.53 = 27	1 + 8·0.53 = 5	0 + 1·0.53 =0.5

i) Which of the reagents is a better choice for relative quantification of samples: $^{13}CH_3OH$ or CD_3OH?

The isotopic peaks from the light isotope tagged peptide create a background for the peaks corresponding to heavy isotope tagged peptide. This interference becomes less important as the difference between the masses of tagged peptides becomes larger. Therefore, tagging with CD_3OH will result in wider dynamic range for quantification of relative concentrations compared to tagging with $^{13}CH_3OH$.

Problem 23. Persistent Carbenes

Compounds of the formally divalent carbon atom having two unshared electrons, either paired or unpaired, are known as carbenes. Free or metal–coordinated carbenes are often considered as unstable and short-lived intermediates in a number of organic reactions.

In the 1950s Ronald Breslow proposed that stable carbenes exist as intermediates in reactions involving vitamin B_1, which occur in human body. The first persistent (stable) carbenes were isolated in 1990s, and some representatives are shown below. Some stable carbenes now find applications in chemistry, as organocatalysts and ligands, as well as in coordination chemistry of metals, and they are available commercially.

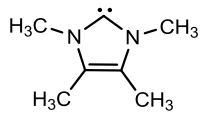

I

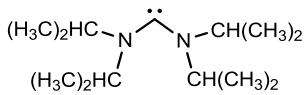

II

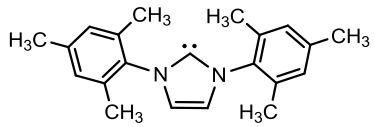

III

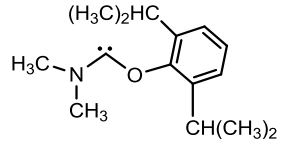

IV

a) Draw Lewis structures for the simplest carbene, CH_2, the one in which all the electrons are paired (singlet carbene), and the one where there are two electrons of the same spin (triplet carbene).

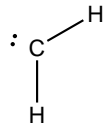

singlet carbene

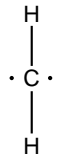

triplet carbene

b)

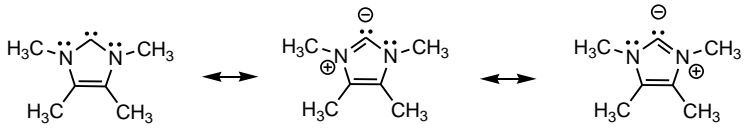

Draw resonance structures for **I–IV** that would help you to account for their persistence.

I

:

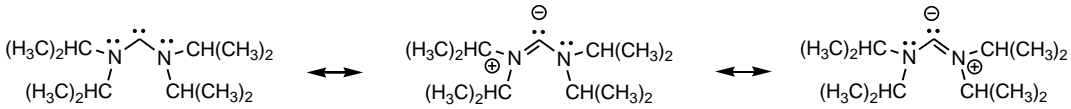

II

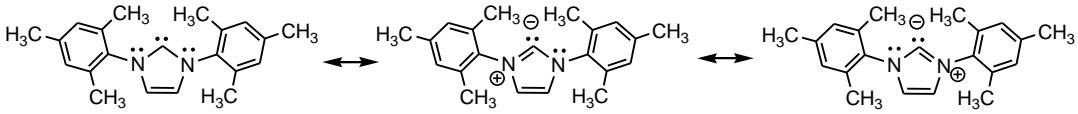

III

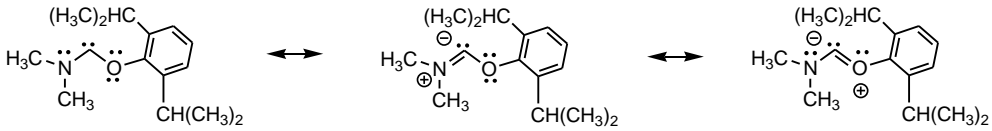

IV

c) Which other factors may be responsible for the persistence of these species?

Besides electronic effects involving delocalization of π-electrons between the carbene carbon providing an empty p-orbital and adjacent heteroatoms (which can lead to 6-electron heteroaromatic structures in case of **I** and **III**), steric bulk around the carbene carbon atom may also be responsible for diminished reactivity of some persistent carbenes (**II**–**IV**).

d) The triplet carbene CH_2 is noticeably more stable than the singlet carbene. In contrast, all the compounds **I**–**IV** above are formally derived from the singlet carbene CH_2; their triplet analogs are much less stable and have not been isolated. Why?

The electronic effects responsible for stabilization and diminished reactivity of persistent carbenes discussed in (c) are most pronounced when the carbene carbon provides an empty p-orbital and when therefore two π-electrons can be involved in delocalization between the carbene carbon and adjacent heteroatoms. This is only possible in singlet carbenes. In triplet carbenes one of the carbene carbon lone electrons is occupying the carbon atom p-orbital so diminishing the p-electron delocalization.

e)

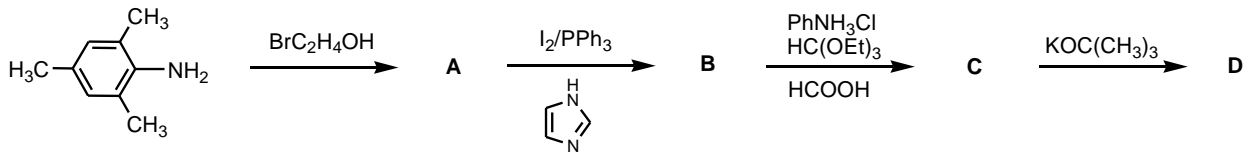

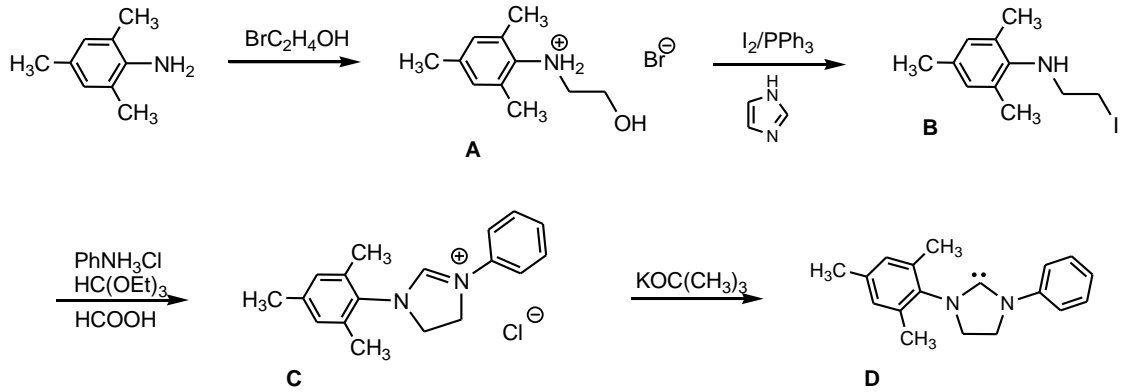

Fill in the structures of the missing compounds **A**–**D** in the scheme leading to a persistent carbene **D**:

An isomer of **C** with a different position of the C=N bond can also form; both will produce the same carbene **D**.

f)

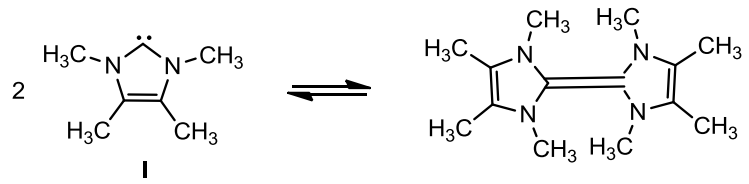

A reaction very typical in carbene chemistry is carbene dimerization which may be reversible. Write a reaction scheme for dimerization of **I**.

Problem 24. The Diels–Alder Reaction

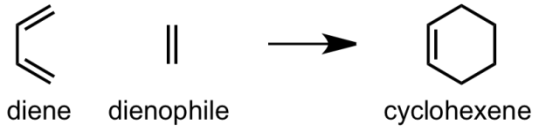

In 1928, Otto Diels and Kurt Alder first reported the reaction that would eventually carry their names. The reaction between a conjugated diene and a dienophile provides a cyclohexene, as shown in the simplest example below:

When the reaction partners are substituted, the possibilities increase as asymmetric centers are formed in the reaction. The Diels–Alder reaction is one of the most useful tools available to a synthetic organic chemist.

a)

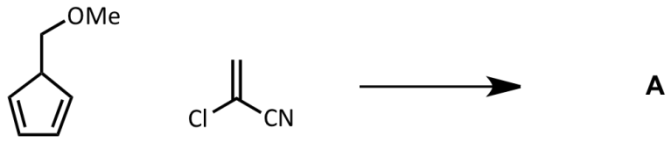

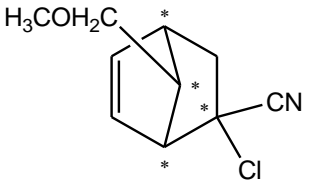

E. J. Corey, a professor at Harvard University and recipient of the 1990 Nobel Prize in Chemistry, employed the Diels–Alder reaction in his landmark synthesis of the prostaglandins. Draw the product of the following reaction and place a star (*) next to the chiral centres.

Due to its popularity, many chemists have sought to produce and employ even more useful variants of the reaction. Two of the most straightforward are hetero- and retro-Diels–Alder reactions. In a hetero reaction, one of the carbons in either the diene or dienophile is replaced with a

heteroatom (N, O, S, etc.) such that the 6-membered ring of the product is a heterocycle. In the retro-Diels–Alder reaction, a cyclohexene transforms to a diene and olefin.

b)

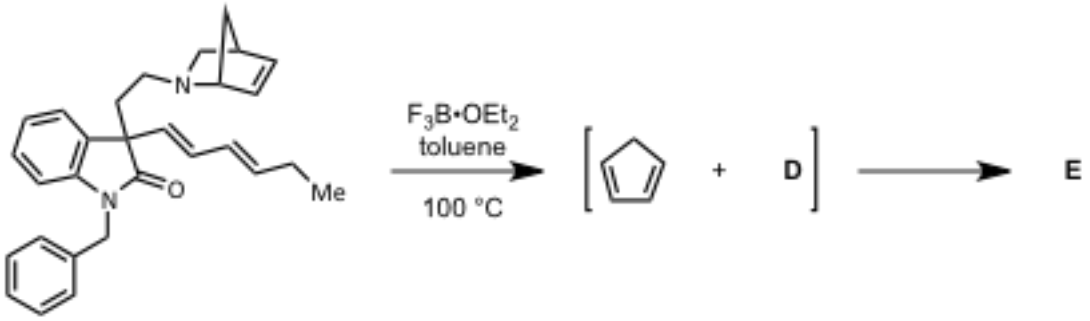

Both of these reactions appear in the following reaction sequence towards pseudotabersonine:

i.

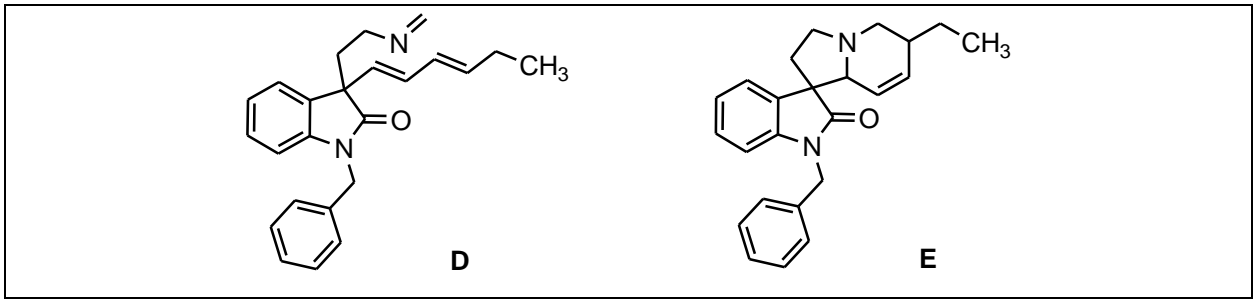

Draw the reactive intermediate **D**, as well as the final product of the reaction **E**.

ii.

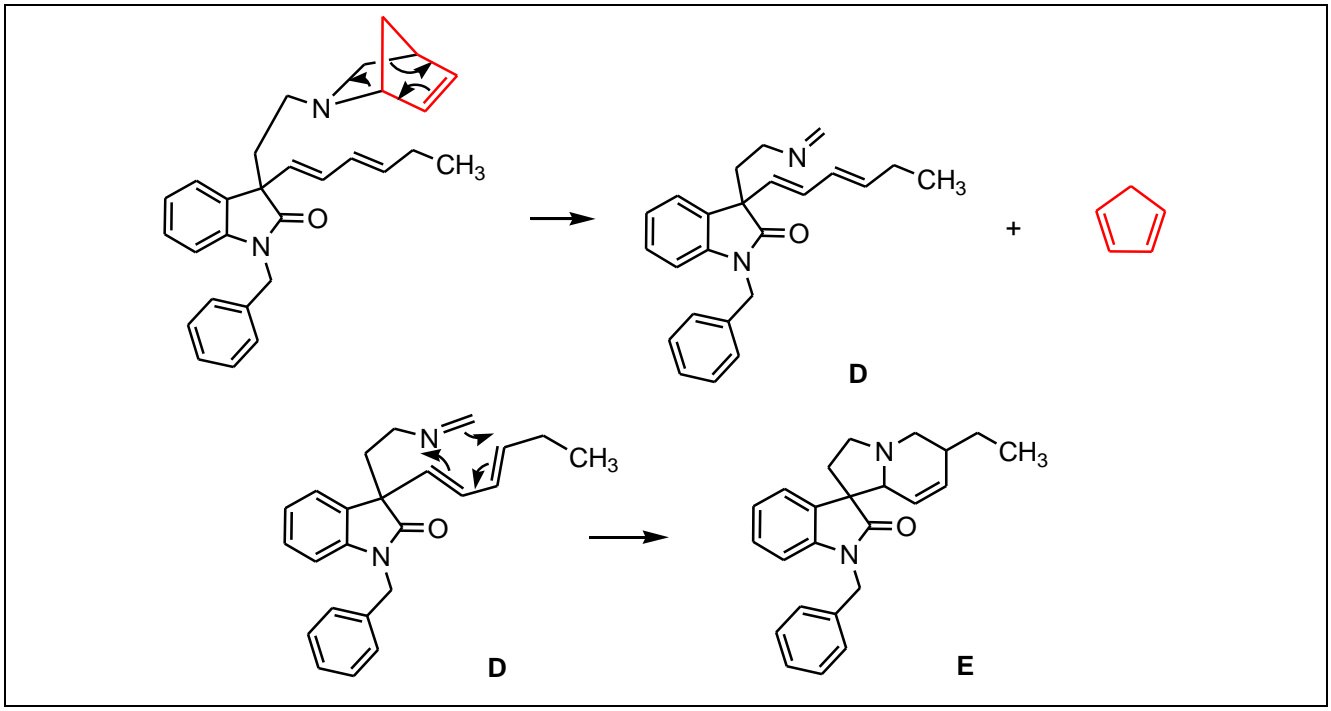

Suggest an "electron-pushing" mechanism for both parts of the transformation.

c)

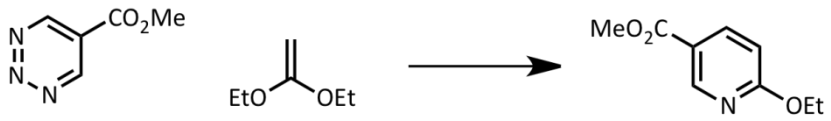

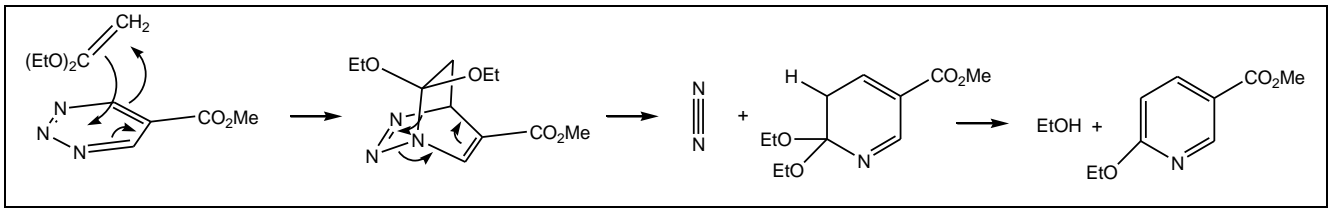

Triazenes are able to provide aromatic rings via a Diels–Alder process. Suggest an electron pushing mechanism for the following reaction. Draw the other two products of the reaction:

d)

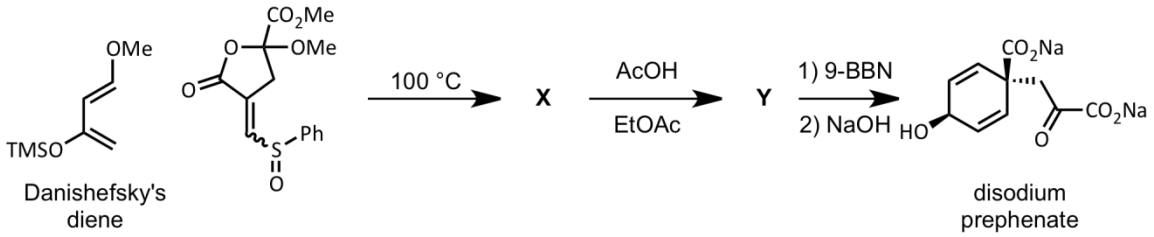

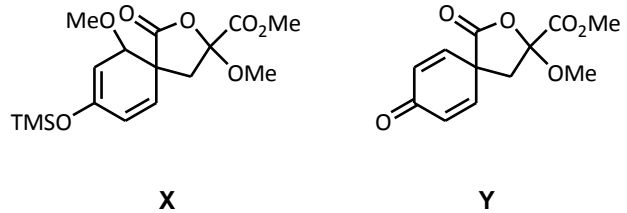

Danishefsky's diene, named for Samuel Danishefsky of Columbia University, contains acid labile functional groups, which can be selectively removed after the Diels–Alder reaction. Draw the missing structures in the scheme of Danishefsky's synthesis of disodium prephenate:

Problem 25. Pericyclic Reactions and the Woodward–Hoffmann Rules

A pericyclic reaction is a concerted reaction where formation of new bonds and cleavage of reacting covalent bonds occur simultaneously, without formation of intermediates, via a cyclic transition state. You have already encountered one of the important groups of pericyclic reactions in the previous problem: the Diels–Alder reaction. Inspired by aspects of his work on the synthesis of vitamin B_{12} in collaboration with Albert Eschenmoser, R. B. Woodward (Nobel Laureate in Chemistry, 1965) began studies with Roald Hoffmann to understand the principals which restrict and determine the outcomes of pericyclic reactions.

Based on deductions from frontier molecular orbital theory, Woodward and Hoffmann devised a set of rules, for which Hoffmann won the Nobel Prize in Chemistry in 1981, along with Kenichi Fukui who independently reached similar rules via an alternative methods. These chemists realized that for thermally–driven chemical reactions, the highest occupied molecular orbital (HOMO) was the relevant orbital; in photochemically–driven reactions, in contrast, an electron is excited from the HOMO by light to the lowest unoccupied molecular orbital (LUMO), making this the relevant orbital.

Two types of reactions governed by the rules are the Diels–Alder reaction (an example of cycloaddition) and electrocyclic reactions. For electrocyclic reactions, the Woodward–Hoffmann rules are:

Number of π-Electrons Involved in the reaction	Thermal	Photochemical
$4n$	Conrotatory	Disrotatory
$4n+2$	Disrotatory	Conrotatory

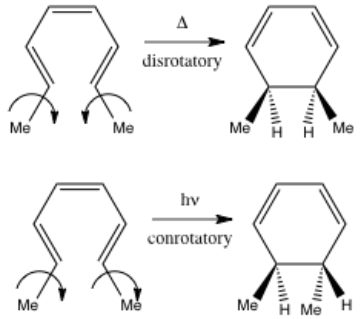

These rules predict the stereochemical course of reactions as shown:

a) Based on these rules, predict the stereochemical outcome of the following electrocyclic reactions:

i.

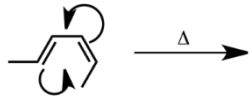

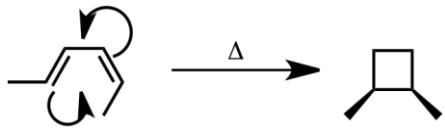

ii.

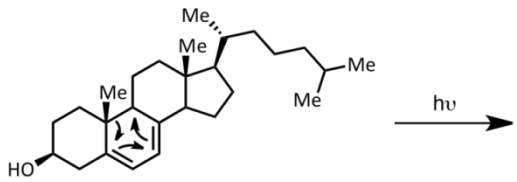

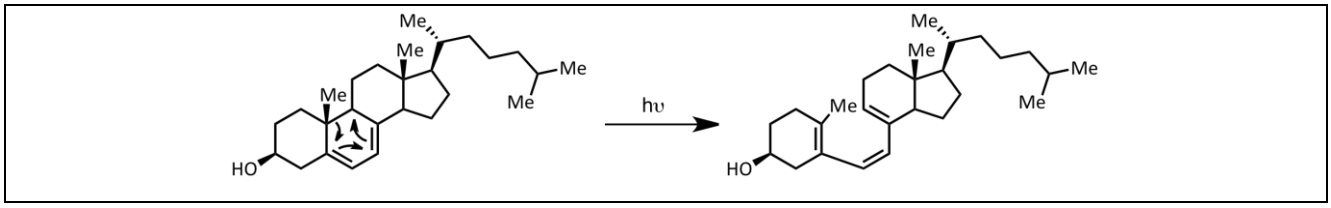

b) These reactions are employed by nature in the synthesis of a class of natural products called the endiandric acids. All of the reactions shown below are either electrocyclic or cycloadditions (Diels–Alder).

i.

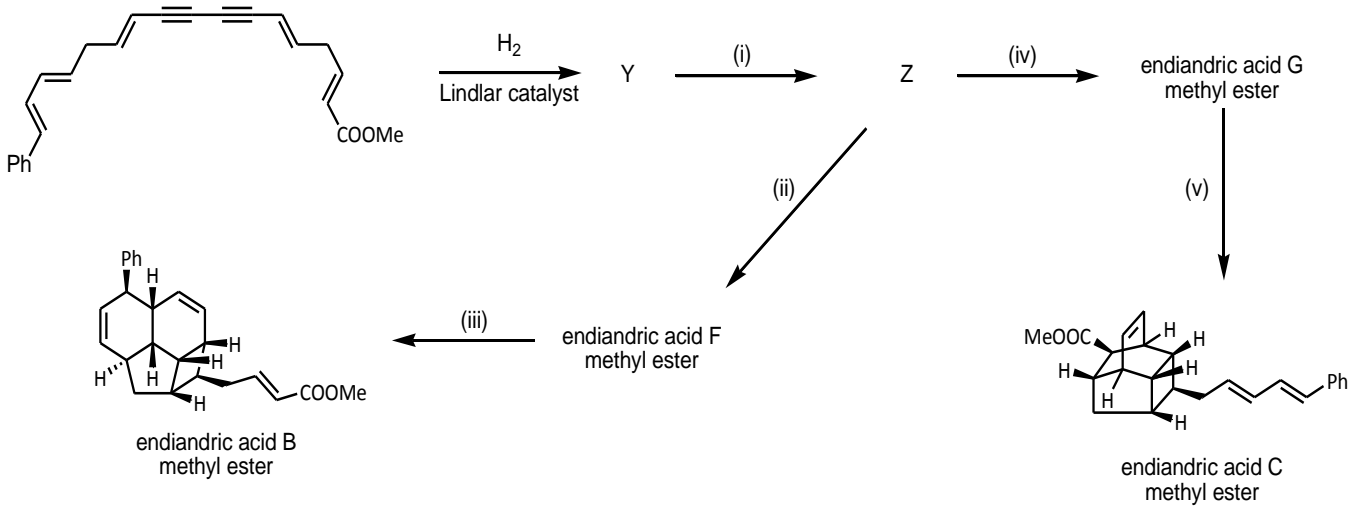

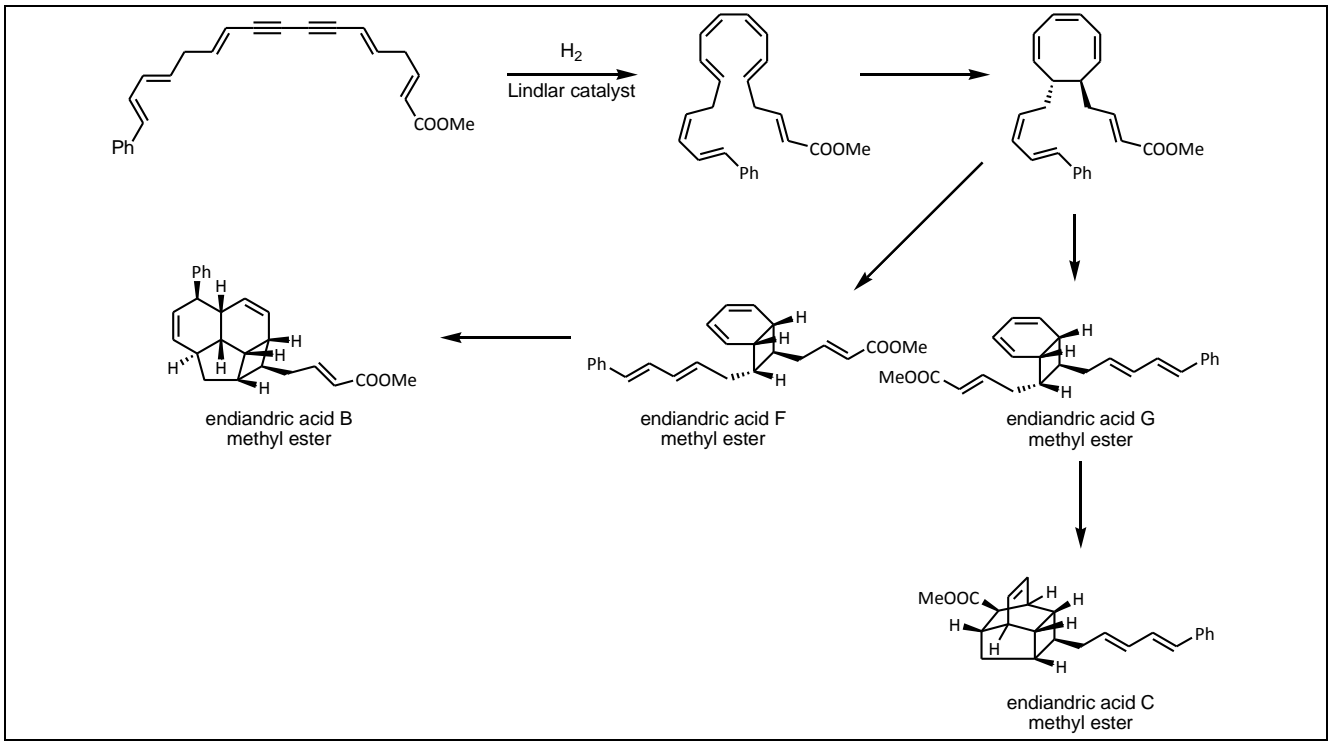

Draw the missing structures (**Y**, **Z**, endiandric acids esters **F** and **G**) in the scheme below.

ii. Fill in the table for reactions (i)–(v):

Reaction	Diels–Alder?	electrocyclic?	Number of π electrons	*con*- or *dis*-rotatory
i		X	8	Con
ii		X	6	Dis
iii	X		6	
iv		X	6	Dis
v	X		6	

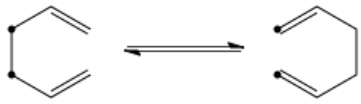

Another interesting result of pericyclic reactions can be found in the bullvalene family of compounds. The relevant type of rearrangement is the Cope rearrangement, the archetype of which is shown below:

Although the compounds on both sides of the equilibrium are 1,5-hexadiene, the ^{13}C atoms (shown as bold dots) show the movement of the electrons, and subsequently relocation of the bonds.

In this synthesis of polyketide natural products, one employs a Claisen rearrangement (similar to the Cope reaction but with one carbon in the starting material replaced with an oxygen) and electrocyclizations.

c) This synthesis of the polyketide natural product, SNF4435 C, features a Claisen rearrangement (similar to the Cope reaction but with one carbon in the starting material replaced with an oxygen) and electrocyclizations.

i.

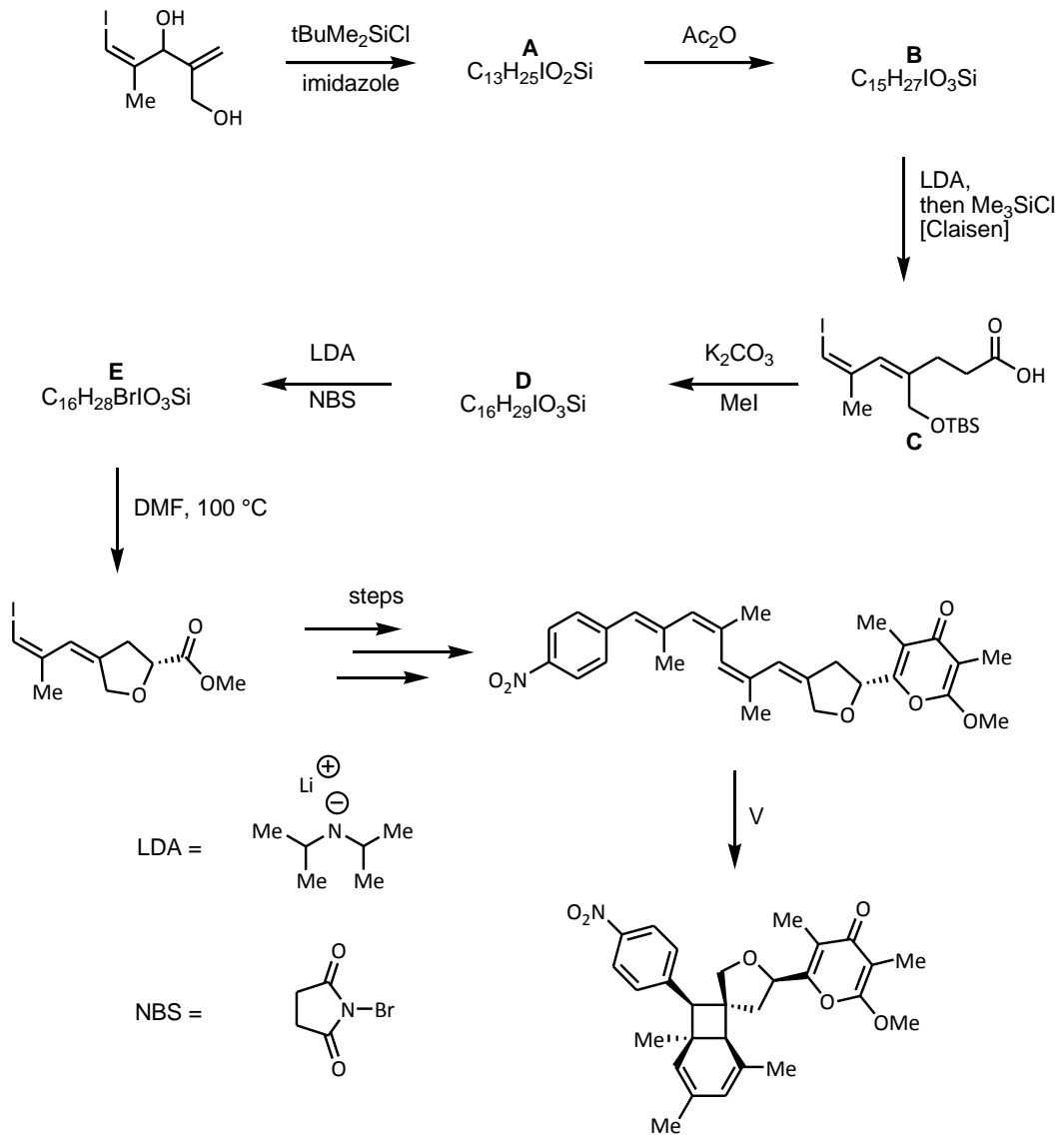

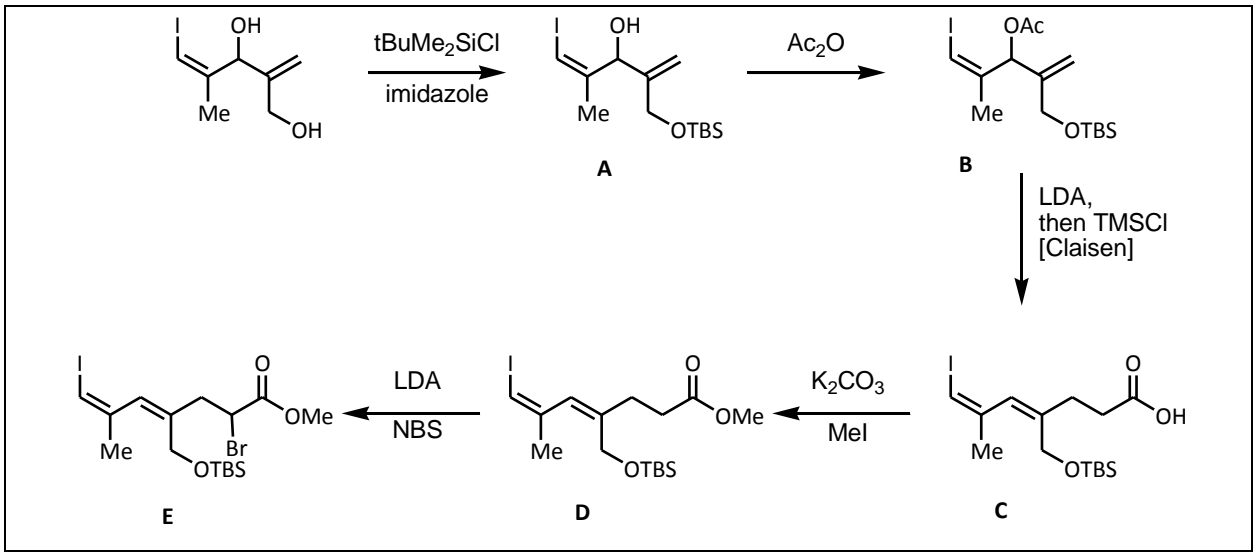

Draw the structures of the missing products in the scheme below:

ii. How many electrocyclizations occur during the step labeled V, which is carried out under thermal conditions? Identify each cyclization by the number of π-electrons involved and as con- or dis-rotatory.

2 reactions: 8π conrotatory, 6π disrotatory

Problem 26.

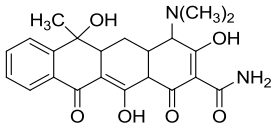

Synthesis of Tetracycline

Tetracycline is a broad spectrum antibiotic that is active against penicillin-resistant Gram-positive bacterial organisms. The first synthesis of a tetracycline was reported by R. B. Woodward (Harvard University) and the Pfizer Pharmaceutical Company in 1962. Three of the four rings were synthesized by the following steps.

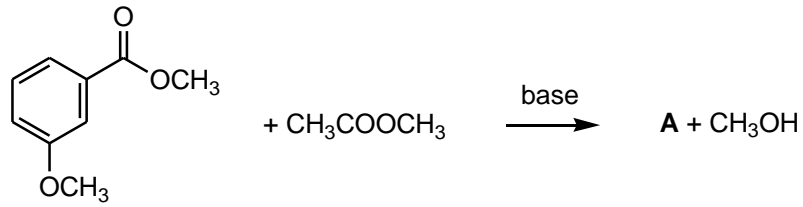

Complete the reactions and identify the structures of compounds **A**–**I**.

Hints: (1) the conversion of **E** to **F** involves only one methanol reactant; (2) compounds **A, B, C, D**, and **E** have proton NMR spectra with two hydrogen signals above 7.8 δ; these absorptions are not present in compounds **G, H**, and **I**.

Note: psi = pound per square inch; 1 psi equals 6,894.76 Pascals.

O
OCH3
OCH3
+ CH3COOCH3
base
A + CH3OH

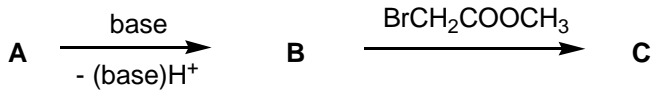
A
base
- (base)H+
B
BrCH2COOCH3
C

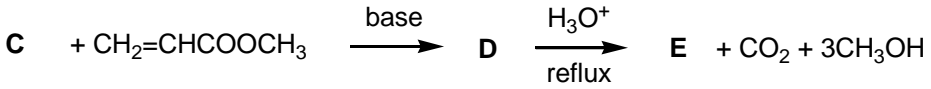
C
+ CH2=CHCOOCH3
base
D
H3O+
reflux
E
+ CO2 + 3CH3OH

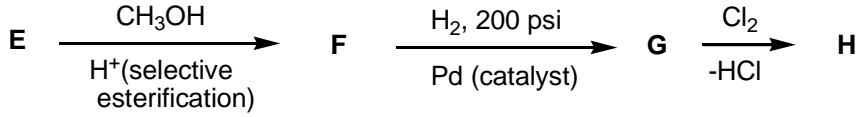
E
CH3OH
H+(selective esterification)
F
H2, 200 psi
Pd (catalyst)
G
Cl2
-HCl
H

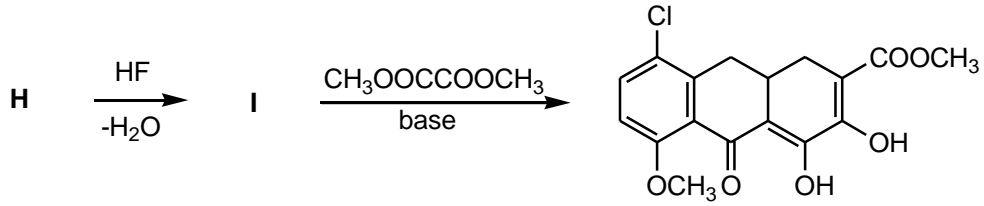
H
HF
-H2O
I
CH3OOCCOOCH3
base
Cl
COOCH3
OH
OCH3
O
OH

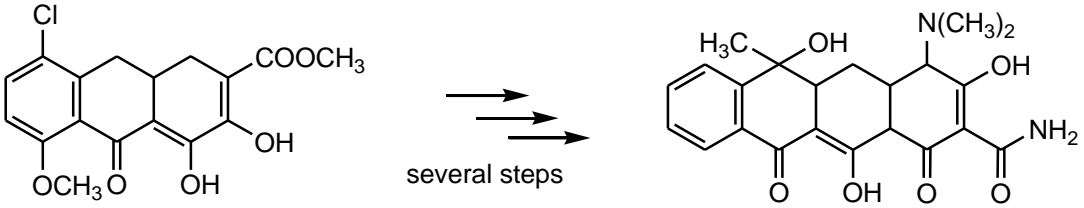
Cl
COOCH3
OH
OCH3
O
OH
several steps
H3C
OH
N(CH3)2
OH
NH2
O
OH
O
O

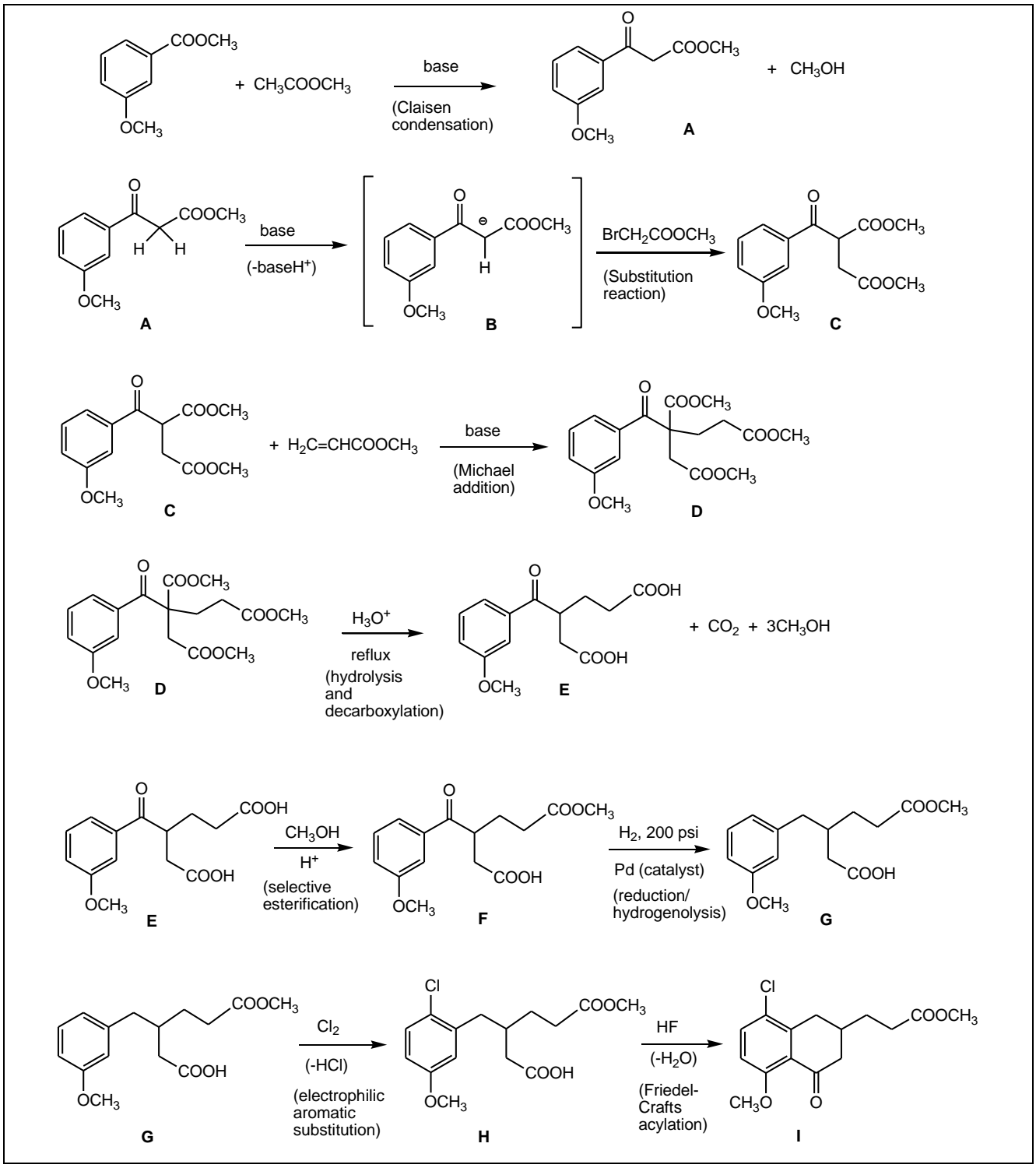
COOCH3
OCH3
+ CH3COOCH3
base
(Claisen condensation)
O
COOCH3
OCH3
A
+ CH3OH
O
COOCH3
H
H
OCH3
A
base
(-baseH+)
O
COOCH3
H
OCH3
B
BrCH2COOCH3
(Substitution reaction)
O
COOCH3
COOCH3
OCH3
C
O
COOCH3
COOCH3
OCH3
C
+ H2C=CHCOOCH3
base
(Michael addition)
O
COOCH3
COOCH3
COOCH3
OCH3
D
O
COOCH3
COOCH3
COOCH3
OCH3
D
H3O+
reflux
(hydrolysis and decarboxylation)
O
COOH
COOH
OCH3
E
+ CO2 + 3CH3OH
O
COOH
COOH
OCH3
E
CH3OH
H+
(selective esterification)
O
COOCH3
COOH
OCH3
F
H2, 200 psi
Pd (catalyst)
(reduction/ hydrogenolysis)
COOCH3
COOH
OCH3
G
COOCH3
COOH
OCH3
G
Cl2
(-HCl)
(electrophilic aromatic substitution)
Cl
COOCH3
COOH
OCH3
H
HF
(-H2O)
(Friedel-Crafts acylation)
Cl
COOCH3
CH3O
O
I

Problem 27. Synthesis of Antiviral Drugs

An important class of molecules comprised of both natural and designed products is the iminosugars. While not true carbohydrates, they are able to mimic sugars, acting as inhibitors of many enzymes. Due to this ability, they have been shown to have significant activity as antivirals, as well as in treatments of some genetic disorders such as Gaucher's disease. Inspired by the significant activity, a number of synthetic organic chemists have pursued these targets. Consider two syntheses of the glucose mimic, DNJ.

a)

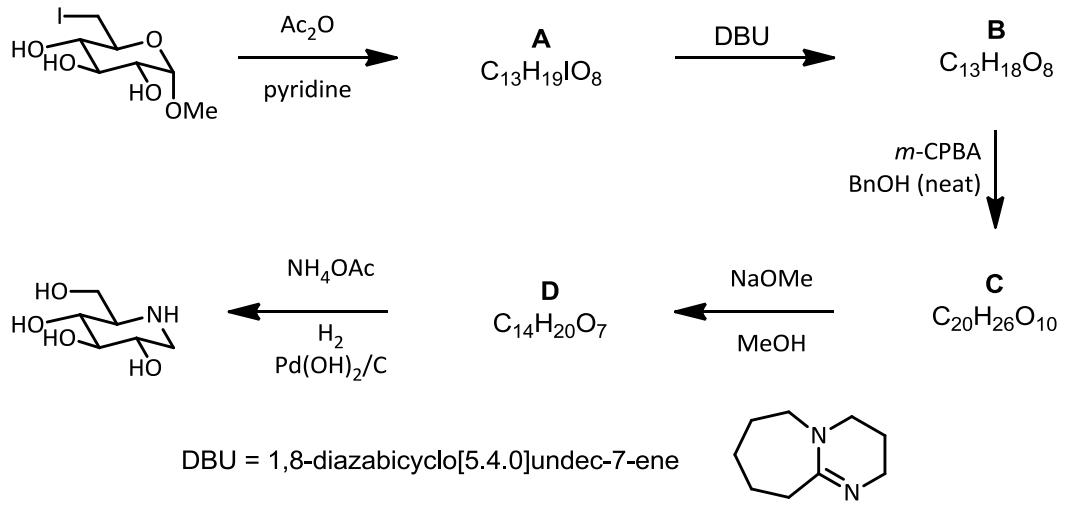

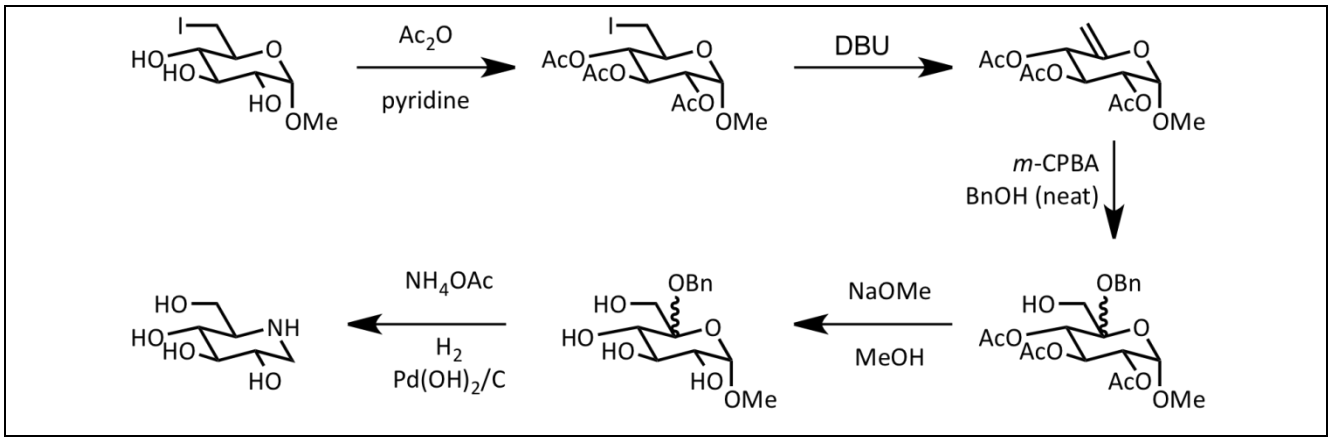

Draw structures of the missing intermediates along their route, **A**–**D**:

b)

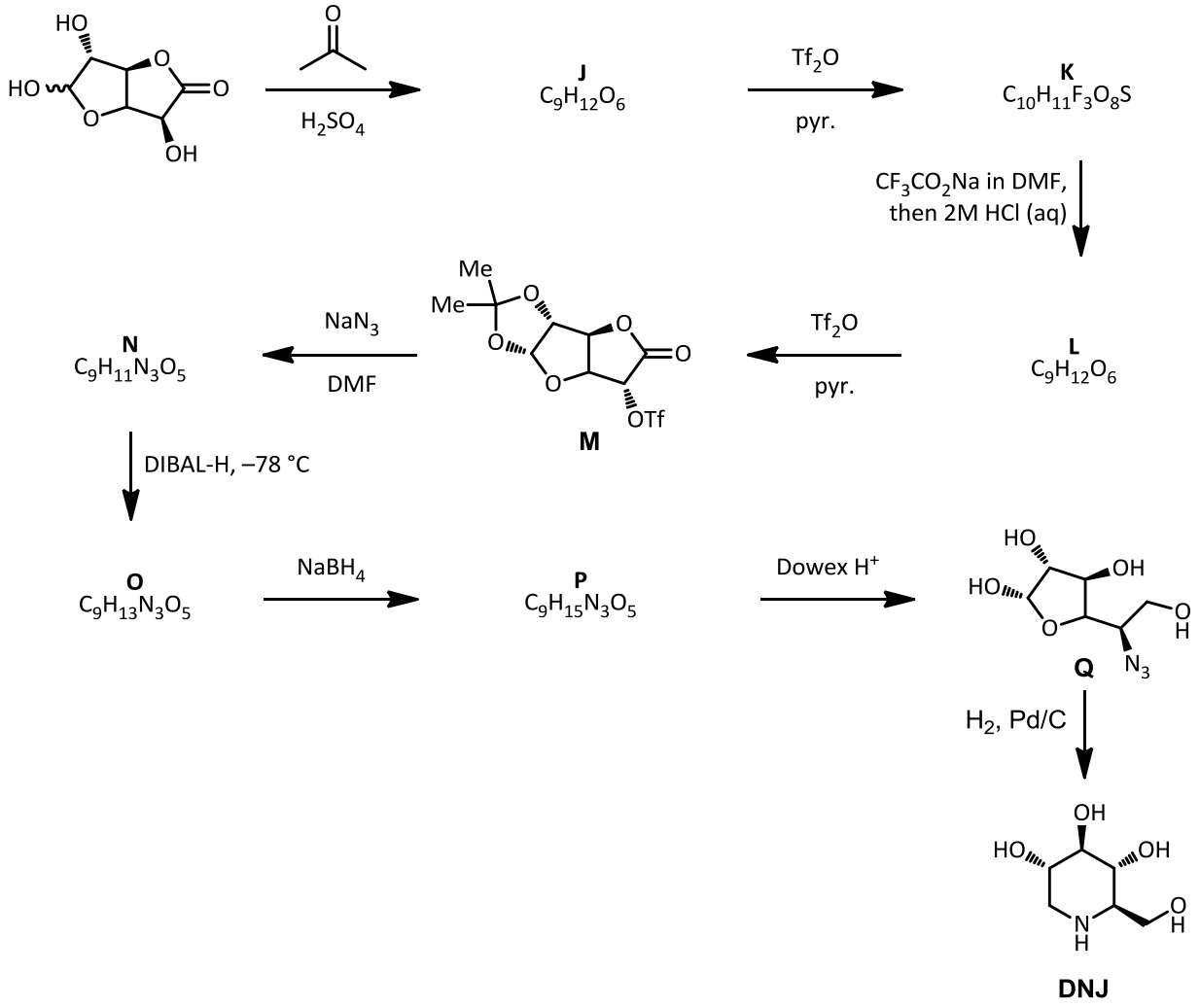

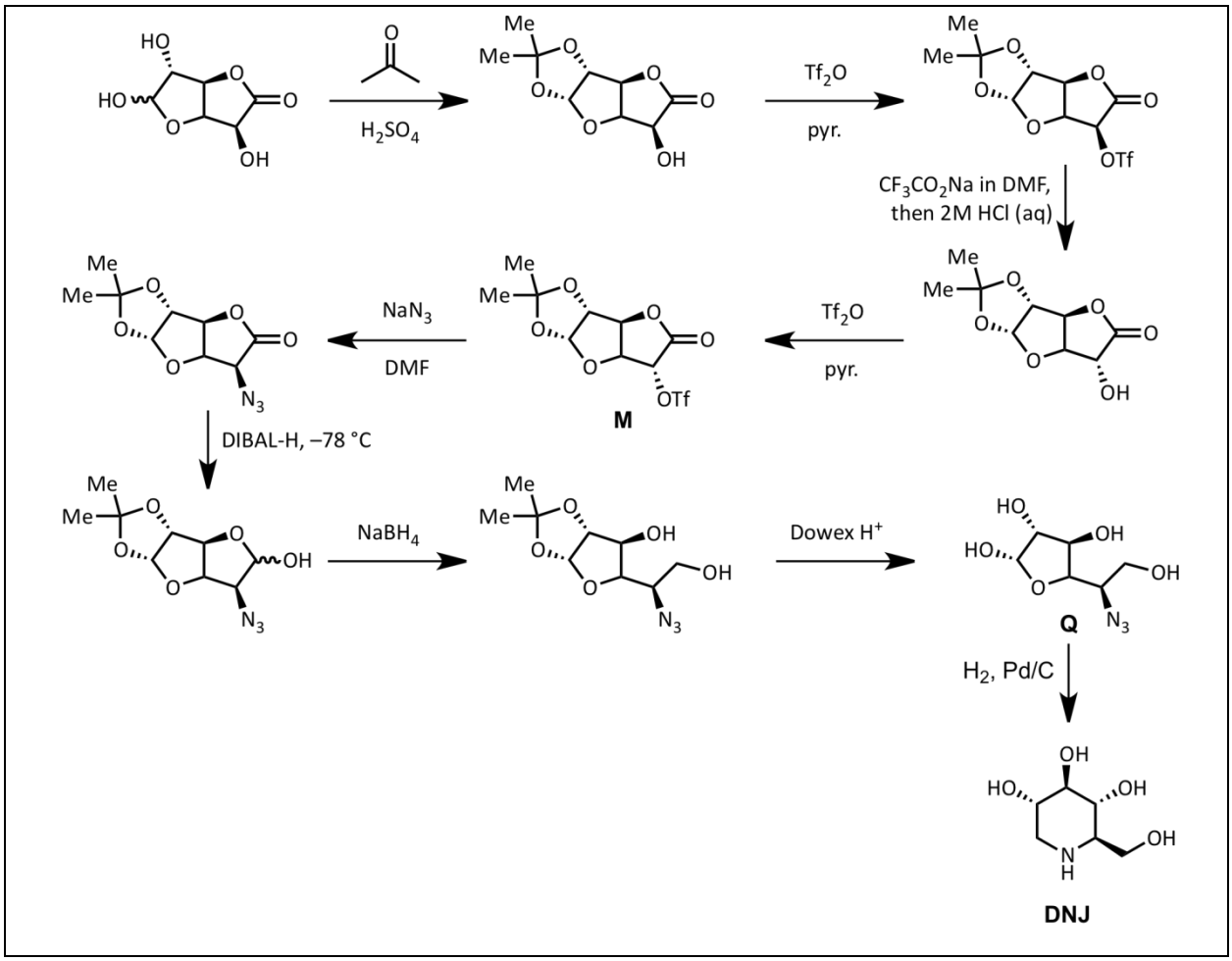

i. Draw the missing intermediates in the synthesis, **J**–**P**.

ii.

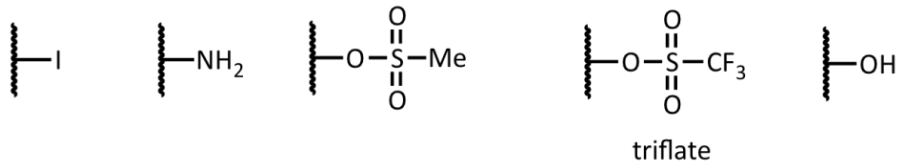

The triflate group (Tf) transforms a hydroxyl group into a better leaving group. Rank the following groups in terms of leaving group ability from best (1) to worst (5).

3	5	2	1	4

iii.

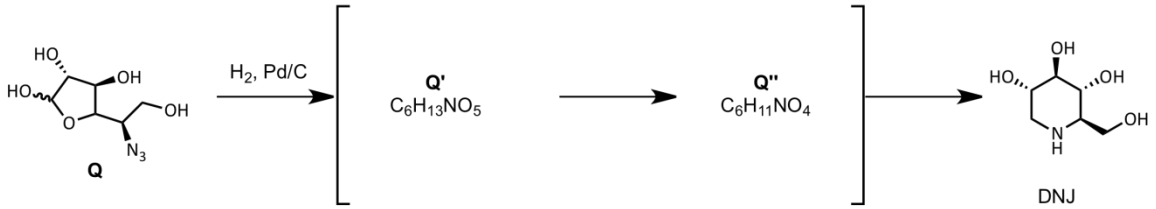

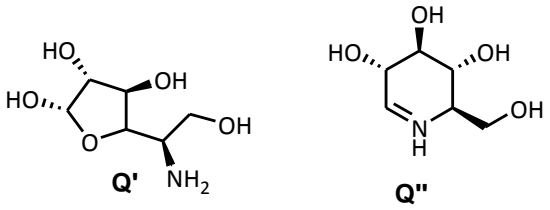

Although it occurs in a single flask, the transformation of **Q** to DNJ can be considered to occur in 3 distinct steps. Suggest structures for the two intermediates **Q'** and **Q''** that arise as the reaction proceeds:

c)

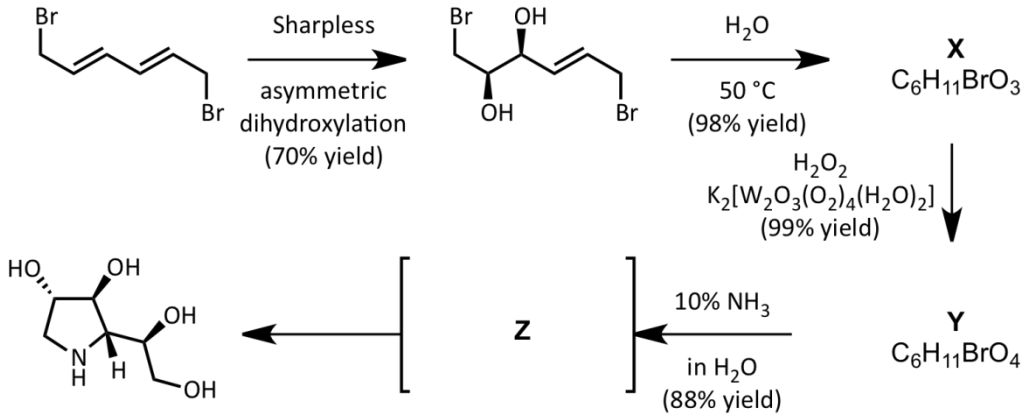

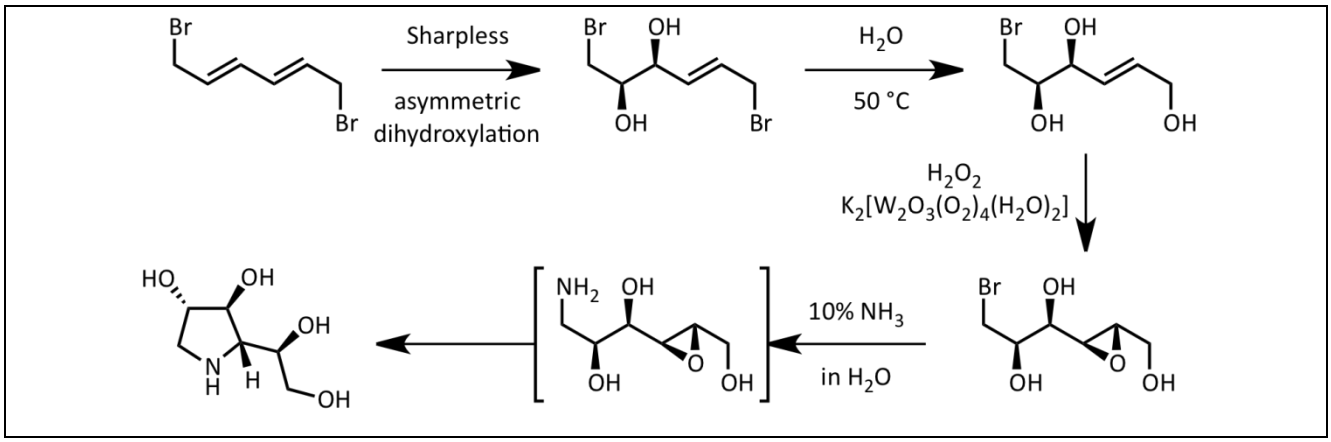

Rather than the organic solvents required for the two syntheses of DNJ, the synthesis of this furanose-mimicking iminosugar employs only water as the solvent–a fact which makes the synthesis cheaper and greener. Draw the missing structures for the intermediates, **X** and **Y**, that can be isolated as individual compounds and for the transitive intermediate, **Z.**

Hint: In this case, the tungsten catalyst selectively provides the (*S*, *S*) epoxide of the remaining olefin.

Br
Br
Sharpless
asymmetric
dihydroxylation
Br
OH
OH
Br
H_2O
50 °C
Br
OH
OH
OH
H_2O_2
$K_2[W_2O_3(O_2)_4(H_2O)_2]$
Br
OH
O
OH
OH
10% NH_3
in H_2O
NH_2
OH
O
OH
OH
HO
OH
OH
N
H
H
OH

Practical Problems

Safety

The participants of the Olympiad must be prepared to work in a chemical laboratory and be aware of the necessary rules and safety procedures. The organizers will enforce the safety rules given in *Appendix A* of the IChO Regulations during the Olympiad. The Preparatory Problems are designed to be carried out only in a properly equipped chemistry laboratory under competent supervision. Since each country has own regulations for safety and disposables, detailed instructions are not included herein. Mentors must carefully adapt the problems accordingly.

The safety (S) and risk (R) phrases associated with the materials used are indicated in the problems. See the Appendix A and B of the Regulations for the meaning of the phrases. The Regulations are available on the website http://www.icho2012.org/ . Safety cautions for the practical questions must be provided by the Mentors. Major cautions are:

- Use fume hoods if indicated.
- Safety goggles, a laboratory coat and rubber gloves should be worn **at all times in the laboratory**.
- Never pipette solutions using mouth suction.
- Dispose of reagents into the appropriate labeled waste containers in the laboratory.

Problem 28.

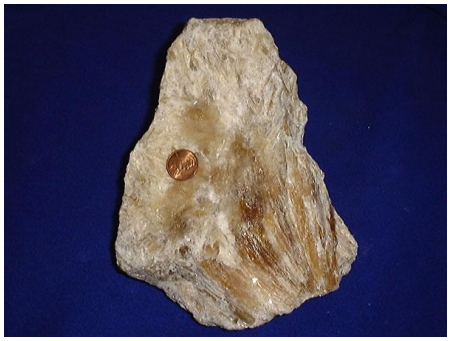

Analysis of Sodium Sesquicarbonate (Trona)

An image of trona

The common mineral trona, sodium sesquicarbonate, is used in detergents and in glass making. The mineral is composed of sodium carbonate, sodium bicarbonate, and water [$x Na_2CO_3 \cdot y NaHCO_3 \cdot z H_2O$]. The objective of this experiment is to determine the formula of the mineral.

To determine the formula, three experiments can be done. The first is the titration of a sample of the compound to determine the relative amounts of carbonate and bicarbonate ions.

$$x\ CO_3^{2-}(aq) + x\ H^+(aq) \rightarrow x\ HCO_3^-(aq)$$

$$(x + y)\ HCO_3^-(aq) + (x + y)\ H^+(aq) \rightarrow (x + y)\ H_2CO_3(aq)$$

A second experiment can be done in which the sample is thermally decomposed to sodium carbonate, carbon dioxide, and water.

$$x Na_2CO_3 \cdot y NaHCO_3 \cdot z H_2O(s) \rightarrow [x + (y/2)]\ Na_2CO_3(s) + (y/2)\ CO_2(g) + [(y/2) + z]\ H_2O(g)$$

Finally, a third experiment can be done in which the sample is reacted with aqueous HCl.

$$x Na_2CO_3 \cdot y NaHCO_3 \cdot z H_2O(s) + (2x + y)\ HCl(aq) \rightarrow$$
$$(2x + y)\ NaCl(aq) + (x + y)\ CO_2(g) + 6y\ (x + y + z)\ H_2O(liq)$$

Combining the results of these three experiments will give the values of *x, y*, and *z*.

Note: This experiment was adapted from N. Koga, T. Kimura, and K. Shigedomi, *J. Chem. Educ.,* **2011**, *88*, 1309.

Chemicals and Reagents

- Sodium sesquicarbonate
- HCl (aq), hydrochloric acid
- Indicators for titration (phenolphthalein and methyl orange)

Table of Chemicals:

Compound	***State***	***S-Phrase***	***R-Phrase***
Sodium sesquicarbonate	Solid, 5 g	2 22 26	36 37 38
HCl(aq) for titration	Solution in water, 50 mL; ~0.10 M (standardized)	26 36 37 39 45	23 25 34 38
HCl for decomposition reaction	Solution in water, ~1 M, 100 mL	26 36 37 39 45	23 25 34 38

Equipment and Glassware:

- Analytical balance (± 0.0001 g)
- Volumetric flask, 100 mL
- Volumetric pipette, 10 mL
- Pipette bulb or pump
- Erlenmeyer flask, 100 mL (3)
- Burette, 50 mL
- Burette stand
- Hot plate
- Ice water bath
- Bunsen burner
- Crucible
- Crucible tongs
- Beaker, 100 mL (3)

Directions:

A. Titration of Sodium Sesquicarbonate (SSC) with Hydrochloric Acid

All mass measurements should be done to the maximum allowed number of significant figures.

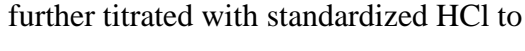

In this portion of the experiment you will determine the relative amounts of carbonate ion and bicarbonate ion in a sample of SSC. You will titrate a sample with standardized HCl to a phenolphthalein endpoint, which indicates when the carbonate ion has been converted to bicarbonate ion.

$$x\ CO_3^{2-}(aq) + x\ H^+(aq) \rightarrow x\ HCO_3^-(aq)$$

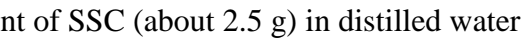

Then the resulting solution is further titrated with standardized HCl to a methyl orange endpoint where bicarbonate ion, from the SSC sample and from the first titration step, has been titrated.

$$(x + y)\ HCO_3^-(aq) + (x + y)\ H^+(aq) \rightarrow (x + y)\ H_2CO_3(aq)$$

1. Dissolve a weighed amount of SSC (about 2.5 g) in distilled water in a 100.0 mL volumetric flask. Mix thoroughly and fill with water up to the mark.
2. Transfer 10.0 mL of the SSC solution to a small Erlenmeyer flask using a 10 mL transfer pipet.
3. Add several drops of phenolphthalein solution to the titration sample.
4. Titrate the sample using standardized HCl (~0.1 M, known exactly) until the solution turns colorless. Record the volume of the standard solution of HCl required for the titration as V_1 mL.
5. Add several drops of methyl orange indicator to the solution from step 4. (The solution will become light yellow.)
6. Titrate the sample solution with standardized HCl until the solution turns red or red-orange. (Note: Students often have problems seeing the methyl orange end point. You should consider doing a test sample before trying to carry out an exact titration.)
7. Add boiling chips to the sample solution and heat the solution to boiling for 1 or 2 min. Cool to room temperature (using a water bath). If the sample solution turned back to yellow, repeat the

procedures (6) and (7). If the red coloration did not change, record the volume of the standard solution of HCl required for the second titration as V_2 mL.

8. Repeat the procedures (2)–(7).

B. Thermal Decomposition of Sodium Sesquicarbonate

In this portion of the experiment you will determine the percent mass loss on heating a sample of sodium sesquicarbonate. You can combine the results of the thermal decomposition with the titration results in Part A to determine *x, y*, and *z*.

1. Record the mass of a crucible or small evaporating dish.
2. Add approximately 1 g to the crucible or evaporating dish and then weigh the sample and dish or crucible precisely.
3. Gently heat the crucible or evaporating dish with a burner flame for 3 min. Then heat with a hotter flame until decomposition is complete. (Be careful that solid pieces do not escape the dish.)
4. After cooling the crucible or dish to room temperature, determine the total mass precisely.
5. Repeat the steps (1)–(4).

C. Reaction of Sodium Sesquicarbonate with Acid

In the third portion of the experiment you will confirm a value for *z* in $x\mathrm{Na_2CO_3}\cdot y\mathrm{NaHCO_3}\cdot z\mathrm{H_2O}$ by decomposing the sample with acid and calculating the percent mass loss in that reaction.

1. Weigh about 0.5 g of SSC (s) and record the mass precisely.
2. Transfer about 20 mL of 1 M HCl into a beaker and record the total mass of beaker and HCl precisely.
3. Add SSC to the dilute HCl little by little, avoiding splashing of the solution.
4. After adding all the SSC, allow the solution to stand for 5 min or so.
5. Record the total mass of the beaker and the resultant solution precisely.
6. Repeat the procedures (1)–(5).

Treatment of Data

Use the results of the three experiments to calculate *x, y*, and *z* in $x Na_2CO_3 \cdot y NaHCO_3 \cdot z H_2O$.

You can find analysis of this experiment in *J. Chem. Ed*. **2011**, *88*, 1309–1313.

A. Titration of SSC with HCl(aq)

The ratio of volumes required for titration of a sample of trona with 0.2000 M HCl was 1.95±0.10 (N = 34).

B. Thermal decomposition of SSC

The loss of mass due to decomposition was 30.4±0.8% (N = 43).

C. Reaction of SSC with acid

The loss of mass due to reaction with acid was 39±3% (N = 23).

The data above is consistent with x : y : z = 1 : 1 : 2.

Problem 29.

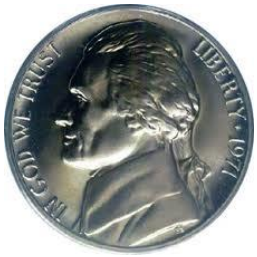

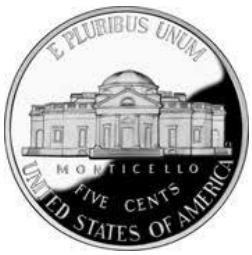

Analysis of Copper in a Nickel Coin

United States nickels ($ 0.05 coins) consist of an alloy of nickel and copper (called "cupronickel"). Cupronickel alloys of similar composition are used for production of coins is some other countries. In this experiment you will determine the exact mass percentage of copper in a coin made of a copper-nickel alloy by dissolving the coin in nitric acid and determining the dissolved Cu(II) by iodometric titration.

Materials

- US nickel ($0.05 coin) or other material made of a cupronickel alloy.
- Nitric acid solution, HNO_3 (aq), 8 mol·L^{-1}
- Sodium thiosulfate pentahydrate, $Na_2S_2O_3 \cdot 5H_2O$
- Potassium iodide solution, KI, 10% w/v
- Starch solution, 2% w/v

Compound	*State*	*S-Phrase*	*R-Phrase*
HNO_3(aq), 8 M	Aqueous solution	1/2 23 26 36 45	8 35
$Na_2S_2O_3 \cdot 5H_2O$	Solid	24 25	36 37 38
KI	10 %	26 36 37 39 45	36 38 42 43 61

Apparatus and Glassware

- Analytical balance (± 0.0001 g)
- Hotplate
- Erlenmeyer flasks, 250 mL and 125 mL
- Volumetric flask, 100 mL
- Volumetric pipet, 1.00 mL

Procedure

1. Weigh the coin and then dissolve it by placing it in a 250 mL Erlenmeyer flask and then carefully adding 40 mL nitric acid solution. Heat the flask on a hotplate while the dissolution takes place, over ~20 min (the flask should be in a fume hood, as NO_2 gas is evolved). After dissolution of the coin is complete, continue to boil the solution for 20 min, then allow the flask to cool to room temperature. Dilute the solution to 100.00 mL with distilled water.
2. While the nickel is dissolving, make up 50 mL of ~0.04 $mol \cdot L^{-1}$ sodium thiosulfate solution. You will need to know the exact concentration of this solution; commercial crystalline $Na_2S_2O_5 \cdot 5H_2O$ is sufficiently pure that the concentration can be determined accurately from its mass. The thiosulfate solution should be made up fresh on the day of the titration, as it degrades over time.
3. Into a 125 mL Erlenmeyer flask add 15 mL 10% (w/v) KI solution, then 1.00 mL of the diluted copper-containing solution.
4. Titrate the yellow-orange slurry with the sodium thiosulfate solution until the color has faded to pale yellow. Then add 1 mL of the starch solution and titrate to the starch endpoint. At the endpoint, the mixture should be milky and white or very pale pink. The titration can be repeated on a fresh aliquot of the copper-containing solution, and the results averaged, for improved precision.

Questions and Data Analysis

1. Give balanced chemical equations for the reactions that take place when:

   i. The coin dissolves in nitric acid.

$Cu\ (s) + 4\ HNO_3\ (aq) \rightarrow Cu^{2+}\ (aq) + 2\ NO_2\ (g) + 2\ NO_3^-\ (aq) + H_2O\ (l)$

(reaction to form NO is also reasonable)

$Ni\ (s) + 2\ H_3O^+\ (aq) \rightarrow Ni^{2+}\ (aq) + H_2\ (g) + 2\ H_2O\ (l)$

(other reduction products such as NO or NO_2 are also reasonable)

ii. The copper/nickel/nitric acid solution is added to the potassium iodide solution.

$2\ Cu^{2+}\ (aq) + 5\ I^{-}\ (aq) \rightarrow 2\ CuI\ (s) + I_3^{-}\ (aq)$

iii. The sodium thiosulfate solution is titrated into the mixture.

$I_3^{-}\ (aq) + 2\ S_2O_3^{2-}\ (aq) \rightarrow 3\ I^{-}\ (aq) + S_4O_6^{2-}\ (aq)$

2. Calculate the mass percentage of copper in the coin.

Mass of nickel coin = 4.9739 g

Concentration of thiosulfate:

$1.0315\ g\ Na_2S_2O_5{\cdot}5H_2O \div 248.17\ g{\cdot}mol^{-1} = 4.156{\cdot}10^{-3}\ mol\ S_2O_3^{2-}$

$4.156{\cdot}10^{-3}\ mol\ S_2O_3^{2-} \div 0.1000\ L = 0.04156\ mol{\cdot}L^{-1}\ S_2O_3^{2-}$

Aliquot 1: 14.08 mL thiosulfate solution × $0.04156\ mol{\cdot}L^{-1} = 5.852{\cdot}10^{-4}$ mol Cu

Aliquot 2: 14.22 mL thiosulfate solution = $5.910{\cdot}10^{-4}$ mol Cu

Aliquot 3: 14.18 mL thiosulfate solution = $5.893{\cdot}10^{-4}$ mol Cu

Average = $(5.885 \pm 0.024){\cdot}10^{-4}$ mol Cu per aliquot

$$(5.885 \pm 0.024){\cdot}10^{-4}\ mol\ Cu/aliquot \times \left(\frac{100.0\ mL\ total}{1.000\ mL\ aliquot}\right)$$

$= (5.885 \pm 0.024){\cdot}10^{-2}\ mol\ Cu/coin \times 63.546\ g\ Cu{\cdot}mol^{-1}$

$= (3.740 \pm 0.015)\ g\ Cu/coin \div 4.9739\ g \times 100\%$

$= 75.2 \pm 0.3\%$ copper in the coin

The US Mint states that nickel coins are 75% Cu, 25% Ni by mass, in satisfactory agreement with this analysis.

3. If the coin is dissolved at room temperature, and the boiling step is omitted, then the amount of copper is overestimated, and the endpoint is not stable (the mixture turns white, but then spontaneously turns purple again within a few seconds). Explain why.

If the solution is not boiled, some NO_2 remains dissolved in the solution and slowly oxidizes I^- to I_3^-, leading to more thiosulfate being required to reach the endpoint and the endpoint being unstable (as the residual NO_2 slowly oxidizes the iodide even after the endpoint is reached).

4. The Canadian nickel coin is mostly steel, with nickel plating and a small amount of copper. Could this procedure be used to analyze the copper content of a Canadian nickel coin? Explain why or why not.

Steel will dissolve in nitric acid to give Fe^{3+}, which interferes with the titration since it also oxidizes I^- to I_3^-.

Problem 30. Synthesis and Analysis of Iron Oxalate Complex

Iron is one of the most important transition metals used in industry. The ability of iron to readily change its oxidation state accounts for numerous applications of this metal in chemical and biochemical redox processes. The most common oxidation states of iron are +2 and +3; in both of these oxidation states, the metal can bind to several (usually up to six) donor atoms, such as the nitrogen atoms in various amines or organic heterocycles, the oxygen atoms in water or hydroxide ion, and carboxylates and other similar molecules or anions. In this experiment, an iron(III) oxalate complex will be prepared in two steps from an iron(II) precursor. Iron(III) oxalate complex is an interesting compound, in particular, because it is photosensitive. This compound is used in chemical actinometry for determining the number of photons that passes through the system. Upon exposure to visible or UV light, green crystals of iron(III) oxalate complex gradually decompose into a yellow-orange product.

Upon reacting an iron(II) salt with an oxalate, followed by oxidation in the presence of excess oxalate, one of three possible iron(III) oxalate complexes could be produced:

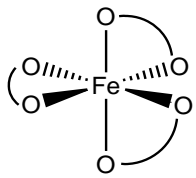

$K_3[Fe(C_2O_4)_3]\cdot 3H_2O$

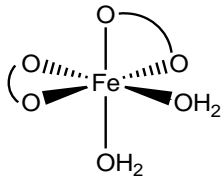

$K[Fe(C_2O_4)_2(H_2O)_2]\cdot 3H_2O$

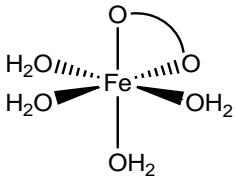

$[Fe(C_2O_4)(H_2O)_4](HSO_4)\cdot 3H_2O$

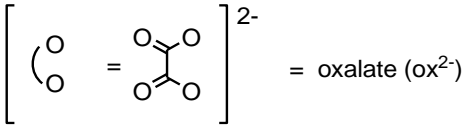

The number of oxalate ligands in the iron(III) oxalate complex synthesized in the present experiment will be determined by titration with potassium permanganate solution.

Chemicals and Reagents

- Ferrous ammonium sulfate hexahydrate, $(NH_4)_2[Fe(H_2O)_2(SO_4)_2]\cdot 6H_2O$
- 6 M H_2SO_4(aq)
- Oxalic acid ($H_2C_2O_4$), 1M solution (or solid, $H_2C_2O_4\cdot 2H_2O$)
- Potassium oxalate , $K_2C_2O_4$, 2 M solution (or sodium oxalate, $Na_2C_2O_4$, 2 M solution)

- Aqueous hydrogen peroxide, H_2O_2, 6% solution
- Ethanol, C_2H_5OH
- $KMnO_4$ solution (~0.02 M)

Compound	***State***	***S-Phrase***	***R-Phrase***
$(NH_4)_2[Fe(H_2O)_2(SO_4)_2]\cdot 6H_2O$	Solid	24/25	36/37/38
H_2SO_4(aq) , 6 M	Solution in water	26 30 45	35
$H_2C_2O_4\cdot 2H_2O$	Solid	24/25	21/22
$K_2C_2O_4$, 2 M	Solution in water	24/25	21/22
H_2O_2	6 % solution in water	1/2 17 26 28 36/37/39 45	5 8 20 22 35
C_2H_5OH	Liquid	7 16 24 25 36 37 39 45	11 20 21 22 36 37 38 40
$KMnO_4$, 0.02 M	Solution in water	60 61	8 22 50 53

Equipment and Glassware

- Erlenmeyer flasks, 125 mL (2), 50 mL (1), 25 mL (3)
- Pasteur pipettes and rubber pipette bulbs
- Hot plate
- Graduated cylinder, 25 mL
- Hot water bath
- Ice water bath
- Conical funnel, paper filters
- Fritted funnel for vacuum filtration
- Setup for vacuum filtration (stand, clamps to secure flasks, aspirator, filtering flask, conical rubber adaptor).
- Burette, 10 mL, with burette stand
- Small funnel to fill the burette

A. Preparation of iron(III) oxalate complex.

Part A, Step 1

a) In a 25 mL Erlenmeyer flask, dissolve 1.0 g of ferrous ammonium sulfate hexahydrate, $(NH_4)_2Fe(SO_4)_2{\cdot}6H_2O$, in 3 mL of H_2O to which has been added 3 drops of 6 M H_2SO_4.

2. While continuously swirling the flask, add 5.0 mL of 1 M oxalic acid ($H_2C_2O_4$), and carefully heat the mixture to boiling (it is important to continuously swirl the flask while heating). Remove the flask from the hot plate and let the solid settle to the bottom of the flask.
3. Separate the solid product from the liquid by decantation: Do not disturb the solid product on the bottom of the flask. (Transfer the liquid to an Erlenmeyer flask and label as *Liquid Waste*). To wash the solid product, add ~3 mL of hot water to the flask (heat water in the Erlenmeyer flask up to about 80 ^{o}C on a hot plate), swirl the mixture, allow the mixture to settle and pipette off the liquid layer without disturbing the solid product (transfer liquid to the *Liquid Waste* container). Repeat the washing step one more time.

Part A, Step 2

1. To the wet solid, add 2 mL of 2 M potassium oxalate ($K_2C_2O_4$).
2. With the flask in a 40 ^{o}C water bath, carefully add 2 mL of 6% H_2O_2 (continuously swirl the flask).
3. Transfer the flask to a hot plate, add 1.5 mL of 1 M oxalic acid ($H_2C_2O_4$), and bring the mixture to a boil. Let the mixture boil for 1 min.
4. Remove the flask from the heat and cool to room temperature.
5. Separate the solid from the liquid using gravity filtration (collect the filtrate in a clean, 50-mL Erlenmeyer flask).
6. Cool the filtrate in an ice-water bath. To precipitate the product from the solution, add 8 mL of ethanol to the filtrate and swirl the flask.
7. Collect the solid product by vacuum filtration.
8. Air-dry the crystals (alternatively, dry the crystals between two sheets of filter paper).
9. Transfer the dry crystals to a clean, dry pre-weighed vial. Determine the mass of crystalline iron(III) oxalate complex produced.

Part B. Analysis of Iron (III) Oxalate Complex

Part B, Step 1 *Standardize the ~0.02 M $KMnO_4$ solution.*

1. Place ~0.02 M $KMnO_4$ solution into a 10 mL burette. Into a 125-mL Erlenmeyer flask, add about 0.020 g of precisely weighed sodium oxalate. To this Erlenmeyer flask, add 20 mL of water and 5 mL of 6 M sulfuric acid (H_2SO_4). Warm up the content of the flask in a hot water bath (maintained at ~80 °C).
2. Titrate the sodium oxalate solution using the ~0.02 M $KMnO_4$ solution; stop the titration when addition of the last drop of $KMnO_4$ changes the color of the titrated solution to light-pink, and the color persists for ca. 1 minute. Record the volume of $KMnO_4$ used for this titration, and determine the molarity of $KMnO_4$ solution.

Part B, Step 2

1. Into a 125 mL Erlenmeyer flask, add ~0.020 g of the precisely weighed iron(III) oxalate product obtained in Part A. To this Erlenmeyer flask add 20 mL of water and 5 mL of 6 M sulfuric acid (H_2SO_4). Warm the content of the flask in a hot water bath (maintained at ~80 °C).
2. Titrate the hot solution in the flask with potassium permanganate of known concentration until a slight pink color that persists for ~30 sec. (use the solution standardized in Part B, Step 1). Record the volume of permanganate used for titration.

Data Treatment

1. Write down the equation of the chemical reaction that occurs in Part A, Step 1. Explain the role of sulfuric acid in this preparative procedure.

$(NH_4)_2Fe(SO_4)_2 \cdot 6H_2O + H_2C_2O_4 = FeC_2O_4 + 2NH_4HSO_4 + 6H_2O$

(the precipitate of iron(II) oxalate usually contains two water molecules of crystallization: $FeC_2O_4 \cdot 2H_2O$; the students should not be penalized for writing the formula of anhydrous iron(II) oxalate)

Sulfuric acid suppresses hydrolysis of the iron(II) cations and, more importantly, the oxidation of Fe(II) into Fe(III) in air: $4Fe^{2+} + O_2 + 2H_2O \rightarrow 4Fe(OH)^{2+}$

2. Calculate the percentage of oxalate in the iron(III) oxalate complex. Determine the composition of the synthesized iron(III) oxalate complex (select one of three possible structures provided in the Introduction).

a) The volume of $KMnO_4$ solution used for titrating 0.020 g of $Na_2C_2O_4$ is 3.52 mL.

$5\ C_2O_4^{2-} + 2\ MnO_4^- + 8\ H^+ \rightarrow 10\ CO_2 + 2\ Mn^{2+} + 8\ H_2O$

Oxalate reacts with $KMnO_4$ in a molar ratio 5:2

The number of moles of $Na_2C_2O_4$ is 0.020 g /134.0 $g \cdot mol^{-1} = 1.493 \cdot 10^{-4}$ mol

The number of moles of $KMnO_4$ needed to fully react with this amount of oxalate is 2/5(moles of $Na_2C_2O_4$) = 2/5 ($1.493 \cdot 10^{-4}$ mol) = $5.970 \cdot 10^{-5}$ mol

Molarity of $KMnO_4$ = $5.970 \cdot 10^{-5}$ mol / $3.52 \cdot 10^{-3}$ L = 0.0170 $mol \cdot L^{-1}$

b) In the experiment, 2.91 mL of $KMnO_4$ (0.0170 M) was used for the titration of 0.020 g of the iron(III) oxalate complex.

Number of moles of $KMnO_4$: $2.91 \cdot 10^{-3}$ $L \cdot 0.0170\ mol \cdot L^{-1} = 4.95 \cdot 10^{-5}$ mol

Number of moles of C_2O_4 in the sample: 5/2 mol($KMnO_4$) = $1.24 \cdot 10^{-4}$ mol

Mass of oxalate in the sample: $m(C_2O_4) = n(C_2O_4) \cdot MW(C_2O_4) = 1.24 \cdot 10^{-4}\ mol \cdot 88.02\ g \cdot mol^{-1}$ = 0.0109 g

Percentage of oxalate: 100% x m(oxalate)/m(sample) = 100% x 0.0109 g/0.020 g =54.4 %

Theoretical percentage of oxalate in three possible structures:

$K_3[Fe(C_2O_4)_3] \cdot 3H_2O$, MW = 491.27; $\%(C_2O_4) = 100\% \cdot 3 \cdot 88.02/491.27 = 53.75\%$

$K[Fe(C_2O_4)_2(H_2O)_2] \cdot 3H_2O$, MW = 361.06; $\%(C_2O_4) = 100\% \cdot 2 \cdot 88.02/361.06 = 48.76\%$

$[Fe(C_2O_4)(H_2O)_4](HSO_4) \cdot 3H_2O$, MW = 367.04; $\%(C_2O_4) = 100\% \cdot 88.02/367.04 = 23.98\%$

Experimentally determined oxalate content corresponds to the first structure, a tris(oxalate)ferrate complex of potassium, $K_3[Fe(C_2O_4)_3] \cdot 3H_2O$

3. Calculate the yield of iron(III) oxalate complex you obtained in Part A.

From one mole of iron(II) in the starting ferrous ammonium sulfate hexahydrate, $(NH_4)_2Fe(SO_4)_2 \cdot 6H_2O$, one mole of the iron(III) oxalate complex can be obtained.

The number of moles of ferrous ammonium sulfate hexahydrate: 1.00 g/392.13 g/mol = $2.55 \cdot 10^{-3}$ mol

Theoretically possible amount of iron(III) oxalate complex, $K_3[Fe(C_2O_4)_3] \cdot 3H_2O$:

$2.55 \cdot 10^{-3}$ mol·491.27 g·mol^{-1} = 1.25 g

If the actual mass of iron(III) oxalate complex obtained in part A was 0.86 g, the product yield is 100%·0.86 g/1.25 g = 68.8%

Note 1: it is important to determine the actual composition of the final complex prior to calculating its yield.

Note 2: the yields obtained by the students typically range between 60% and 80%. If the product was not dried well, the apparent yield may exceed 100%.

4. Write balanced equations of chemical reactions that were used in Part B, Step 2.

$2K_3[Fe(C_2O_4)_3] \cdot 3H_2O + 6H_2SO_4 \rightarrow 3K_2SO_4 + Fe_2(SO_4)_3 + 6H_2C_2O_4 + 3H_2O$

$5H_2C_2O_4 + 2KMnO_4 + 3H_2SO_4 \rightarrow K_2SO_4 + 2MnSO_4 + 10CO_2 + 8\ H_2O$

(equations written in ionic form should be accepted as well, for example:

$5C_2O_4^{2-} + 2MnO_4^- + 16H^+ \rightarrow 10CO_2 + 2Mn^{2+} + 8H_2O$)

Problem 31. Synthesis and Reduction of an Imine: Green Synthesis of a New Compound

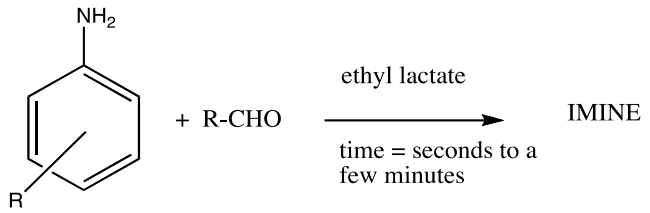

This reaction is an example of a green synthesis of an organic compound. The new functional group you will generate is important in many physiological processes as well as a crucial synthetic intermediate for a variety of drugs (e.g., Zetia® for lowering cholesterol, and Gleevec® and Taxol® for treating cancer). These three drugs alone grossed over $6 billion in 2006, the most recent year for which data were accessible.

The compounds you are making are traditionally synthesized in solvents such as dichloromethane or toluene over the course of many hours, often while boiling the reaction solution the entire time. In contrast, you are performing these same reactions using a benign solvent with reaction times of less than 15 min at room temperature. Our solvent, ethyl lactate (EL), is derived from renewable resources and is biodegradable. These reactions have been optimized previously by adjusting the polarity of the EL with water to attain the best combination of product quality and reaction speed. A few drops of lactic acid (LA), an acid found naturally in dairy products and in fatigued muscles, is used as a catalyst in some of the reactions.

Chemicals and Reagents

- Ethyl lactate
- Lactic acid
- Sodium chloride
- Substituted aniline (see below)
- Substituted aldehyde (see below)
- Ethanol
- Sodium tetrahydridoborate
- Methanol
- Hydrochloric acid (6 M)

- Dichloromethane
- TLC solvent: 50:50 ethyl acetate/hexanes

Table of Chemicals:

Compound	***State***	***S-Phrase***	***R-Phrase***
Ethyl lactate	Liquid	2 24 26 39	10 37 41
Ethanol	Liquid	7 16 24 25 36 37 39 45	11 20 21 22 36 37 38 40
Methanol	Liquid	1/2 7 16 36/37 45	11 23/24/25 39/23/24/25
Sodium tetrahydridoborate	Solid	22 26 36 37 39 43 45	25 34 43
HCl	6 M aqueous	26 36 37 39 45	23 25 34 38
Dichloromethane	Liquid	23-24/25-36/37	40
p-Anisidine	Solid	45 53	45 23/24/25 68
p-Bromoaniline	Solid	26 36/37/39	20/21/22 36/37/38
p-Chloroaniline	Solid	53 45 60 61	23/24/25 43 45 50/53
p-Ethoxyaniline	Liquid	28 36/37 45	23/24/25 33
p-Fluoroaniline	Liquid	26 36/37/39 45	22 34
p-Iodoaniline	Solid	36/37	20/21/22 37/38
p-Toluidine	Solid	53 45 61	45 23/25 36 50
p-Nitrobenzaldehyde	Solid	26 28	36 37 38 41
Salicylaldehyde	Liquid	24/25	21/22
o-Vanillin	Solid	26 36 37 39	20 21 22 36 37 38
p-(Dimethylamino)benzaldehyde	Solid	22 24/25 26 36/37/39	22 36/37/38
p-Fluorobenzaldehyde	Solid	16 26 36	10 36/37/38
Hexanes	Liquid	53 45	45 22
Ethyl acetate	Liquid	16 26 33	11 36 66 67

Table of Suggested Aniline/Aldehyde Combinations and Composition of Solvent (Ethyl L-Lactate : Water) Used for Reaction

Aniline	***Aldehyde***	***Amount of Solvent in mL, Fraction of Ethyl L-lactate by Volume / Comment***
p-Anisidine (*p*-methoxyaniline)	*p*-Nitrobenzaldehyde	26 mL, 80% / use 23 mL to dissolve the *p*-nitrobenzaldehyde
p-Bromoaniline	Salicylaldehyde	5 mL, 80%
p-Bromoaniline	*o*-Vanillin	5 mL, 80%
p-Chloroaniline	*p*-Nitrobenzaldehyde	26 mL, 90% / use 23 mL to dissolve the *p*-nitrobenzaldehyde
p-Ethoxyaniline (p-phenetidine)	*p*-Nitrobenzaldehyde	26 mL, 90% / use 23 mL to dissolve the *p*-nitrobenzaldehyde
p-Fluoroaniline	Salicylaldehyde	5 mL, 90%
p-Fluoroaniline	*p*-Nitrobenzaldehyde	26 mL, 80% with 2 drops lactic acid / use 23 mL to dissolve the *p*-nitrobenzaldehyde
p-Iodoaniline	*p*-Fluorobenzaldehyde	5 mL, 80%
p-Iodoaniline	*o*-Vanillin	5 mL, 80% with 2 drops lactic acid
p-Toluidine	Salicylaldehyde	5 mL, 80%
p-Toluidine	*p*-(Dimethylamino)benzaldehyde	8 mL, 80% with 2 drops lactic acid
p-Toluidine	*p*-Nitrobenzaldehyde	26 mL, 80% / use 23 mL to dissolve the *p*-nitrobenzaldehyde

Equipment and Glassware:

- Graduated cylinders, 10 mL (2)
- Beral pipets (6)
- Beakers, 50 mL (2)
- Hot plate
- Spatulas
- Buchner filter funnel with filter flask and filter paper
- Small flasks for recrystallization (2)

- Melting point apparatus and capillaries
- Small vials with caps (2)
- Vials with caps (preferably without liner), 20 mL (2)
- UV lamps (optional)
- TLC spotters
- TLC plates (silica with fluorescent indicator A254)
- Chamber for TLC development
- Magnetic stirrer
- Ice water bath

Experimental Directions for Imine Preparation:

1. **The reactants**. Select a pair of reactants.
   i. Calculate the mass corresponding to 0.010 mol for each of your compounds.
   ii. Draw the structure of each compound and of the imine expected from this pair of reactants.
2. Begin chilling 50 mL of brine (saturated aqueous NaCl) and 50 mL of distilled water in an ice bath.
3. **Reaction solvent.** Find the proper solvent ratio for your reaction in the table of reactants above. Solvent ratios are expressed as % ethyl (L)-lactate in distilled water. The total volume of the solvent is 5.0 mL unless otherwise specified. Measure the volumes of ethyl lactate and water in a graduated cylinder. If you need lactic acid (LA), add the indicated number of drops. Mix thoroughly.
4. **Prepare your reactants.** Label two 50-mL beakers. Then, follow the set directions corresponding to the phases of your reactants. For the steps marked with an asterisk* check volumes in the table of reactants above.

   If two solids:

   Weigh the mass corresponding to 0.010 mol of the aniline directly into a labeled beaker; do the same for the aldehyde using a second labeled beaker.

   *Add 2.0–2.5 mL of your solvent to both beakers. Be certain to leave about 0.5–1.0 mL solvent on reserve to use as a rinse.

Warm the beakers gently in the hood to dissolve both solids. This part should only take a few seconds. Mix thoroughly, and allow both solutions to cool to room temperature.

If one solid, one liquid:

Weigh the mass corresponding to 0.010 mmol of the aniline in a labeled beaker; do the same for the aldehyde using a second labeled beaker.

*Add 3.5 mL of your solvent to the beaker containing the solid. Add 1.0 mL solvent to the beaker containing the liquid. Leave the remaining 0.5 mL solvent on reserve to use as a rinse. Mix thoroughly. Heat gently to dissolve the solid then allow the solution to cool to room temperature. Do not heat the liquid.

If two liquids:

Weigh the mass corresponding to 0.010 mol of the aniline directly into a labeled beaker; do the same for the aldehyde using a second labeled beaker.

Add 2.0–2.2 mL of your solvent to both beakers. Be certain to leave about 0.6–1.0 mL solvent on reserve to use as a rinse. Mix thoroughly. No heat is necessary.

5. **Reaction.** *Do this next step as quickly as possible!* Combine the solutions from two beakers and swirl a few times to mix. Some of the reactions are complete within seconds. Immediately use 0.5 mL solvent to rinse the beakers and add the rinse to the reaction beaker. Quickly, swirl the solution in the beaker a few times to make sure it is completely homogeneous. All of step 5 should be completed in less than 5 s. Record the "combine" time.
6. **Observe**. Let the reaction mixture sit undisturbed for up to 15 min. Watch carefully, and record all observations. Note the exact time you see first crystals, and label this time as "begin crystallization".

   Once crystal formation appears to be complete, note the time again and label it as "end crystallization". Record the color of the solid at this point.

   Let the reaction sit undisturbed another 5 min. Note whether or not there is a color change (some reactions may become a lighter color, and you should indicate this). Then, put the reaction beaker in an ice bath for 5 min. Note the times.
7. **Wash:** Add 10 mL of ice-cold brine to your solid. Use a clean spatula to transfer the solid gently in the brine until there are no solid chunks remaining. Some products are very compact, and you

might need to scrape the surface of the solid gently to avoid chunks. You should end up with a suspension.

8. **Vacuum filter** this mixture.
9. Rinse and **vacuum filter again:** Rinse the beaker with 10 mL of ice-cold distilled water and then pour this liquid evenly over the crystals in your Buchner funnel. This step will ensure that the surface of the crystals is rinsed of any compounds adhering to the surface of the crystals. Scrape any residue with a spatula and transfer it to the crystals in the Buchner funnel. Reconnect the vacuum hose to draw the liquid through the filter. Discard the filtrate into the waste container.
10. **Recrystallize.** Dry your crystals as well as possible on the filter, then recrystallize your crude product from ethanol or methanol to obtain a pure sample.
11. **Weight and Determine the Melting Point:** Allow the recrystallized product to dry as well as possible on the Buchner funnel and then obtain the melting point. Weigh your dried product.
12. **Fluorescence (optional):** Many of the imines have a beautiful fluorescence. To observe this, follow the procedure below:
    a) Transfer pea-sized portions of your crude product into two small vials (with caps). Label one vial as “W” and the other as “HCl”.
    b) Add two drops of distilled water to the small vial labeled “W”. Add two drops 6 M HCl to the vial labeled “HCl”. Cap both vials tightly and allow the samples to sit undisturbed for at least 5 min. (The solids will not dissolve.) Note any color changes. Take the vials to a dark room. Turn your vials upside down and evaluate the fluorescence of both samples while the room is completely dark. The water-containing vial will serve as the control for the acid-containing vial. Record your observations.

    Long wave UV: use the UV lamp set to 365 nm.

    Short wave UV: use the UV lamp set to 254 nm. Do not look into the UV lamp when it is on-it can damage your eyes.

Warning: Do not look into the UV lamp when it is on-it can damage your eyes.

Experimental Directions—Imine Reduction:

The toxicities of the imines and amines are unknown. In addition to goggles and a lab coat wear gloves throughout the experiment.

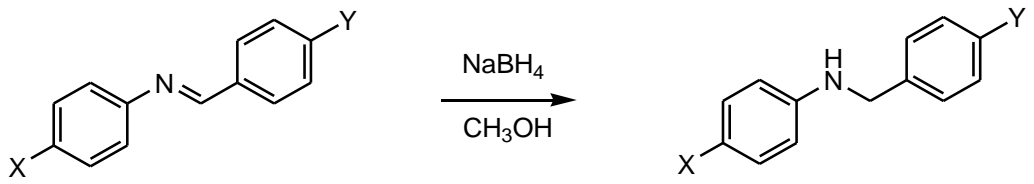

1. **Yield and Stoichiometry:** Based on the amount of imine to be used, calculate the theoretical yield of reduced product.
2. **Prepare at least six TLC spotters.** Store the spotters in a clean, dry beaker until you are ready to use them.
3. **Prepare your imine TLC standard:** Place about 0.05 g of your imine in a small vial. Dissolve in about 2 mL of dichloromethane. Cap tightly to keep the solvent from evaporating.
4. **Reduction and Workup:**

   a) Place approximately 0.8–1.0 g of your imine in a 20 mL vial. Record the exact amount that you use.

   b) Leave a small amount of imine in the original vial so that you can do color and melting point comparisons later.

   c) Into a small vial weigh 0.2–0.3 g $NaBH_4$. Cap tightly.

   d) Add 5 mL methanol to the 20 mL vial with your imine. Add a small magnetic stir bar to the vial, cap loosely and begin stirring. The sample will not dissolve but will form a suspension.

   e) With a spatula, add about 1/5 of the $NaBH_4$ to the methanol suspension of the imine. Cap the vial LOOSELY. The reaction is exothermic; it is accompanied by evolution of hydrogen gas. Capping tightly could result in your vial exploding. Not capping at all can result in evaporation of methanol.

   f) While waiting for the bubbling to end, perform TLC analysis of your imine standard. Spot a tiny amount at your start point, let the solvent evaporate, and then use the UV lamp at 254 nm to verify you have enough sample. Develop the plate in 50:50 ethyl acetate/hexanes. Afterward, visualize with the UV lamp. Calculate the R_f value.

   g) After the bubbling subsides, add another 1/5 of the $NaBH_4$. Repeat this process until all of the $NaBH_4$ has been used. The whole process should take 10–15 minutes.

h) At some point during the addition steps, your imine will briefly dissolve and then a pale or white precipitate will immediately form. Record all of your observations.

i) Once the bubbling has completely stopped, do another TLC. This time, you will spot two lanes. One lane will contain a fresh aliquot of the imine standard used for the first TLC. The other lane will contain the product mixture, which you will prepare for TLC analysis as follows:

Use a Pasteur pipet to transfer 1–2 drops of the final suspension to a small vial. Dissolve this mixture in 1–2 mL of dichloromethane. Use this solution to spot the plate. Again, use the UV lamp to verify you have enough sample spotted. Develop and visualize the plate as before. Once you have finished the TLC analysis, draw sketches of both plates in your report. Staple the plates on top of the corresponding pages that you hand in at the end of lab.

j) Add 10 mL 5% sodium bicarbonate to your reaction mixture. Mix thoroughly and filter the resulting solid.

k) Once all solid has been transferred to the filter paper, rinse the solid with 10 mL of cold distilled water. Allow the sample to air dry. You might want to recrystallize the product from methanol.

5. **Analysis of the Reduction Product:**

a) Obtain the melting point. Some of the melting points may be rather high.

b) If possible, obtain ^{1}H and ^{13}C NMR spectra.

Treatment of Data

a) Give the structures for the substituted aniline, the aldehyde, the imine, and the reduction product.

b) Report the melting points of the imine and the reduction product.

c) Optional: Report the ^{1}H NMR and ^{13}C spectrum of the imine and the reduction product. Report your observations of the fluorescence on the imine.

Imine information (Lit links through chemspider.com)

Imine	CSID	mp (°C)	% yield	Reaction Time
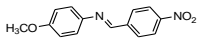	191916	135-136 125-130 133-134	85 89 94	1 min 47 s 1 min 24 s 1 min
	Literature	134		
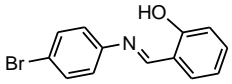	10296920	101-104 104-108 111	76 78 94	3 min 48 s 6 min 40 s 3 min
	Lit	112		
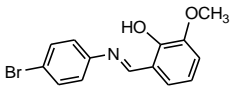	12624737	97-100 103-113 117-118	94 92 94	7 min 26 s 3 min 24 s ~4 min
	Lit	117		
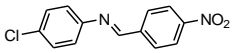	836013	120-123 133-141 130-131	87 87 90	19 min 29 s 15 min 50 s 3 min
	Lit	132-133		
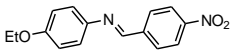	670321	116-119 125-127 125-126	90 87 94	4 min 1 s 3 min 56 s 4 min
	Lit	124-126		
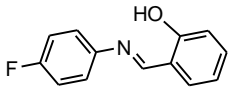	15251012	72-80 78-81	71 90 86	30 min 3 s 12 min 10 s 3 min
	Lit	NR		
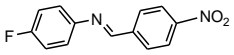	491533	112-114 108-111 109-112	95 96 97	2 min 12 s 2 min 30 s ~2 min
	Lit	112-113		
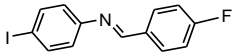	482636	79-86 91-93 88	87 85 96	14 min 4 s 5 min 30 s 2 min
	Lit			

Imine	CSID	mp (°C)	% yield	Reaction Time
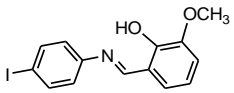	12548618	117-122 105-109 130-131	81 26 95	56 s 25 s 1 min
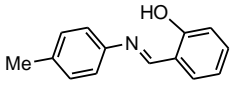	10296919	87-89 89-95 94	52 87 97	11 min 54 s 2 min 50 s 4 min
	Lit	96-98		
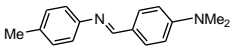	799248	114-122 105-107	>99 97 95	2 min 10 s 5 min 32 s 5 min
	Lit	121-122		
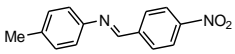	536689	x 117-121 120-121	x 88 99	x 2 min 18 s 2 min
	Lit	123		

Amine info (student data only)

Amine	CSID	mp	% yield	Reaction Time
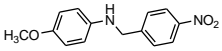	9371266	103-105	84	32 min
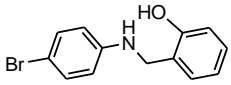	258289	125-129	80	20 min
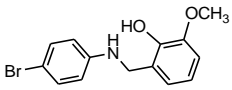	3552722	140-150	82	30 min
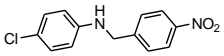	963278	94-97	80	15 min
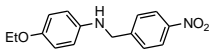	808506	104-109	92	25 min
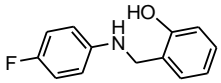	747344	109-111	95	14 min

Amine	CSID	mp	% yield	Reaction Time
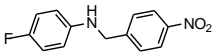	3378476	90-94	89	24 min
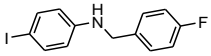	24290297	50-54	72	45 min
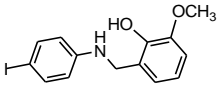	24317805	98-100	29	15 min
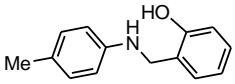	3327580	121-123	88	45 min
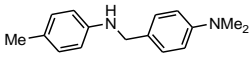	258032	165-167	82	23.5 min
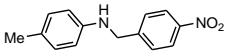	963191	59-61	86	1 hr

^{1}H NMR spectra of the products can be downloaded from

http://www.icho2012.org/problems/preparatory-problems

Problem 32. Kinetics of Ferricyanide Oxidation of Ascorbic Acid

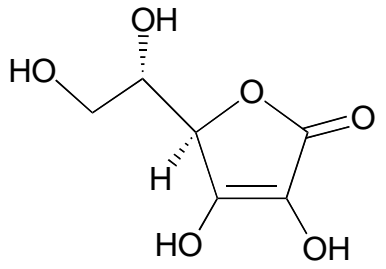

L-Ascorbic acid

L-Ascorbic acid, also known as vitamin C, is an essential human nutrient. It is believed to play a biochemical role as an antioxidant, protecting against damage from reactive oxidants by virtue of its ability to be easily oxidized itself. In this experiment, you will investigate the kinetics of oxidation of ascorbic acid by hexacyanoferrate(III) ion, $Fe(CN)_6^{3-}$, also known as ferricyanide, running the reaction in the presence of more than 10-fold excess of the reducing agent. The bright yellow color of ferricyanide ion (λ_{max} = 416 nm) is lost on its reduction to colorless ferrocyanide ion [hexacyanoferrate(II), $Fe(CN)_6^{4-}$], allowing one to monitor the progress of the reduction of ferricyanide spectrophotometrically.

Materials

- L-Ascorbic acid (abbreviated HAsc)
- Potassium hexacyanoferrate(III) (potassium ferricyanide), $K_3[Fe(CN)_6]$
- Aqueous hydrochloric acid solution, 0.120 mol·L^{-1}
- Deionized water

Compound	*State*	*S-Phrase*	*R-Phrase*
$K_3[Fe(CN)_6]$	Solid	50(B) 61	32, 52, 53
HCl(aq), 0.12 M	Solution in water	26 36 37 39 45	23 25 34 38

Apparatus and Glassware

- Analytical balance (± 0.0001 g)
- Volumetric flasks (2), 10 mL or 25 mL
- UV-visible spectrophotometer capable of measuring absorbance at 416 nm

- Spectrophotometric cuvette, 1 cm path length
- Plastic Beral pipettes, 1 mL (4), graduated in increments of 0.25 mL

Procedure

1. Prepare stock solutions of ascorbic acid (~0.060 mol·L^{-1}) and of potassium ferricyanide (~6.0 × 10^{-3} mol·L^{-1}) (10 or 25 mL each). The concentrations need not be exactly as stated, but you should record the exact concentrations of the stock solutions.
2. Using the Beral pipettes to dispense the solutions, mix 0.75 mL deionized H_2O, 1.50 mL aqueous HCl, and 0.50 mL of the ascorbic acid stock solution and place the solution in a cuvette. If you have a single-beam spectrophotometer, blank the spectrophotometer using this solution. If you have a double-beam spectrophotometer, make up a second identical solution and use this as the reference sample.
3. Initiate the reaction by adding 0.25 mL of the ferricyanide stock solution to the above mixture and mixing thoroughly. If your cuvette has a lid that seals tightly, you can mix the solution in the cuvette itself. If the cuvette does not have a tight-fitting lid (or has a volume less than 3 mL), you will need to mix the solution in a small vial, then transfer a portion of the mixed solution into the cuvette. As quickly as possible, replace the cuvette in the spectrophotometer and begin measuring the absorbance at 416 nm as a function of time.
4. Record absorption at 416 nm, A_{416}, as a function of time over the course of 10 minutes. In the early part of the reaction (when the absorbance is changing rapidly), you should record the absorbance frequently (every 10 seconds or so), but as the reaction slows, you can make less frequent readings if you wish (every 30 seconds or so).
5. Repeat steps 2–4 as needed to explore the effect on the rate of varying the ascorbic acid concentration in the range [HAsc] = 0.005–0.015 mol·L^{-1} and of the acidity in the range [H^+] = 0.01–0.10 mol·L^{-1}. If the reaction is slower than the initial experiment, you may need to extend the monitoring period to 15 or 20 minutes in order to allow the reaction to go nearly to completion (the absorbance, A_{416}, should fall below 0.02).

Questions and Data Analysis

a)

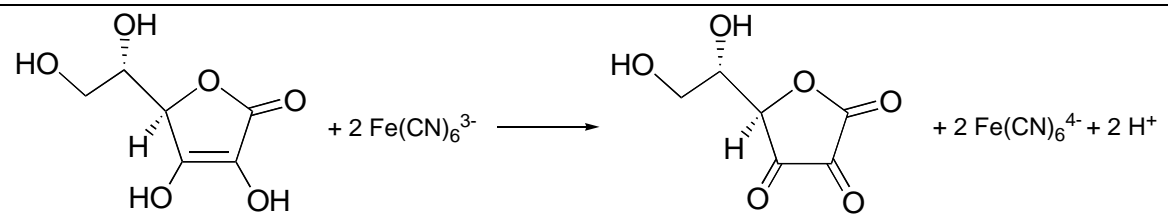

Give a balanced chemical equation for the oxidation of ascorbic acid by hexacyanoferrate(III) ion. Include a structural formula for the oxidation product of ascorbic acid.

b) Determine the reaction order in $Fe(CN)_6^{3-}$, and justify your determination.

All sample data were obtained at 18.2 ºC; stock [HAsc] = 0.0608 mol dm^{-3}; stock [$Fe(CN)_6^{3-}$] = 6.26 × 10^{-3} mol dm^{-3}.

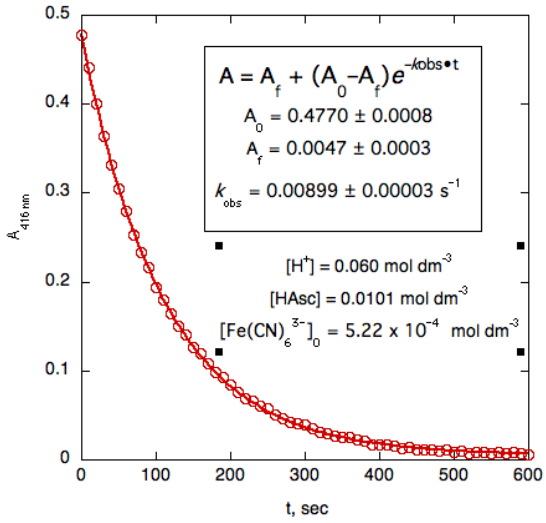

In these reactions, all reagents are in at least 10-fold excess over the ferricyanide, so the only concentration that changes significantly over the course of a kinetics run is [$Fe(CN)_6^{3-}$] ("pseudo-first-order conditions"). The order in ferricyanide can be determined by analysis of the time-dependence of the absorbance (which is related to the concentration). The modern way to do this is to fit the A_{416} vs. time plot directly to the mathematical expression appropriate for the given order (using a computer to do the nonlinear least-squares fitting). Thus, if the reaction is first-order in [$Fe(CN)_6^{3-}$], one would expect to observe $A(t) = A_f + (A_0 - A_f)e^{-k_{obs} \cdot t}$, where A_0 and A_f are the initial and final ($t = \infty$) absorbance values, respectively, and k_{obs} is the apparent first-order decay constant. This is in fact invariably observed here:

One can also analyze the data in the old-fashioned way, by plotting $\ln(A-A_f)$ vs. t. This plot will be linear for four half-lives, and the negative slope of this plot gives k_{obs}. For this reaction, the products are nearly colorless, so A_f is *close* to zero, but in fact a small positive A_f is generally observed. Neglecting this causes a systematic error of ~5% in the rate constants measured here (see graph below). The direct fit above is preferred because it is less sensitive to errors in measuring A_f (since A_f is treated as an adjustable parameter) and since it statistically weights the early data (where the most change is taking place) more heavily than the later data. In contrast, the natural log fit overemphasizes the late data, where the $A-A_f$ difference is small and where small errors cause large changes in the logarithm.

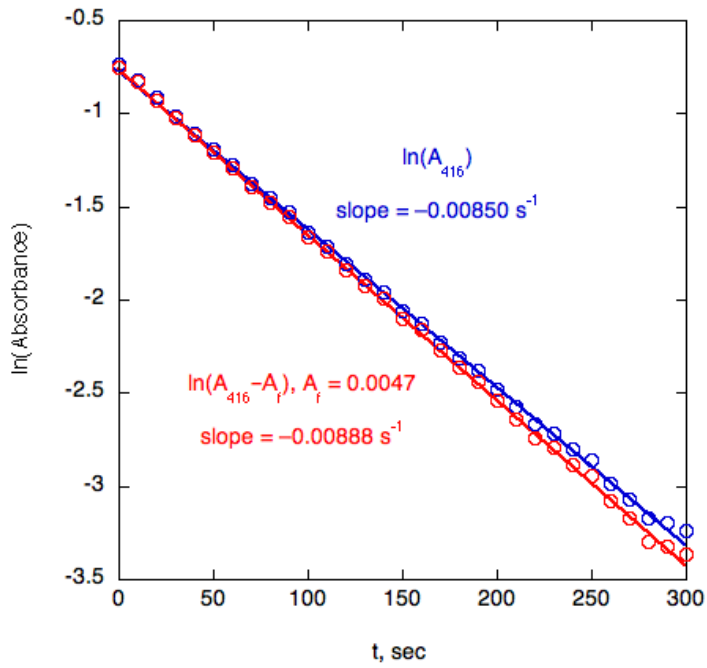

Either linearity of the ln(A-A_f) plot or conformity to exponential decay in the direct plot is satisfactory evidence that the reaction is 1st-order in $Fe(CN)_6^{3-}$.

c)

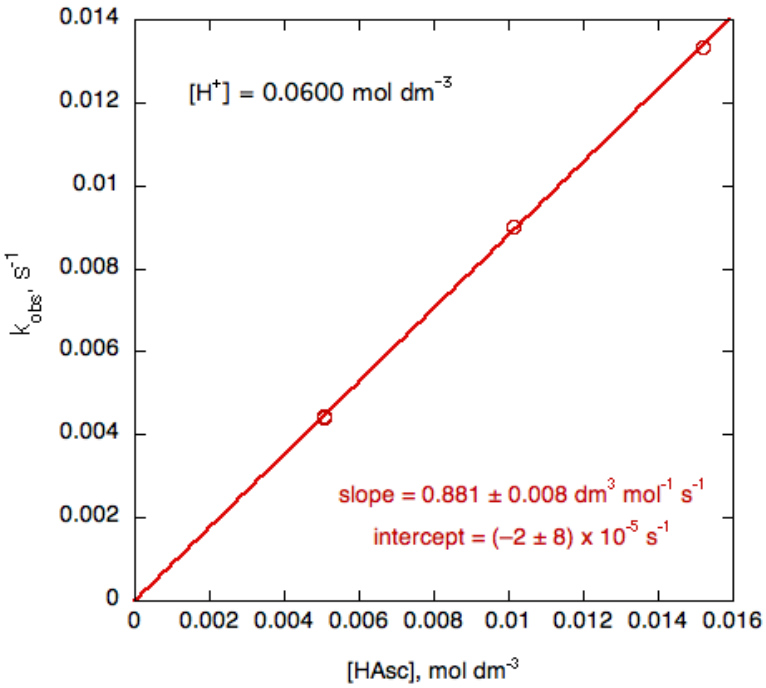

Determine the reaction order in HAsc, and justify your determination.

By changing the concentration of HAsc, one can measure the variation of k_{obs} with [HAsc] and deduce the order in HAsc. At constant $[H^+]$,

$$\text{rate} = k[Fe(CN)_6^{3-}][HAsc]^n$$

$$k_{obs} = k[HAsc]^n$$

The concentration of HAsc was varied systematically (at $[H^+] = 0.0600$ mol dm^{-3}) as indicated in the table below. A plot of k_{obs} vs. [HAsc] gives a straight line with an intercept of zero within experimental error. This clearly indicates that the reaction is 1st-order in HAsc.

Run (all have 0.25 mL $K_3Fe(CN)_6$ soln added)	mL H_2O	mL HCl	mL HAsc	k_{obs}, s^{-1}
1	0.75	1.50	0.50	0.00899
2	1.00	1.50	0.25	0.00444
3	1.00	1.50	0.25	0.00441
4	0.50	1.50	0.75	0.01333

d)

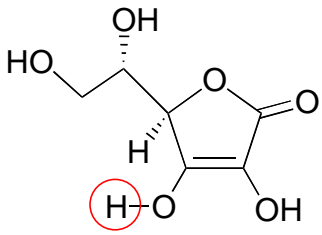

Ascorbic acid readily ionizes to form the ascorbate anion, Asc^-, with a $pK_a = 4.10$ ($K_a = 7.9 \cdot 10^{-5}$). Indicate which proton in ascorbic acid is readily ionized and explain why it is so acidic.

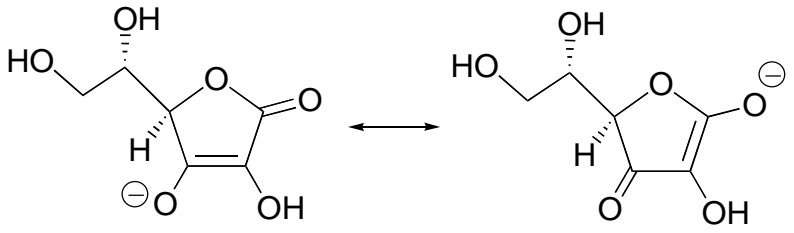

Ascorbic acid is a vinylogous carboxylic acid, loss of the indicated proton forms a conjugate base that is strongly stabilized by resonance:

e) The dependence of the reaction rate on $[H^+]$ is somewhat complex (it does not exhibit a simple, integer order). A plausible explanation for this is that both ascorbic acid (HAsc) and ascorbate anion (Asc^-) can be oxidized by hexacyanoferrate(III) ion, but that they have different reactivities. Use this model to analyze your data quantitatively to determine the relative reactivity of ascorbate anion and ascorbic acid toward $Fe(CN)_6^{3-}$.

The concentrations of HAsc and Asc^- are related by the ionization equilibrium of HAsc:

$$\frac{[Asc^-][H^+]}{[HAsc]} = K_a$$

$$[Asc^-] = \frac{K_a[HAsc]}{[H^+]}$$

(Since $[H^+] >> K_a$ in this experiment, almost all the ascorbic acid is in the form of HAsc, and the concentration of Asc^- is small. This means that we can use [HAsc] = concentration of added ascorbic acid.) If the two forms of ascorbic acid react at different rates, then

$$k_{obs} = k_1[HAsc] + k_2[Asc^-] = k_1[HAsc] + \frac{k_2K_a[HAsc]}{[H^+]}$$

$$k_{obs} = [HAsc]\left(k_1 + \frac{k_2K_a}{[H^+]}\right)$$

A linear relation can be obtained by multiplying by $[H^+]$:

$$k_{obs}[H^+] = [HAsc](k_1[H^+] + k_2K_a)$$

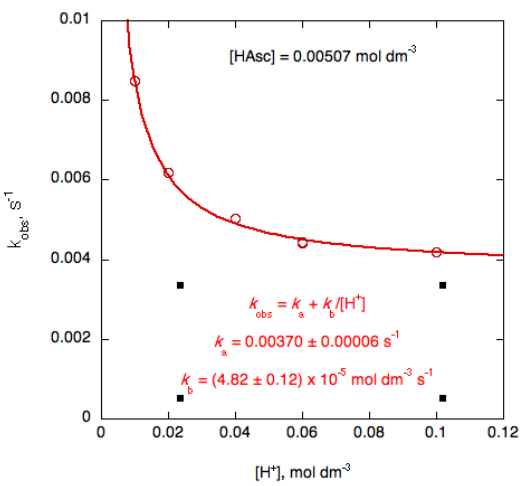

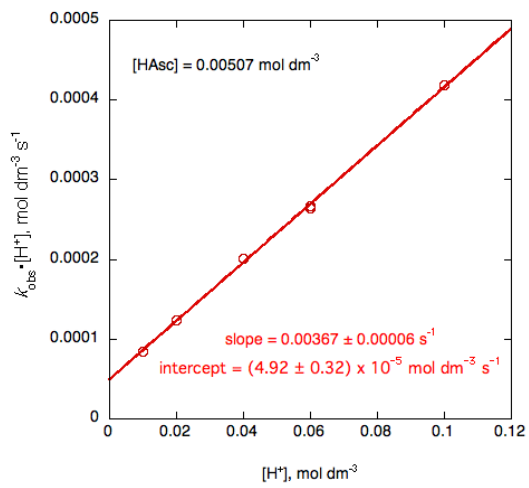

Analysis of reactions conducted at constant [HAsc] confirm that the rates do indeed depend on $[H^+]$ in this manner:

Run (all have 0.25 mL $K_3Fe(CN)_6$ soln added)	mL H_2O	mL HCl	mL HAsc	k_{obs}, s^{-1}
2	1.00	1.50	0.25	0.00444
3	1.00	1.50	0.25	0.00441
5	1.50	1.00	0.25	0.00503
6	2.00	0.50	0.25	0.00618
7	2.25	0.25	0.25	0.00848
8	0.00	2.50	0.25	0.00418

Using the values from the linear relationship:

$$0.00367\ s^{-1} = k_1[\text{HAsc}]$$

$$\boldsymbol{k_1 = 0.724 \pm 0.012\ dm^3\ mol^{-1}\ s^{-1}}$$

$$4.92 \times 10^{-5}\ mol\ dm^{-1}\ s^{-1} = k_2 K_a[\text{HAsc}]$$

$$\boldsymbol{k_2 = 123 \pm 8\ dm^3\ mol^{-1}\ s^{-1}}$$

Since $k_2/k_1 = 170$, the ascorbate anion is 170 times more easily oxidized by ferricyanide than is ascorbic acid.

Problem 33. Synthesis of a Mannich Base: a Mannich Mystery

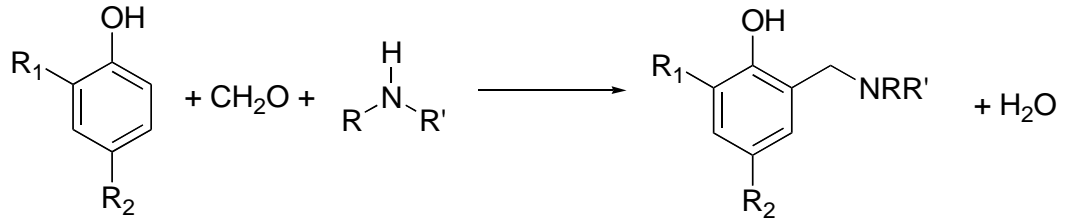

The Mannich condensation is a widely used reaction to form highly substituted amines. In the key step in this reaction, an enolate or its equivalent adds to an iminium ion that is often formed *in situ* from an amine and an aldehyde. In this way, three molecules are condensed to form the final product. In particular, reactions of phenols and formaldehyde in the presence of primary or secondary amines gives rise to benzylic amines, with reaction taking place exclusively in the activated positions *ortho* or *para* to the phenol group:

In this experiment, you will explore the Mannich reaction between 2,2-dimethyl-1,3-diaminopropane with excess 2,4-di-*tert*-butylphenol and formaldehyde. Because the starting amine has two primary amino groups, one could envision many different possible Mannich products that could be formed in this reaction. In fact, one product is formed selectively and can be isolated in moderate yield. You will be asked to suggest a structural formula of this product based on its ^{1}H NMR spectra provided below.

Materials

- 2,2-Dimethyl-1,3-diaminopropane, $NH_2CH_2C(CH_3)_2CH_2NH_2$
- 2,4-di-*tert*-butylphenol, $C_6H_3(C[CH_3]_3)_2OH$
- Aqueous formaldehyde, 37% (w/v)
- Ethanol
- Methanol
- Hexane/ethyl acetate mixture for TLC (3:1 v/v)

Compound	*State*	*S-Phrase*	*R-Phrase*
2,2-Dimethyl-1,3-diaminopropane	Liquid	26 36/37/39 45	10 22 24 35
2,4-di-*tert*-butylphenol	Solid	22 36	22 36 37 38
Formaldehyde(aq)	37 % solution in water	1/2 26 36/37/39 45 51	23/24/25 34 40 43
C_2H_5OH	Liquid	7 16 24 25 36 37 39 45	11 20 21 22 36 37 38 40
CH_3OH	Liquid	1/2 7 16 36/37 45	11, 23/24/25 39/23/24/25
Hexanes	Liquid	53 45	45 22
Ethyl acetate	Liquid	16 26 33	11 36 66 67

Apparatus and Glassware

- Balance (± 0.01 g precision or better)
- Erlenmeyer flask, 125 mL
- Teflon-coated stirbar
- Hotplate/stirrer
- Graduated cylinder, 10 mL
- Büchner funnel
- Filter flask and source of vacuum (e.g., water aspirator)
- Silica gel-coated TLC plates and development chamber
- Melting point apparatus
- Ice water bath
- Spatulas

Procedure

1. To the 125 mL Erlenmeyer flask add 0.35 g 2,2-dimethyl-1,3-diaminopropane, 2.2 g 2,4-di-*tert*-butylphenol, 10 mL ethanol, and a stirbar. Stir the mixture until it becomes homogeneous, then add 1.0 mL 37% aqueous formaldehyde solution.
2. Heat the mixture to a gentle boil, with stirring, on the hotplate/stirrer. Maintain at a gentle boil

for 1.5 hr. Alternatively, the heating can be carried out in a round-bottom flask under a reflux condenser, using a heating mantle or oil bath to heat the flask, with the solution maintained at reflux for 1.5 hr.

3. Take the flask off of the hotplate, remove the stirbar from the solution, and allow the reaction mixture to cool to room temperature. If no solid has formed, scratch the inner sides of the flask with a spatula to initiate crystallization. After the solution has reached room temperature, chill the flask in an ice bath for at least 10 minutes.
4. Suction-filter the precipitate on the Büchner funnel. Wash the solid thoroughly with 10 mL methanol to remove any unreacted 2,4-di-*tert*-butylphenol. After the wash, leave the precipitate on the Büchner funnel with the vacuum on (to suck air through the precipitate) for at least 15 min. This serves to dry the solid by evaporating any residual methanol.
5. Scrape the solid into a tared container and measure the yield of product.
6. Characterize the product by its melting point (it is between 200–250 °C) and by thin layer chromatography (silica gel, eluting with 3:1 hexane:ethyl acetate (v/v)).

Questions and Data Analysis

a)

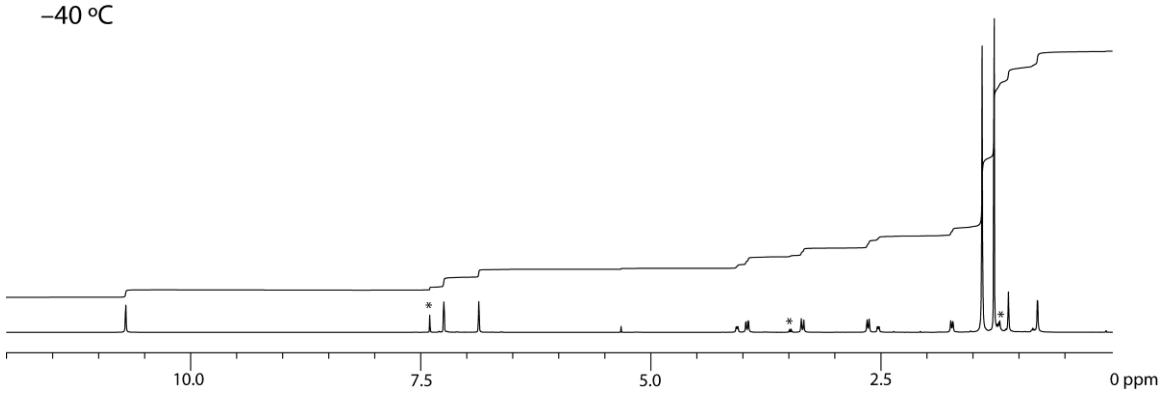

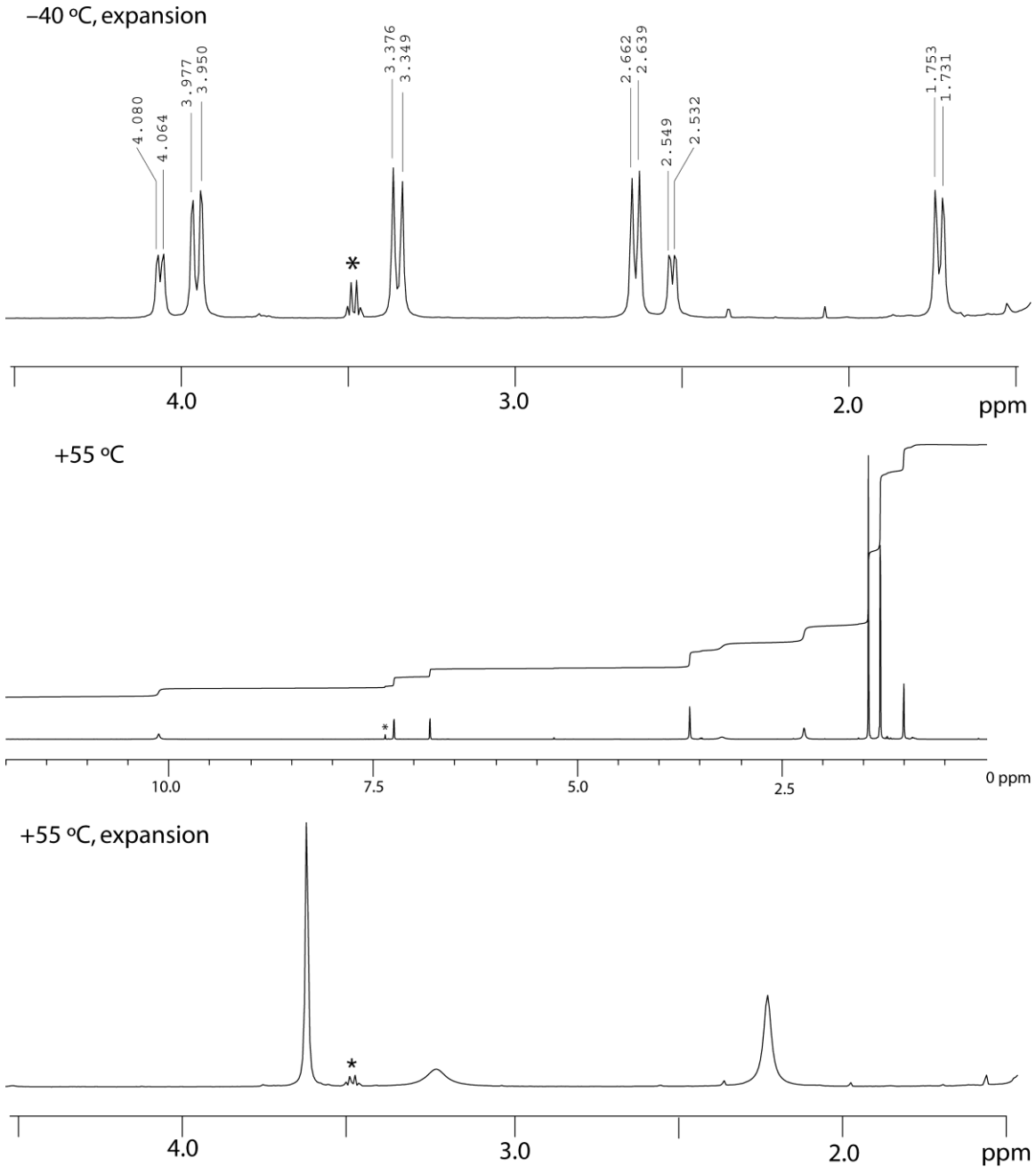

The ^{1}H NMR spectra of the product, recorded in $CDCl_3$ solution at 500 MHz at –40 °C and at 55 °C, are shown below. For each temperature, the full spectrum from 0–12 ppm is shown, then an expansion of the region from 1.5–4.5 ppm. Peak positions, where listed, are given in ppm. Some small impurities in the solvent are observable; they are marked with asterisks (*) and should be ignored. Based on these spectra, suggest a structural formula for the observed product.

–40 °C, expansion
4.080
4.064
3.977
3.950
3.376
3.349
2.662
2.639
2.549
2.532
1.753
1.731
*
4.0
3.0
2.0
ppm
+55 °C
*
10.0
7.5
5.0
2.5
0 ppm
+55 °C, expansion
*
4.0
3.0
2.0
ppm

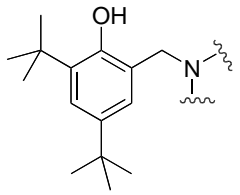

Consider the high-temperature spectrum first. There are two aromatic signals (δ 6.8 and 7.2 ppm) and a downfield peak at ~10 ppm of equal intensity, attributable to the two remaining aromatic hydrogens (after the H *ortho* to the OH is replaced by a CH_2NRR' group) and to the phenolic O*H* resonance (shifted downfield due to its intramolecular hydrogen bonding to the amine. This corresponds to the fragment shown below:

This would also require two *tert*-butyl singlets (observed at δ 1.3 and 1.4 ppm) and the benzylic CH_2 protons (twice the intensity of either aromatic peak, observed at δ 3.6 ppm). To determine how many hydroxybenzyl groups have been added to the amine, consider the $C(CH_3)_2$ signal at δ 1.0 ppm; it has an integral of 6H per diamine moiety, and it is about 1.5 times the size of the benzylic resonance at δ 3.6 ppm. That establishes that there are two hydroxybenzyl groups present. The presence of only a single peak for the $CH_2C(CH_3)_2CH_2$ signals (δ 2.2 ppm) shows that the two sides of the molecule are symmetrical, i.e., each nitrogen has undergone one Mannich reaction rather than having one nitrogen react twice.

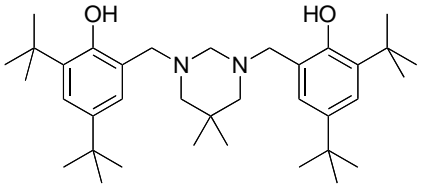

The only peak not accounted for is at δ 3.2 ppm (integral 2H). At first it seems plausible to assign this as N*H* hydrogens. But consider the low-temperature spectrum: all of the aliphatic resonances (except the *tert*-butyl peaks) split at –40 ºC to give pairs of resonances. Thus, in the expanded region the peak at δ 3.6 ppm splits into doublets (J = 14 Hz) at δ 3.36 and 3.96; the peak at δ 3.2 ppm splits into doublets (J = 8 Hz) at δ 2.55 and 4.07; and the peak at δ 2.2 ppm splits into doublets (J = 11 Hz) at δ 1.74 and 2.65. (The singlet at δ 1.0 at +55 ºC also splits, into singlets at δ 0.81 and 1.13 ppm.) All of the doublets have coupling constants consistent with geminal ^2J values appropriate for *HCH'* couplings. In contrast, there is no way that N*H* protons could possibly split into a pair of doublets. Thus there must be a CH_2 group (derived from condensation of the diamine with formaldehyde) linking the two nitrogen atoms:

b) Suggest an explanation for the change in appearance of the ^{1}H NMR spectra with temperature.

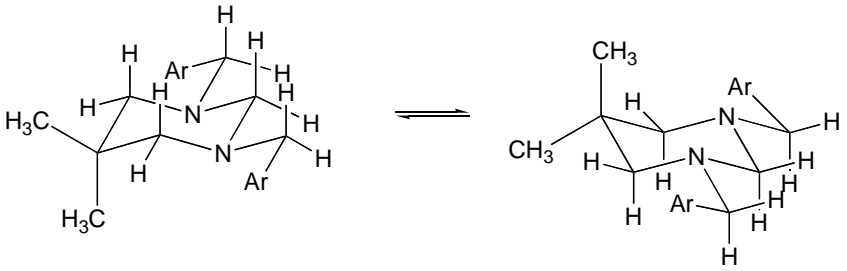

The six-membered ring in the center of the molecule will adopt a chair conformation. At low temperature, this gives rise to inequivalent axial and equatorial methyl groups and methylene hydrogens (the structure contains a mirror plane, so the two sides are equivalent to each other). Because no symmetry relates the two benzylic hydrogens to each other, they too will be inequivalent (diastereotopic). Since the two hydrogens on each of the methylene groups are inequivalent to each other, they will couple to each other, giving rise to pairs of doublets.

H
H
H
Ar
H
H
H

c) Calculate a percent yield of product.

The limiting reagent is the diamine, 0.35 g = 3.4×10^{-3} mol. The theoretical yield of the product ($C_{36}H_{58}N_2O_2$, FW = 550.87 g mol^{-1}) is 1.89 g. Typical actual yield = 0.46 g, 24%.

d) Report the melting point and R_f value of the compound.

mp = 231–234 ºC. R_f (silica gel, 3:1 hexane:ethyl acetate) = 0.61.

Periodic Table of the Elements

MAIN-GROUP ELEMENTS

MAIN-GROUP ELEMENTS

TRANSITION ELEMENTS

INNER TRANSITION ELEMENTS

	1A (1)	2A (2)	3B (3)	4B (4)	5B (5)	6B (6)	7B (7)	8B (8)	8B (9)	8B (10)	1B (11)	2B (12)	3A (13)	4A (14)	5A (15)	6A (16)	7A (17)	8A (18)
1	**1** **H** 1.008																	**2** **He** 4.003
2	**3** **Li** 6.941	**4** **Be** 9.012											**5** **B** 10.81	**6** **C** 12.01	**7** **N** 14.01	**8** **O** 16.00	**9** **F** 19.00	**10** **Ne** 20.18
3	**11** **Na** 22.99	**12** **Mg** 24.31											**13** **Al** 26.98	**14** **Si** 28.09	**15** **P** 30.98	**16** **S** 32.07	**17** **Cl** 35.45	**18** **Ar** 39.95
4	**19** **K** 39.10	**20** **Ca** 40.08	**21** **Sc** 44.96	**22** **Ti** 47.87	**23** **V** 50.94	**24** **Cr** 52.00	**25** **Mn** 54.94	**26** **Fe** 55.85	**27** **Co** 58.93	**28** **Ni** 58.69	**29** **Cu** 63.55	**30** **Zn** 65.41	**31** **Ga** 69.72	**32** **Ge** 72.61	**33** **As** 74.92	**34** **Se** 78.96	**35** **Br** 79.90	**36** **Kr** 83.80
5	**37** **Rb** 85.47	**38** **Sr** 87.62	**39** **Y** 88.91	**40** **Zr** 91.22	**41** **Nb** 92.91	**42** **Mo** 95.94	**43** **Tc** (97.9)	**44** **Ru** 101.1	**45** **Rh** 102.9	**46** **Pd** 106.4	**47** **Ag** 107.9	**48** **Cd** 112.4	**49** **In** 114.8	**50** **Sn** 118.7	**51** **Sb** 121.8	**52** **Te** 127.6	**53** **I** 126.9	**54** **Xe** 131.3
6	**55** **Cs** 132.9	**56** **Ba** 137.3	**57** **La** 138.9	**72** **Hf** 178.5	**73** **Ta** 180.9	**74** **W** 183.8	**75** **Re** 186.2	**76** **Os** 190.2	**77** **Ir** 192.2	**78** **Pt** 195.1	**79** **Au** 197.0	**80** **Hg** 200.6	**81** **Tl** 204.4	**82** **Pb** 207.2	**83** **Bi** 209.0	**84** **Po** (209.0)	**85** **At** (210.0)	**86** **Rn** (222.0)
7	**87** **Fr** (223.0)	**88** **Ra** (226.0)	**89** **Ac** (227.0)	**104** **Rf** (261.1)	**105** **Db** (262.1)	**106** **Sg** (263.1)	**107** **Bh** (262.1)	**108** **Hs** (265)	**109** **Mt** (266)	**110** **Ds** (271)	**111** **Rg** (272)	**112** **Cn** (285)	**113** **Uut** (284)	**114** **Uuq** (289)	**115** **Uup** (288)	**116** **Uuh** (292)	**117** **Uus** (294)	**118** **Uuo** (294)

6	Lanthanides	**58** **Ce** 140.1	**59** **Pr** 140.9	**60** **Nd** 144.2	**61** **Pm** (144.9)	**62** **Sm** 150.4	**63** **Eu** 152.0	**64** **Gd** 157.3	**65** **Tb** 158.9	**66** **Dy** 162.5	**67** **Ho** 164.9	**68** **Er** 167.3	**69** **Tm** 168.9	**70** **Yb** 173.0	**71** **Lu** 174.0
7	Actinides	**90** **Th** 232.0	**91** **Pa** 231.0	**92** **U** 238.0	**93** **Np** (237.1)	**94** **Pu** (244.1)	**95** **Am** (243.1)	**96** **Cm** (247.1)	**97** **Bk** (247.1)	**98** **Cf** (251.1)	**99** **Es** (252.1)	**100** **Fm** (257.1)	**101** **Md** (258.1)	**102** **No** (259.1)	**103** **Lr** (260.1)

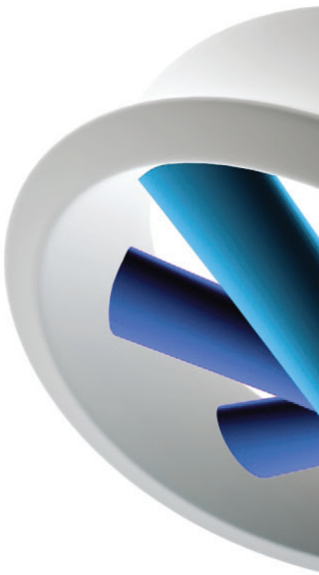

ACS
Chemistry for Life®
AMERICAN CHEMICAL SOCIETY

DOW®

UNIVERSITY OF MARYLAND
18 56